Determining Place Value with Blocks Name:

**Solve each problem.**

**1)**

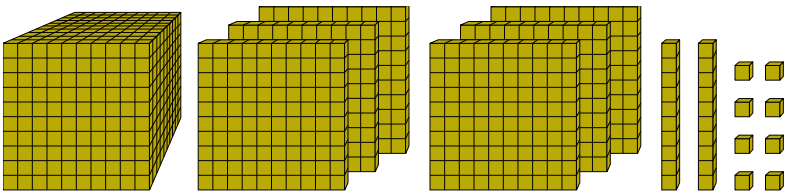

What digit is in the tens place in the number above?

**2)**

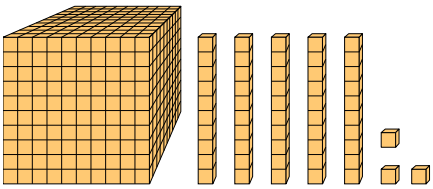

What digit is in the tens place in the number above?

**3)**

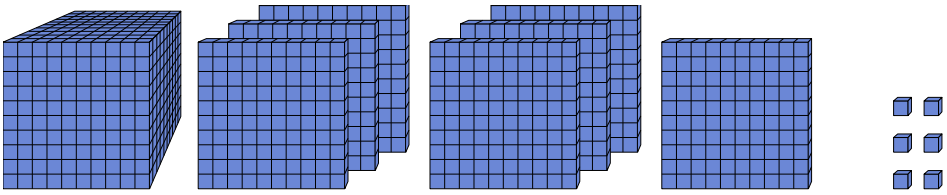

What digit is in the hundreds place in the number above?

**4)**

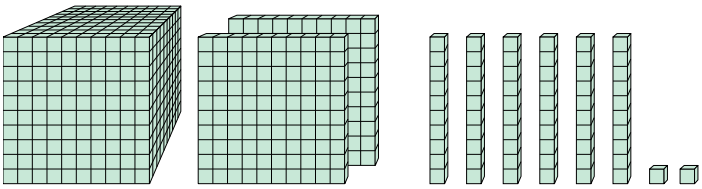

What digit is in the thousands place in the number above?

**5)**

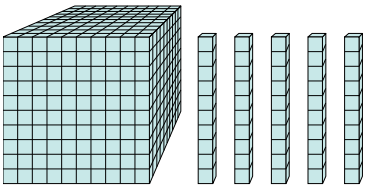

What digit is in the ones place in the number above?

**6)**

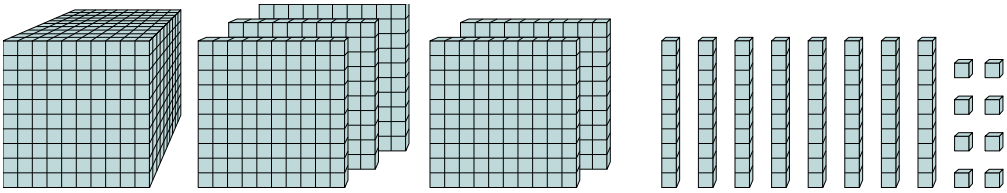

What digit is in the hundreds place in the number above?

**Answers**

1. _____
2. _____
3. _____
4. _____
5. _____
6. _____



| 1-6 | 83 | 67 | 50 | 33 | 17 | 0 |
|---|---|---|---|---|---|---|

Determining Place Value with Blocks

Name: **Answer Key**

**Solve each problem.**

**1)**

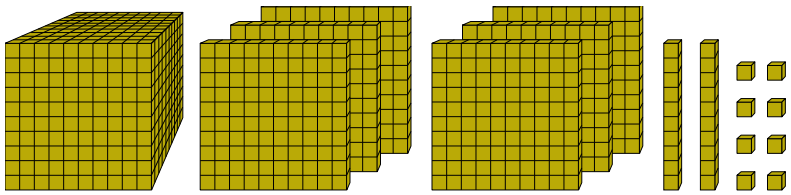

What digit is in the tens place in the number above?

**2)**

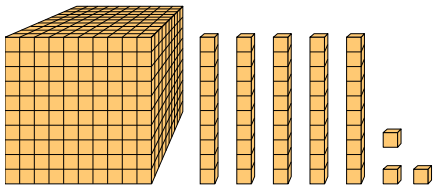

What digit is in the tens place in the number above?

**3)**

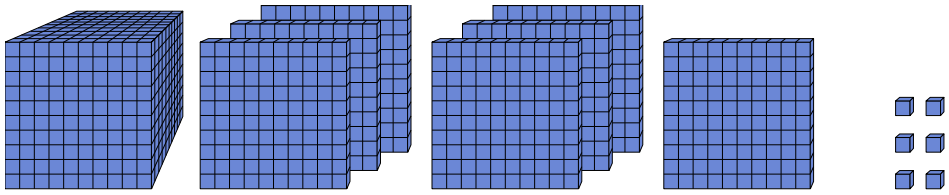

What digit is in the hundreds place in the number above?

**4)**

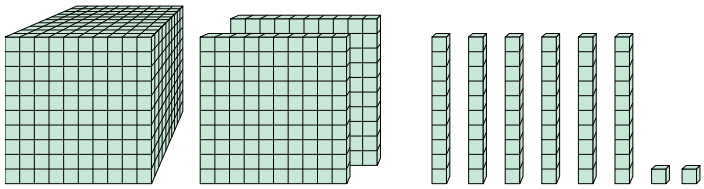

What digit is in the thousands place in the number above?

**5)**

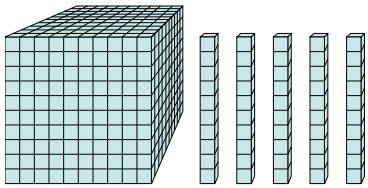

What digit is in the ones place in the number above?

**6)**

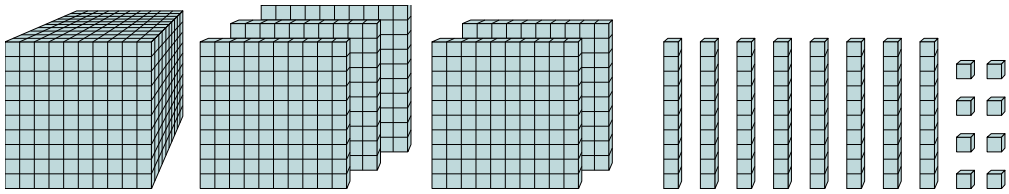

What digit is in the hundreds place in the number above?

**Answers**

1. 2
2. 5
3. 7
4. 1
5. 0
6. 5



| 1-6 | 83 | 67 | 50 | 33 | 17 | 0 |
|---|---|---|---|---|---|---|