Draw the hour and minute hand on the clock so it represents the time shown.

1)

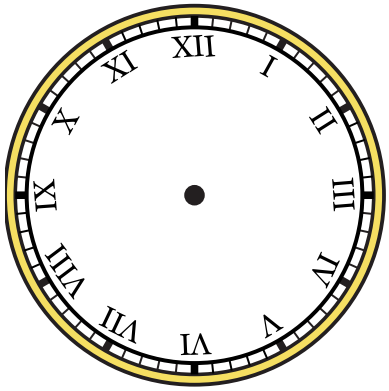

10:20

2) 1:45

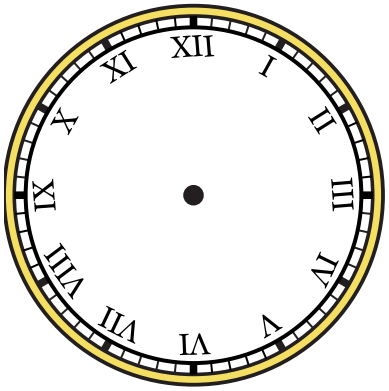

3) 6:35

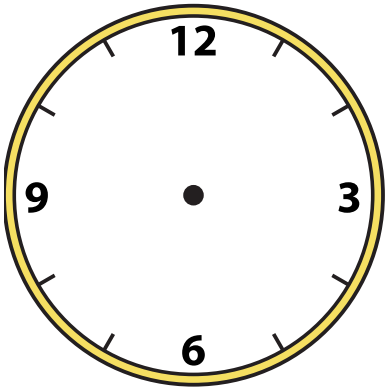

4) 5:25

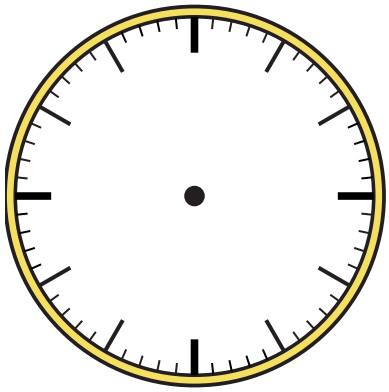

5) 7:45

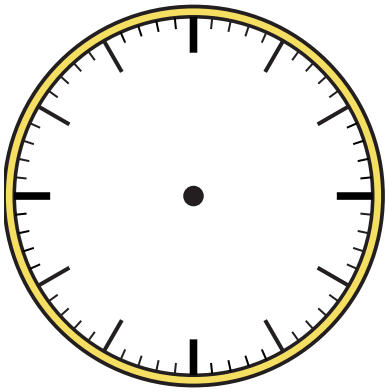

6)

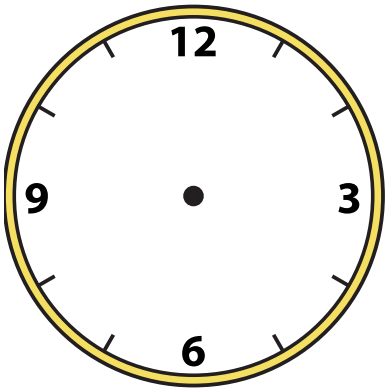

10:10

7)

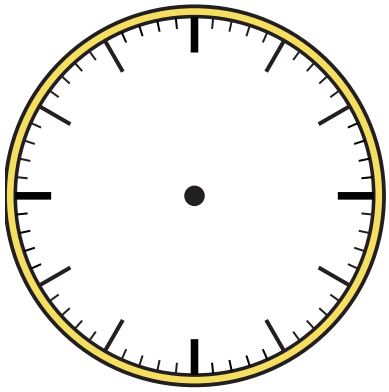

10:25

8)

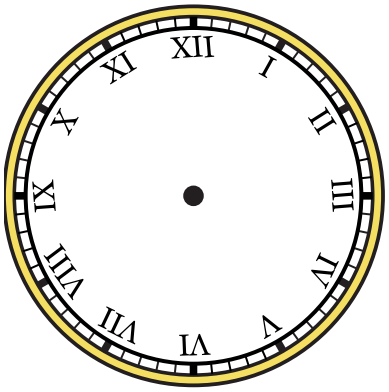

12:50

9) 9:10

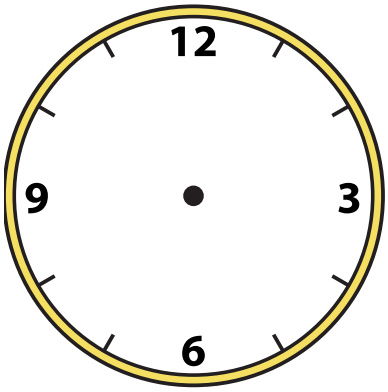

1-9	89	78	67	56	44	33	22	11	0

Draw the hour and minute hand on the clock so it represents the time shown.

1)

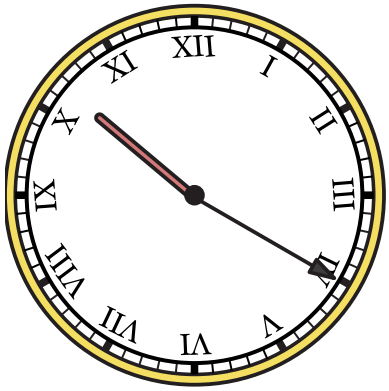

10:20

2) 1:45

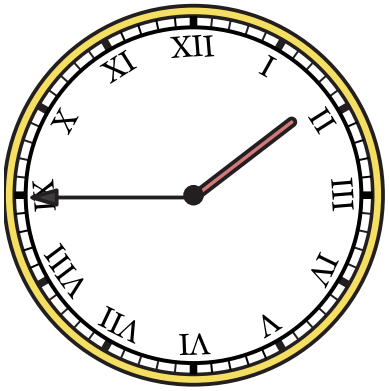

3) 6:35

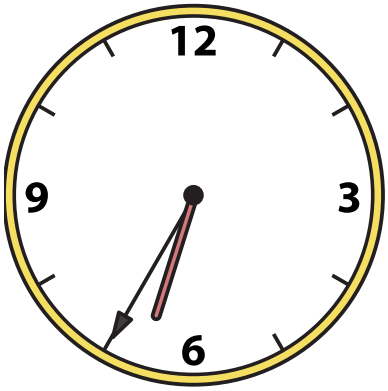

4) 5:25

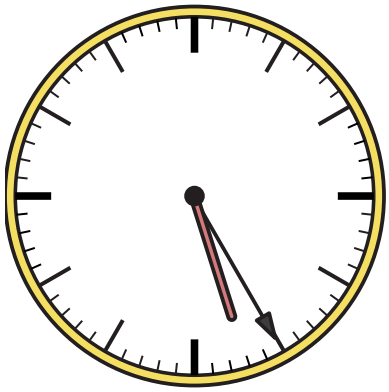

5) 7:45

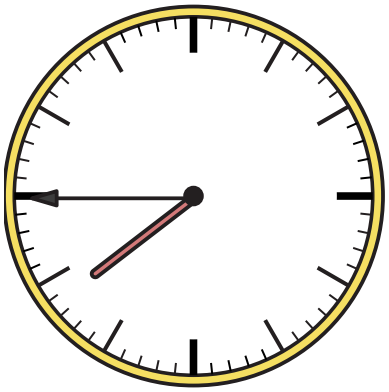

6)

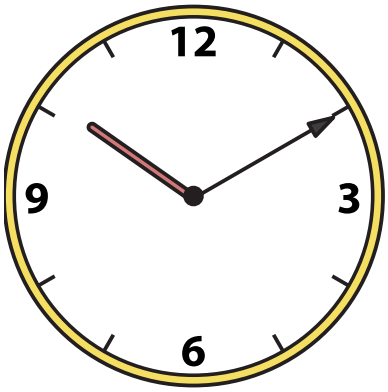

10:10

7)

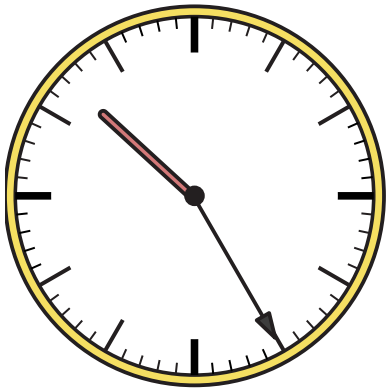

10:25

8)

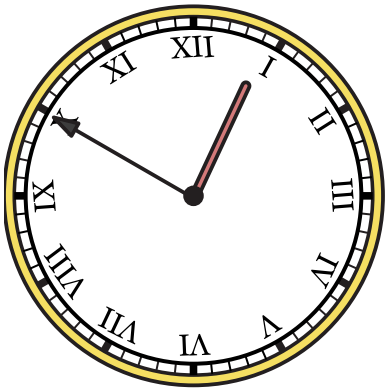

12:50

9) 9:10

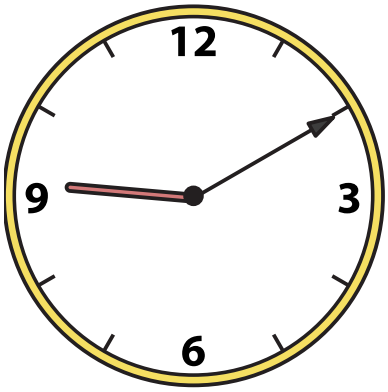

1-9	89	78	67	56	44	33	22	11	0