Creating Clocks Name:

Draw the hour and minute hand on the clock so it represents the time shown.

1) 8:00

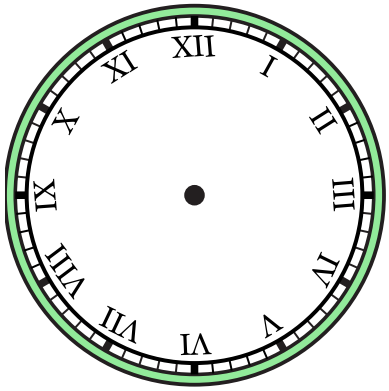

2)

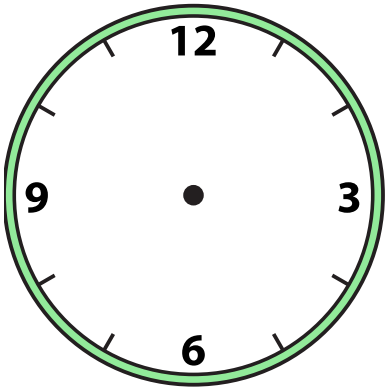

12:00

3) 3:30

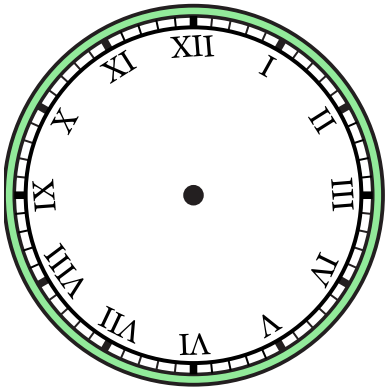

4) 8:30

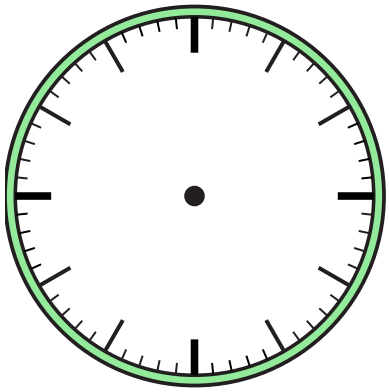

5) 4:30

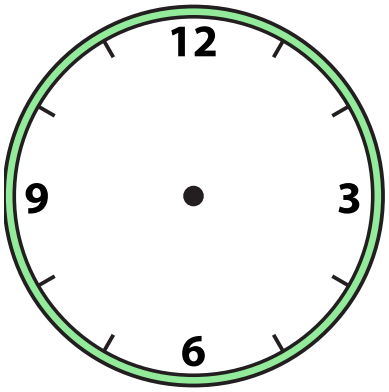

6) 3:00

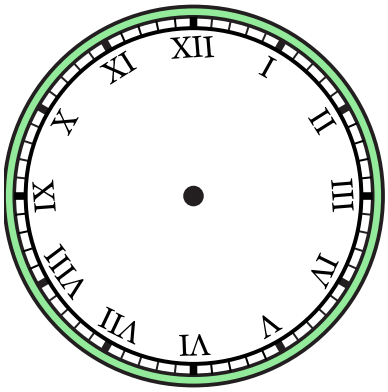

7)

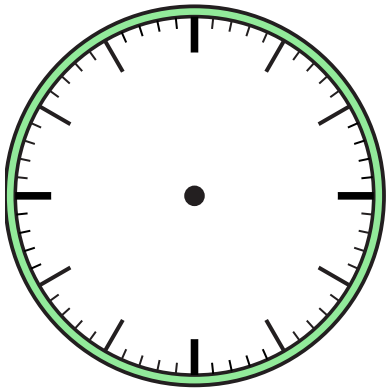

12:30

8)

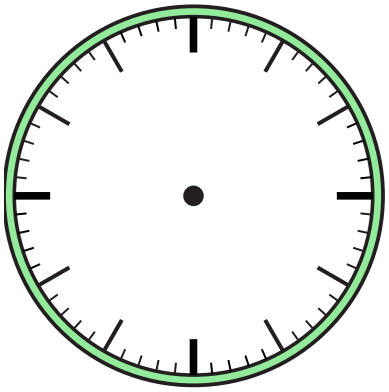

11:00

9)

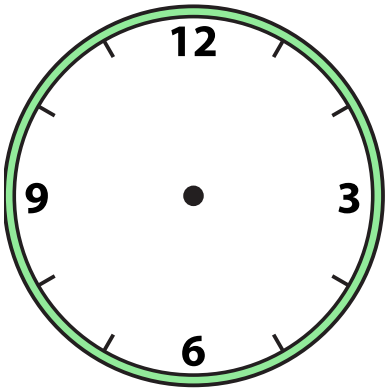

12:00

Creating Clocks Name: **Answer Key**

Draw the hour and minute hand on the clock so it represents the time shown.

1) 8:00

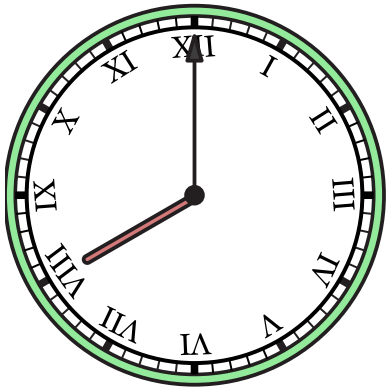

2)

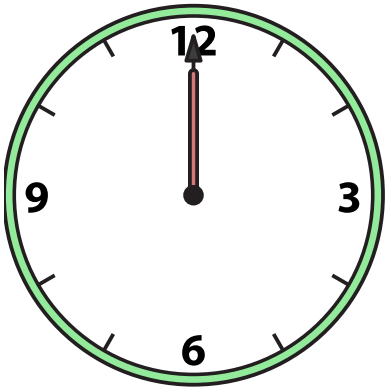

12:00

3) 3:30

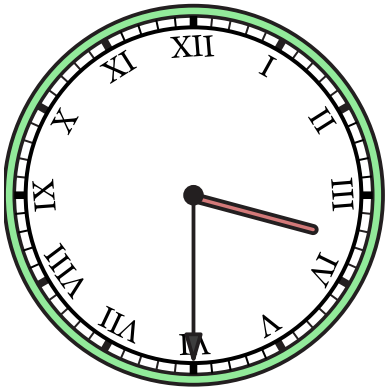

4) 8:30

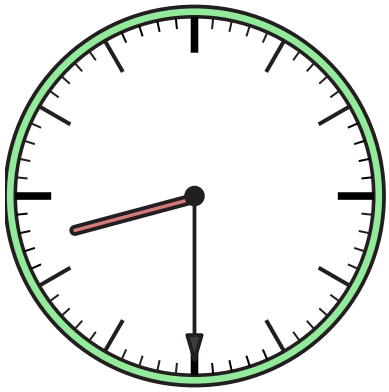

5) 4:30

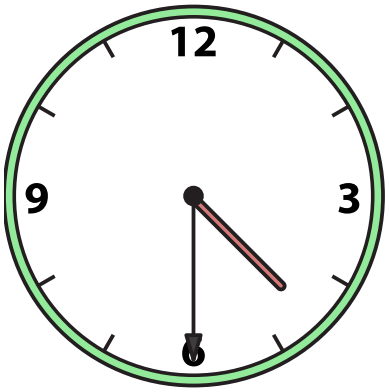

6) 3:00

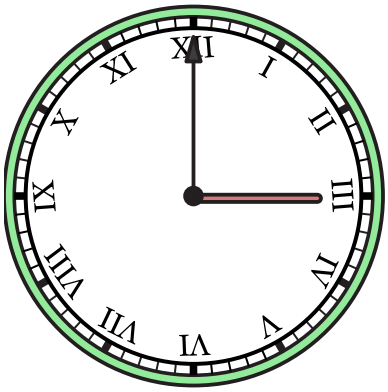

7)

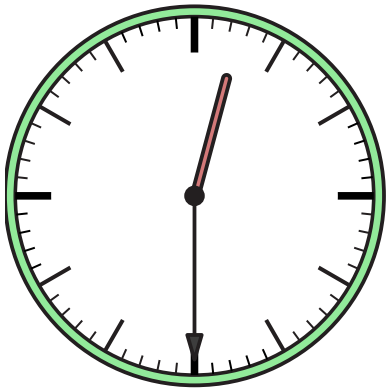

12:30

8)

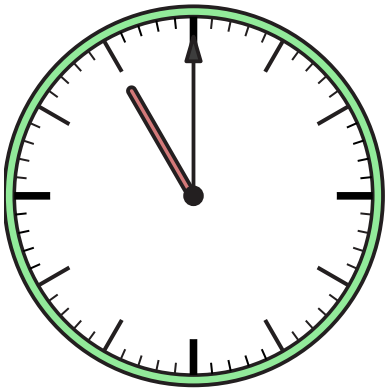

11:00

9)

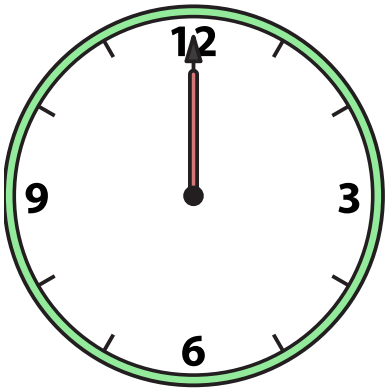

12:00