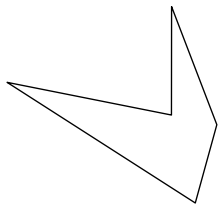


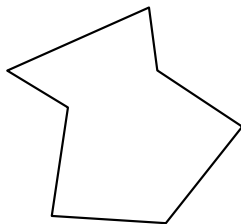


Identify the type of shape shown.


1)



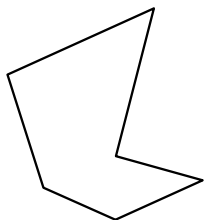
2)



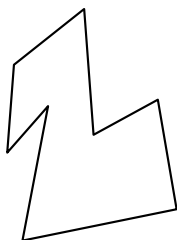
3)



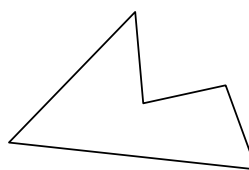
4)



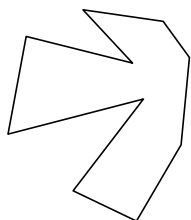
5)



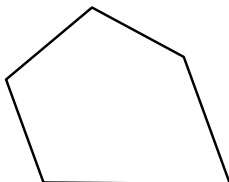
6)



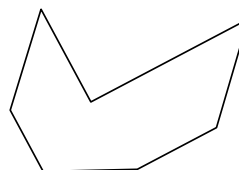
7)



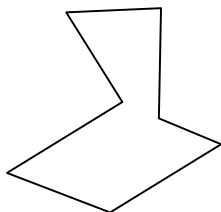
8)




9)



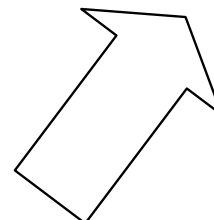
10)



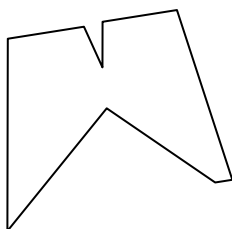
11)



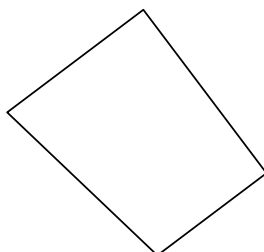
12)



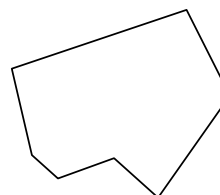
13)



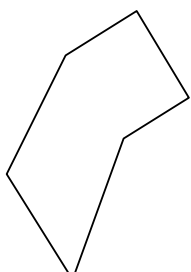
14)



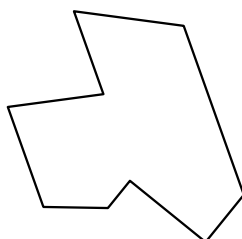
15)



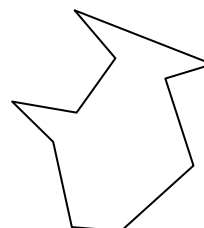
16)



17)



18)



Answers

1. _____

2. _____

3. _____

4. _____

5. _____

6. _____

7. _____

8. _____

9. _____

10. _____

11. _____

12. _____

13. _____

14. _____

15. _____

16. _____

17. _____

18. _____

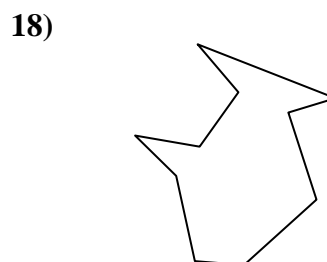
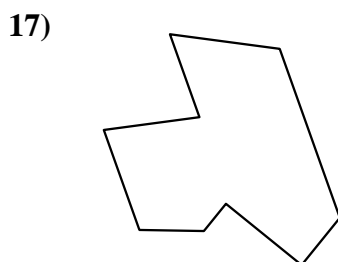
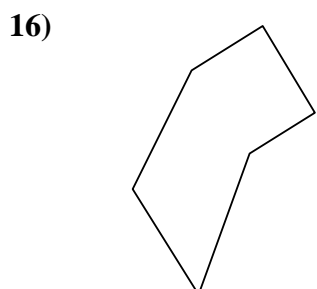
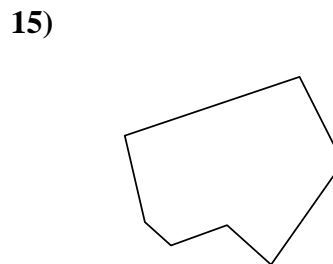
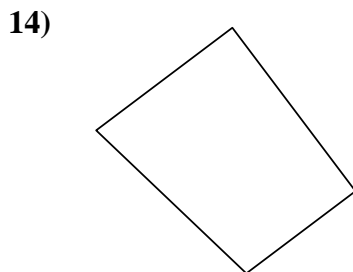
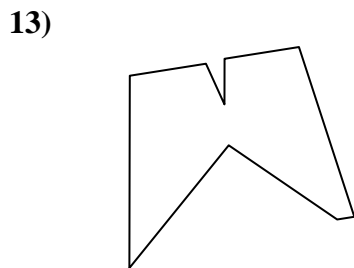
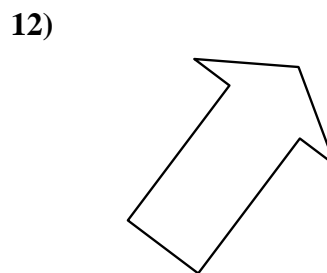
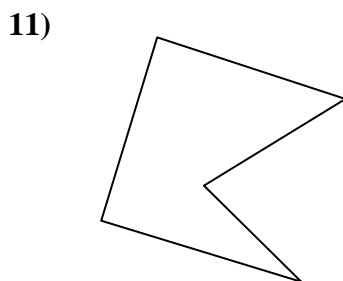
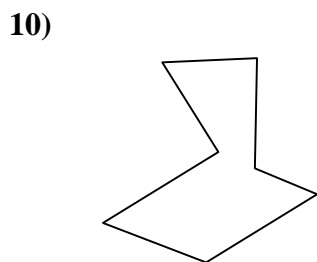

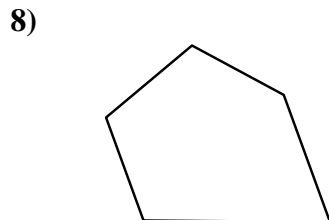
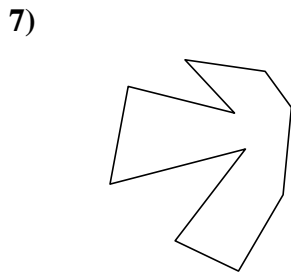
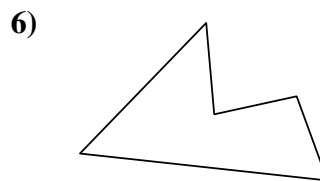
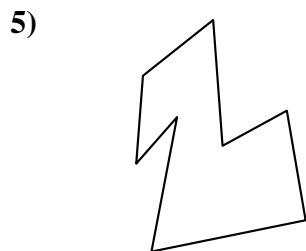
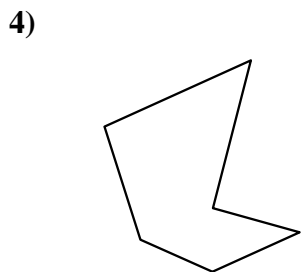



19. _____

20. _____

21. _____



Identify the type of shape shown.



Answers

1. pentagon

2. heptagon

3. nonagon

4. hexagon

5. octagon

6. pentagon

7. decagon

8. pentagon

9. heptagon

10. heptagon

11. pentagon

12. heptagon

13. nonagon

14. quadrilateral

15. heptagon

16. hexagon

17. nonagon

18. decagon

19. nonagon

20. hexagon

21. octagon