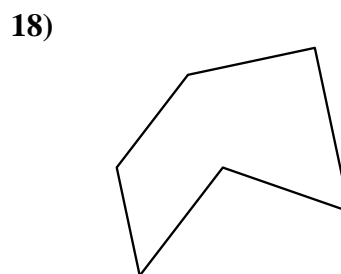
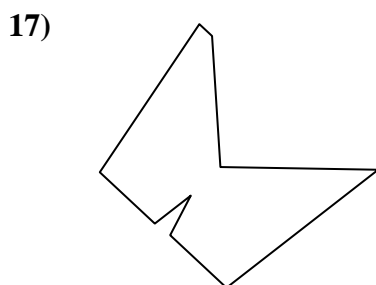

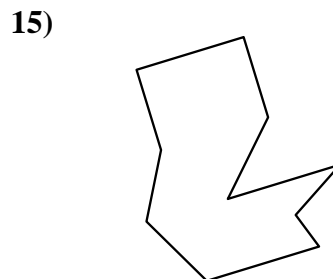
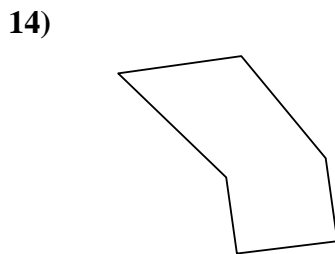
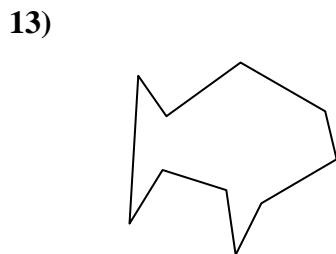
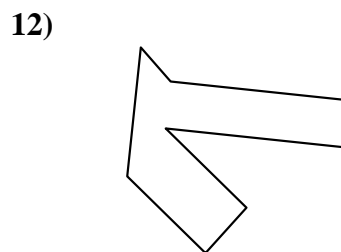
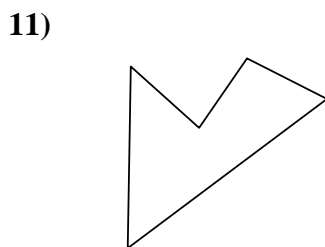
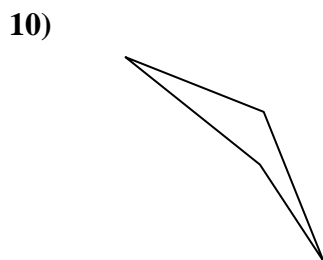
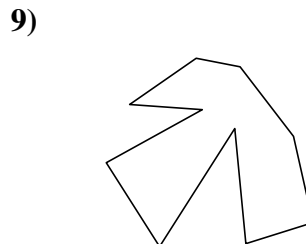
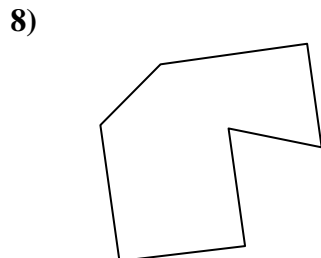
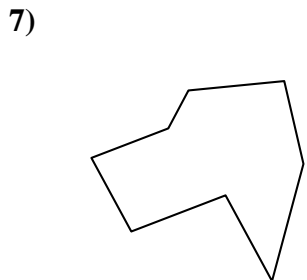


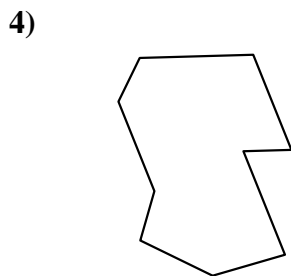
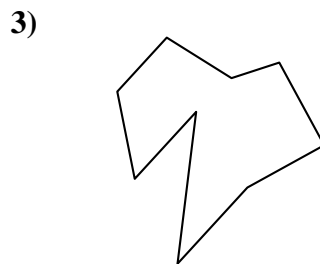
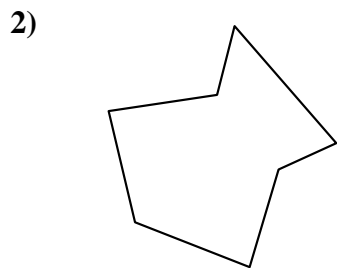
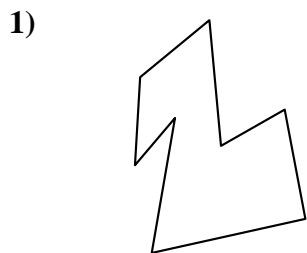




Identify the type of shape shown.

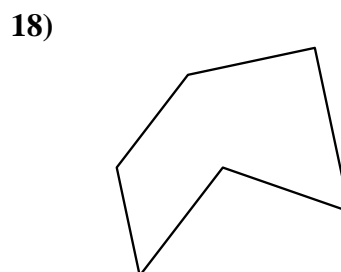
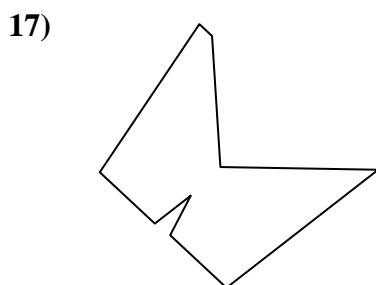

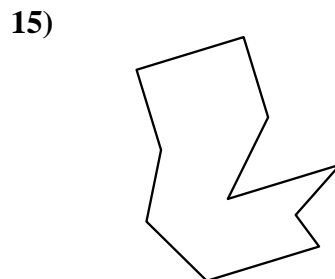
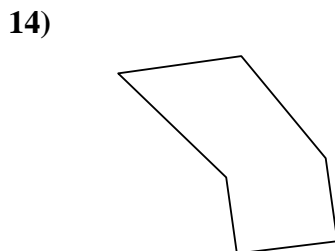
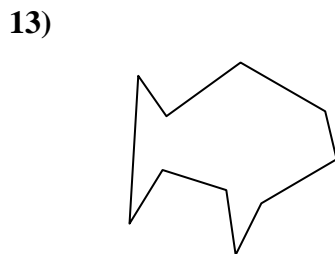
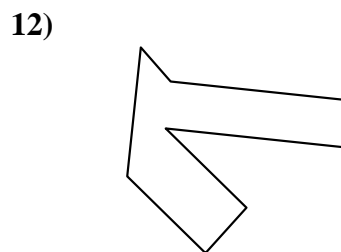
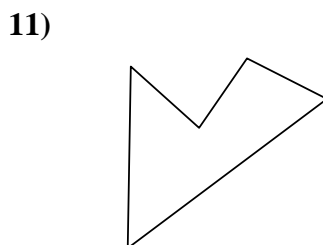
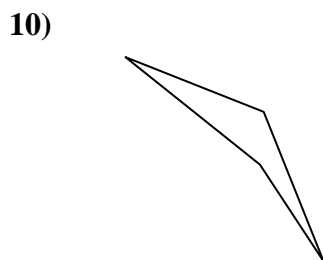
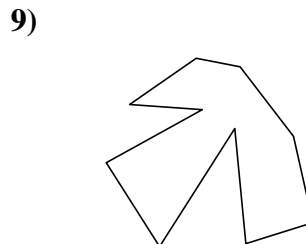
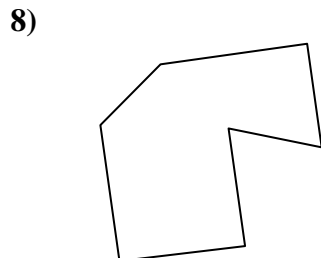
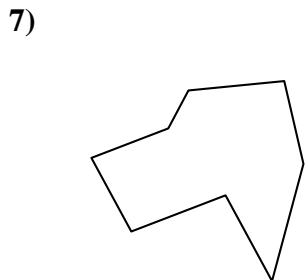


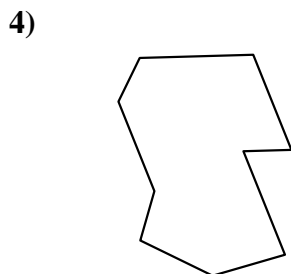

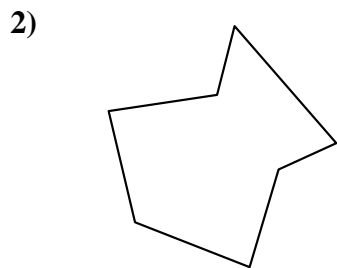
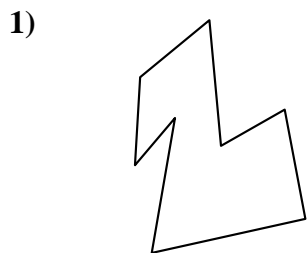
Answers



- 1. \_\_\_\_\_
- 2. \_\_\_\_\_
- 3. \_\_\_\_\_
- 4. \_\_\_\_\_
- 5. \_\_\_\_\_
- 6. \_\_\_\_\_
- 7. \_\_\_\_\_
- 8. \_\_\_\_\_
- 9. \_\_\_\_\_
- 10. \_\_\_\_\_
- 11. \_\_\_\_\_
- 12. \_\_\_\_\_
- 13. \_\_\_\_\_
- 14. \_\_\_\_\_
- 15. \_\_\_\_\_
- 16. \_\_\_\_\_
- 17. \_\_\_\_\_
- 18. \_\_\_\_\_
- 19. \_\_\_\_\_
- 20. \_\_\_\_\_
- 21. \_\_\_\_\_



Identify the type of shape shown.



Answers

1. octagon

2. heptagon

3. nonagon

4. nonagon

5. nonagon

6. hexagon

7. octagon

8. heptagon

9. decagon

10. quadrilateral

11. pentagon

12. octagon

13. decagon

14. hexagon

15. decagon

16. heptagon

17. nonagon

18. hexagon

19. heptagon

20. hexagon

21. quadrilateral