Finding Ratios (visual) Name:

Solve each problem.

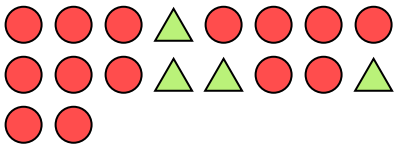

Ex) What is the ratio of triangles to circles?

1)

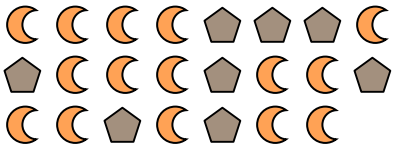

What is the ratio of moons to pentagons?

2)

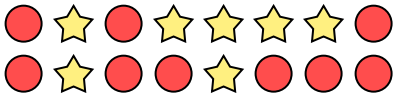

What is the ratio of circles to stars?

3)

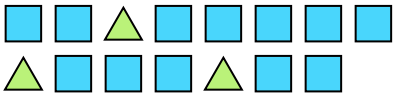

What is the ratio of squares to triangles?

4)

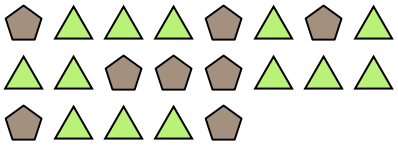

What is the ratio of triangles to pentagons?

5)

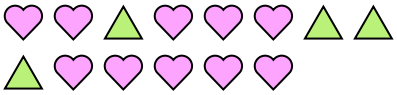

What is the ratio of triangles to hearts?

6)

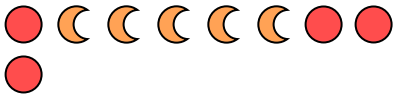

What is the ratio of moons to circles?

7)

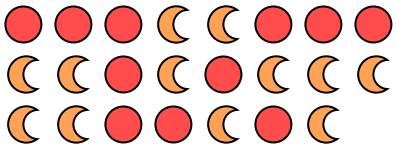

What is the ratio of circles to moons?

8)

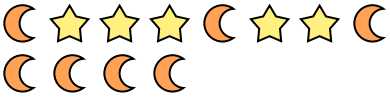

What is the ratio of moons to stars?

9)

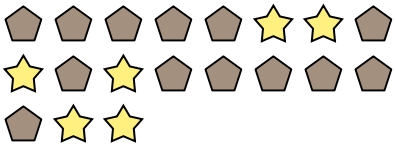

What is the ratio of stars to pentagons?

10)

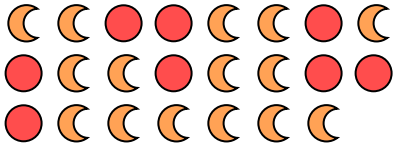

What is the ratio of circles to moons?

11)

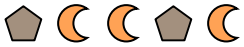

What is the ratio of pentagons to moons?

Answers

Ex. 4:14

1. _____
2. _____
3. _____
4. _____
5. _____
6. _____
7. _____
8. _____
9. _____
10. _____
11. _____

1-10	91	82	73	64	55	45	36	27	18	9
11	0									

Finding Ratios (visual) Name: **Answer Key**

Solve each problem.

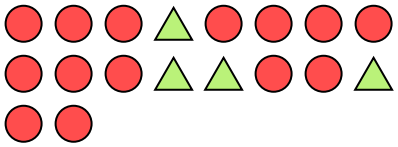

Ex) What is the ratio of triangles to circles?

1)

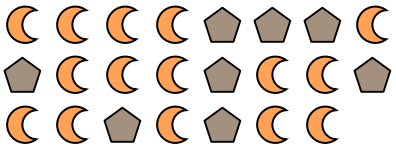

What is the ratio of moons to pentagons?

2)

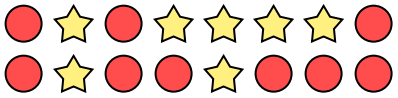

What is the ratio of circles to stars?

3)

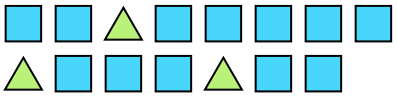

What is the ratio of squares to triangles?

4)

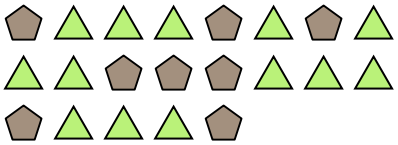

What is the ratio of triangles to pentagons?

5)

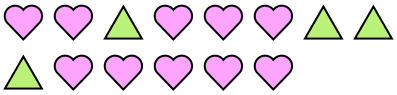

What is the ratio of triangles to hearts?

6)

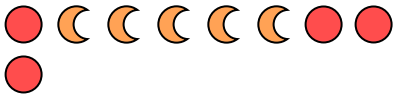

What is the ratio of moons to circles?

7)

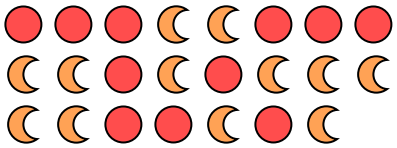

What is the ratio of circles to moons?

8)

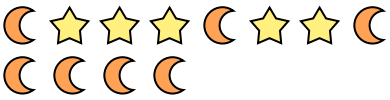

What is the ratio of moons to stars?

9)

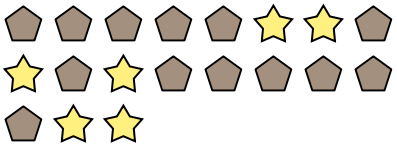

What is the ratio of stars to pentagons?

10)

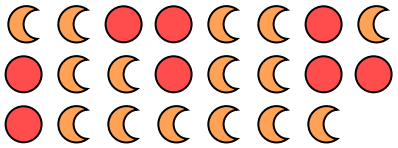

What is the ratio of circles to moons?

11)

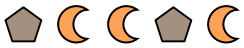

What is the ratio of pentagons to moons?

Answers

Ex.	4:14
1.	15:8
2.	9:7
3.	12:3
4.	13:8
5.	4:10
6.	5:4
7.	11:12
8.	7:5
9.	6:13
10.	8:15
11.	2:3

1-10	91	82	73	64	55	45	36	27	18	9
11	0									