Determine what the value of A means in each problem.

1)

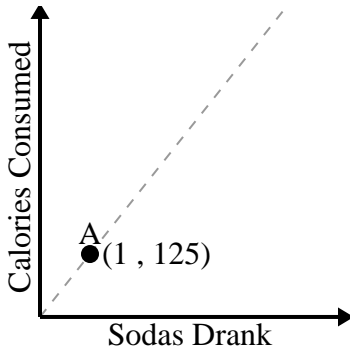

2)

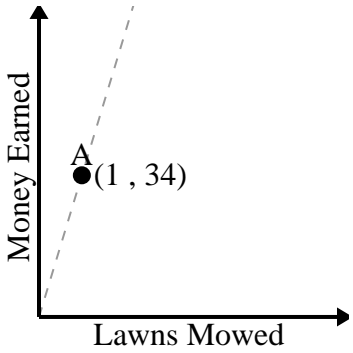

3)

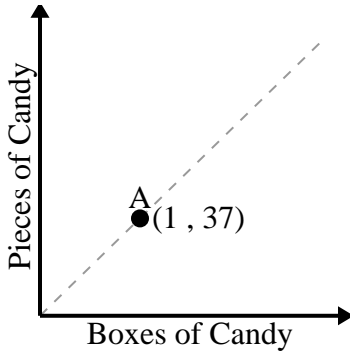

4)

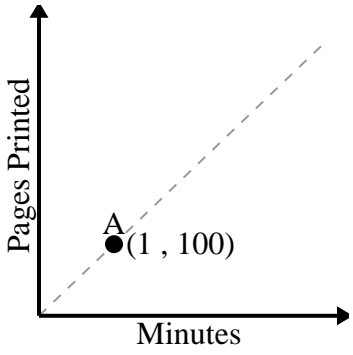

5)

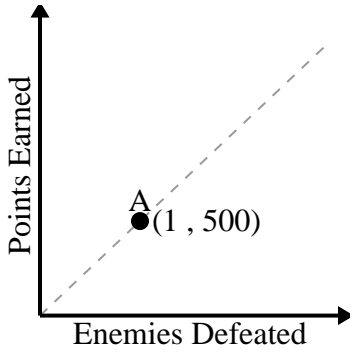

6)

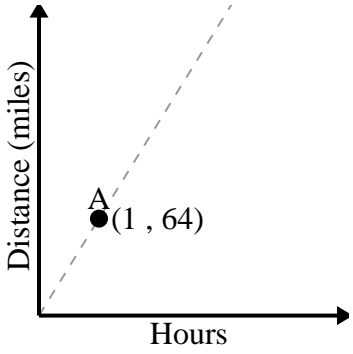

1-6	83	67	50	33	17	0

Determine what the value of A means in each problem.

1)

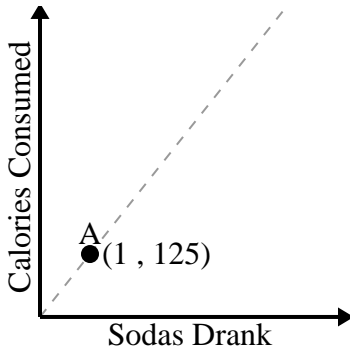

For every soda drank 125 calories are consumed.

2)

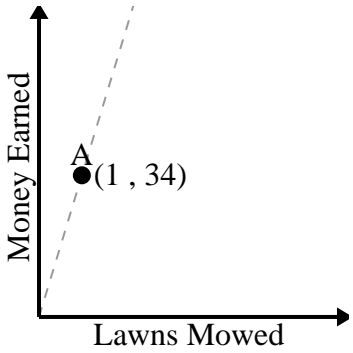

For every lawn mowed $34 are earned.

3)

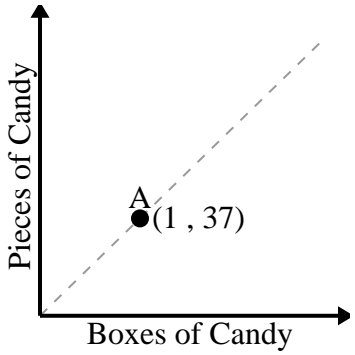

Every box of candy has 37 pieces of candy.

4)

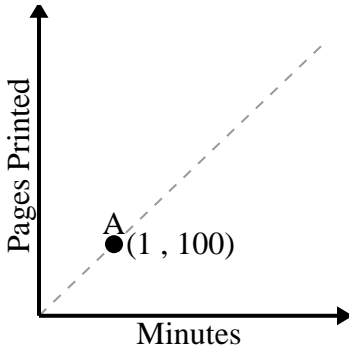

Every minute 100 pages are printed.

5)

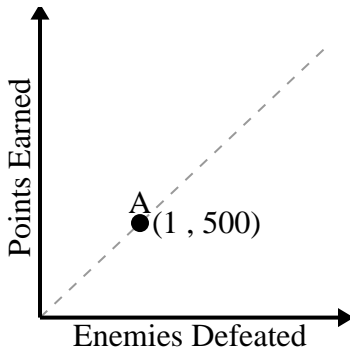

For every enemy defeated 500 points are earned.

6)

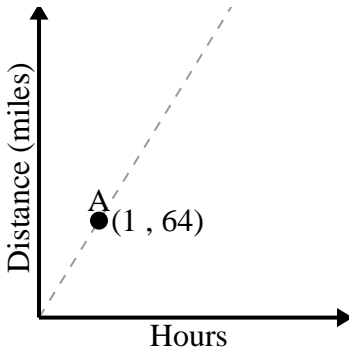

Every hour 64 miles are travelled.

1-6	83	67	50	33	17	0