Finding Percent of a Number (Exact Percentage)

Name:

Solve each problem.

1) 33 is what percent of 132?

2) 374 is what percent of 187?

3) 32 is what percent of 160?

4) 90 is what percent of 120?

5) 3 is what percent of 12?

6) 171 is what percent of 114?

7) 180 is what percent of 144?

8) 6 is what percent of 60?

9) 2 is what percent of 20?

10) 90 is what percent of 180?

11) 31 is what percent of 124?

12) 2 is what percent of 4?

13) 3 is what percent of 60?

14) 72 is what percent of 96?

15) 40 is what percent of 32?

16) 8 is what percent of 40?

17) 106 is what percent of 53?

18) 204 is what percent of 136?

19) 36 is what percent of 180?

20) 27 is what percent of 18?

Answers

1. _____
2. _____
3. _____
4. _____
5. _____
6. _____
7. _____
8. _____
9. _____
10. _____
11. _____
12. _____
13. _____
14. _____
15. _____
16. _____
17. _____
18. _____
19. _____
20. _____

1-10	95	90	85	80	75	70	65	60	55	50
11-20	45	40	35	30	25	20	15	10	5	0

Finding Percent of a Number (Exact Percentage) Name: **Answer Key**

Solve each problem.

1) 33 is what percent of 132?

2) 374 is what percent of 187?

3) 32 is what percent of 160?

4) 90 is what percent of 120?

5) 3 is what percent of 12?

6) 171 is what percent of 114?

7) 180 is what percent of 144?

8) 6 is what percent of 60?

9) 2 is what percent of 20?

10) 90 is what percent of 180?

11) 31 is what percent of 124?

12) 2 is what percent of 4?

13) 3 is what percent of 60?

14) 72 is what percent of 96?

15) 40 is what percent of 32?

16) 8 is what percent of 40?

17) 106 is what percent of 53?

18) 204 is what percent of 136?

19) 36 is what percent of 180?

20) 27 is what percent of 18?

Answers

1. 25
2. 200
3. 20
4. 75
5. 25
6. 150
7. 125
8. 10
9. 10
10. 50
11. 25
12. 50
13. 5
14. 75
15. 125
16. 20
17. 200
18. 150
19. 20
20. 150

1-10	95	90	85	80	75	70	65	60	55	50
11-20	45	40	35	30	25	20	15	10	5	0

Finding Percent of a Number (Exact Percentage)

Name:

Solve each problem.

50	200	25	20
10	75	25	50
125	150	25	10

1) 33 is what percent of 132?

2) 374 is what percent of 187?

3) 32 is what percent of 160?

4) 90 is what percent of 120?

5) 3 is what percent of 12?

6) 171 is what percent of 114?

7) 180 is what percent of 144?

8) 6 is what percent of 60?

9) 2 is what percent of 20?

10) 90 is what percent of 180?

11) 31 is what percent of 124?

12) 2 is what percent of 4?

Answers

1. _____
2. _____
3. _____
4. _____
5. _____
6. _____
7. _____
8. _____
9. _____
10. _____
11. _____
12. _____

1-10	92	83	75	67	58	50	42	33	25	17
11-12	8	0								

Finding Percent of a Number (Exact Percentage)

Name:

Solve each problem.

1) 360 is what percent of 180?

2) 16 is what percent of 80?

3) 35 is what percent of 140?

4) 36 is what percent of 180?

5) 368 is what percent of 184?

6) 47 is what percent of 94?

7) 41 is what percent of 164?

8) 72 is what percent of 96?

9) 16 is what percent of 80?

10) 185 is what percent of 148?

11) 65 is what percent of 52?

12) 132 is what percent of 88?

13) 6 is what percent of 120?

14) 245 is what percent of 196?

15) 10 is what percent of 100?

16) 6 is what percent of 60?

17) 72 is what percent of 144?

18) 24 is what percent of 16?

19) 111 is what percent of 74?

20) 2 is what percent of 40?

Answers

1. _____
2. _____
3. _____
4. _____
5. _____
6. _____
7. _____
8. _____
9. _____
10. _____
11. _____
12. _____
13. _____
14. _____
15. _____
16. _____
17. _____
18. _____
19. _____
20. _____

1-10	95	90	85	80	75	70	65	60	55	50
11-20	45	40	35	30	25	20	15	10	5	0

Finding Percent of a Number (Exact Percentage) Name: **Answer Key**

Solve each problem.

1) 360 is what percent of 180?

2) 16 is what percent of 80?

3) 35 is what percent of 140?

4) 36 is what percent of 180?

5) 368 is what percent of 184?

6) 47 is what percent of 94?

7) 41 is what percent of 164?

8) 72 is what percent of 96?

9) 16 is what percent of 80?

10) 185 is what percent of 148?

11) 65 is what percent of 52?

12) 132 is what percent of 88?

13) 6 is what percent of 120?

14) 245 is what percent of 196?

15) 10 is what percent of 100?

16) 6 is what percent of 60?

17) 72 is what percent of 144?

18) 24 is what percent of 16?

19) 111 is what percent of 74?

20) 2 is what percent of 40?

Answers

1. 200
2. 20
3. 25
4. 20
5. 200
6. 50
7. 25
8. 75
9. 20
10. 125
11. 125
12. 150
13. 5
14. 125
15. 10
16. 10
17. 50
18. 150
19. 150
20. 5

1-10	95	90	85	80	75	70	65	60	55	50
11-20	45	40	35	30	25	20	15	10	5	0

Finding Percent of a Number (Exact Percentage)

Name:

Solve each problem.

200	25	125	75
25	20	20	50
200	150	125	20

1) 360 is what percent of 180?

2) 16 is what percent of 80?

3) 35 is what percent of 140?

4) 36 is what percent of 180?

5) 368 is what percent of 184?

6) 47 is what percent of 94?

7) 41 is what percent of 164?

8) 72 is what percent of 96?

9) 16 is what percent of 80?

10) 185 is what percent of 148?

11) 65 is what percent of 52?

12) 132 is what percent of 88?

Answers

1. _____
2. _____
3. _____
4. _____
5. _____
6. _____
7. _____
8. _____
9. _____
10. _____
11. _____
12. _____

1-10	92	83	75	67	58	50	42	33	25	17
11-12	8	0								

Finding Percent of a Number (Exact Percentage)

Name:

Solve each problem.

1) 190 is what percent of 95?

2) 2 is what percent of 20?

3) 61 is what percent of 122?

4) 13 is what percent of 130?

5) 204 is what percent of 136?

6) 232 is what percent of 116?

7) 39 is what percent of 26?

8) 155 is what percent of 124?

9) 43 is what percent of 172?

10) 12 is what percent of 60?

11) 244 is what percent of 122?

12) 29 is what percent of 116?

13) 41 is what percent of 82?

14) 16 is what percent of 80?

15) 21 is what percent of 28?

16) 2 is what percent of 40?

17) 28 is what percent of 140?

18) 210 is what percent of 168?

19) 235 is what percent of 188?

20) 114 is what percent of 152?

Answers

1. _____
2. _____
3. _____
4. _____
5. _____
6. _____
7. _____
8. _____
9. _____
10. _____
11. _____
12. _____
13. _____
14. _____
15. _____
16. _____
17. _____
18. _____
19. _____
20. _____

1-10	95	90	85	80	75	70	65	60	55	50
11-20	45	40	35	30	25	20	15	10	5	0

Finding Percent of a Number (Exact Percentage) Name: **Answer Key**

Solve each problem.

1) 190 is what percent of 95?

2) 2 is what percent of 20?

3) 61 is what percent of 122?

4) 13 is what percent of 130?

5) 204 is what percent of 136?

6) 232 is what percent of 116?

7) 39 is what percent of 26?

8) 155 is what percent of 124?

9) 43 is what percent of 172?

10) 12 is what percent of 60?

11) 244 is what percent of 122?

12) 29 is what percent of 116?

13) 41 is what percent of 82?

14) 16 is what percent of 80?

15) 21 is what percent of 28?

16) 2 is what percent of 40?

17) 28 is what percent of 140?

18) 210 is what percent of 168?

19) 235 is what percent of 188?

20) 114 is what percent of 152?

Answers

1. 200
2. 10
3. 50
4. 10
5. 150
6. 200
7. 150
8. 125
9. 25
10. 20
11. 200
12. 25
13. 50
14. 20
15. 75
16. 5
17. 20
18. 125
19. 125
20. 75

1-10	95	90	85	80	75	70	65	60	55	50
11-20	45	40	35	30	25	20	15	10	5	0

Finding Percent of a Number (Exact Percentage) Name:

Solve each problem.

200	150	200	50
20	10	10	25
150	25	200	125

1) 190 is what percent of 95?

2) 2 is what percent of 20?

3) 61 is what percent of 122?

4) 13 is what percent of 130?

5) 204 is what percent of 136?

6) 232 is what percent of 116?

7) 39 is what percent of 26?

8) 155 is what percent of 124?

9) 43 is what percent of 172?

10) 12 is what percent of 60?

11) 244 is what percent of 122?

12) 29 is what percent of 116?

Answers

1. _____
2. _____
3. _____
4. _____
5. _____
6. _____
7. _____
8. _____
9. _____
10. _____
11. _____
12. _____

1-10	92	83	75	67	58	50	42	33	25	17
11-12	8	0								

Finding Percent of a Number (Exact Percentage)

Name:

Solve each problem.

1) 15 is what percent of 20?

2) 164 is what percent of 82?

3) 12 is what percent of 60?

4) 1 is what percent of 4?

5) 75 is what percent of 50?

6) 72 is what percent of 96?

7) 3 is what percent of 60?

8) 9 is what percent of 180?

9) 148 is what percent of 74?

10) 27 is what percent of 54?

11) 16 is what percent of 160?

12) 105 is what percent of 70?

13) 12 is what percent of 60?

14) 95 is what percent of 76?

15) 42 is what percent of 56?

16) 1 is what percent of 2?

17) 130 is what percent of 104?

18) 9 is what percent of 36?

19) 26 is what percent of 104?

20) 16 is what percent of 80?

Answers

1. _____
2. _____
3. _____
4. _____
5. _____
6. _____
7. _____
8. _____
9. _____
10. _____
11. _____
12. _____
13. _____
14. _____
15. _____
16. _____
17. _____
18. _____
19. _____
20. _____

1-10	95	90	85	80	75	70	65	60	55	50
11-20	45	40	35	30	25	20	15	10	5	0

Finding Percent of a Number (Exact Percentage) Name: **Answer Key**

Solve each problem.

1) 15 is what percent of 20?

2) 164 is what percent of 82?

3) 12 is what percent of 60?

4) 1 is what percent of 4?

5) 75 is what percent of 50?

6) 72 is what percent of 96?

7) 3 is what percent of 60?

8) 9 is what percent of 180?

9) 148 is what percent of 74?

10) 27 is what percent of 54?

11) 16 is what percent of 160?

12) 105 is what percent of 70?

13) 12 is what percent of 60?

14) 95 is what percent of 76?

15) 42 is what percent of 56?

16) 1 is what percent of 2?

17) 130 is what percent of 104?

18) 9 is what percent of 36?

19) 26 is what percent of 104?

20) 16 is what percent of 80?

Answers

1. 75
2. 200
3. 20
4. 25
5. 150
6. 75
7. 5
8. 5
9. 200
10. 50
11. 10
12. 150
13. 20
14. 125
15. 75
16. 50
17. 125
18. 25
19. 25
20. 20

1-10	95	90	85	80	75	70	65	60	55	50
11-20	45	40	35	30	25	20	15	10	5	0

Finding Percent of a Number (Exact Percentage)

Name:

Solve each problem.

200	5	75	20
5	75	150	200
50	150	10	25

1) 15 is what percent of 20?

2) 164 is what percent of 82?

3) 12 is what percent of 60?

4) 1 is what percent of 4?

5) 75 is what percent of 50?

6) 72 is what percent of 96?

7) 3 is what percent of 60?

8) 9 is what percent of 180?

9) 148 is what percent of 74?

10) 27 is what percent of 54?

11) 16 is what percent of 160?

12) 105 is what percent of 70?

Answers

1. _____
2. _____
3. _____
4. _____
5. _____
6. _____
7. _____
8. _____
9. _____
10. _____
11. _____
12. _____

1-10	92	83	75	67	58	50	42	33	25	17
11-12	8	0								

Finding Percent of a Number (Exact Percentage)

Name:

Solve each problem.

1) 9 is what percent of 180?

2) 183 is what percent of 122?

3) 75 is what percent of 150?

4) 81 is what percent of 108?

5) 9 is what percent of 12?

6) 14 is what percent of 56?

7) 12 is what percent of 120?

8) 20 is what percent of 100?

9) 70 is what percent of 56?

10) 6 is what percent of 120?

11) 190 is what percent of 152?

12) 21 is what percent of 14?

13) 19 is what percent of 76?

14) 320 is what percent of 160?

15) 10 is what percent of 100?

16) 15 is what percent of 150?

17) 170 is what percent of 136?

18) 43 is what percent of 172?

19) 34 is what percent of 17?

20) 90 is what percent of 60?

Answers

1. _____
2. _____
3. _____
4. _____
5. _____
6. _____
7. _____
8. _____
9. _____
10. _____
11. _____
12. _____
13. _____
14. _____
15. _____
16. _____
17. _____
18. _____
19. _____
20. _____

1-10	95	90	85	80	75	70	65	60	55	50
11-20	45	40	35	30	25	20	15	10	5	0

Finding Percent of a Number (Exact Percentage) Name: **Answer Key**

Solve each problem.

1) 9 is what percent of 180?

2) 183 is what percent of 122?

3) 75 is what percent of 150?

4) 81 is what percent of 108?

5) 9 is what percent of 12?

6) 14 is what percent of 56?

7) 12 is what percent of 120?

8) 20 is what percent of 100?

9) 70 is what percent of 56?

10) 6 is what percent of 120?

11) 190 is what percent of 152?

12) 21 is what percent of 14?

13) 19 is what percent of 76?

14) 320 is what percent of 160?

15) 10 is what percent of 100?

16) 15 is what percent of 150?

17) 170 is what percent of 136?

18) 43 is what percent of 172?

19) 34 is what percent of 17?

20) 90 is what percent of 60?

Answers

1. 5
2. 150
3. 50
4. 75
5. 75
6. 25
7. 10
8. 20
9. 125
10. 5
11. 125
12. 150
13. 25
14. 200
15. 10
16. 10
17. 125
18. 25
19. 200
20. 150

1-10	95	90	85	80	75	70	65	60	55	50
11-20	45	40	35	30	25	20	15	10	5	0

Finding Percent of a Number (Exact Percentage)

Name:

Solve each problem.

75	10	75	150
125	125	25	20
5	50	150	5

1) 9 is what percent of 180?

2) 183 is what percent of 122?

3) 75 is what percent of 150?

4) 81 is what percent of 108?

5) 9 is what percent of 12?

6) 14 is what percent of 56?

7) 12 is what percent of 120?

8) 20 is what percent of 100?

9) 70 is what percent of 56?

10) 6 is what percent of 120?

11) 190 is what percent of 152?

12) 21 is what percent of 14?

Answers

1. _____
2. _____
3. _____
4. _____
5. _____
6. _____
7. _____
8. _____
9. _____
10. _____
11. _____
12. _____

1-10	92	83	75	67	58	50	42	33	25	17
11-12	8	0								

Finding Percent of a Number (Exact Percentage)

Name:

Solve each problem.

1) 138 is what percent of 92?

2) 84 is what percent of 168?

3) 8 is what percent of 80?

4) 14 is what percent of 140?

5) 99 is what percent of 132?

6) 105 is what percent of 140?

7) 8 is what percent of 160?

8) 70 is what percent of 140?

9) 2 is what percent of 40?

10) 78 is what percent of 104?

11) 190 is what percent of 152?

12) 20 is what percent of 100?

13) 354 is what percent of 177?

14) 248 is what percent of 124?

15) 238 is what percent of 119?

16) 11 is what percent of 44?

17) 9 is what percent of 6?

18) 96 is what percent of 192?

19) 75 is what percent of 60?

20) 32 is what percent of 160?

Answers

1. _____
2. _____
3. _____
4. _____
5. _____
6. _____
7. _____
8. _____
9. _____
10. _____
11. _____
12. _____
13. _____
14. _____
15. _____
16. _____
17. _____
18. _____
19. _____
20. _____

1-10	95	90	85	80	75	70	65	60	55	50
11-20	45	40	35	30	25	20	15	10	5	0

Finding Percent of a Number (Exact Percentage) Name: **Answer Key**

Solve each problem.

1) 138 is what percent of 92?

2) 84 is what percent of 168?

3) 8 is what percent of 80?

4) 14 is what percent of 140?

5) 99 is what percent of 132?

6) 105 is what percent of 140?

7) 8 is what percent of 160?

8) 70 is what percent of 140?

9) 2 is what percent of 40?

10) 78 is what percent of 104?

11) 190 is what percent of 152?

12) 20 is what percent of 100?

13) 354 is what percent of 177?

14) 248 is what percent of 124?

15) 238 is what percent of 119?

16) 11 is what percent of 44?

17) 9 is what percent of 6?

18) 96 is what percent of 192?

19) 75 is what percent of 60?

20) 32 is what percent of 160?

Answers

1. **150**
2. **50**
3. **10**
4. **10**
5. **75**
6. **75**
7. **5**
8. **50**
9. **5**
10. **75**
11. **125**
12. **20**
13. **200**
14. **200**
15. **200**
16. **25**
17. **150**
18. **50**
19. **125**
20. **20**

1-10	95	90	85	80	75	70	65	60	55	50
11-20	45	40	35	30	25	20	15	10	5	0

Finding Percent of a Number (Exact Percentage)

Name:

Solve each problem.

75	150	10	75
20	125	50	5
10	50	5	75

1) 138 is what percent of 92?

2) 84 is what percent of 168?

3) 8 is what percent of 80?

4) 14 is what percent of 140?

5) 99 is what percent of 132?

6) 105 is what percent of 140?

7) 8 is what percent of 160?

8) 70 is what percent of 140?

9) 2 is what percent of 40?

10) 78 is what percent of 104?

11) 190 is what percent of 152?

12) 20 is what percent of 100?

Answers

1. _____
2. _____
3. _____
4. _____
5. _____
6. _____
7. _____
8. _____
9. _____
10. _____
11. _____
12. _____

1-10	92	83	75	67	58	50	42	33	25	17
11-12	8	0								

Finding Percent of a Number (Exact Percentage)

Name:

Solve each problem.

1) 9 is what percent of 12?

2) 20 is what percent of 100?

3) 45 is what percent of 60?

4) 28 is what percent of 140?

5) 175 is what percent of 140?

6) 32 is what percent of 160?

7) 97 is what percent of 194?

8) 5 is what percent of 20?

9) 276 is what percent of 184?

10) 240 is what percent of 160?

11) 2 is what percent of 40?

12) 180 is what percent of 144?

13) 13 is what percent of 130?

14) 17 is what percent of 68?

15) 22 is what percent of 88?

16) 67 is what percent of 134?

17) 33 is what percent of 22?

18) 16 is what percent of 8?

19) 17 is what percent of 34?

20) 45 is what percent of 36?

Answers

1. _____
2. _____
3. _____
4. _____
5. _____
6. _____
7. _____
8. _____
9. _____
10. _____
11. _____
12. _____
13. _____
14. _____
15. _____
16. _____
17. _____
18. _____
19. _____
20. _____

1-10	95	90	85	80	75	70	65	60	55	50
11-20	45	40	35	30	25	20	15	10	5	0

Finding Percent of a Number (Exact Percentage) Name: **Answer Key**

Solve each problem.

1) 9 is what percent of 12?

2) 20 is what percent of 100?

3) 45 is what percent of 60?

4) 28 is what percent of 140?

5) 175 is what percent of 140?

6) 32 is what percent of 160?

7) 97 is what percent of 194?

8) 5 is what percent of 20?

9) 276 is what percent of 184?

10) 240 is what percent of 160?

11) 2 is what percent of 40?

12) 180 is what percent of 144?

13) 13 is what percent of 130?

14) 17 is what percent of 68?

15) 22 is what percent of 88?

16) 67 is what percent of 134?

17) 33 is what percent of 22?

18) 16 is what percent of 8?

19) 17 is what percent of 34?

20) 45 is what percent of 36?

Answers

1. 75
2. 20
3. 75
4. 20
5. 125
6. 20
7. 50
8. 25
9. 150
10. 150
11. 5
12. 125
13. 10
14. 25
15. 25
16. 50
17. 150
18. 200
19. 50
20. 125

1-10	95	90	85	80	75	70	65	60	55	50
11-20	45	40	35	30	25	20	15	10	5	0

Finding Percent of a Number (Exact Percentage) Name:

Solve each problem.

5	20	150	50
150	20	25	125
125	75	75	20

1) 9 is what percent of 12?

2) 20 is what percent of 100?

3) 45 is what percent of 60?

4) 28 is what percent of 140?

5) 175 is what percent of 140?

6) 32 is what percent of 160?

7) 97 is what percent of 194?

8) 5 is what percent of 20?

9) 276 is what percent of 184?

10) 240 is what percent of 160?

11) 2 is what percent of 40?

12) 180 is what percent of 144?

Answers

1. _____
2. _____
3. _____
4. _____
5. _____
6. _____
7. _____
8. _____
9. _____
10. _____
11. _____
12. _____

1-10	92	83	75	67	58	50	42	33	25	17
11-12	8	0								

Finding Percent of a Number (Exact Percentage)

Name:

Solve each problem.

1) 400 is what percent of 200?

2) 14 is what percent of 28?

3) 12 is what percent of 48?

4) 1 is what percent of 20?

5) 4 is what percent of 20?

6) 111 is what percent of 148?

7) 93 is what percent of 124?

8) 150 is what percent of 120?

9) 27 is what percent of 18?

10) 45 is what percent of 36?

11) 1 is what percent of 20?

12) 117 is what percent of 156?

13) 138 is what percent of 92?

14) 90 is what percent of 180?

15) 8 is what percent of 80?

16) 40 is what percent of 200?

17) 36 is what percent of 180?

18) 14 is what percent of 7?

19) 280 is what percent of 140?

20) 192 is what percent of 128?

Answers

1. _____
2. _____
3. _____
4. _____
5. _____
6. _____
7. _____
8. _____
9. _____
10. _____
11. _____
12. _____
13. _____
14. _____
15. _____
16. _____
17. _____
18. _____
19. _____
20. _____

1-10	95	90	85	80	75	70	65	60	55	50
11-20	45	40	35	30	25	20	15	10	5	0

Finding Percent of a Number (Exact Percentage) Name: **Answer Key**

Solve each problem.

1) 400 is what percent of 200?

2) 14 is what percent of 28?

3) 12 is what percent of 48?

4) 1 is what percent of 20?

5) 4 is what percent of 20?

6) 111 is what percent of 148?

7) 93 is what percent of 124?

8) 150 is what percent of 120?

9) 27 is what percent of 18?

10) 45 is what percent of 36?

11) 1 is what percent of 20?

12) 117 is what percent of 156?

13) 138 is what percent of 92?

14) 90 is what percent of 180?

15) 8 is what percent of 80?

16) 40 is what percent of 200?

17) 36 is what percent of 180?

18) 14 is what percent of 7?

19) 280 is what percent of 140?

20) 192 is what percent of 128?

Answers

1. 200
2. 50
3. 25
4. 5
5. 20
6. 75
7. 75
8. 125
9. 150
10. 125
11. 5
12. 75
13. 150
14. 50
15. 10
16. 20
17. 20
18. 200
19. 200
20. 150

1-10	95	90	85	80	75	70	65	60	55	50
11-20	45	40	35	30	25	20	15	10	5	0

Finding Percent of a Number (Exact Percentage)

Name:

Solve each problem.

75	75	200	5
150	125	25	125
50	75	20	5

1) 400 is what percent of 200?

2) 14 is what percent of 28?

3) 12 is what percent of 48?

4) 1 is what percent of 20?

5) 4 is what percent of 20?

6) 111 is what percent of 148?

7) 93 is what percent of 124?

8) 150 is what percent of 120?

9) 27 is what percent of 18?

10) 45 is what percent of 36?

11) 1 is what percent of 20?

12) 117 is what percent of 156?

Answers

1. _____
2. _____
3. _____
4. _____
5. _____
6. _____
7. _____
8. _____
9. _____
10. _____
11. _____
12. _____

1-10	92	83	75	67	58	50	42	33	25	17
11-12	8	0								

Finding Percent of a Number (Exact Percentage)

Name:

Solve each problem.

1) 8 is what percent of 80?

2) 23 is what percent of 46?

3) 5 is what percent of 100?

4) 230 is what percent of 184?

5) 2 is what percent of 4?

6) 106 is what percent of 53?

7) 278 is what percent of 139?

8) 70 is what percent of 56?

9) 8 is what percent of 160?

10) 23 is what percent of 92?

11) 87 is what percent of 116?

12) 62 is what percent of 124?

13) 32 is what percent of 160?

14) 16 is what percent of 80?

15) 69 is what percent of 92?

16) 84 is what percent of 112?

17) 15 is what percent of 60?

18) 19 is what percent of 190?

19) 40 is what percent of 32?

20) 5 is what percent of 50?

Answers

1. _____
2. _____
3. _____
4. _____
5. _____
6. _____
7. _____
8. _____
9. _____
10. _____
11. _____
12. _____
13. _____
14. _____
15. _____
16. _____
17. _____
18. _____
19. _____
20. _____

1-10	95	90	85	80	75	70	65	60	55	50
11-20	45	40	35	30	25	20	15	10	5	0

Finding Percent of a Number (Exact Percentage) Name: **Answer Key**

Solve each problem.

1) 8 is what percent of 80?

2) 23 is what percent of 46?

3) 5 is what percent of 100?

4) 230 is what percent of 184?

5) 2 is what percent of 4?

6) 106 is what percent of 53?

7) 278 is what percent of 139?

8) 70 is what percent of 56?

9) 8 is what percent of 160?

10) 23 is what percent of 92?

11) 87 is what percent of 116?

12) 62 is what percent of 124?

13) 32 is what percent of 160?

14) 16 is what percent of 80?

15) 69 is what percent of 92?

16) 84 is what percent of 112?

17) 15 is what percent of 60?

18) 19 is what percent of 190?

19) 40 is what percent of 32?

20) 5 is what percent of 50?

Answers

1. 10
2. 50
3. 5
4. 125
5. 50
6. 200
7. 200
8. 125
9. 5
10. 25
11. 75
12. 50
13. 20
14. 20
15. 75
16. 75
17. 25
18. 10
19. 125
20. 10

1-10	95	90	85	80	75	70	65	60	55	50
11-20	45	40	35	30	25	20	15	10	5	0

Finding Percent of a Number (Exact Percentage) Name:

Solve each problem.

10	50	50	125
125	25	50	5
5	200	200	75

1) 8 is what percent of 80?

2) 23 is what percent of 46?

3) 5 is what percent of 100?

4) 230 is what percent of 184?

5) 2 is what percent of 4?

6) 106 is what percent of 53?

7) 278 is what percent of 139?

8) 70 is what percent of 56?

9) 8 is what percent of 160?

10) 23 is what percent of 92?

11) 87 is what percent of 116?

12) 62 is what percent of 124?

Answers

1. _____
2. _____
3. _____
4. _____
5. _____
6. _____
7. _____
8. _____
9. _____
10. _____
11. _____
12. _____

1-10	92	83	75	67	58	50	42	33	25	17
11-12	8	0								

Finding Percent of a Number (Exact Percentage)

Name:

Solve each problem.

1) 48 is what percent of 96?

2) 35 is what percent of 140?

3) 1 is what percent of 20?

4) 17 is what percent of 68?

5) 155 is what percent of 124?

6) 20 is what percent of 16?

7) 4 is what percent of 80?

8) 64 is what percent of 32?

9) 3 is what percent of 30?

10) 6 is what percent of 24?

11) 95 is what percent of 190?

12) 3 is what percent of 30?

13) 60 is what percent of 40?

14) 240 is what percent of 192?

15) 374 is what percent of 187?

16) 60 is what percent of 80?

17) 24 is what percent of 120?

18) 36 is what percent of 24?

19) 352 is what percent of 176?

20) 32 is what percent of 160?

Answers

1. _____
2. _____
3. _____
4. _____
5. _____
6. _____
7. _____
8. _____
9. _____
10. _____
11. _____
12. _____
13. _____
14. _____
15. _____
16. _____
17. _____
18. _____
19. _____
20. _____

1-10	95	90	85	80	75	70	65	60	55	50
11-20	45	40	35	30	25	20	15	10	5	0

Finding Percent of a Number (Exact Percentage) Name: **Answer Key**

Solve each problem.

1) 48 is what percent of 96?

2) 35 is what percent of 140?

3) 1 is what percent of 20?

4) 17 is what percent of 68?

5) 155 is what percent of 124?

6) 20 is what percent of 16?

7) 4 is what percent of 80?

8) 64 is what percent of 32?

9) 3 is what percent of 30?

10) 6 is what percent of 24?

11) 95 is what percent of 190?

12) 3 is what percent of 30?

13) 60 is what percent of 40?

14) 240 is what percent of 192?

15) 374 is what percent of 187?

16) 60 is what percent of 80?

17) 24 is what percent of 120?

18) 36 is what percent of 24?

19) 352 is what percent of 176?

20) 32 is what percent of 160?

Answers

1. 50
2. 25
3. 5
4. 25
5. 125
6. 125
7. 5
8. 200
9. 10
10. 25
11. 50
12. 10
13. 150
14. 125
15. 200
16. 75
17. 20
18. 150
19. 200
20. 20

1-10	95	90	85	80	75	70	65	60	55	50
11-20	45	40	35	30	25	20	15	10	5	0

Finding Percent of a Number (Exact Percentage) Name:

Solve each problem.

25	200	10	125
25	5	25	50
5	50	10	125

1) 48 is what percent of 96?

2) 35 is what percent of 140?

3) 1 is what percent of 20?

4) 17 is what percent of 68?

5) 155 is what percent of 124?

6) 20 is what percent of 16?

7) 4 is what percent of 80?

8) 64 is what percent of 32?

9) 3 is what percent of 30?

10) 6 is what percent of 24?

11) 95 is what percent of 190?

12) 3 is what percent of 30?

Answers

1. _____
2. _____
3. _____
4. _____
5. _____
6. _____
7. _____
8. _____
9. _____
10. _____
11. _____
12. _____

1-10	92	83	75	67	58	50	42	33	25	17
11-12	8	0								