Identifying Change Visually

Name:

Solve each problem.

Answers

1. _____
2. _____
3. _____

1) At the book fair Adam spent $6.83 buying books. He gave the cashier a twenty dollar bill. How much change should he get back?

A. 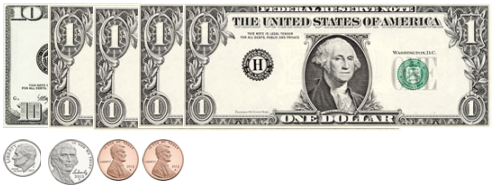

B. 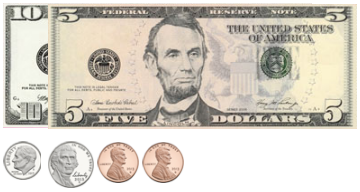

C. 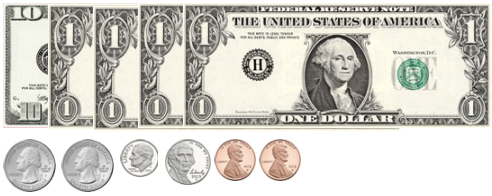

D. 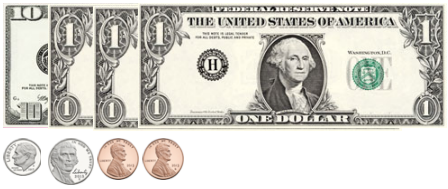

2) Robin bought a new board game for $2.78. She gave the cashier a ten dollar bill. How much change should she get back?

A. 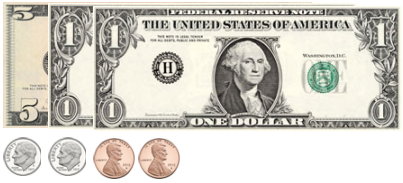

B. 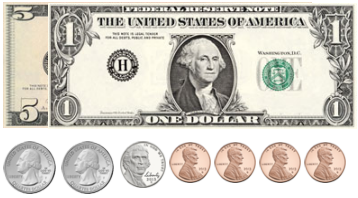

C. 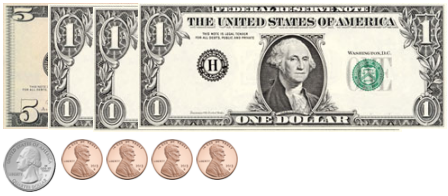

D. 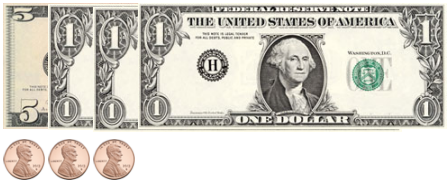

3) Rachel spent $10.55 on a movie ticket. She gave the cashier a twenty dollar bill. How much change should she get back?

A. 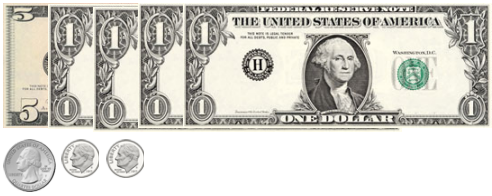

B. 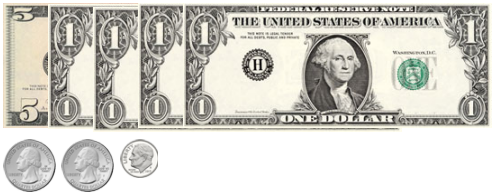

C. 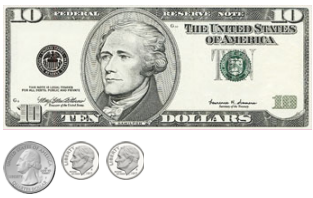

D. 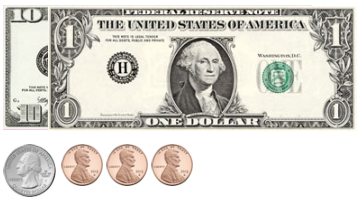

Solve each problem.

1) At the book fair Adam spent $6.83 buying books. He gave the cashier a twenty dollar bill. How much change should he get back?

A. 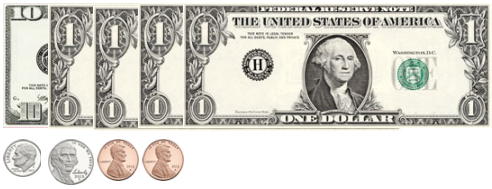

B. 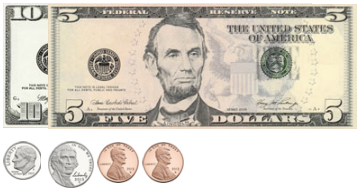

C. 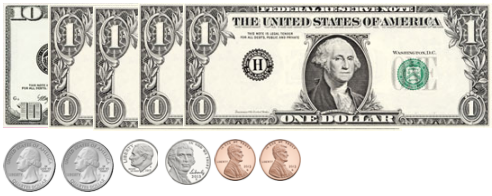

D. 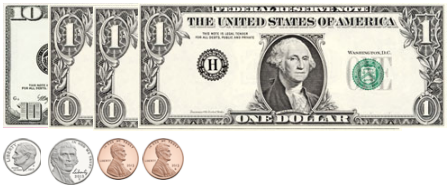

2) Robin bought a new board game for $2.78. She gave the cashier a ten dollar bill. How much change should she get back?

A. 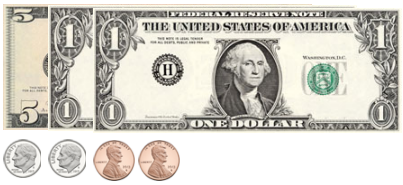

B. 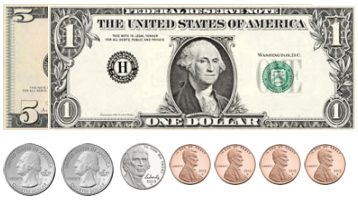

C. 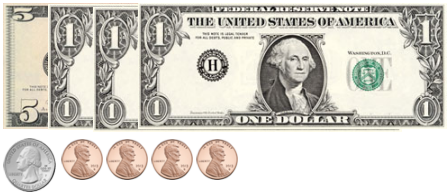

D. 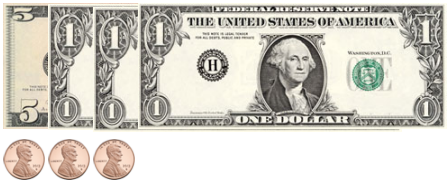

3) Rachel spent $10.55 on a movie ticket. She gave the cashier a twenty dollar bill. How much change should she get back?

A. 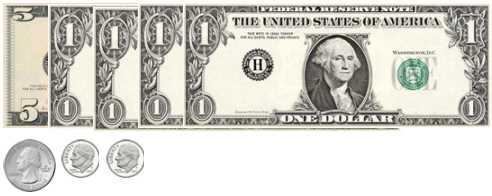

B. 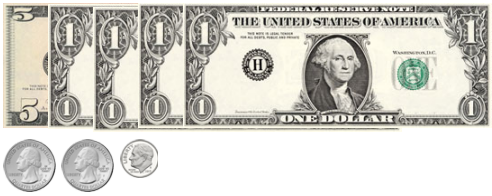

C. 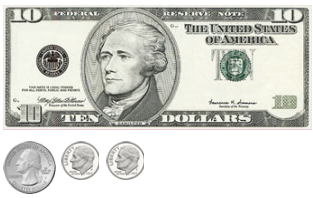

D. 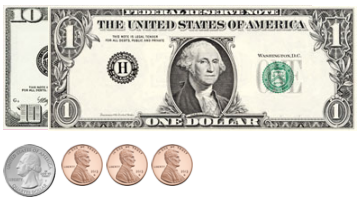

Answers

1. D
2. A
3. A

1-3	67	33	0