Estimating Distance (American) Name:

Determine which letter best represents the length / height.

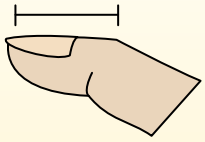

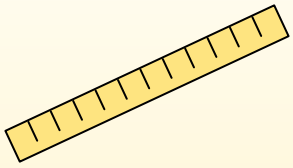

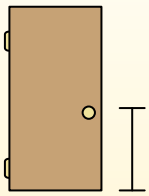

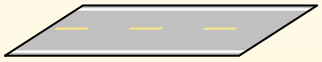

Inch (in)	Foot (ft)	Yard (yd)	Mile (mi)
An inch is about the distance of the last joint of your finger.	A foot is 12 inches. The length of a ruler.	1 yard is the same as 3 feet. From the floor to a door knob is about 1 yard.	A mile is 5,280 feet. Most major roads are at least a mile long.

1)

Flash Drive
A. 2 feet
B. 6 inches
C. 2 inches
D. 11 inches

2)

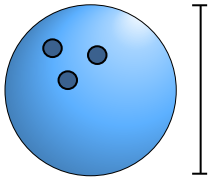

Bowling Ball Height
A. 1 yard
B. 4 inches
C. 10 feet
D. 10 inches

3)

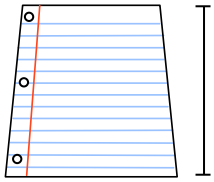

Notebook Paper
A. 2 feet
B. 1 yard
C. 6 inches
D. 11 inches

4)

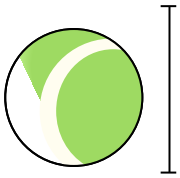

Tennis Ball
A. 3 inches
B. 2 feet
C. 7 inches
D. 1 foot

5)

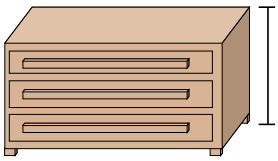

Dresser
A. 12 inches
B. 18 inches
C. 3 yards
D. 3 feet

6)

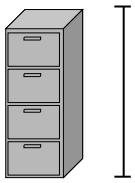

FileCabinet
A. 5 feet
B. 11 inches
C. 2 feet
D. 1 foot

7)

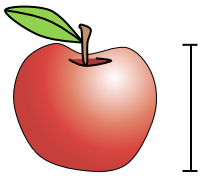

Apple Height
A. 2 feet
B. 1 inch
C. 1 yard
D. 4 inches

8)

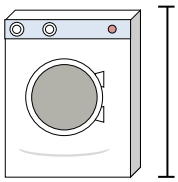

WashingMachine
A. 3 feet
B. 4 inches
C. 2 yards
D. 1 foot

9)

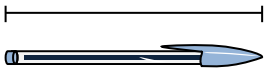

Pen
A. 12 inches
B. 1 foot
C. 5 yards
D. 5 inches

Answers

1. _____
2. _____
3. _____
4. _____
5. _____
6. _____
7. _____
8. _____
9. _____

Estimating Distance (American) Name: **Answer Key**

Determine which letter best represents the length / height.

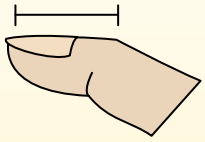

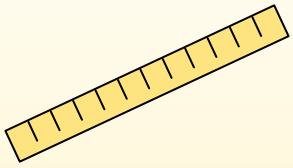

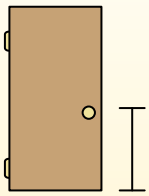

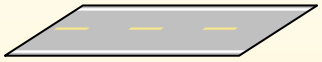

Inch (in)	Foot (ft)	Yard (yd)	Mile (mi)
An inch is about the distance of the last joint of your finger.	A foot is 12 inches. The length of a ruler.	1 yard is the same as 3 feet. From the floor to a door knob is about 1 yard.	A mile is 5,280 feet. Most major roads are at least a mile long.

1)

Flash Drive
A. 2 feet
B. 6 inches
C. 2 inches
D. 11 inches

2)

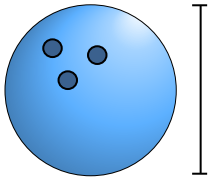

Bowling Ball Height
A. 1 yard
B. 4 inches
C. 10 feet
D. 10 inches

3)

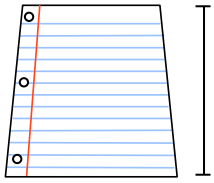

Notebook Paper
A. 2 feet
B. 1 yard
C. 6 inches
D. 11 inches

4)

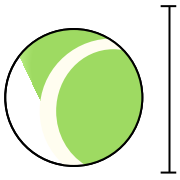

Tennis Ball
A. 3 inches
B. 2 feet
C. 7 inches
D. 1 foot

5)

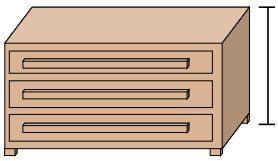

Dresser
A. 12 inches
B. 18 inches
C. 3 yards
D. 3 feet

6)

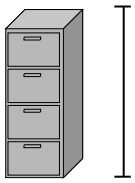

FileCabinet
A. 5 feet
B. 11 inches
C. 2 feet
D. 1 foot

7)

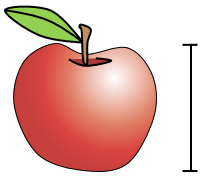

Apple Height
A. 2 feet
B. 1 inch
C. 1 yard
D. 4 inches

8)

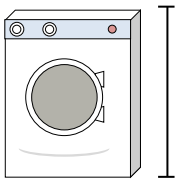

WashingMachine
A. 3 feet
B. 4 inches
C. 2 yards
D. 1 foot

9)

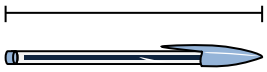

Pen
A. 12 inches
B. 1 foot
C. 5 yards
D. 5 inches

Answers

1. C
2. D
3. D
4. A
5. D
6. A
7. D
8. A
9. D

1-9	89	78	67	56	44	33	22	11	0