Interpreting Line Plots

Name:

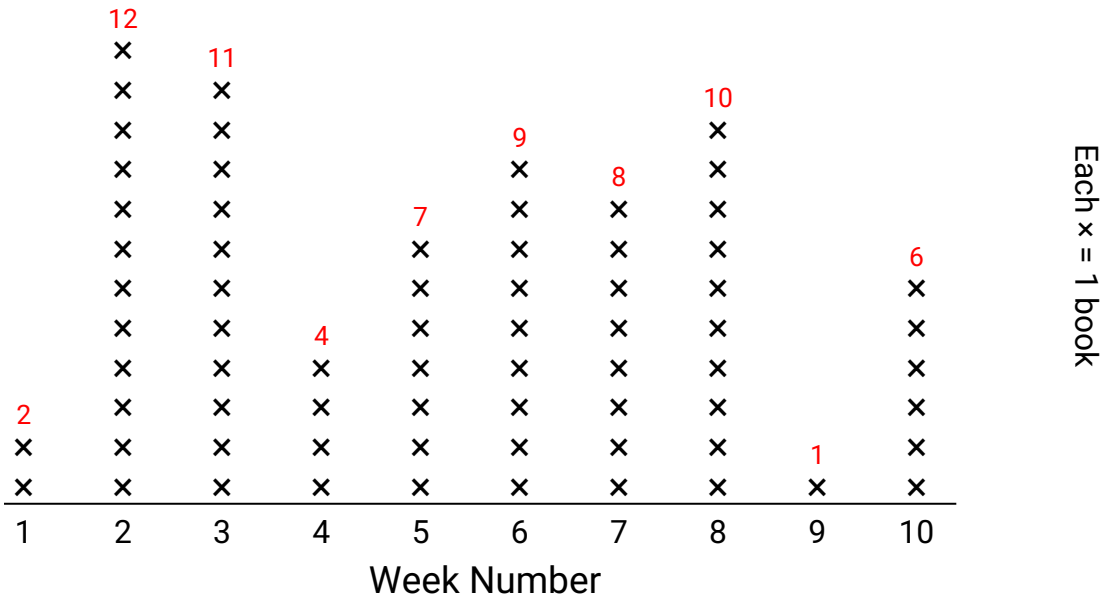

Use the line plots to answer each question.

1)

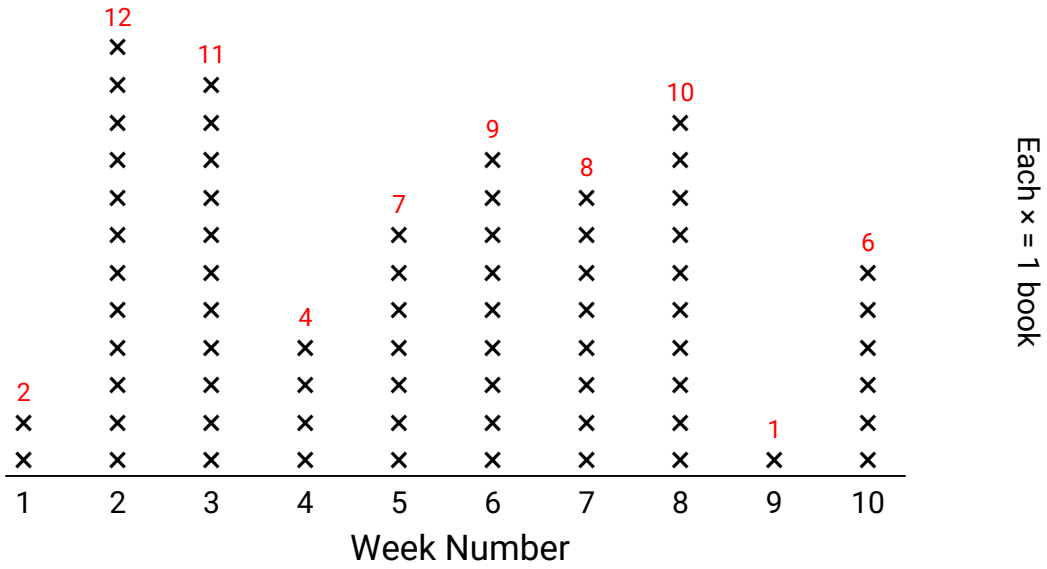

What is the combined number of books she read on week 6 and week 7?

2)

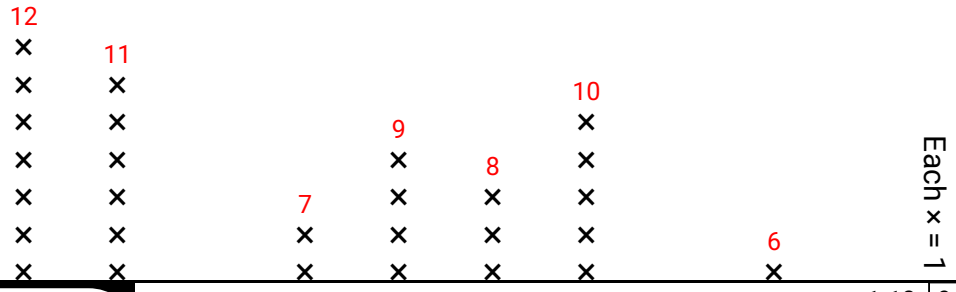

She read the most books on which week?

Answers

1. _____
2. _____
3. _____
4. _____
5. _____
6. _____
7. _____
8. _____
9. _____
10. _____
11. _____

1-10	91	82	73	64	55	45	36	27	18	9
11	0									

Interpreting Line Plots

Name: **Answer Key**

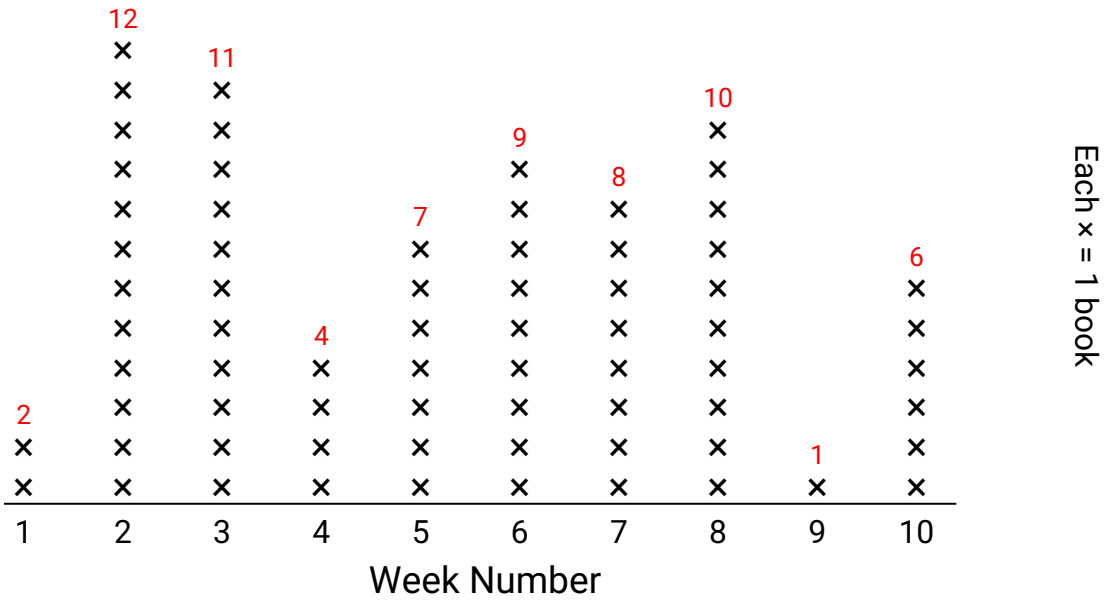

Use the line plots to answer each question.

1)

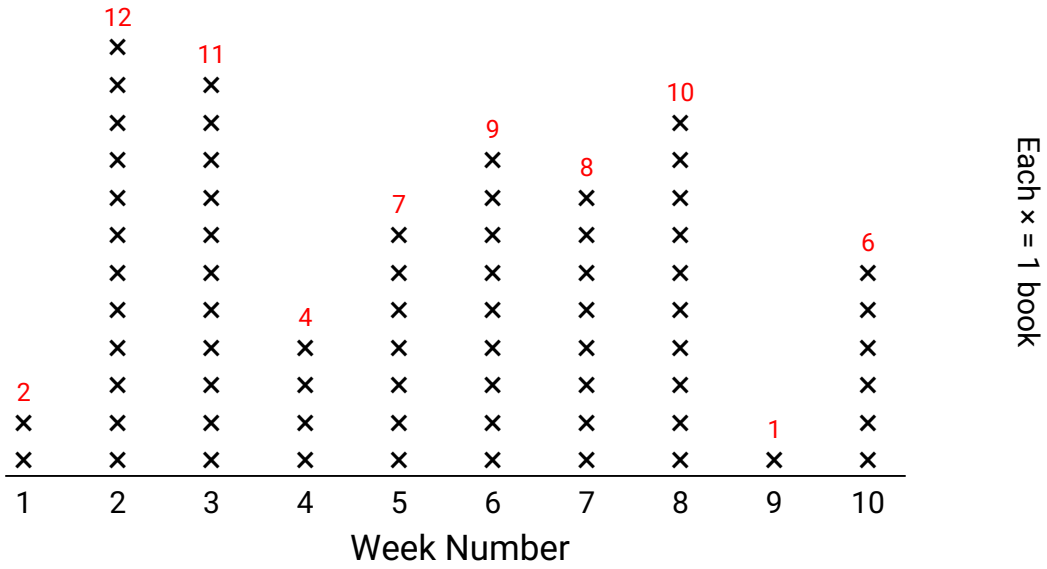

What is the combined number of books she read on week 6 and week 7?

2)

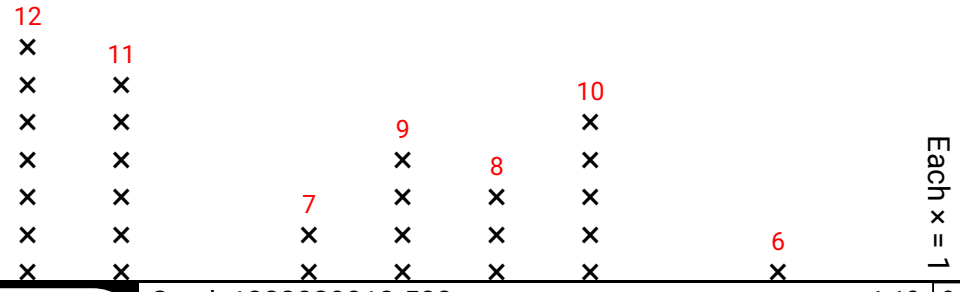

She read the most books on which week?

Answers

1. 17
2. 2
3. 7
4. 5
5. 9
6. 7
7. 6
8. 7
9. 2,3,5,6,7,8,10
10. 4
11. 10

1-10	91	82	73	64	55	45	36	27	18	9
11	0									