Determine which statements about the graph are true.

Answers

1. _____

2. _____

3. _____

1)

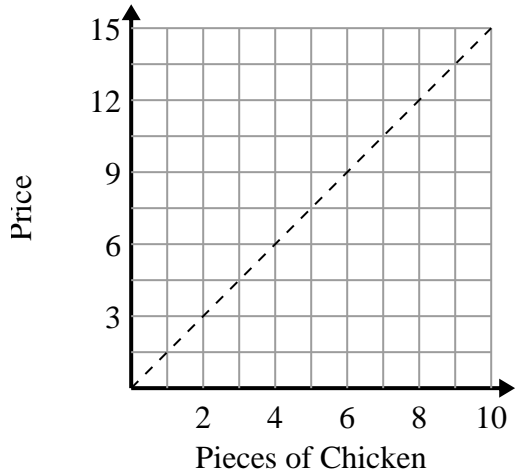

A. The point (5 , 7.5) shows that 5 pieces of chicken will cost $7.5.

B. The point (1 , 1.5) shows that with $1.5 you can buy 1 piece of chicken.

C. The point (10.5 , 7) shows that 7 pieces of chicken will cost $10.5.

D. The point (9 , 13.5) shows that 9 pieces of chicken will cost $13.5.

2)

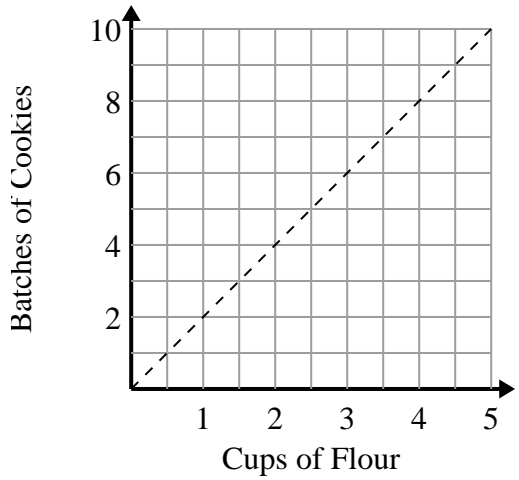

A. The point (1 , 0.5) shows that 0.5 cup of flour will make 1 batch of cookies.

B. The point (4 , 2) shows that 4 batches of cookies require 2 cups of flour.

C. The point (3 , 1.5) shows that 3 batches of cookies require 1.5 cups of flour.

D. The point (2.5 , 5) shows that 5 batches of cookies require 2.5 cups of flour.

3)

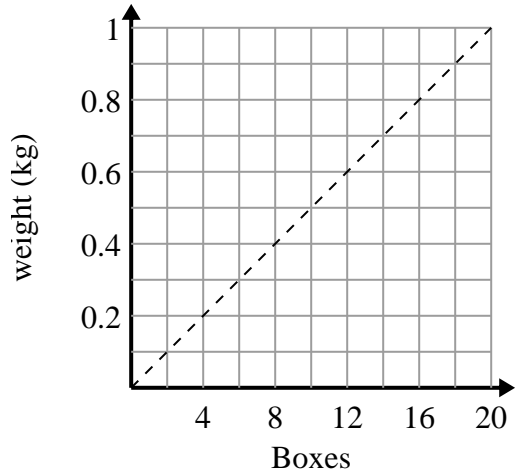

A. The point (12 , 0.6) shows that 0.6 kilograms is the weight of 12 boxes.

B. The point (0.2 , 4) shows that 0.2 kilograms is the weight of 4 boxes.

C. The point (14 , 0.7) shows that 14 boxes weigh 0.7 kilograms.

D. The point (2 , 0.1) shows that 2 boxes weigh 0.1 kilograms.

1-3 | 67 | 33 | 0

Determine which statements about the graph are true.

1)

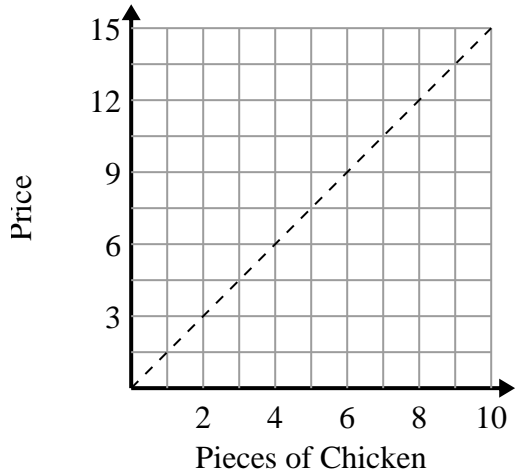

A. The point (5 , 7.5) shows that 5 pieces of chicken will cost $7.5.

B. The point (1 , 1.5) shows that with $1.5 you can buy 1 piece of chicken.

C. The point (10.5 , 7) shows that 7 pieces of chicken will cost $10.5.

D. The point (9 , 13.5) shows that 9 pieces of chicken will cost $13.5.

2)

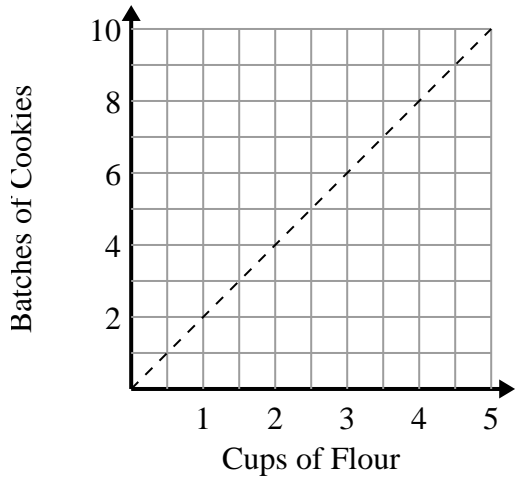

A. The point (1 , 0.5) shows that 0.5 cup of flour will make 1 batch of cookies.

B. The point (4 , 2) shows that 4 batches of cookies require 2 cups of flour.

C. The point (3 , 1.5) shows that 3 batches of cookies require 1.5 cups of flour.

D. The point (2.5 , 5) shows that 5 batches of cookies require 2.5 cups of flour.

3)

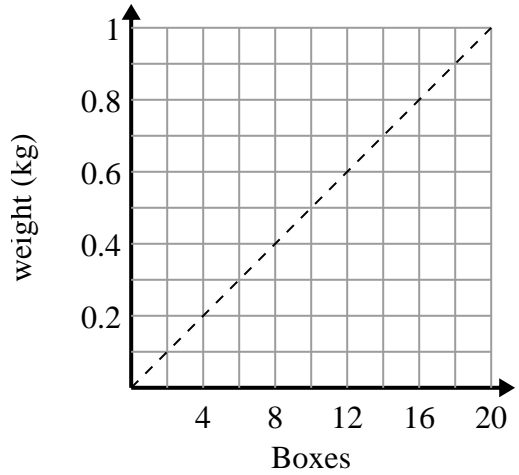

A. The point (12 , 0.6) shows that 0.6 kilograms is the weight of 12 boxes.

B. The point (0.2 , 4) shows that 0.2 kilograms is the weight of 4 boxes.

C. The point (14 , 0.7) shows that 14 boxes weigh 0.7 kilograms.

D. The point (2 , 0.1) shows that 2 boxes weigh 0.1 kilograms.

Answers

1. A,B,D
2. D
3. A,C,D

1-3	67	33	0