Naming Fractions

Name:

Determine which letter best describes the shaded portion.

1)

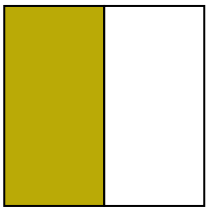

A. two-fourths
B. one-half
C. two-halves

2)

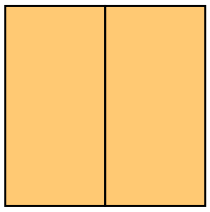

A. two-halves
B. four-fourths
C. three-quarters

3)

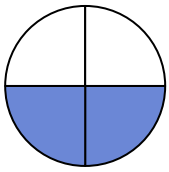

A. one-quarter
B. three-fourths
C. two-quarters

4)

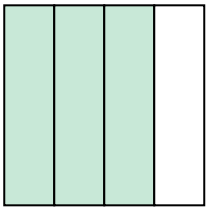

A. one-fourth
B. three-quarters
C. two-fourths

5)

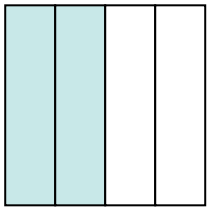

A. two-quarters
B. three-fourths
C. two-halves

6)

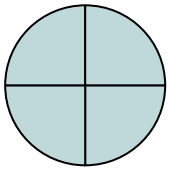

A. four-quarters
B. two-halves
C. two-fourths

7)

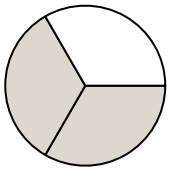

A. one-quarter
B. two-halves
C. two-thirds

8)

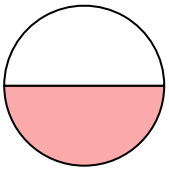

A. four-fourths
B. two-halves
C. one-half

9)

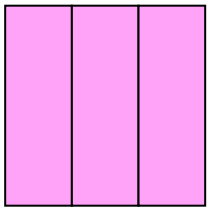

A. one-half
B. three-thirds
C. four-quarters

10)

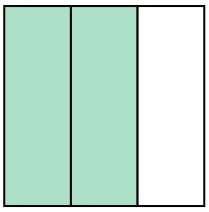

A. two-halves
B. two-thirds
C. three-fourths

11)

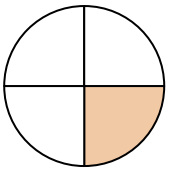

A. four-quarters
B. three-fourths
C. one-quarter

12)

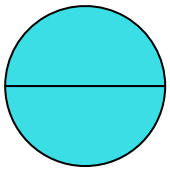

A. two-halves
B. one-quarter
C. one-half

Answers

1. _____
2. _____
3. _____
4. _____
5. _____
6. _____
7. _____
8. _____
9. _____
10. _____
11. _____
12. _____

1-10	92	83	75	67	58	50	42	33	25	17
11-12	8	0								

Naming Fractions

Name: **Answer Key**

Determine which letter best describes the shaded portion.

1)

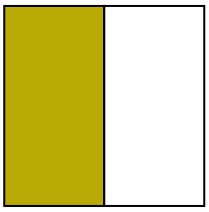

A. two-fourths
B. one-half
C. two-halves

2)

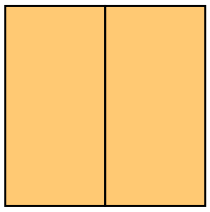

A. two-halves
B. four-fourths
C. three-quarters

3)

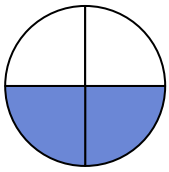

A. one-quarter
B. three-fourths
C. two-quarters

4)

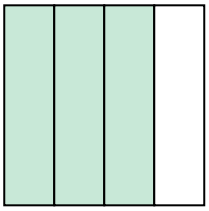

A. one-fourth
B. three-quarters
C. two-fourths

5)

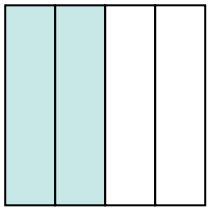

A. two-quarters
B. three-fourths
C. two-halves

6)

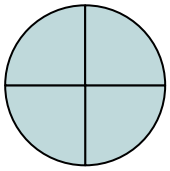

A. four-quarters
B. two-halves
C. two-fourths

7)

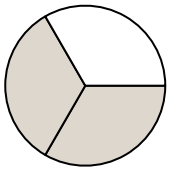

A. one-quarter
B. two-halves
C. two-thirds

8)

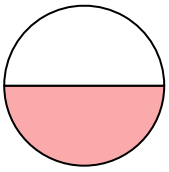

A. four-fourths
B. two-halves
C. one-half

9)

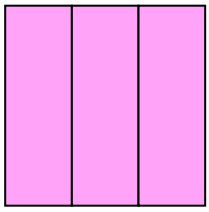

A. one-half
B. three-thirds
C. four-quarters

10)

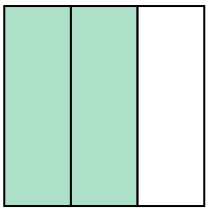

A. two-halves
B. two-thirds
C. three-fourths

11)

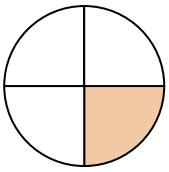

A. four-quarters
B. three-fourths
C. one-quarter

12)

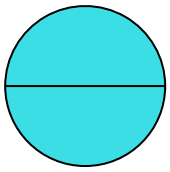

A. two-halves
B. one-quarter
C. one-half

Answers

1. B
2. A
3. C
4. B
5. A
6. A
7. C
8. C
9. B
10. B
11. C
12. A

1-10	92	83	75	67	58	50	42	33	25	17
11-12	8	0								