Naming Fractions

Name:

Determine which letter best describes the shaded portion.

1)

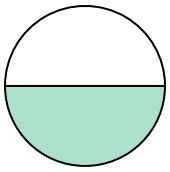

A. one-half
B. two-halves
C. four-quarters

2)

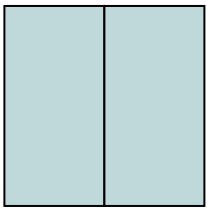

A. two-halves
B. one-half
C. one-fourth

3)

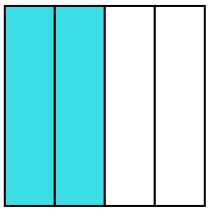

A. three-quarters
B. one-quarter
C. two-quarters

4)

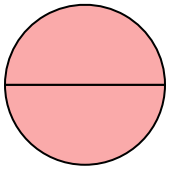

A. two-halves
B. three-fourths
C. one-quarter

5)

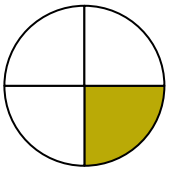

A. four-fourths
B. one-fourth
C. two-quarters

6)

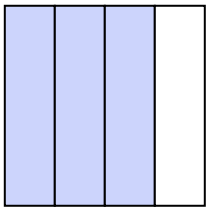

A. three-fourths
B. four-fourths
C. one-half

7)

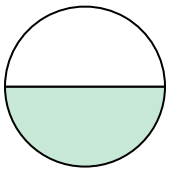

A. two-quarters
B. two-halves
C. one-half

8)

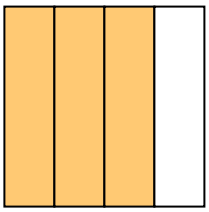

A. three-fourths
B. one-quarter
C. two-halves

9)

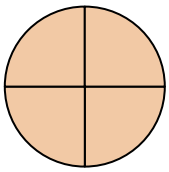

A. two-halves
B. three-fourths
C. four-fourths

Answers

1. _____
2. _____
3. _____
4. _____
5. _____
6. _____
7. _____
8. _____
9. _____

1-9	89	78	67	56	44	33	22	11	0

Naming Fractions

Name: **Answer Key**

Determine which letter best describes the shaded portion.

1)

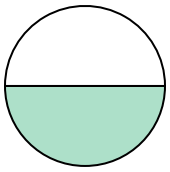

A. one-half
B. two-halves
C. four-quarters

2)

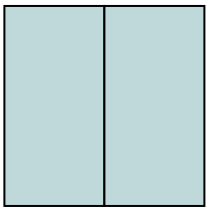

A. two-halves
B. one-half
C. one-fourth

3)

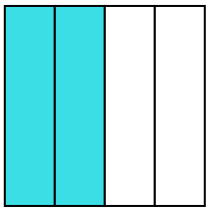

A. three-quarters
B. one-quarter
C. two-quarters

4)

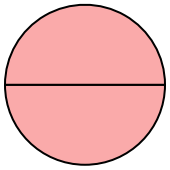

A. two-halves
B. three-fourths
C. one-quarter

5)

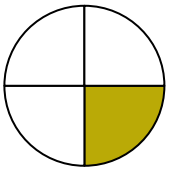

A. four-fourths
B. one-fourth
C. two-quarters

6)

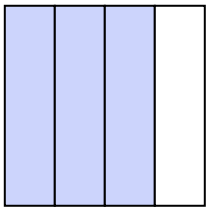

A. three-fourths
B. four-fourths
C. one-half

7)

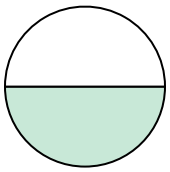

A. two-quarters
B. two-halves
C. one-half

8)

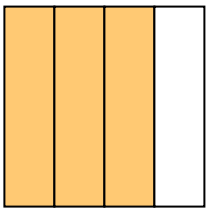

A. three-fourths
B. one-quarter
C. two-halves

9)

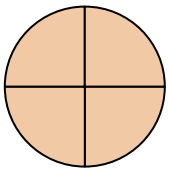

A. two-halves
B. three-fourths
C. four-fourths

Answers

1. A
2. A
3. C
4. A
5. B
6. A
7. C
8. A
9. C

1-9	89	78	67	56	44	33	22	11	0