Matching Addition

Name:

Express the visual problem as an equation with answer.

1) 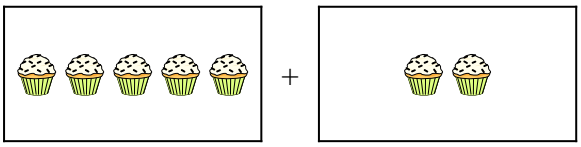

2) 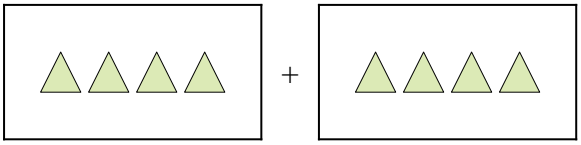

3) 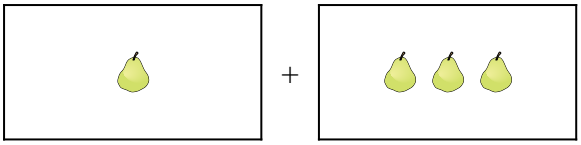

4) 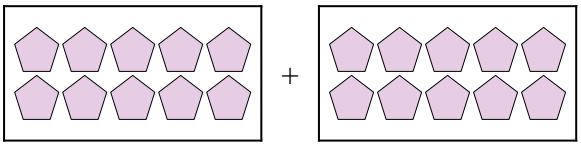

5) 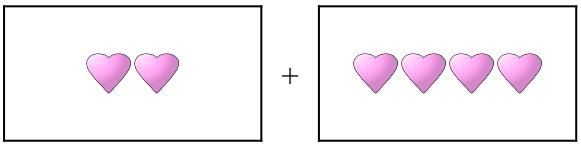

6) 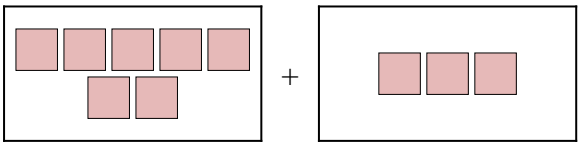

7) 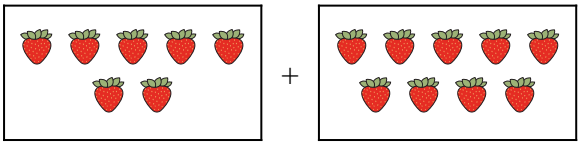

8) 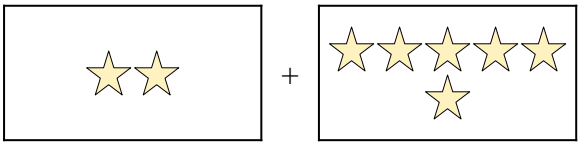

9) 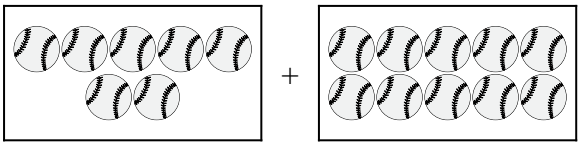

10) 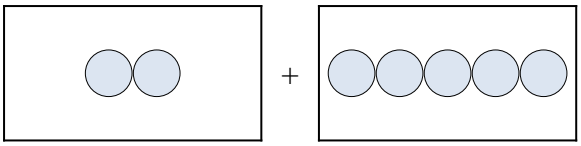

Answers

1. _____
2. _____
3. _____
4. _____
5. _____
6. _____
7. _____
8. _____
9. _____
10. _____

1-10	90	80	70	60	50	40	30	20	10	0

Matching Addition

Name: **Answer Key**

Express the visual problem as an equation with answer.

1) 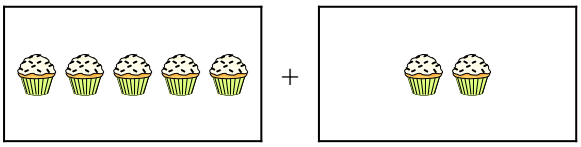

2) 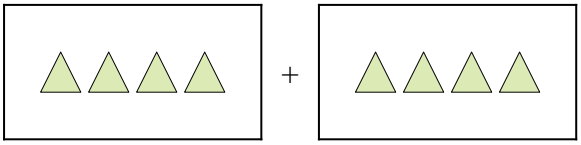

3) 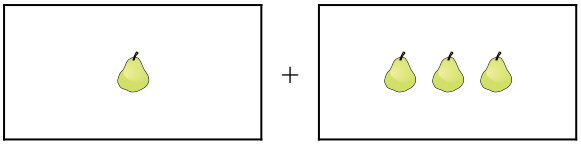

4) 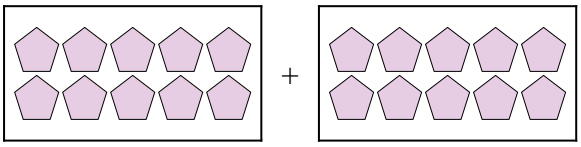

5) 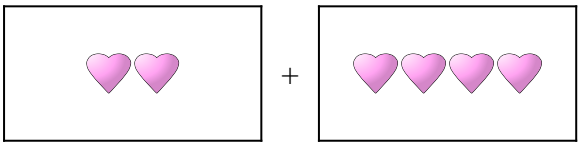

6) 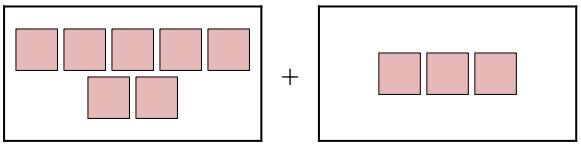

7) 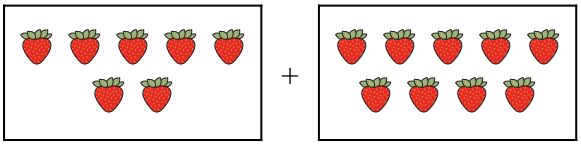

8) 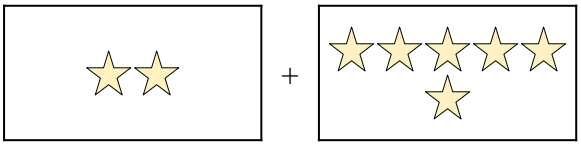

9) 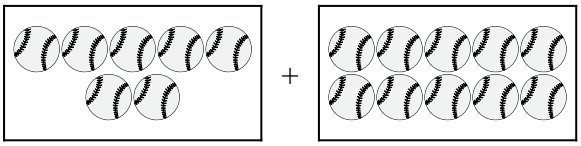

10) 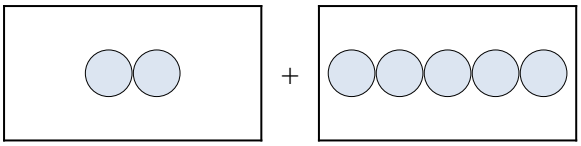

Answers

1. 5 + 2 = 7
2. 4 + 4 = 8
3. 1 + 3 = 4
4. 10 + 10 = 20
5. 2 + 4 = 6
6. 7 + 3 = 10
7. 7 + 9 = 16
8. 2 + 6 = 8
9. 7 + 10 = 17
10. 2 + 5 = 7

1-10	90	80	70	60	50	40	30	20	10	0