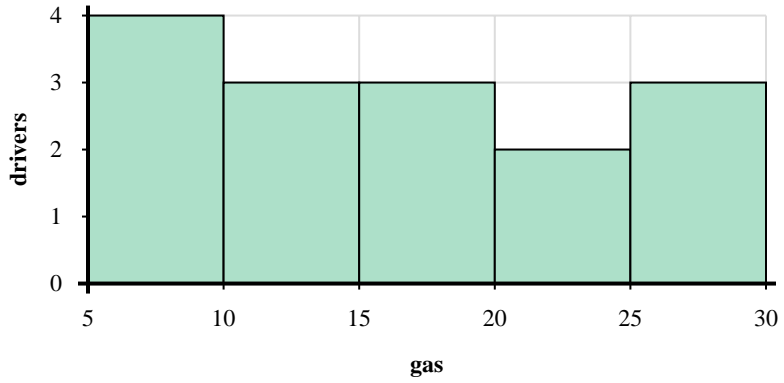

Use the histograms shown to answer each question.

1) Most drivers purchased between _____ and _____ gallons.

2) How many drivers purchased between 20 and 25 gallons?

3) How many drivers are represented in this histogram?

4) If a driver purchased 27 gallons which bar would they be added to?

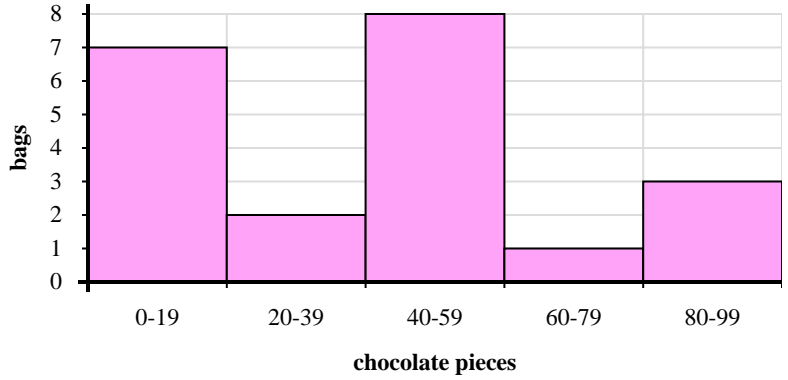

5) How many bags had between 20 and 40 chocolate pieces?

6) If a bag had 9 pieces of chocolate in it, which bar would it be added to?

7) How many bags of trail mix are represented in this histogram?

8) Most bags had between _____ and _____ pieces of chocolate.

Answers

1. _____ _____
2. _____
3. _____
4. _____
5. _____
6. _____
7. _____
8. _____ _____

1-8	88	75	63	50	38	25	13	0

Name: **Answer Key**

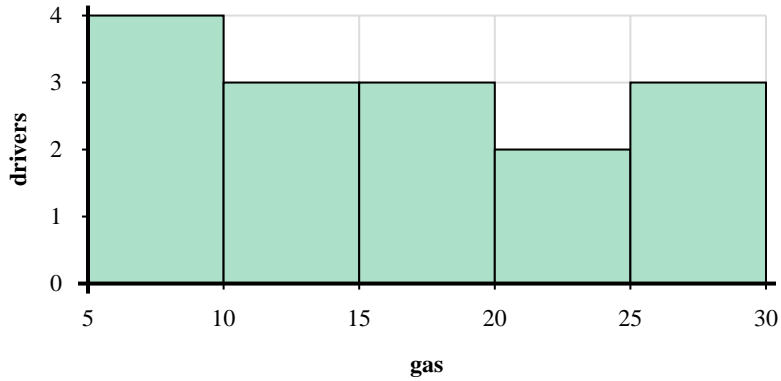

Use the histograms shown to answer each question.

1) Most drivers purchased between _____ and _____ gallons.

2) How many drivers purchased between 20 and 25 gallons?

3) How many drivers are represented in this histogram?

4) If a driver purchased 27 gallons which bar would they be added to?

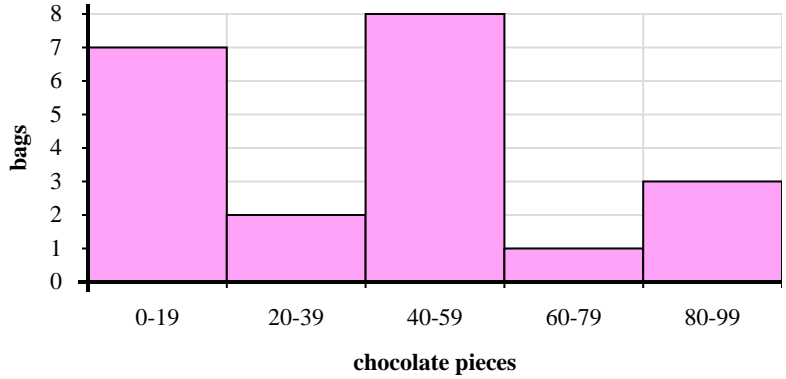

5) How many bags had between 20 and 40 chocolate pieces?

6) If a bag had 9 pieces of chocolate in it, which bar would it be added to?

7) How many bags of trail mix are represented in this histogram?

8) Most bags had between _____ and _____ pieces of chocolate.

Answers

1. 5 10
2. 2
3. 15
4. 5
5. 2
6. 1
7. 21
8. 40 60

1-8	88	75	63	50	38	25	13	0