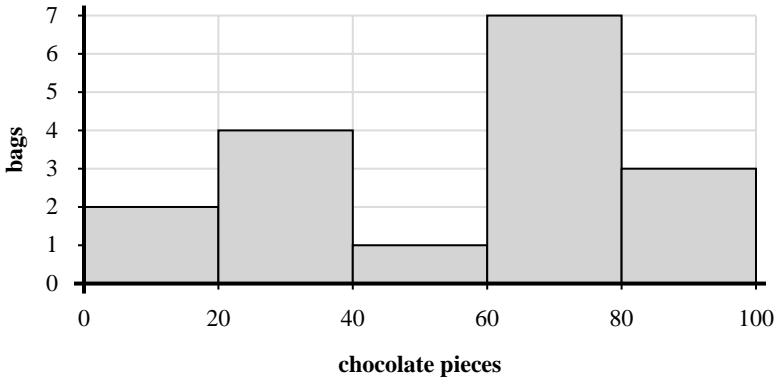

Use the histograms shown to answer each question.

1) How many bags had between 40 and 60 chocolate pieces?

2) How many bags of trail mix are represented in this histogram?

3) If a bag had 69 pieces of chocolate in it, which bar would it be added to?

4) Most bags had between _____ and _____ pieces of chocolate.

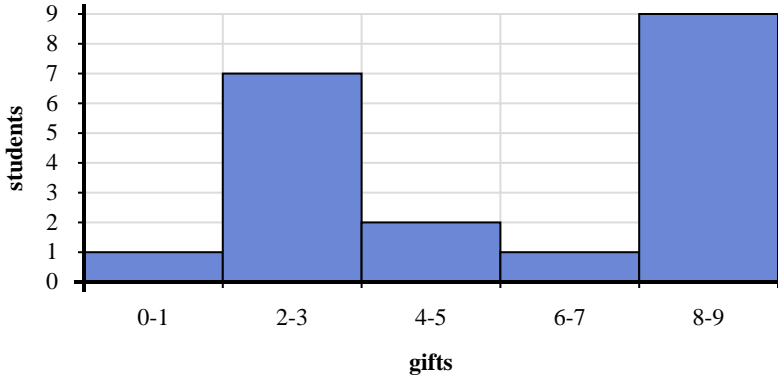

5) If a student received 4 gifts which bar would they be added to?

6) How many students received between 0 and 2 gifts?

7) How many students are represented in this histogram?

8) Most students received between _____ and _____ gifts.

Answers

1. _____
2. _____
3. _____
4. _____ _____
5. _____
6. _____
7. _____
8. _____ _____

1-8	88	75	63	50	38	25	13	0

Name: **Answer Key**

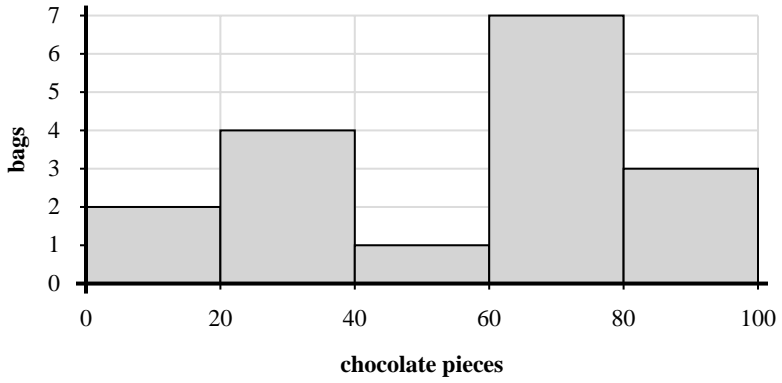

Use the histograms shown to answer each question.

1) How many bags had between 40 and 60 chocolate pieces?

2) How many bags of trail mix are represented in this histogram?

3) If a bag had 69 pieces of chocolate in it, which bar would it be added to?

4) Most bags had between _____ and _____ pieces of chocolate.

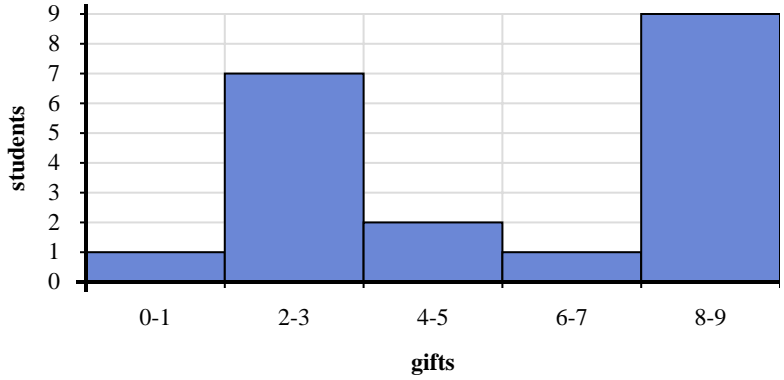

5) If a student received 4 gifts which bar would they be added to?

6) How many students received between 0 and 2 gifts?

7) How many students are represented in this histogram?

8) Most students received between _____ and _____ gifts.

Answers

1. 1
2. 17
3. 4
4. 60 80
5. 3
6. 1
7. 20
8. 8 10

1-8	88	75	63	50	38	25	13	0