Interpreting Histograms

Name:

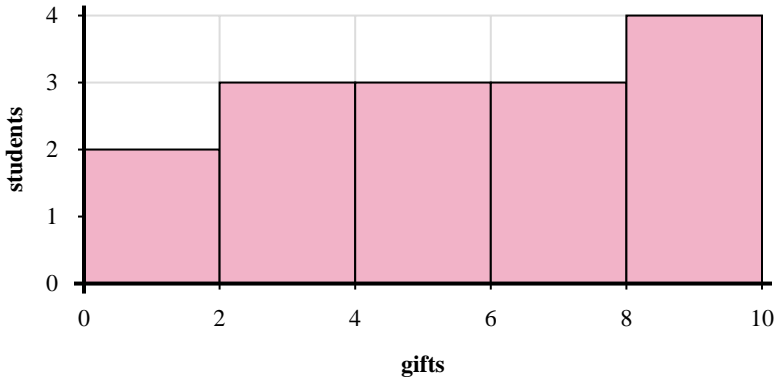

Use the histograms shown to answer each question.

1) How many students received between 0 and 2 gifts?

2) How many students are represented in this histogram?

3) If a student received 6 gifts which bar would they be added to?

4) Most students received between _____ and _____ gifts.

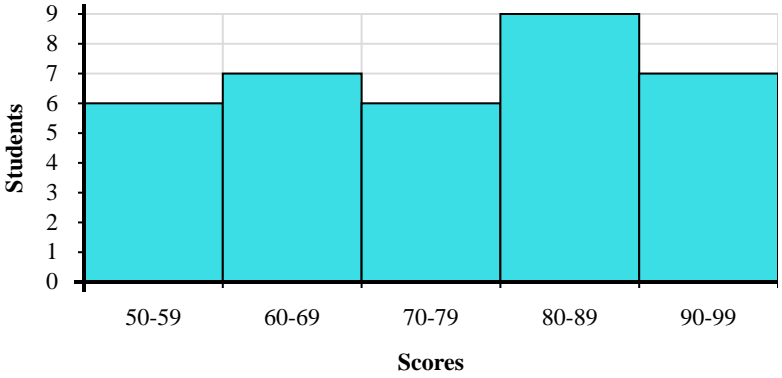

5) How many students are represented in this histogram?

6) How many students scored between a 50 and 60?

7) Most students scored between a _____ and _____.

8) If a student scored a 54 which bar would they be added to?

Answers

1. _____
2. _____
3. _____
4. _____ _____
5. _____
6. _____
7. _____ _____
8. _____

1-8	88	75	63	50	38	25	13	0

Interpreting Histograms

Name: **Answer Key**

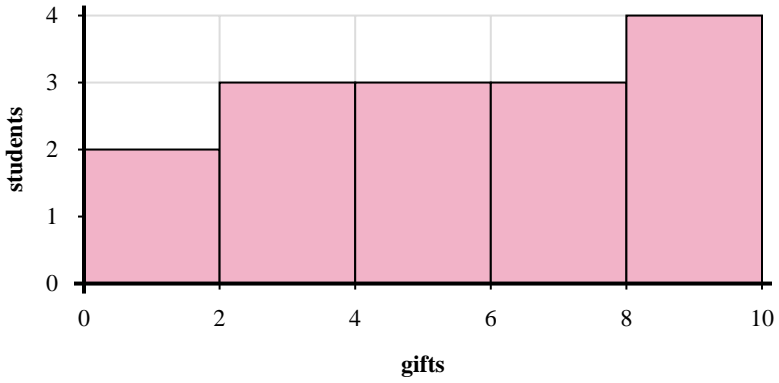

Use the histograms shown to answer each question.

1) How many students received between 0 and 2 gifts?

2) How many students are represented in this histogram?

3) If a student received 6 gifts which bar would they be added to?

4) Most students received between _____ and _____ gifts.

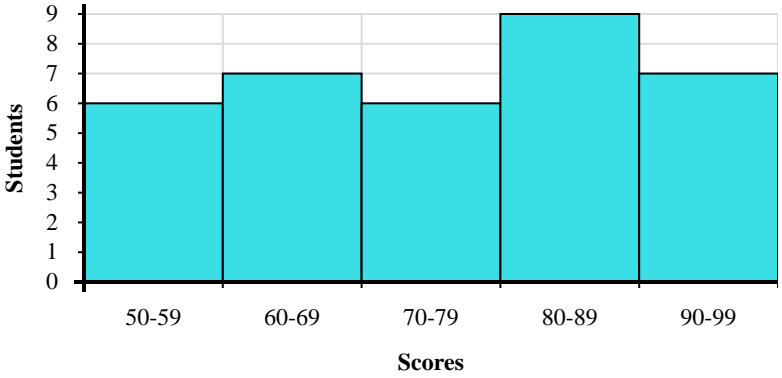

5) How many students are represented in this histogram?

6) How many students scored between a 50 and 60?

7) Most students scored between a _____ and _____.

8) If a student scored a 54 which bar would they be added to?

Answers

1. 2
2. 15
3. 4
4. 8 10
5. 35
6. 6
7. 80 90
8. 1

1-8	88	75	63	50	38	25	13	0