Keeping Scales Balanced

Name:

The scales below are balanced. Use the scales to answer each question.

1)

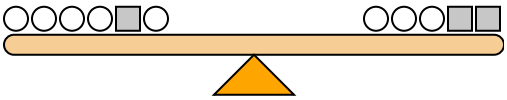

If you added 10 circles to the right side, how many squares would you have to add to the left side to keep it balanced?

2)

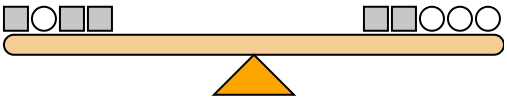

If you added 3 squares to the right side, how many circles would you have to add to the left side to keep it balanced?

3)

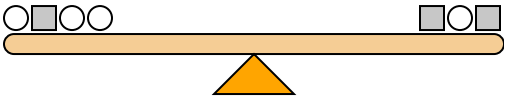

If you added 4 squares to the right side, how many circles would you have to add to the left side to keep it balanced?

4)

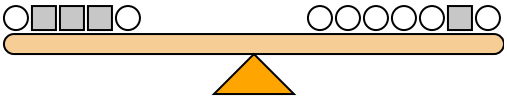

If you added 10 circles to the right side, how many squares would you have to add to the left side to keep it balanced?

5)

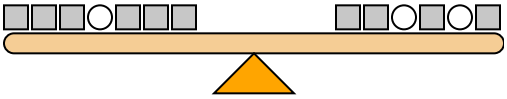

If you added 4 squares to the right side, how many circles would you have to add to the left side to keep it balanced?

6)

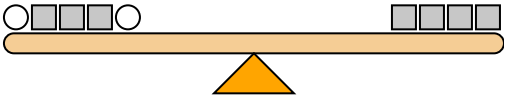

If you added 10 circles to the right side, how many squares would you have to add to the left side to keep it balanced?

7)

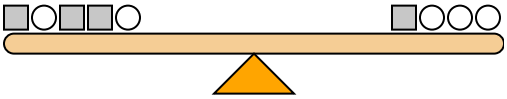

If you added 8 squares to the left side, how many circles would you have to add to the right side to keep it balanced?

8)

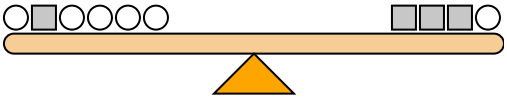

If you added 3 squares to the right side, how many circles would you have to add to the left side to keep it balanced?

9)

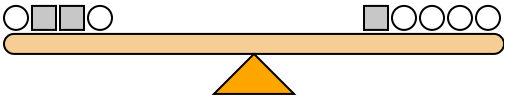

If you added 2 squares to the left side, how many circles would you have to add to the right side to keep it balanced?

10)

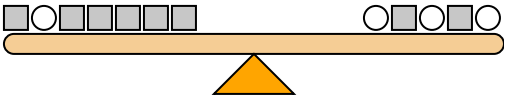

If you added 4 squares to the left side, how many circles would you have to add to the right side to keep it balanced?

Answers

1. _____
2. _____
3. _____
4. _____
5. _____
6. _____
7. _____
8. _____
9. _____
10. _____

Keeping Scales Balanced

Name: **Answer Key**

The scales below are balanced. Use the scales to answer each question.

1)

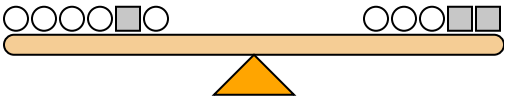

1+1+1+1+2+1 = 1+1+1+2+2

If you added 10 circles to the right side, how many squares would you have to add to the left side to keep it balanced?

2)

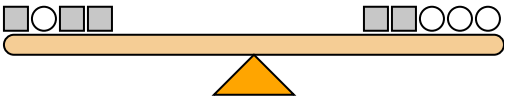

2+1+2+2 = 2+2+1+1+1

If you added 3 squares to the right side, how many circles would you have to add to the left side to keep it balanced?

3)

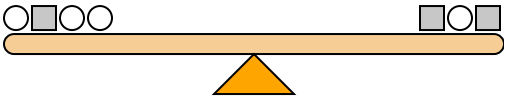

1+2+1+1 = 2+1+2

If you added 4 squares to the right side, how many circles would you have to add to the left side to keep it balanced?

4)

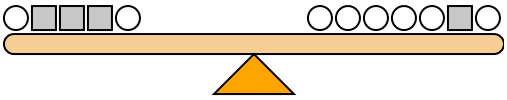

1+2+2+2+1 = 1+1+1+1+1+2+1

If you added 10 circles to the right side, how many squares would you have to add to the left side to keep it balanced?

5)

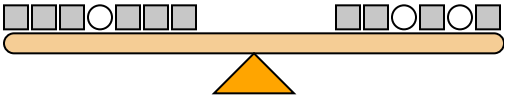

1+1+1+2+1+1+1 = 1+1+2+1+2+1

If you added 4 squares to the right side, how many circles would you have to add to the left side to keep it balanced?

6)

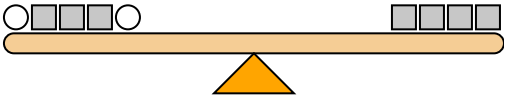

1+2+2+2+1 = 2+2+2+2

If you added 10 circles to the right side, how many squares would you have to add to the left side to keep it balanced?

7)

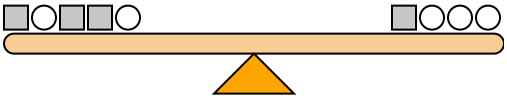

1+2+1+1+2 = 1+2+2+2

If you added 8 squares to the left side, how many circles would you have to add to the right side to keep it balanced?

8)

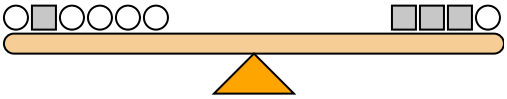

1+2+1+1+1+1 = 2+2+2+1

If you added 3 squares to the right side, how many circles would you have to add to the left side to keep it balanced?

9)

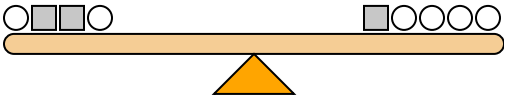

1+2+2+1 = 2+1+1+1+1

If you added 2 squares to the left side, how many circles would you have to add to the right side to keep it balanced?

10)

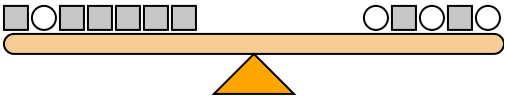

1+2+1+1+1+1+1 = 2+1+2+1+2

If you added 4 squares to the left side, how many circles would you have to add to the right side to keep it balanced?

Answers

1. 5
2. 6
3. 8
4. 5
5. 2
6. 5
7. 4
8. 6
9. 4
10. 2