Creating Clocks Name:

Draw the hour and minute hand on the clock so it represents the time shown.

1) 9:35

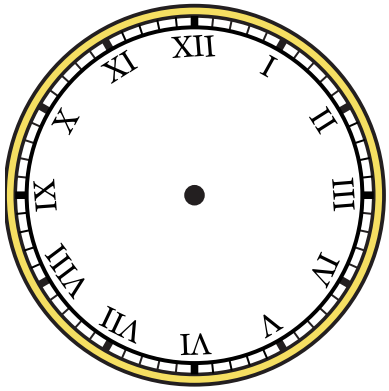

2) 1:20

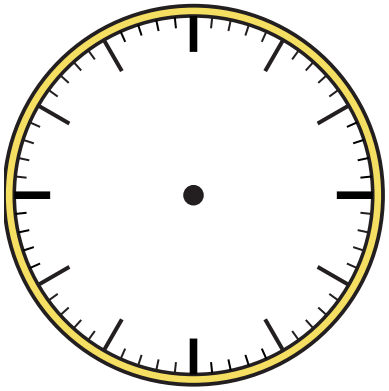

3) 2:05

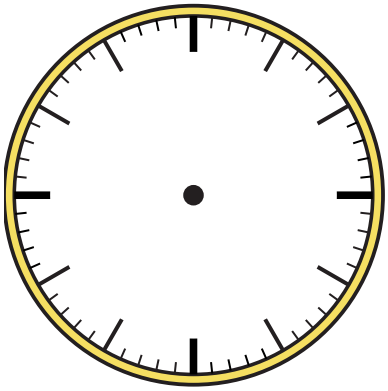

4) 6:30

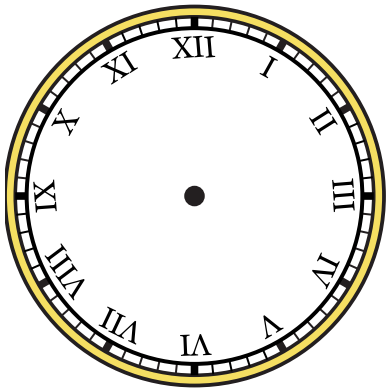

5)

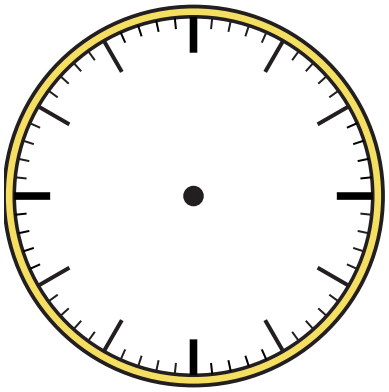

12:00

6) 2:45

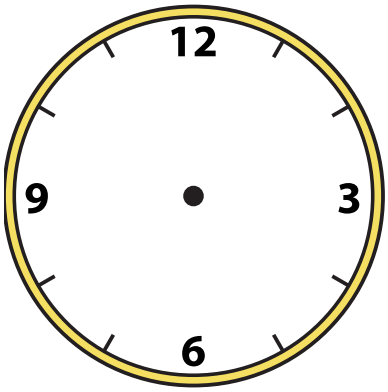

7) 7:30

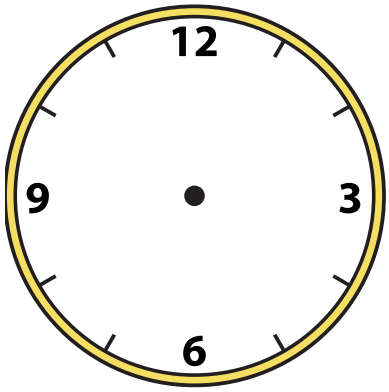

8) 5:05

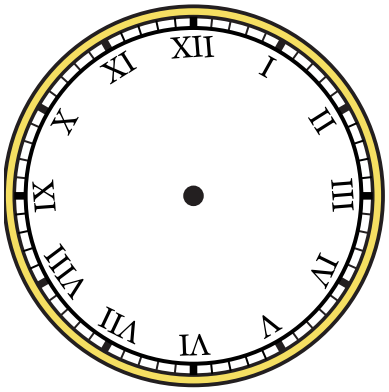

9)

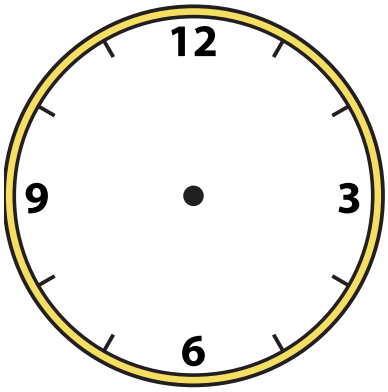

11:35

Creating Clocks Name: **Answer Key**

Draw the hour and minute hand on the clock so it represents the time shown.

1) 9:35

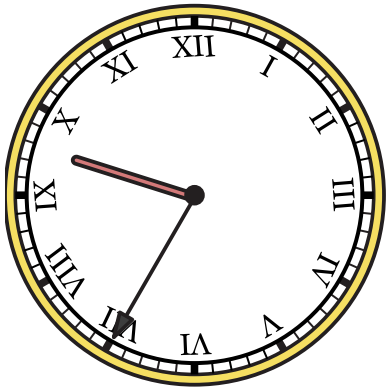

2) 1:20

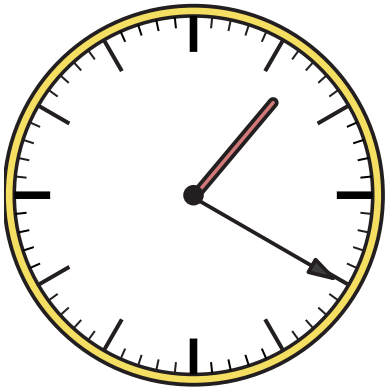

3) 2:05

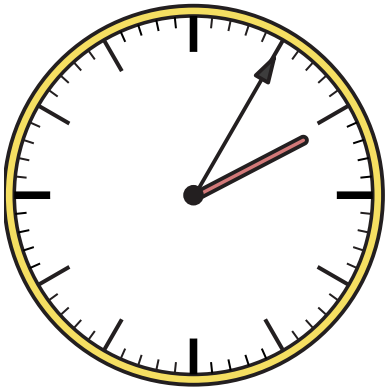

4) 6:30

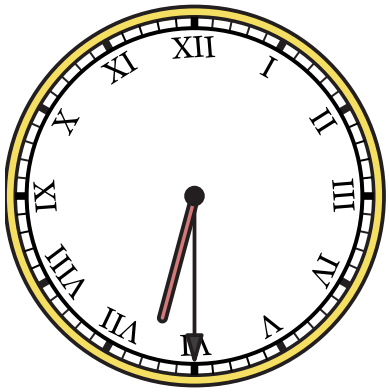

5)

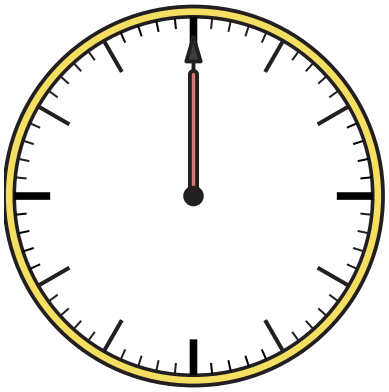

12:00

6) 2:45

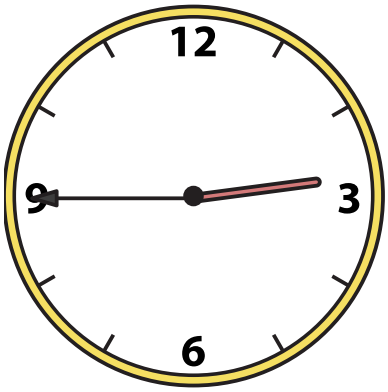

7) 7:30

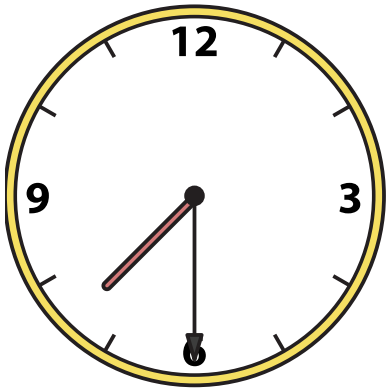

8) 5:05

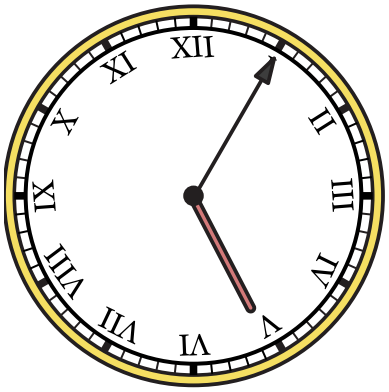

9)

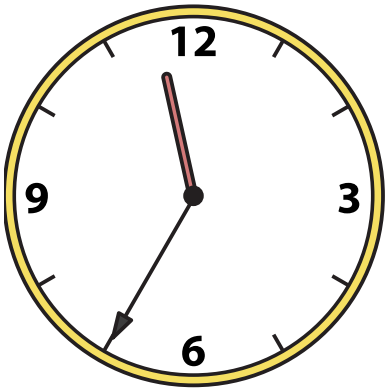

11:35