Determine the 2d shape that would be created if the 3d shape were sliced as shown.

1)

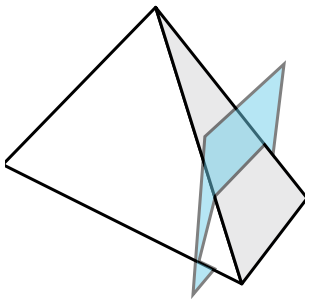

2)

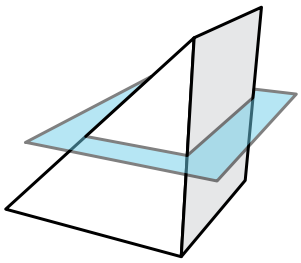

3)

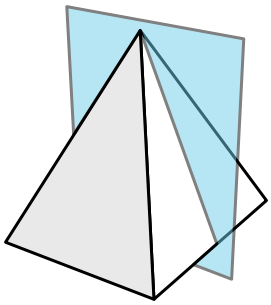

4)

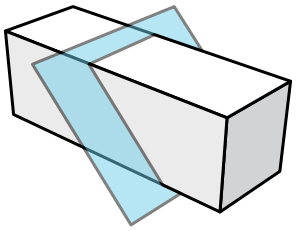

5)

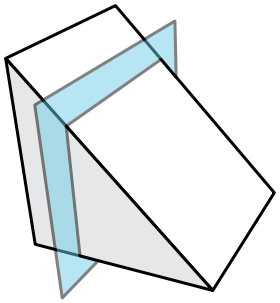

6)

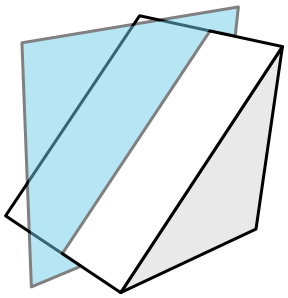

7)

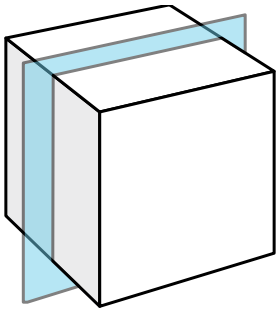

8)

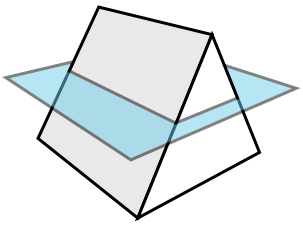

9)

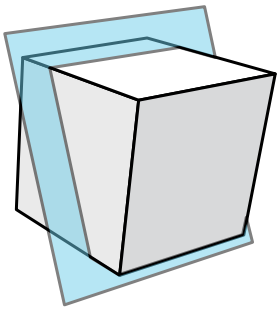

1-9	89	78	67	56	44	33	22	11	0

Determine the 2d shape that would be created if the 3d shape were sliced as shown.

1)

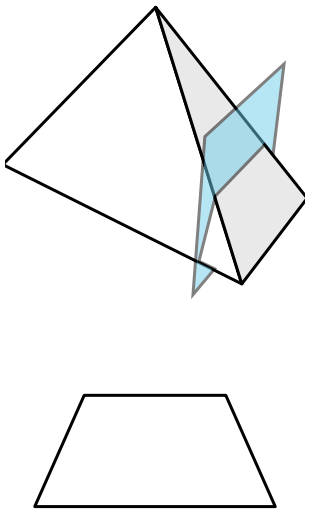

2)

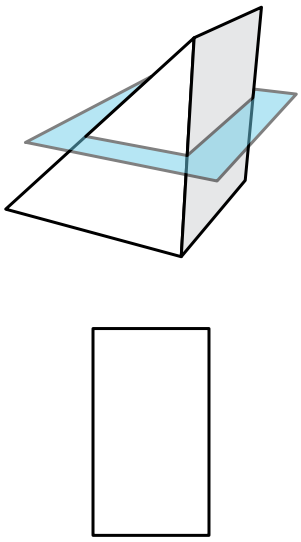

3)

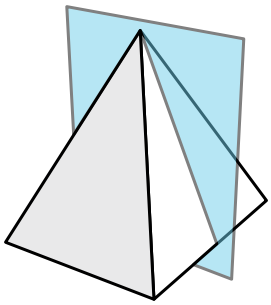

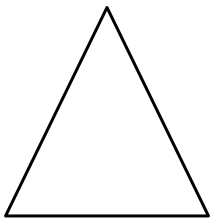

4)

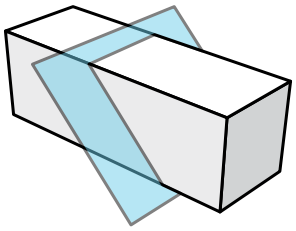

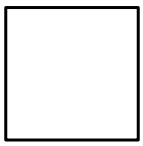

5)

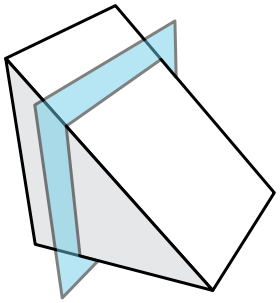

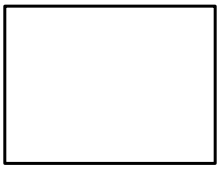

6)

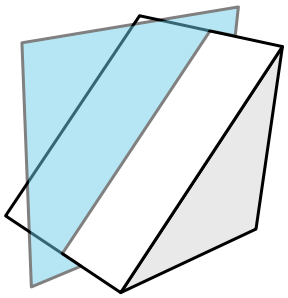

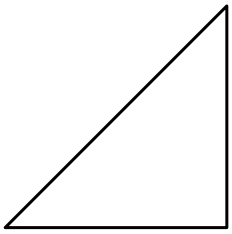

7)

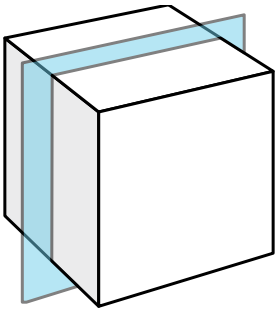

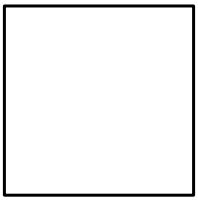

8)

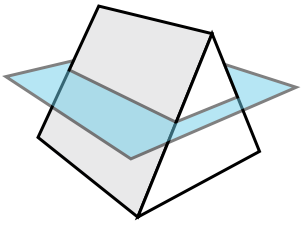

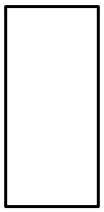

9)

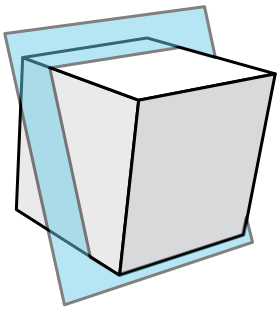

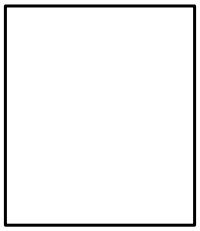

1-9	89	78	67	56	44	33	22	11	0