Rotate each shape. Answer as the new coordinates.

θ = Angle of Rotation

Rotation Formula

$x1 = x \times \cos(\theta) - y \times \sin(\theta)$

$y1 = x \times \sin(\theta) + y \times \cos(\theta)$

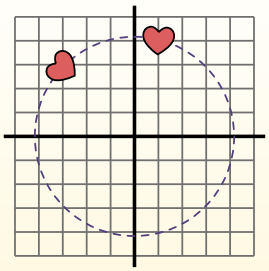

In the example to the right the shape is at coordinates (1,4). Lets find the coordinates if we rotated the shape 60°.

1. $x1 = 1 \times \cos(60) - 4 \times \sin(60)$
$y1 = 1 \times \sin(60) + 4 \times \cos(60)$

2. $x1 = 1 \times 0.5 - 4 \times 0.87$
$y1 = 1 \times 0.87 + 4 \times 0.5$

3. $x1 = 0.5 - 3.48$
$y1 = 0.87 + 2$

4. $x1 = -2.98$
$y1 = 2.87$

5. Looking at shape, we can see that rotated 60° it is at (-2.98 , 2.87).

1)

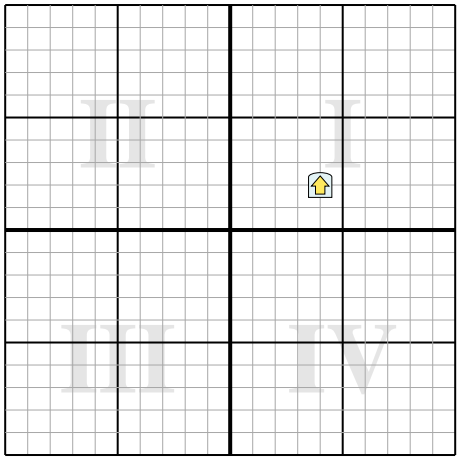

Rotate the shape -230° around the point (0,0).

2)

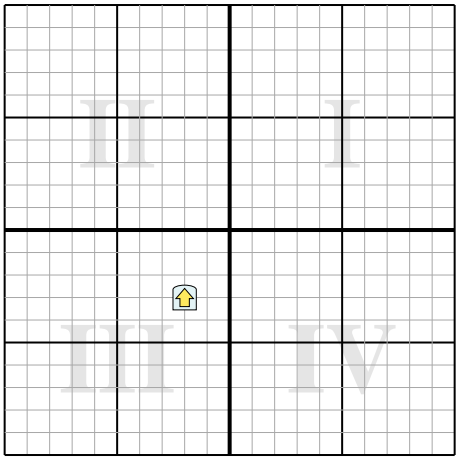

Rotate the shape 149° around the point (0,0).

3)

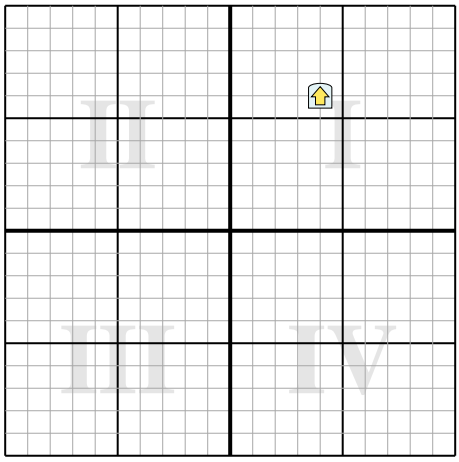

Rotate the shape -184° around the point (0,0).

4)

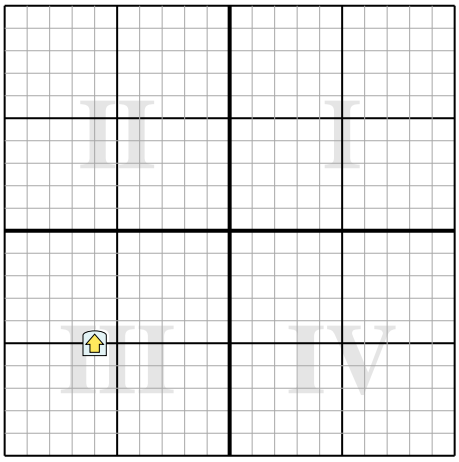

Rotate the shape 216° around the point (0,0).

Answers

1. _____
2. _____
3. _____
4. _____

1-4	75	50	25	0

Rotate each shape. Answer as the new coordinates.

θ = Angle of Rotation

Rotation Formula

$x1 = x \times \cos(\theta) - y \times \sin(\theta)$

$y1 = x \times \sin(\theta) + y \times \cos(\theta)$

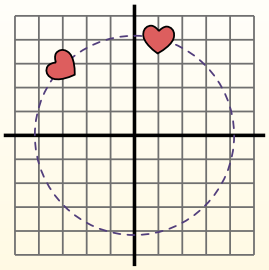

In the example to the right the shape is at coordinates (1,4). Lets find the coordinates if we rotated the shape 60°.

1. $x1 = 1 \times \cos(60) - 4 \times \sin(60)$
$y1 = 1 \times \sin(60) + 4 \times \cos(60)$

2. $x1 = 1 \times 0.5 - 4 \times 0.87$
$y1 = 1 \times 0.87 + 4 \times 0.5$

3. $x1 = 0.5 - 3.48$
$y1 = 0.87 + 2$

4. $x1 = -2.98$
$y1 = 2.87$

5. Looking at shape, we can see that rotated 60° it is at (-2.98 , 2.87).

1)

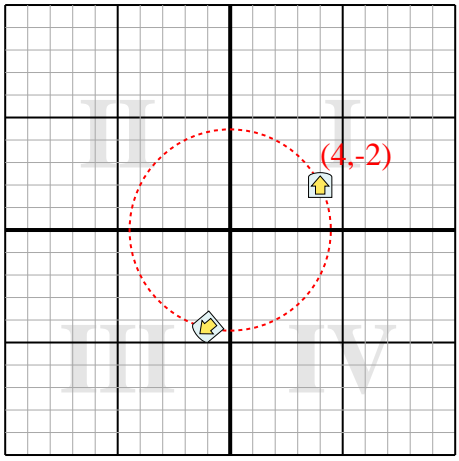

Rotate the shape -230° around the point (0,0).

2)

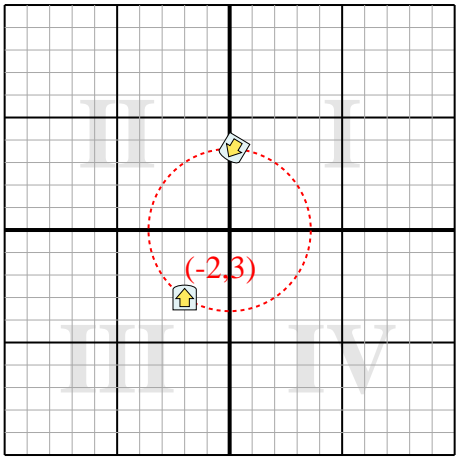

Rotate the shape 149° around the point (0,0).

3)

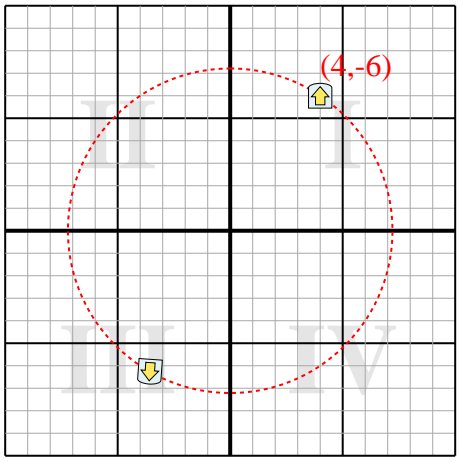

Rotate the shape -184° around the point (0,0).

4)

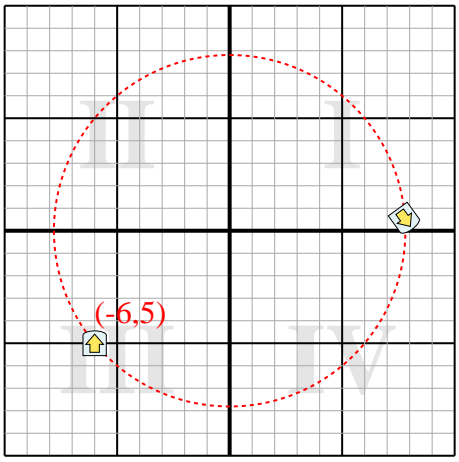

Rotate the shape 216° around the point (0,0).

Answers

1. **(-1,-4.3)**
2. **(0.2,3.6)**
3. **(-3.6,-6.3)**
4. **(7.8,0.5)**

1-4	75	50	25	0