Using Double Numberlines for Ratios Name:

Use the double numberline to solve the problems.

1) A box of candy had 8 cherry pieces for every 9 lemon pieces. If the box had 72 lemon pieces, how many cherry pieces would there be?

lemon
cherry

2) A builder could get 9 sheets of sheetrock for $5. If he bought 90 sheets, how much money would he have spent?

heetrock
price

3) A recipe call for 8 teaspoons of seasoning for every 5 batches of chicken. If you have 10 batches of chicken, how many teaspoons of seasoning will you need?

chicken
easoning

4) For every 7 cans George collected for recycling he earned 9 cents. After he collected 14 cans, how much money would he have earned?

cans
money

5) In a video game for every 3 enemies defeat, you earned 6 points. If you defeated 24 enemies, how many points would you have earned?

enemies
points

6) The ratio of boys to girls at the park was 9 to 5. If there were 18 boys, how many girls were there?

boys
girls

7) On her MP3 player for every 7 pop song Katie had she also had 8 country song. If she has 49 pop songs on her MP3 player, how many country songs does she have?

pop
country

8) A sloppy joe restaurant gave 8 napkins for every 9 items ordered. If someone bought 90 items, how many napkins should they get?

item
napkins

Answers

1. _____
2. _____
3. _____
4. _____
5. _____
6. _____
7. _____
8. _____

1-8	88	75	63	50	38	25	13	0

Using Double Numberlines for Ratios

Name: **Answer Key**

Use the double numberline to solve the problems.

1)

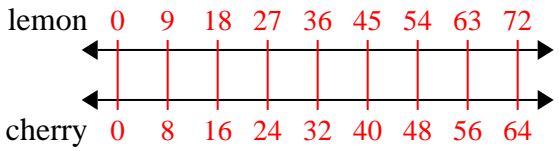

A box of candy had 8 cherry pieces for every 9 lemon pieces. If the box had 72 lemon pieces, how many cherry pieces would there be?

2)

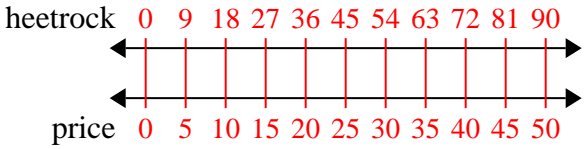

A builder could get 9 sheets of sheetrock for $5. If he bought 90 sheets, how much money would he have spent?

3)

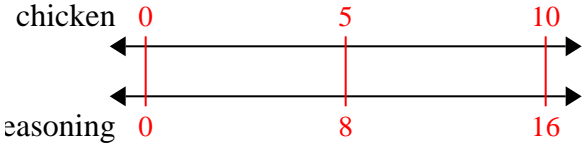

A recipe call for 8 teaspoons of seasoning for every 5 batches of chicken. If you have 10 batches of chicken, how many teaspoons of seasoning will you need?

4)

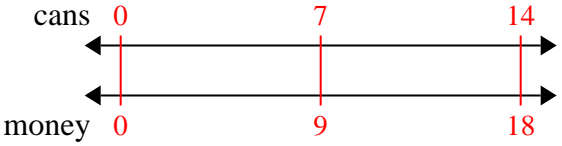

For every 7 cans George collected for recycling he earned 9 cents. After he collected 14 cans, how much money would he have earned?

5)

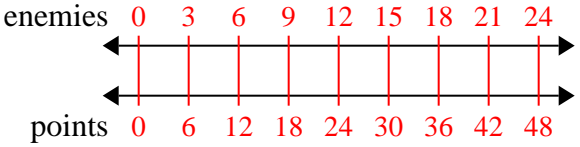

In a video game for every 3 enemies defeat, you earned 6 points. If you defeated 24 enemies, how many points would you have earned?

6)

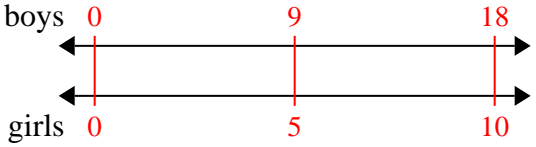

The ratio of boys to girls at the park was 9 to 5. If there were 18 boys, how many girls were there?

7)

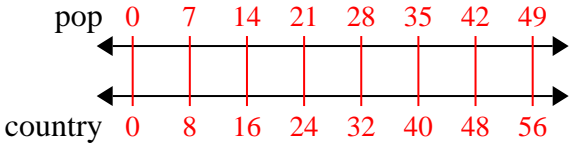

On her MP3 player for every 7 pop song Katie had she also had 8 country song. If she has 49 pop songs on her MP3 player, how many country songs does she have?

8)

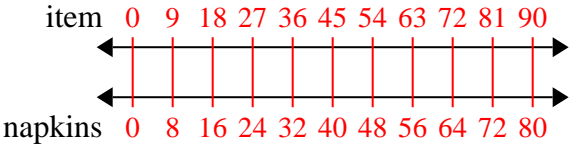

A sloppy joe restaurant gave 8 napkins for every 9 items ordered. If someone bought 90 items, how many napkins should they get?

Answers

1. **64**
2. **50**
3. **16**
4. **18**
5. **48**
6. **10**
7. **56**
8. **80**

1-8	88	75	63	50	38	25	13	0