Reading a Pie Graph

Name:

Use the graph to solve.

Favorite Pet

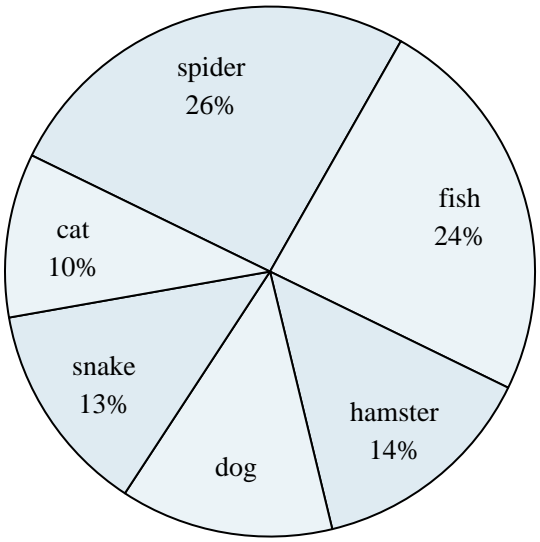

1) What percent of people preferred either the hamster or the spider?

2) Which pet did the greatest number of people like?

3) Which two pets did about half the people say was their favorite?

4) Which pet did the least amount of people say was their favorite?

5) What percent of people said the fish was their favorite pet?

Favorite Superhero

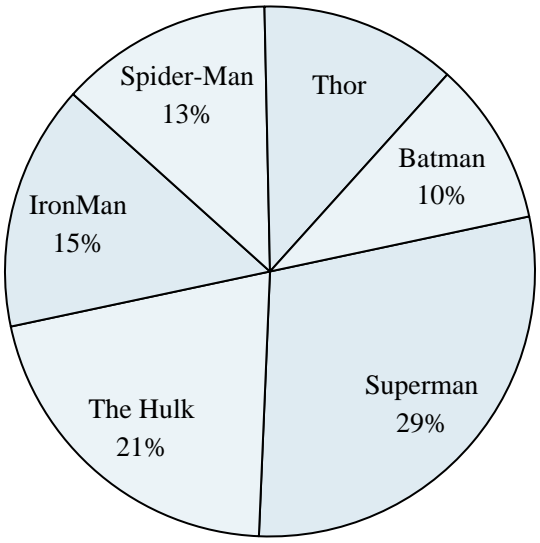

6) What percent of people said Thor was their favorite?

7) What percent of people said either IronMan or Spider-Man was their favorite?

8) Which hero was the least popular?

9) Which hero was the most popular?

10) Which two heroes did about half the people say was their favorite?

Answers

1. _____
2. _____
3. _____
4. _____
5. _____
6. _____
7. _____
8. _____
9. _____
10. _____

1-10	90	80	70	60	50	40	30	20	10	0

Reading a Pie Graph

Name: **Answer Key**

Use the graph to solve.

Favorite Pet

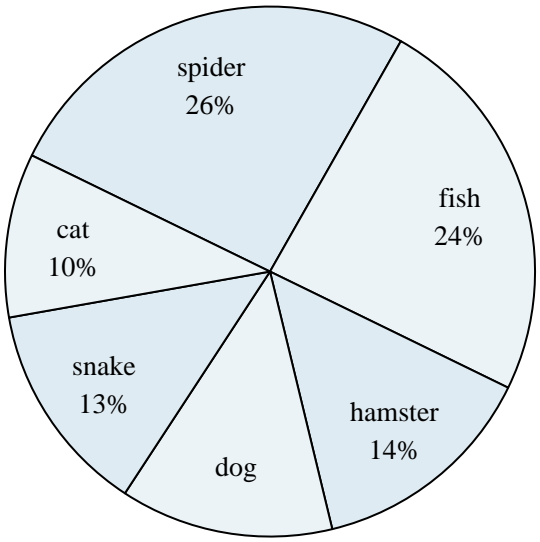

1) What percent of people preferred either the hamster or the spider?

2) Which pet did the greatest number of people like?

3) Which two pets did about half the people say was their favorite?

4) Which pet did the least amount of people say was their favorite?

5) What percent of people said the fish was their favorite pet?

Favorite Superhero

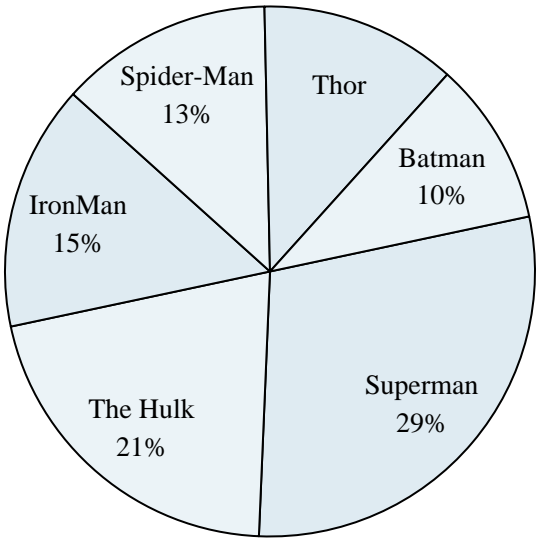

6) What percent of people said Thor was their favorite?

7) What percent of people said either IronMan or Spider-Man was their favorite?

8) Which hero was the least popular?

9) Which hero was the most popular?

10) Which two heroes did about half the people say was their favorite?

Answers

1. **40%**
2. **spider**
3. **spider & fish**
4. **cat**
5. **24%**
6. **12%**
7. **28%**
8. **Batman**
9. **Superman**
10. **Superman & The Hulk**