Reading a Pie Graph

Name:

Use the graph to solve.

Favorite Disney Movie

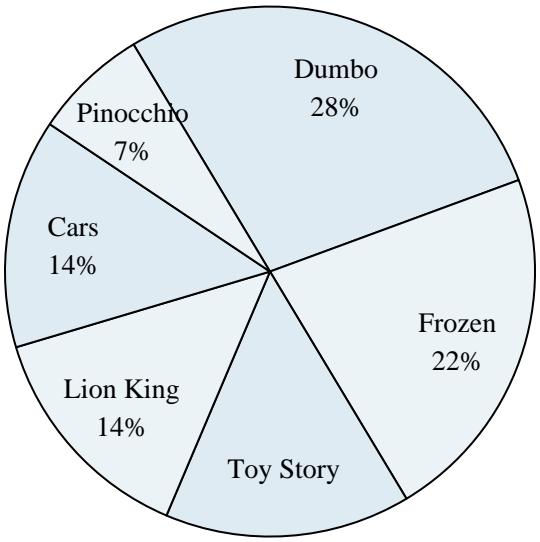

1) What percent of people said either Cars or Dumbo was their favorite?

2) Which movie was the most popular?

3) Which movie was the least popular?

4) Which two movies did about half the people say was their favorite?

5) What percent of people said Lion King was their favorite?

Favorite Pet

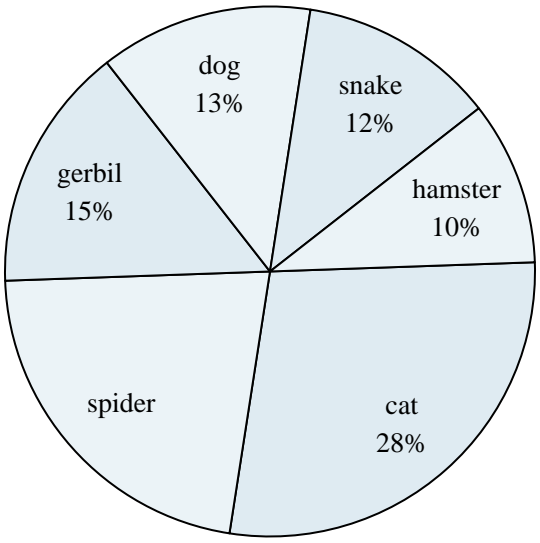

6) What percent of people said the cat was their favorite pet?

7) What percent of people preferred either the hamster or the spider?

8) Which pet did the greatest number of people like?

9) Which two pets did about half the people say was their favorite?

10) Which pet did the least amount of people say was their favorite?

Answers

1. _____
2. _____
3. _____
4. _____
5. _____
6. _____
7. _____
8. _____
9. _____
10. _____

1-10	90	80	70	60	50	40	30	20	10	0

Reading a Pie Graph

Name: **Answer Key**

Use the graph to solve.

Favorite Disney Movie

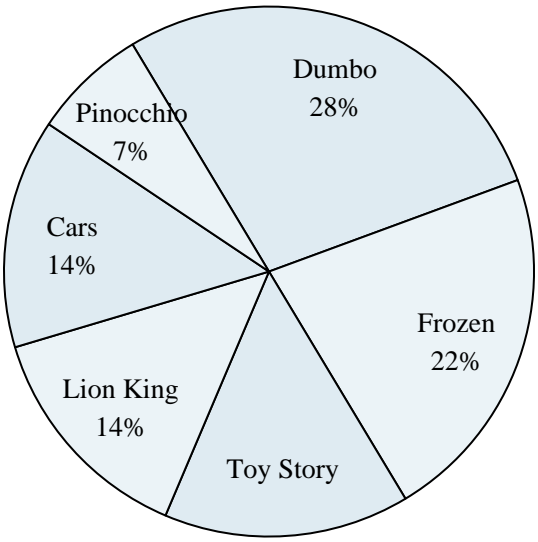

1) What percent of people said either Cars or Dumbo was their favorite?

2) Which movie was the most popular?

3) Which movie was the least popular?

4) Which two movies did about half the people say was their favorite?

5) What percent of people said Lion King was their favorite?

Favorite Pet

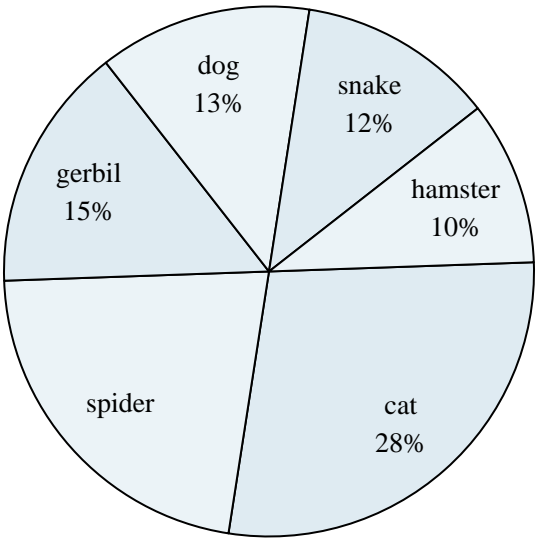

6) What percent of people said the cat was their favorite pet?

7) What percent of people preferred either the hamster or the spider?

8) Which pet did the greatest number of people like?

9) Which two pets did about half the people say was their favorite?

10) Which pet did the least amount of people say was their favorite?

Answers

1. **42%**
2. **Dumbo**
3. **Pinocchio**
4. **Dumbo & Frozen**
5. **14%**
6. **28%**
7. **32%**
8. **cat**
9. **cat & spider**
10. **hamster**

1-10	90	80	70	60	50	40	30	20	10	0