Dividing with a Numberline

Name:

**Use the numberline to solve each problem. The first is marked for you.**

**1)**

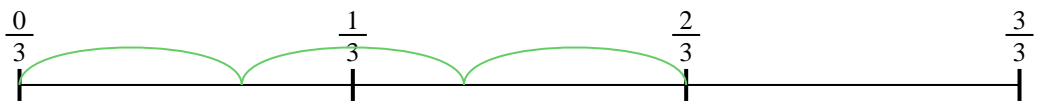

$\frac{2}{3} \div 3$

**2)**

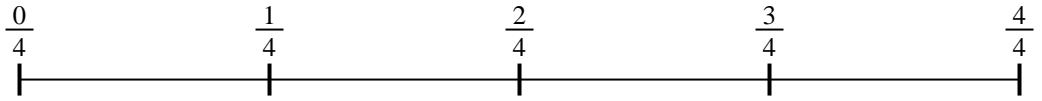

$\frac{3}{4} \div 2$

**3)**

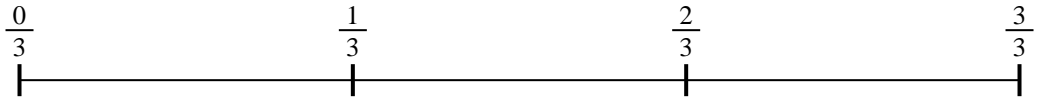

$\frac{2}{3} \div 5$

**4)**

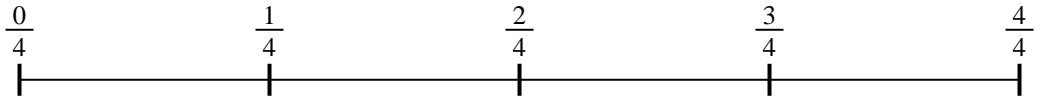

$\frac{3}{4} \div 6$

**5)**

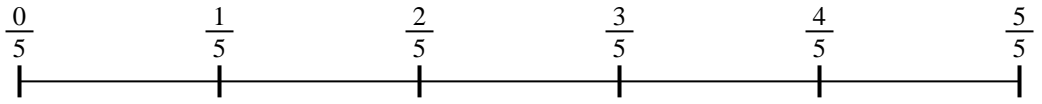

$\frac{4}{5} \div 3$

**6)**

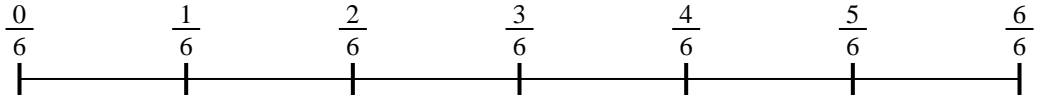

$\frac{4}{6} \div 2$

**7)**

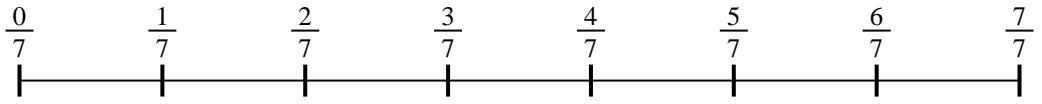

$\frac{3}{7} \div 4$

**8)**

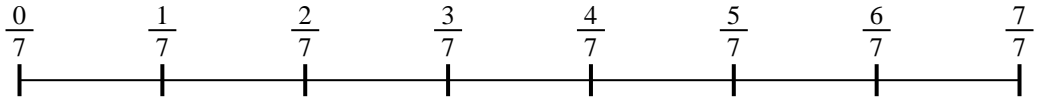

$\frac{6}{7} \div 3$

**9)**

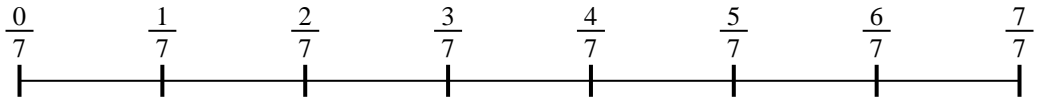

$\frac{3}{7} \div 5$

**Answers**

1. _____
2. _____
3. _____
4. _____
5. _____
6. _____
7. _____
8. _____
9. _____



| 1-9 | 89 | 78 | 67 | 56 | 44 | 33 | 22 | 11 | 0 |
|---|---|---|---|---|---|---|---|---|---|

Dividing with a Numberline

Name: **Answer Key**

**Use the numberline to solve each problem. The first is marked for you.**

**1)**

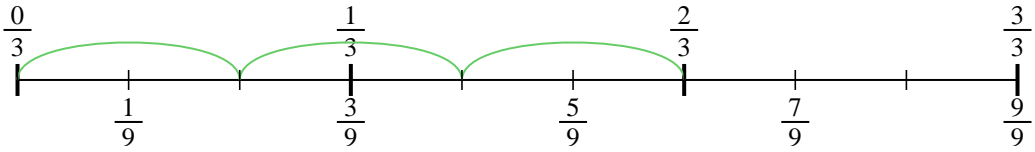

$\frac{2}{3} \div 3$

**2)**

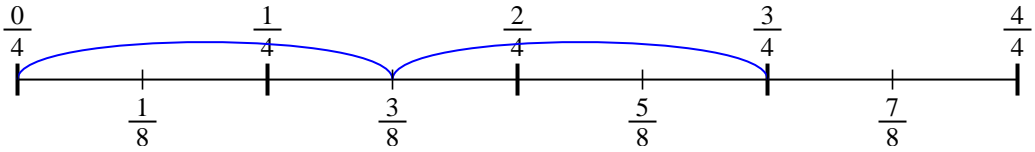

$\frac{3}{4} \div 2$

**3)**

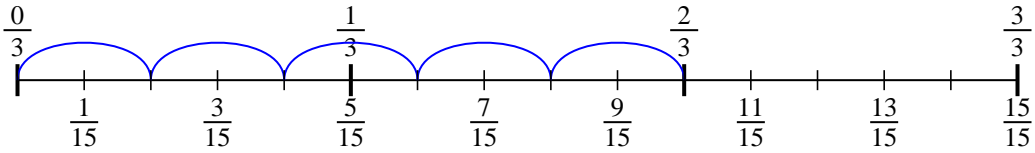

$\frac{2}{3} \div 5$

**4)**

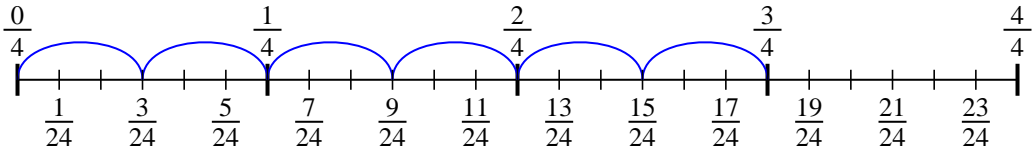

$\frac{3}{4} \div 6$

**5)**

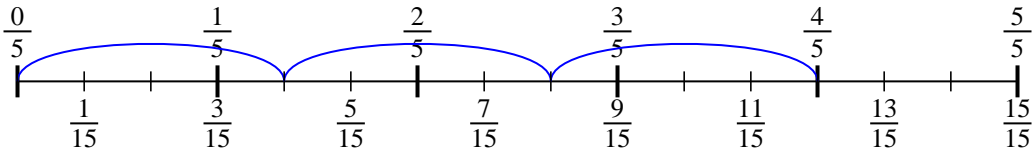

$\frac{4}{5} \div 3$

**6)**

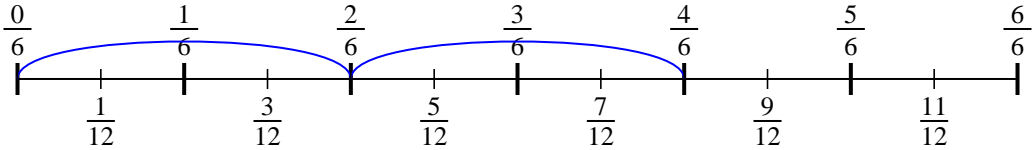

$\frac{4}{6} \div 2$

**7)**

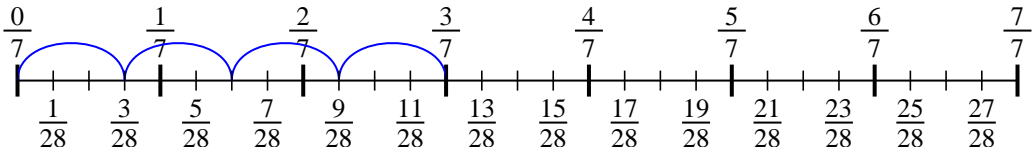

$\frac{3}{7} \div 4$

**8)**

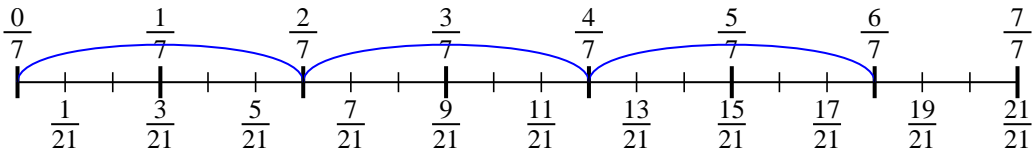

$\frac{6}{7} \div 3$

**9)**

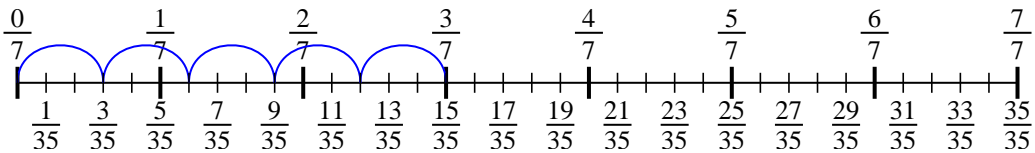

$\frac{3}{7} \div 5$

## Answers

1. $\frac{2}{9}$
2. $\frac{3}{8}$
3. $\frac{2}{15}$
4. $\frac{3}{24}$
5. $\frac{4}{15}$
6. $\frac{4}{12}$
7. $\frac{3}{28}$
8. $\frac{6}{21}$
9. $\frac{3}{35}$



| 1-9 | 89 | 78 | 67 | 56 | 44 | 33 | 22 | 11 | 0 |
|---|---|---|---|---|---|---|---|---|---|

Dividing with a Numberline

Name:

**Use the numberline to solve each problem. The first is marked for you.**

| | | | |
|---|---|---|---|
| $^{3}/_{24}$ | $^{2}/_{15}$ | $^{3}/_{28}$ | $^{2}/_{9}$ |
| $^{6}/_{21}$ | $^{4}/_{12}$ | $^{3}/_{8}$ | $^{3}/_{35}$ |
| $^{4}/_{15}$ | | | |

**1)**

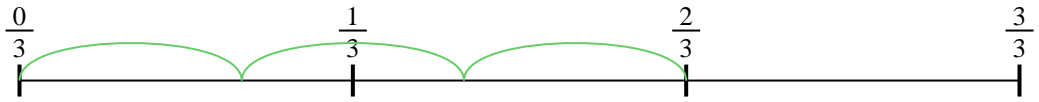

$^{2}/_{3} \div 3$

**2)**

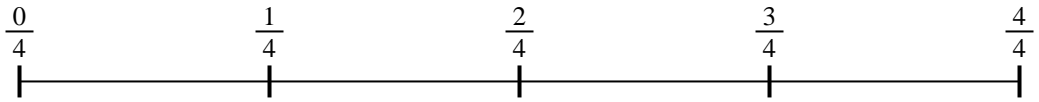

$^{3}/_{4} \div 2$

**3)**

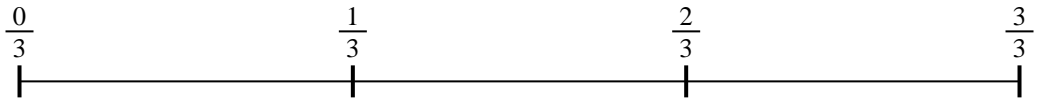

$^{2}/_{3} \div 5$

**4)**

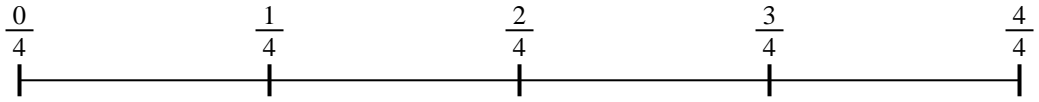

$^{3}/_{4} \div 6$

**5)**

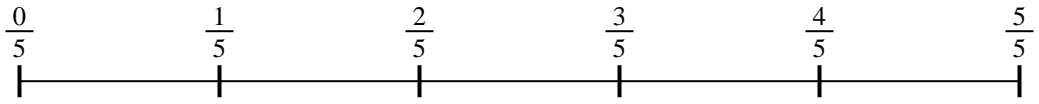

$^{4}/_{5} \div 3$

**6)**

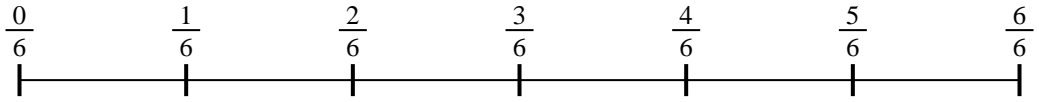

$^{4}/_{6} \div 2$

**7)**

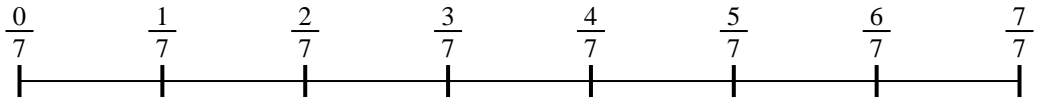

$^{3}/_{7} \div 4$

**8)**

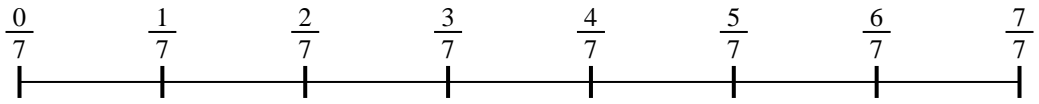

$^{6}/_{7} \div 3$

**9)**

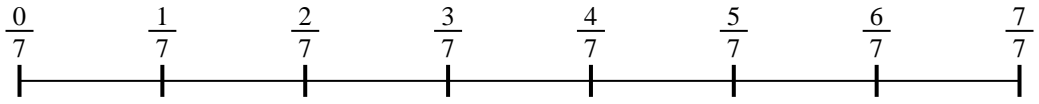

$^{3}/_{7} \div 5$

**Answers**

1. _____
2. _____
3. _____
4. _____
5. _____
6. _____
7. _____
8. _____
9. _____



| 1-9 | 89 | 78 | 67 | 56 | 44 | 33 | 22 | 11 | 0 |
|---|---|---|---|---|---|---|---|---|---|

Dividing with a Numberline

Name:

**Use the numberline to solve each problem. The first is marked for you.**

**1)**

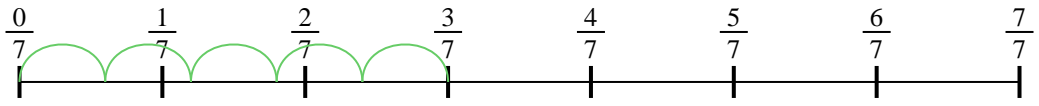

$\frac{3}{7} \div 5$

**2)**

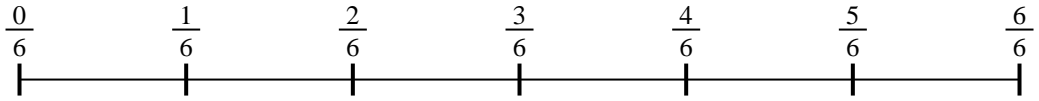

$\frac{2}{6} \div 3$

**3)**

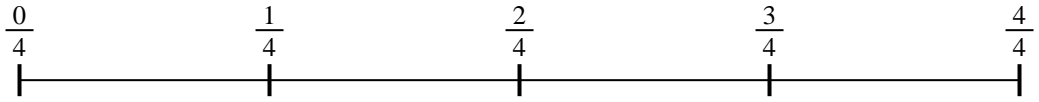

$\frac{2}{4} \div 4$

**4)**

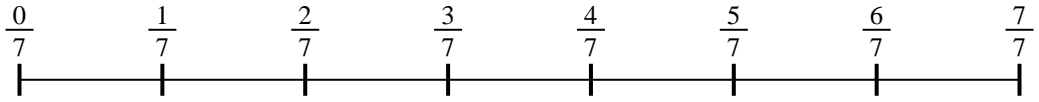

$\frac{2}{7} \div 5$

**5)**

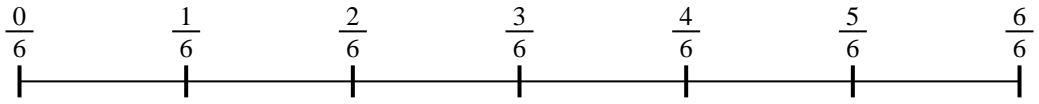

$\frac{4}{6} \div 5$

**6)**

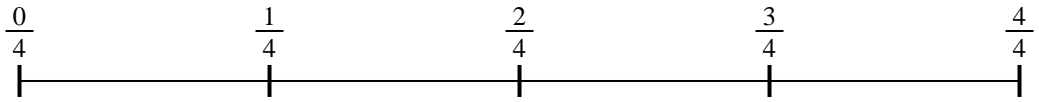

$\frac{2}{4} \div 6$

**7)**

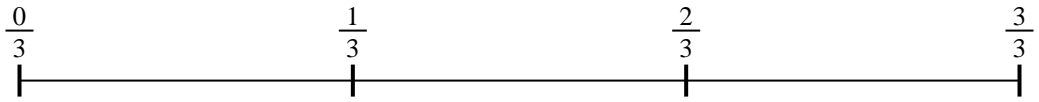

$\frac{2}{3} \div 2$

**8)**

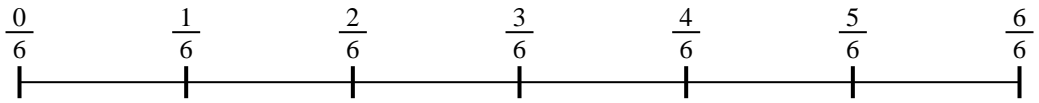

$\frac{5}{6} \div 6$

**9)**

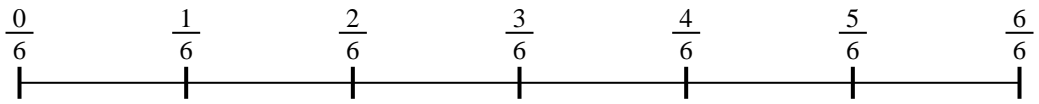

$\frac{4}{6} \div 6$

**Answers**

1. _____
2. _____
3. _____
4. _____
5. _____
6. _____
7. _____
8. _____
9. _____



| 1-9 | 89 | 78 | 67 | 56 | 44 | 33 | 22 | 11 | 0 |
|---|---|---|---|---|---|---|---|---|---|

Dividing with a Numberline

Name: **Answer Key**

**Use the numberline to solve each problem. The first is marked for you.**

**1)**

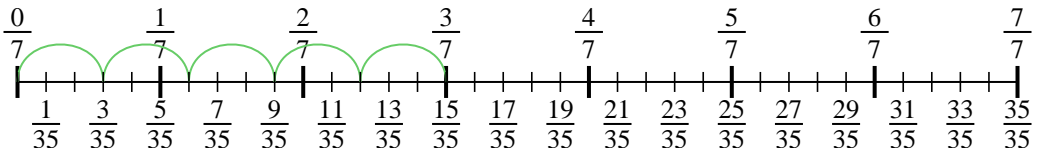

$\frac{3}{7} \div 5$

**2)**

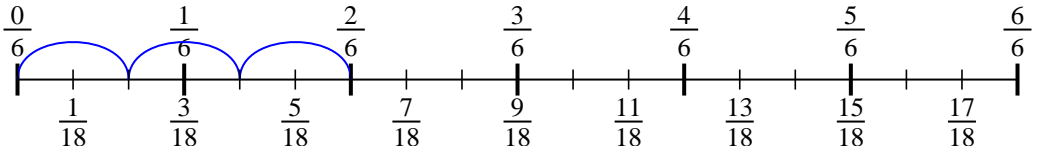

$\frac{2}{6} \div 3$

**3)**

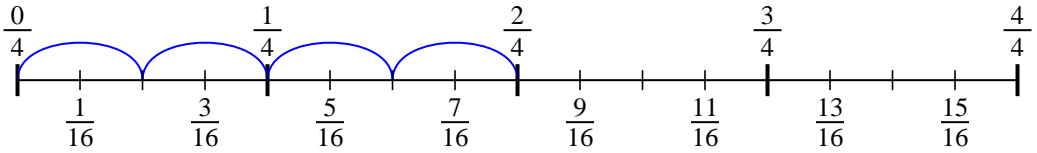

$\frac{2}{4} \div 4$

**4)**

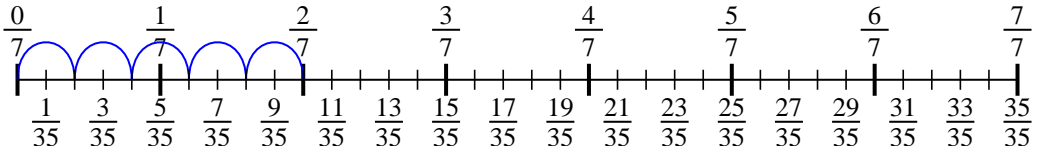

$\frac{2}{7} \div 5$

**5)**

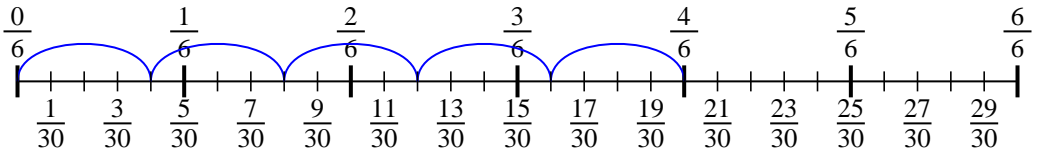

$\frac{4}{6} \div 5$

**6)**

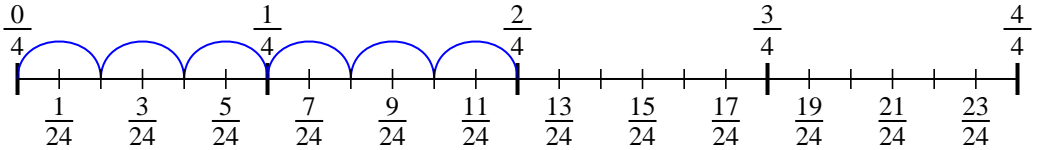

$\frac{2}{4} \div 6$

**7)**

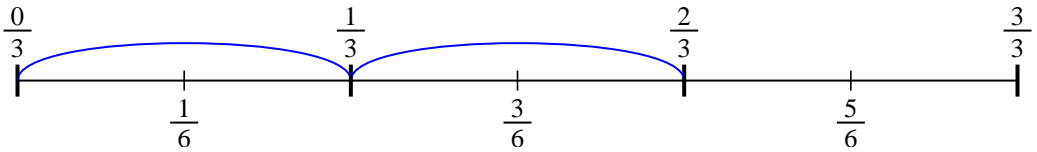

$\frac{2}{3} \div 2$

**8)**

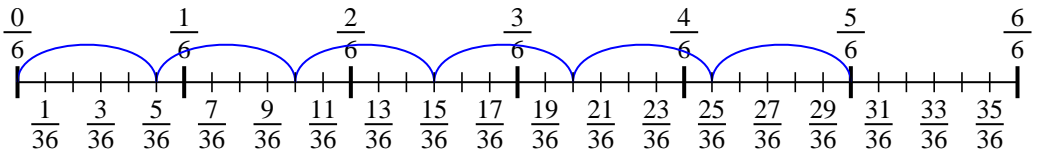

$\frac{5}{6} \div 6$

**9)**

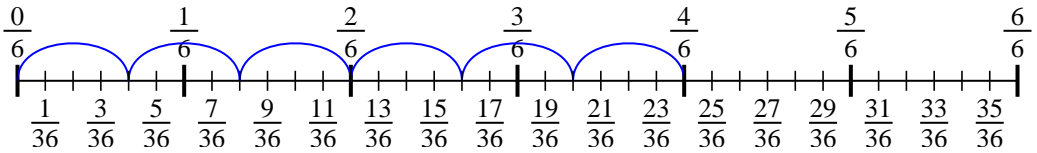

$\frac{4}{6} \div 6$

## Answers

1. $\frac{3}{35}$
2. $\frac{2}{18}$
3. $\frac{2}{16}$
4. $\frac{2}{35}$
5. $\frac{4}{30}$
6. $\frac{2}{24}$
7. $\frac{2}{6}$
8. $\frac{5}{36}$
9. $\frac{4}{36}$



| 1-9 | 89 | 78 | 67 | 56 | 44 | 33 | 22 | 11 | 0 |
|---|---|---|---|---|---|---|---|---|---|

Dividing with a Numberline

Name:

**Use the numberline to solve each problem. The first is marked for you.**

| | | | |
|---|---|---|---|
| $^{2}/_{18}$ | $^{2}/_{24}$ | $^{5}/_{36}$ | $^{2}/_{16}$ |
| $^{4}/_{36}$ | $^{3}/_{35}$ | $^{2}/_{35}$ | $^{4}/_{30}$ |
| $^{2}/_{6}$ | | | |

**1)**

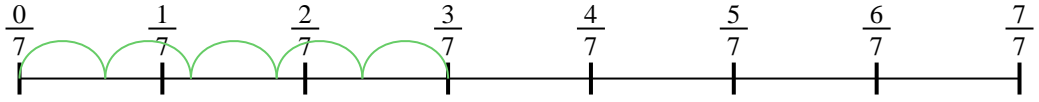

$^{3}/_{7} \div 5$

**2)**

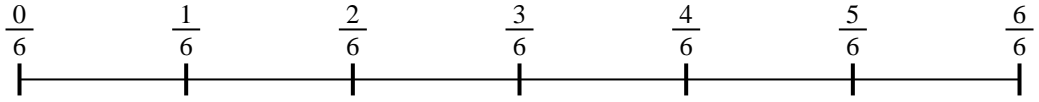

$^{2}/_{6} \div 3$

**3)**

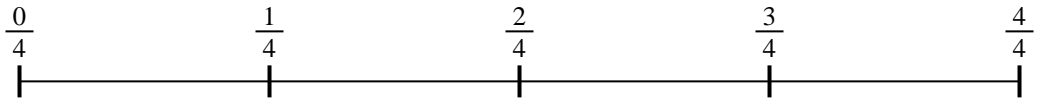

$^{2}/_{4} \div 4$

**4)**

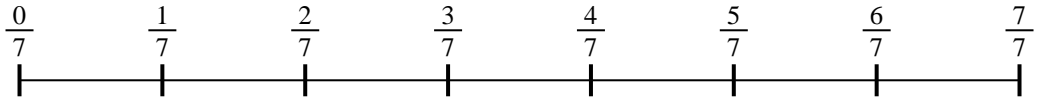

$^{2}/_{7} \div 5$

**5)**

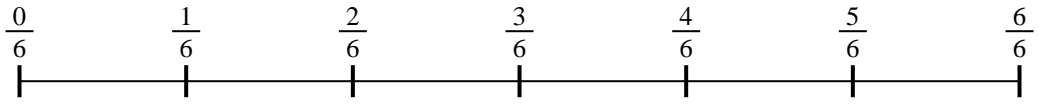

$^{4}/_{6} \div 5$

**6)**

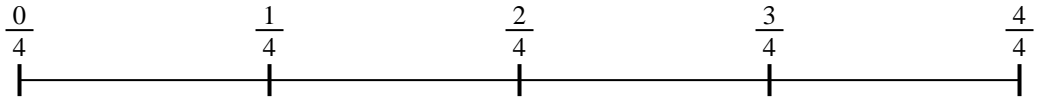

$^{2}/_{4} \div 6$

**7)**

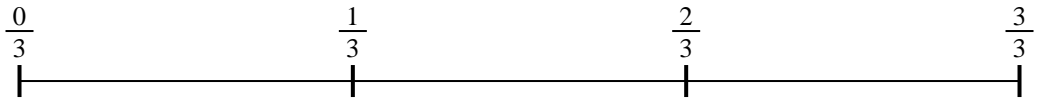

$^{2}/_{3} \div 2$

**8)**

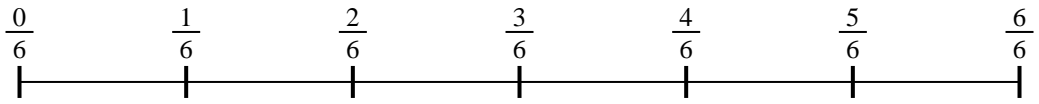

$^{5}/_{6} \div 6$

**9)**

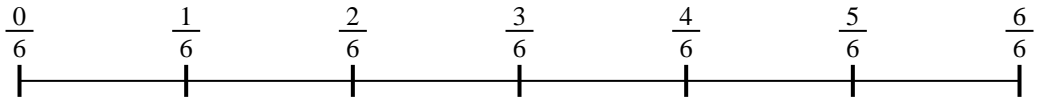

$^{4}/_{6} \div 6$

**Answers**

1. _____
2. _____
3. _____
4. _____
5. _____
6. _____
7. _____
8. _____
9. _____



| 1-9 | 89 | 78 | 67 | 56 | 44 | 33 | 22 | 11 | 0 |
|---|---|---|---|---|---|---|---|---|---|

Dividing with a Numberline

Name:

**Use the numberline to solve each problem. The first is marked for you.**

**1)**

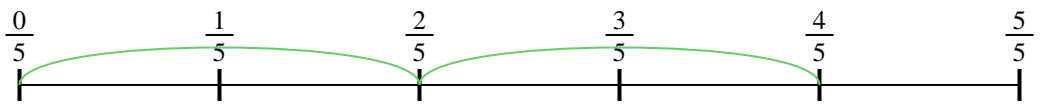

$\frac{4}{5} \div 2$

**2)**

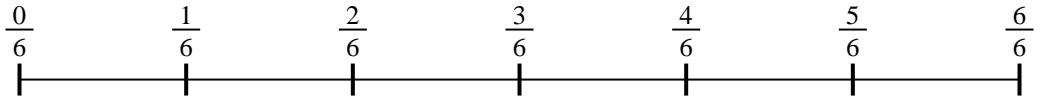

$\frac{5}{6} \div 2$

**3)**

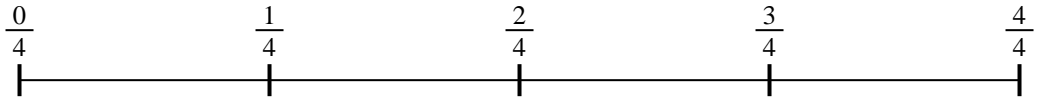

$\frac{3}{4} \div 4$

**4)**

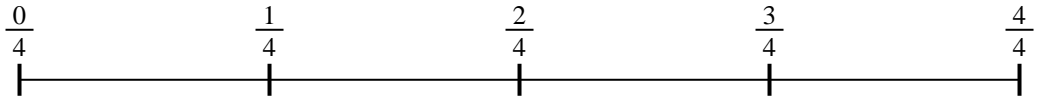

$\frac{3}{4} \div 3$

**5)**

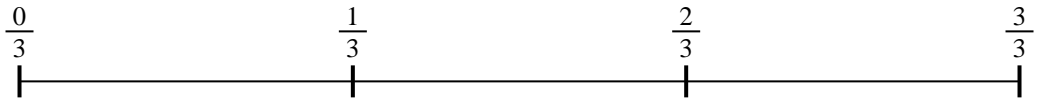

$\frac{2}{3} \div 3$

**6)**

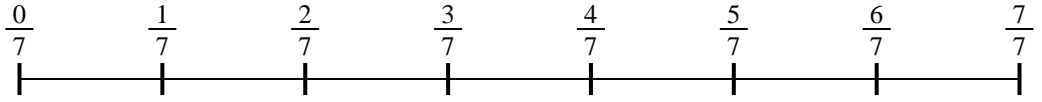

$\frac{6}{7} \div 6$

**7)**

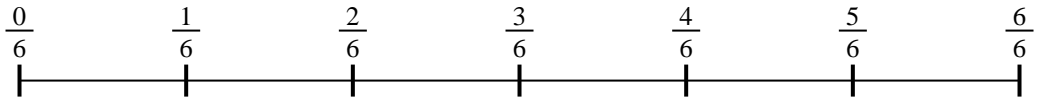

$\frac{4}{6} \div 3$

**8)**

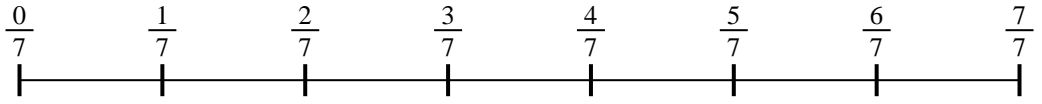

$\frac{6}{7} \div 2$

**9)**

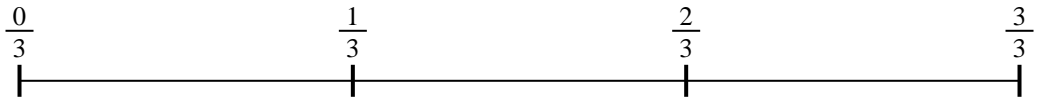

$\frac{2}{3} \div 5$

**Answers**

1. _____
2. _____
3. _____
4. _____
5. _____
6. _____
7. _____
8. _____
9. _____



| 1-9 | 89 | 78 | 67 | 56 | 44 | 33 | 22 | 11 | 0 |
|---|---|---|---|---|---|---|---|---|---|

Dividing with a Numberline

Name: **Answer Key**

**Use the numberline to solve each problem. The first is marked for you.**

**1)**

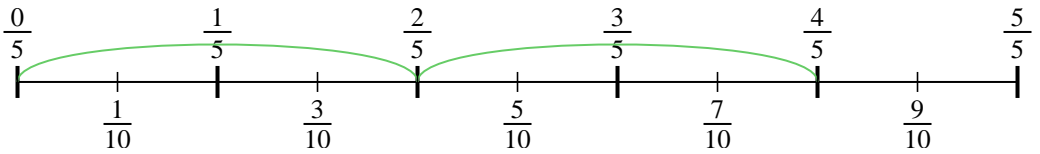

$\frac{4}{5} \div 2$

**2)**

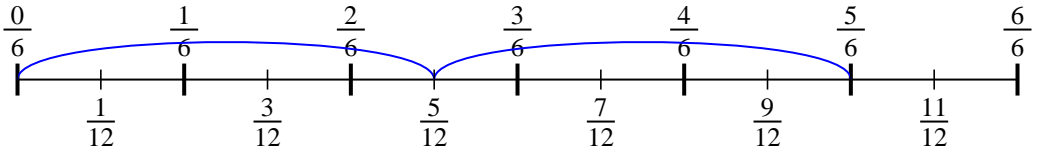

$\frac{5}{6} \div 2$

**3)**

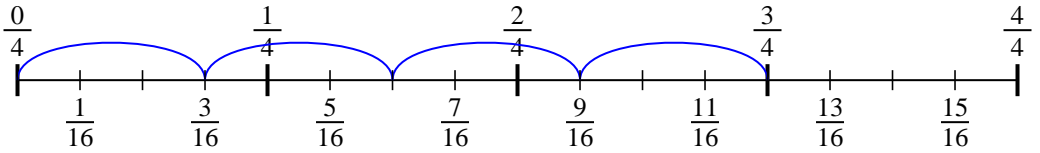

$\frac{3}{4} \div 4$

**4)**

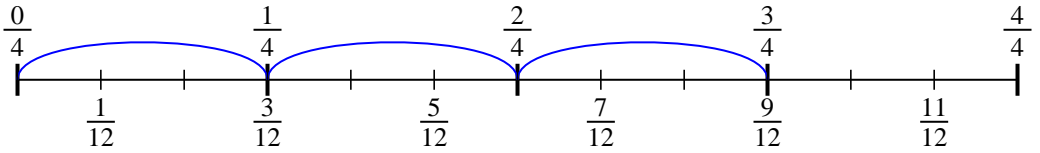

$\frac{3}{4} \div 3$

**5)**

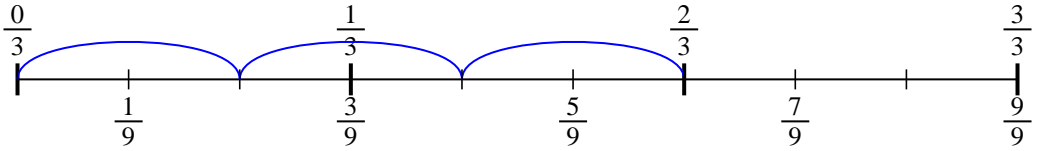

$\frac{2}{3} \div 3$

**6)**

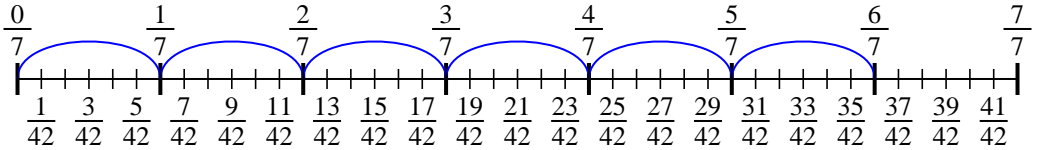

$\frac{6}{7} \div 6$

**7)**

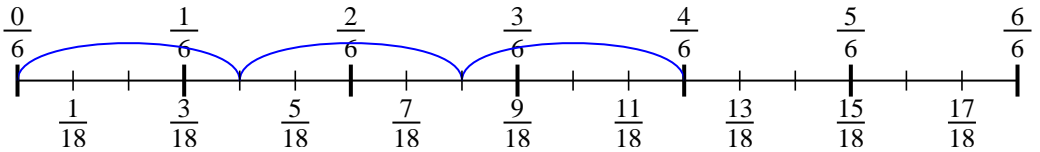

$\frac{4}{6} \div 3$

**8)**

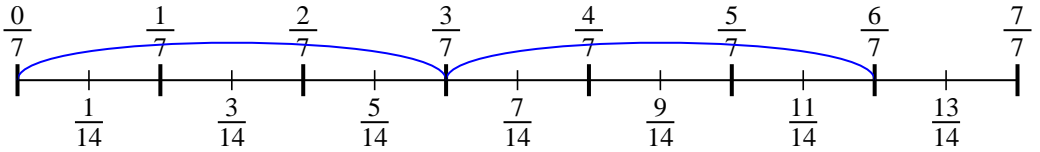

$\frac{6}{7} \div 2$

**9)**

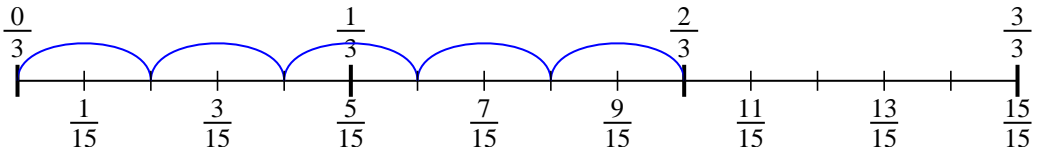

$\frac{2}{3} \div 5$

**Answers**

1. $\frac{4}{10}$
2. $\frac{5}{12}$
3. $\frac{3}{16}$
4. $\frac{3}{12}$
5. $\frac{2}{9}$
6. $\frac{6}{42}$
7. $\frac{4}{18}$
8. $\frac{6}{14}$
9. $\frac{2}{15}$

| | | | | | | | | | |
|---|---|---|---|---|---|---|---|---|---|
| 1-9 | 89 | 78 | 67 | 56 | 44 | 33 | 22 | 11 | 0 |

Dividing with a Numberline

Name:

**Use the numberline to solve each problem. The first is marked for you.**

| | | | |
|---|---|---|---|
| $^{6}/_{14}$ | $^{4}/_{10}$ | $^{3}/_{12}$ | $^{2}/_{9}$ |
| $^{2}/_{15}$ | $^{6}/_{42}$ | $^{4}/_{18}$ | $^{3}/_{16}$ |
| $^{5}/_{12}$ | | | |

**1)**

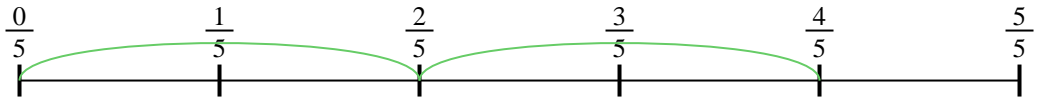

$^{4}/_{5} \div 2$

**2)**

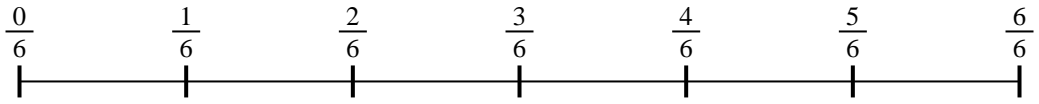

$^{5}/_{6} \div 2$

**3)**

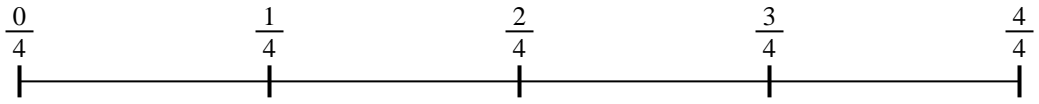

$^{3}/_{4} \div 4$

**4)**

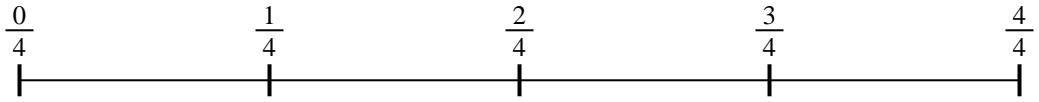

$^{3}/_{4} \div 3$

**5)**

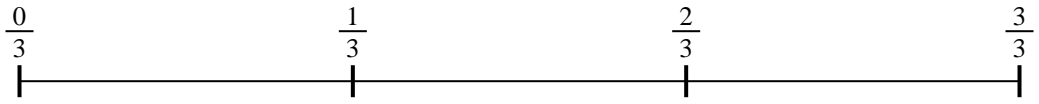

$^{2}/_{3} \div 3$

**6)**

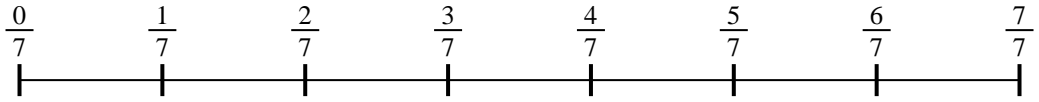

$^{6}/_{7} \div 6$

**7)**

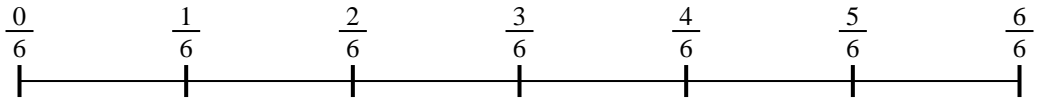

$^{4}/_{6} \div 3$

**8)**

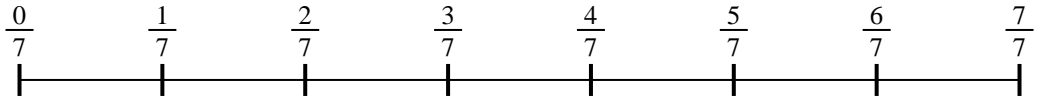

$^{6}/_{7} \div 2$

**9)**

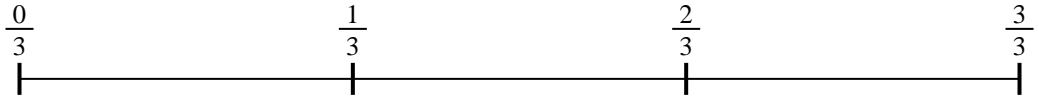

$^{2}/_{3} \div 5$

**Answers**

1. _____
2. _____
3. _____
4. _____
5. _____
6. _____
7. _____
8. _____
9. _____



| 1-9 | 89 | 78 | 67 | 56 | 44 | 33 | 22 | 11 | 0 |
|---|---|---|---|---|---|---|---|---|---|

Dividing with a Numberline

Name:

**Use the numberline to solve each problem. The first is marked for you.**

**1)**

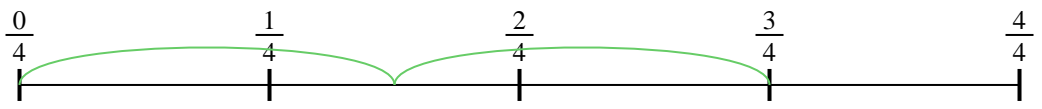

$\frac{3}{4} \div 2$

**2)**

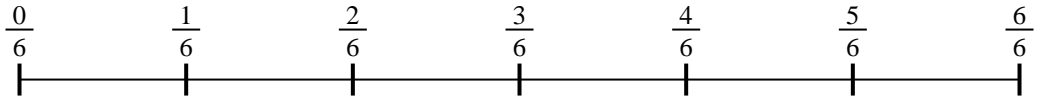

$\frac{3}{6} \div 5$

**3)**

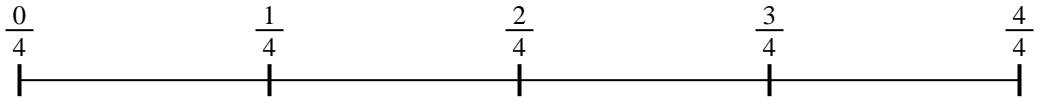

$\frac{2}{4} \div 3$

**4)**

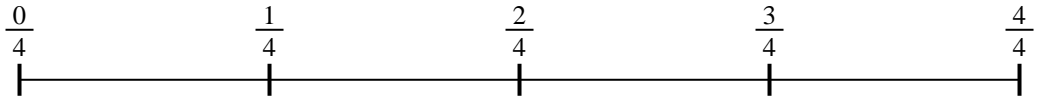

$\frac{2}{4} \div 6$

**5)**

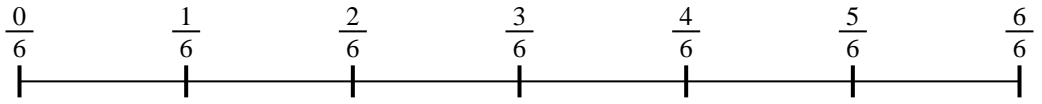

$\frac{4}{6} \div 4$

**6)**

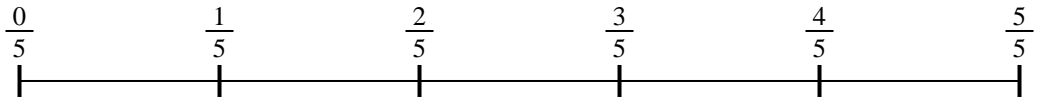

$\frac{2}{5} \div 4$

**7)**

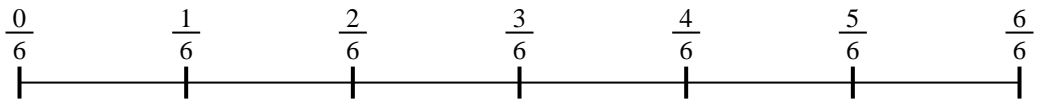

$\frac{3}{6} \div 4$

**8)**

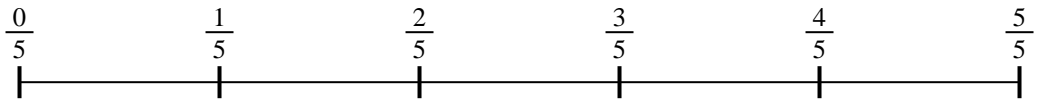

$\frac{3}{5} \div 6$

**9)**

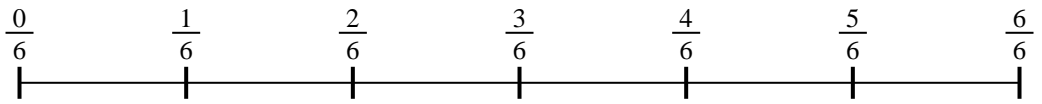

$\frac{3}{6} \div 3$

**Answers**

1. _____
2. _____
3. _____
4. _____
5. _____
6. _____
7. _____
8. _____
9. _____



| 1-9 | 89 | 78 | 67 | 56 | 44 | 33 | 22 | 11 | 0 |
|---|---|---|---|---|---|---|---|---|---|

Dividing with a Numberline

Name: **Answer Key**

**Use the numberline to solve each problem. The first is marked for you.**

**1)**

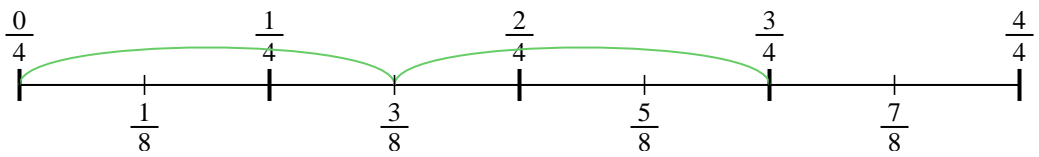

$\frac{3}{4} \div 2$

**2)**

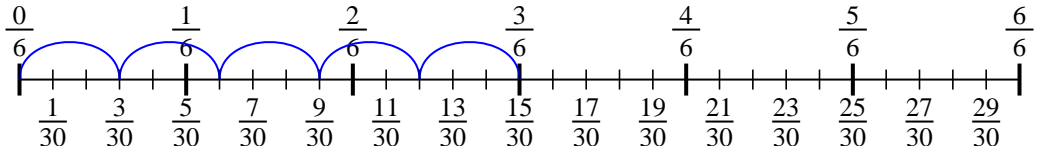

$\frac{3}{6} \div 5$

**3)**

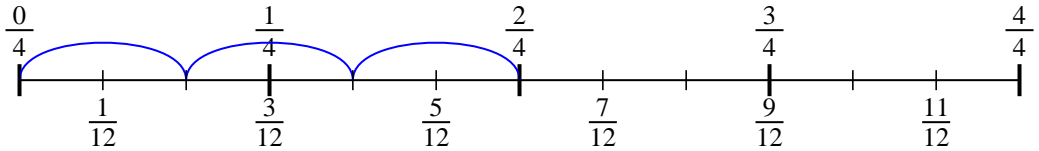

$\frac{2}{4} \div 3$

**4)**

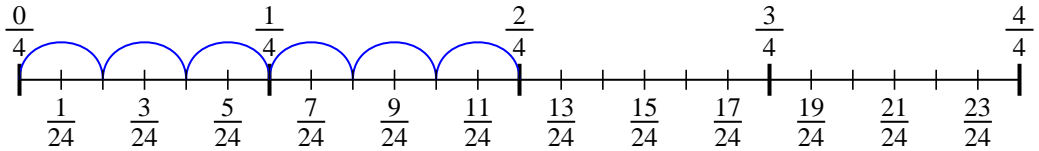

$\frac{2}{4} \div 6$

**5)**

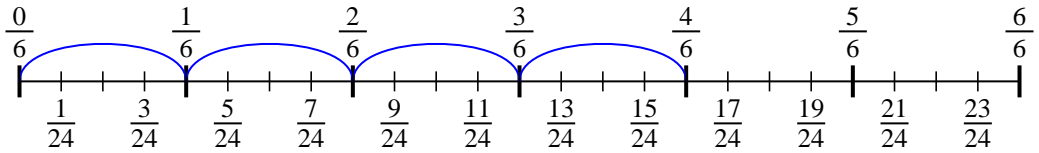

$\frac{4}{6} \div 4$

**6)**

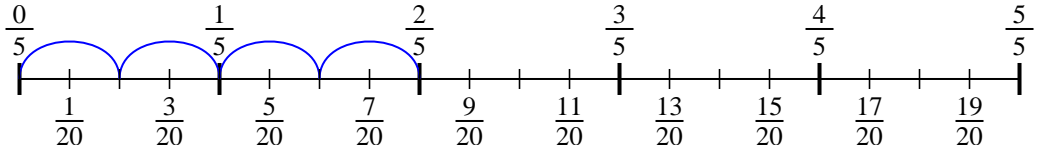

$\frac{2}{5} \div 4$

**7)**

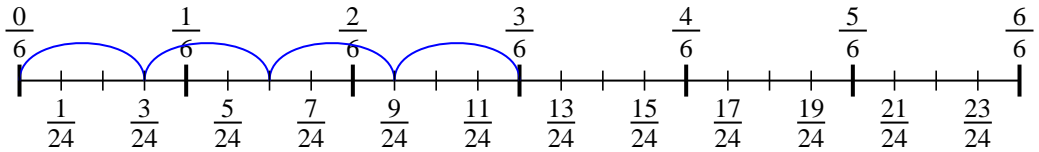

$\frac{3}{6} \div 4$

**8)**

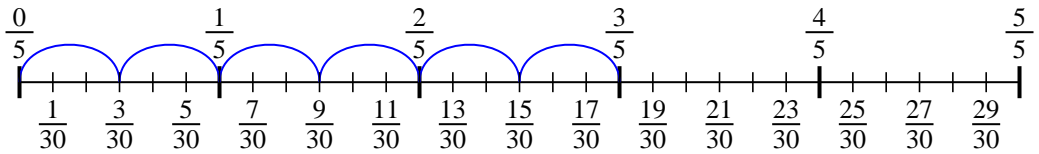

$\frac{3}{5} \div 6$

**9)**

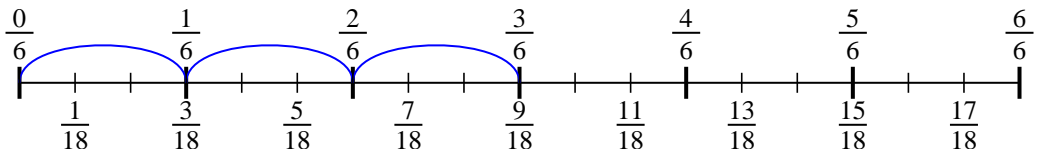

$\frac{3}{6} \div 3$

## Answers

1. $\frac{3}{8}$
2. $\frac{3}{30}$
3. $\frac{2}{12}$
4. $\frac{2}{24}$
5. $\frac{4}{24}$
6. $\frac{2}{20}$
7. $\frac{3}{24}$
8. $\frac{3}{30}$
9. $\frac{3}{18}$

| 1-9 | 89 | 78 | 67 | 56 | 44 | 33 | 22 | 11 | 0 |
|---|---|---|---|---|---|---|---|---|---|

Dividing with a Numberline

Name:

**Use the numberline to solve each problem. The first is marked for you.**

| | | | |
|---|---|---|---|
| $^{3}/_{24}$ | $^{3}/_{30}$ | $^{2}/_{20}$ | $^{3}/_{30}$ |
| $^{4}/_{24}$ | $^{2}/_{12}$ | $^{3}/_{8}$ | $^{2}/_{24}$ |
| $^{3}/_{18}$ | | | |

**1)**

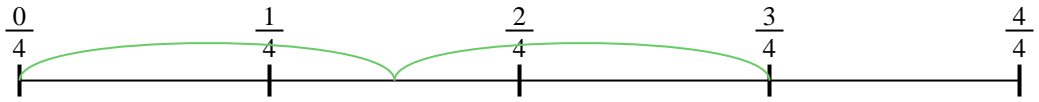

$^{3}/_{4} \div 2$

**2)**

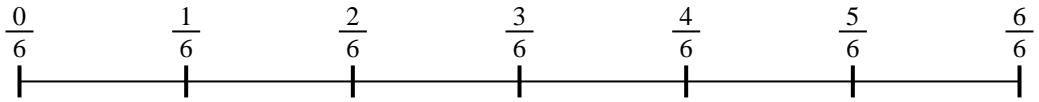

$^{3}/_{6} \div 5$

**3)**

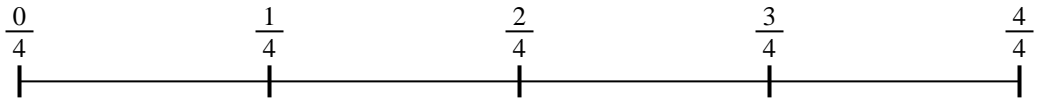

$^{2}/_{4} \div 3$

**4)**

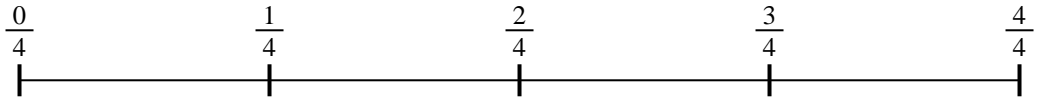

$^{2}/_{4} \div 6$

**5)**

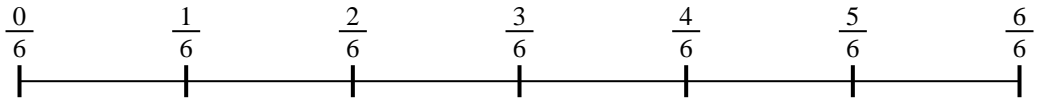

$^{4}/_{6} \div 4$

**6)**

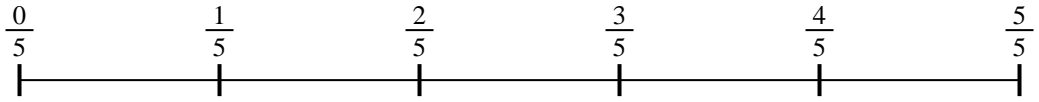

$^{2}/_{5} \div 4$

**7)**

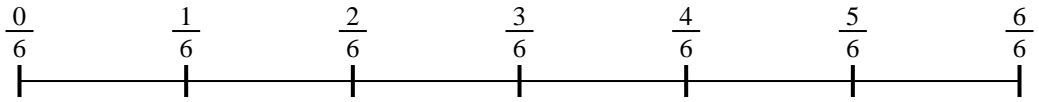

$^{3}/_{6} \div 4$

**8)**

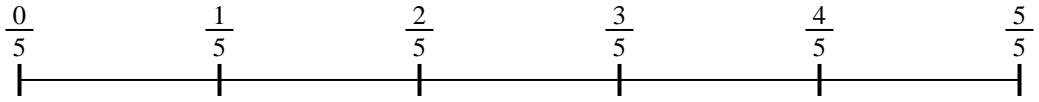

$^{3}/_{5} \div 6$

**9)**

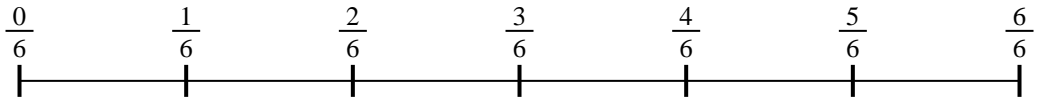

$^{3}/_{6} \div 3$

**Answers**

1. _____
2. _____
3. _____
4. _____
5. _____
6. _____
7. _____
8. _____
9. _____



| 1-9 | 89 | 78 | 67 | 56 | 44 | 33 | 22 | 11 | 0 |
|---|---|---|---|---|---|---|---|---|---|

Dividing with a Numberline

Name:

**Use the numberline to solve each problem. The first is marked for you.**

**1)**

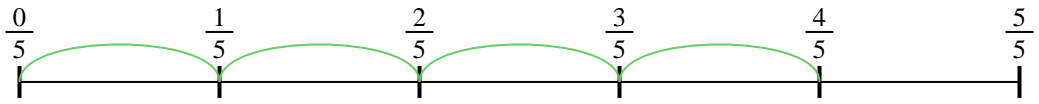

$\frac{4}{5} \div 4$

**2)**

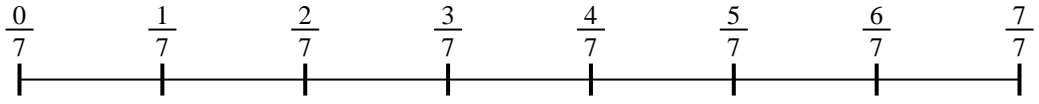

$\frac{3}{7} \div 2$

**3)**

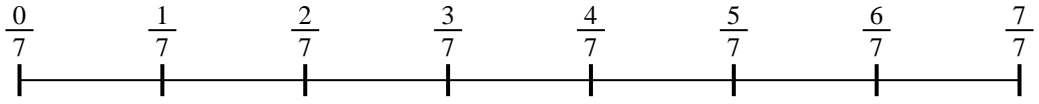

$\frac{2}{7} \div 6$

**4)**

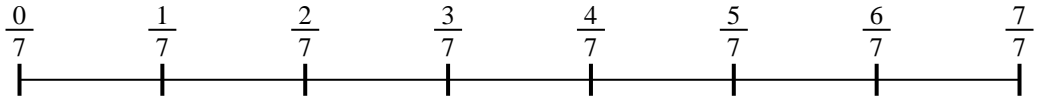

$\frac{5}{7} \div 2$

**5)**

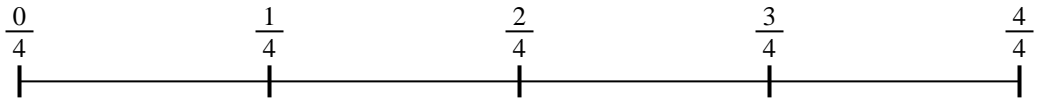

$\frac{2}{4} \div 4$

**6)**

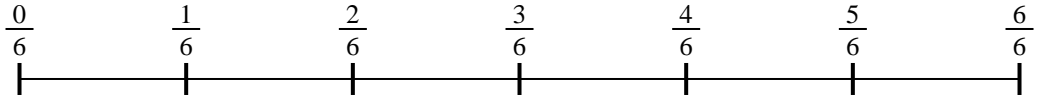

$\frac{4}{6} \div 6$

**7)**

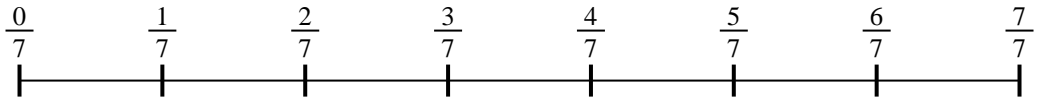

$\frac{2}{7} \div 2$

**8)**

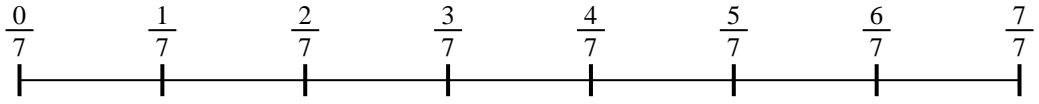

$\frac{2}{7} \div 3$

**9)**

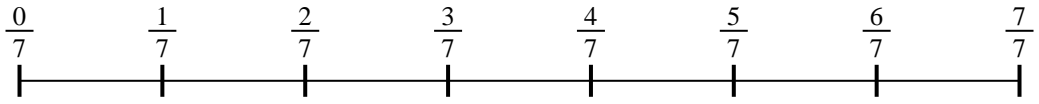

$\frac{6}{7} \div 6$

**Answers**

1. _____
2. _____
3. _____
4. _____
5. _____
6. _____
7. _____
8. _____
9. _____



| 1-9 | 89 | 78 | 67 | 56 | 44 | 33 | 22 | 11 | 0 |
|---|---|---|---|---|---|---|---|---|---|

Dividing with a Numberline

Name: **Answer Key**

**Use the numberline to solve each problem. The first is marked for you.**

**1)**

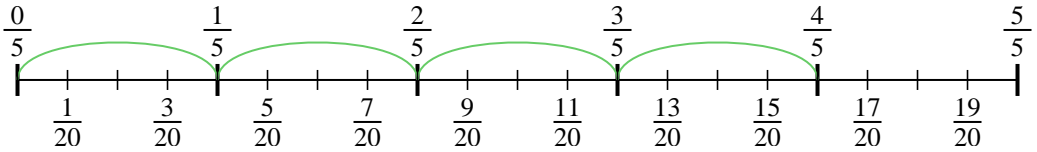

$\frac{4}{5} \div 4$

**2)**

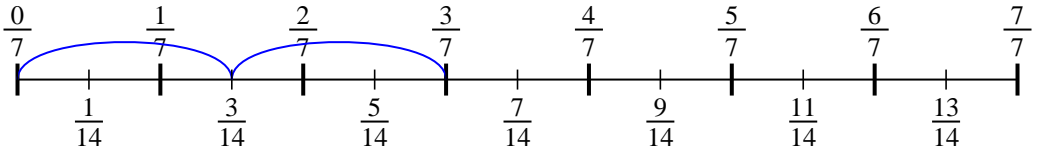

$\frac{3}{7} \div 2$

**3)**

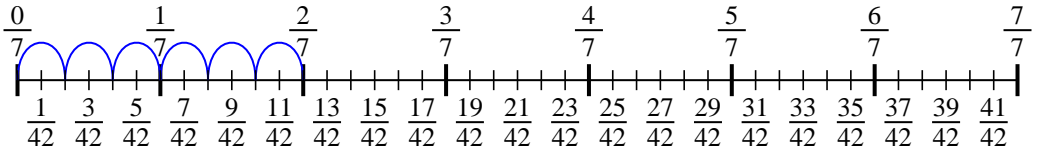

$\frac{2}{7} \div 6$

**4)**

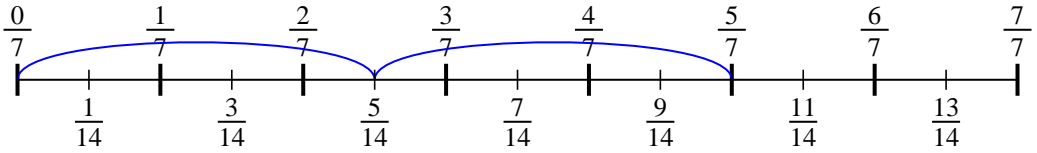

$\frac{5}{7} \div 2$

**5)**

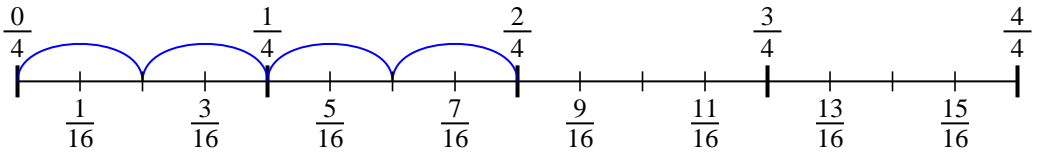

$\frac{2}{4} \div 4$

**6)**

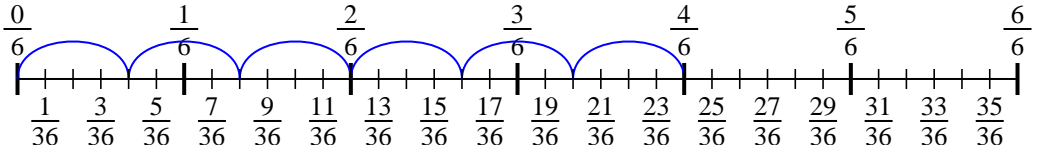

$\frac{4}{6} \div 6$

**7)**

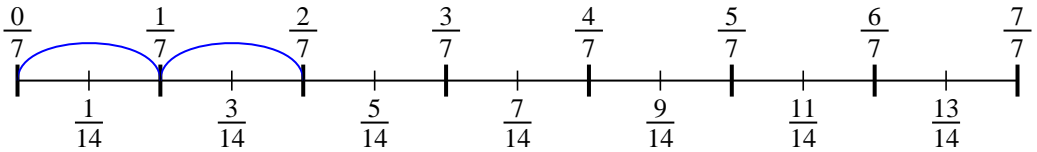

$\frac{2}{7} \div 2$

**8)**

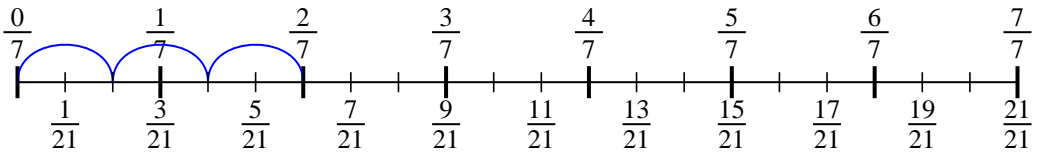

$\frac{2}{7} \div 3$

**9)**

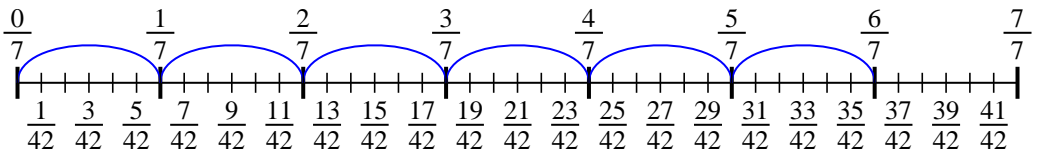

$\frac{6}{7} \div 6$

## Answers

1. $\frac{4}{20}$
2. $\frac{3}{14}$
3. $\frac{2}{42}$
4. $\frac{5}{14}$
5. $\frac{2}{16}$
6. $\frac{4}{36}$
7. $\frac{2}{14}$
8. $\frac{2}{21}$
9. $\frac{6}{42}$



| 1-9 | 89 | 78 | 67 | 56 | 44 | 33 | 22 | 11 | 0 |
|---|---|---|---|---|---|---|---|---|---|

Dividing with a Numberline

Name:

**Use the numberline to solve each problem. The first is marked for you.**

| | | | |
|---|---|---|---|
| $^{2}/_{21}$ | $^{4}/_{20}$ | $^{3}/_{14}$ | $^{4}/_{36}$ |
| $^{2}/_{16}$ | $^{6}/_{42}$ | $^{2}/_{14}$ | $^{5}/_{14}$ |
| $^{2}/_{42}$ | | | |

**1)**

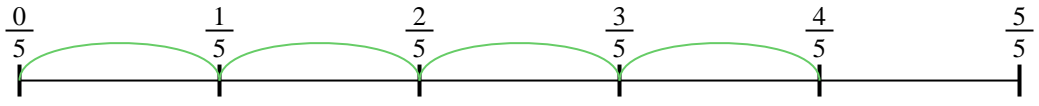

$^{4}/_{5} \div 4$

**2)**

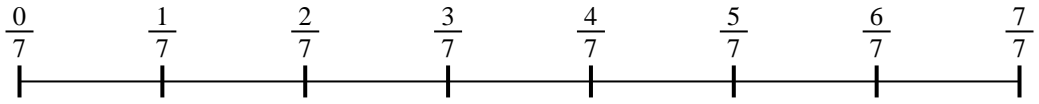

$^{3}/_{7} \div 2$

**3)**

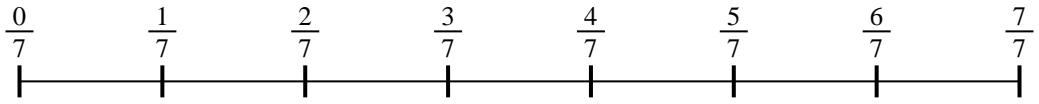

$^{2}/_{7} \div 6$

**4)**

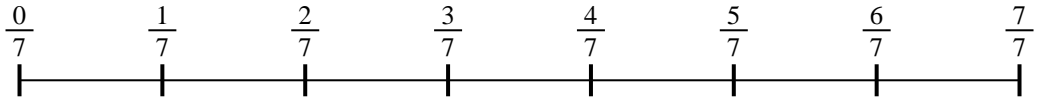

$^{5}/_{7} \div 2$

**5)**

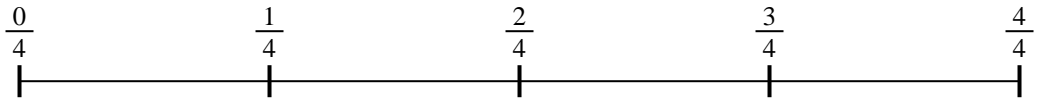

$^{2}/_{4} \div 4$

**6)**

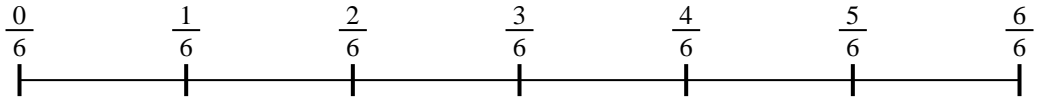

$^{4}/_{6} \div 6$

**7)**

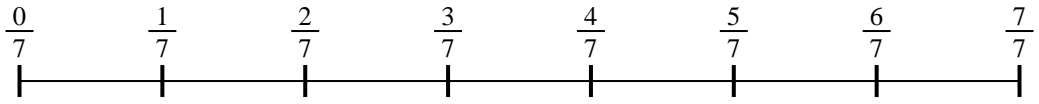

$^{2}/_{7} \div 2$

**8)**

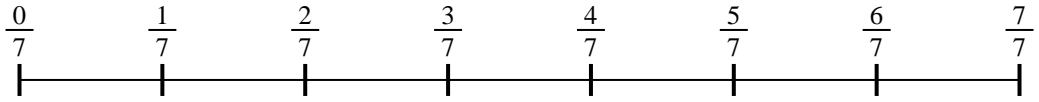

$^{2}/_{7} \div 3$

**9)**

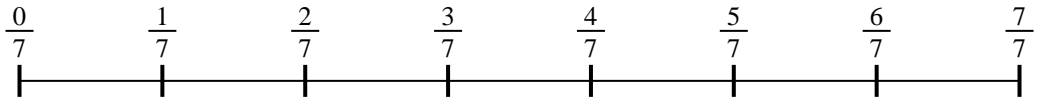

$^{6}/_{7} \div 6$

**Answers**

1. _____
2. _____
3. _____
4. _____
5. _____
6. _____
7. _____
8. _____
9. _____



| 1-9 | 89 | 78 | 67 | 56 | 44 | 33 | 22 | 11 | 0 |
|---|---|---|---|---|---|---|---|---|---|

Dividing with a Numberline

Name:

**Use the numberline to solve each problem. The first is marked for you.**

**1)**

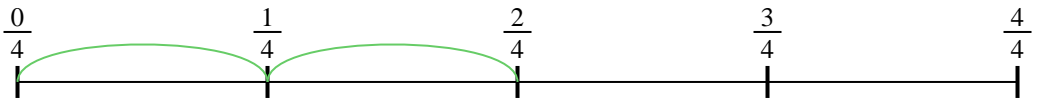

$^{2}/_{4} \div 2$

**2)**

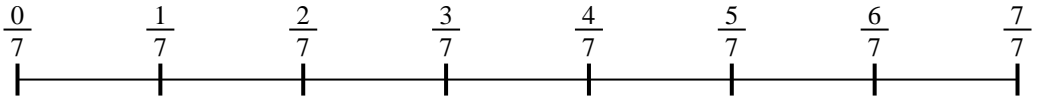

$^{6}/_{7} \div 2$

**3)**

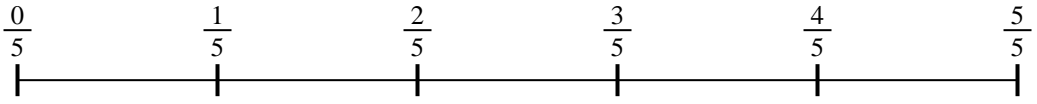

$^{2}/_{5} \div 3$

**4)**

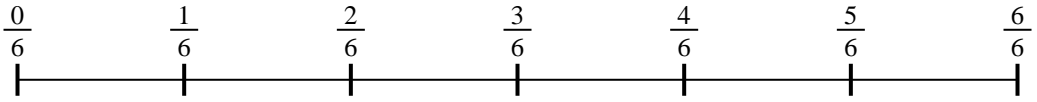

$^{5}/_{6} \div 2$

**5)**

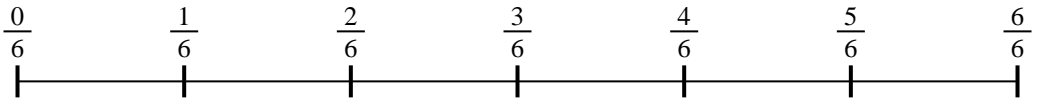

$^{3}/_{6} \div 3$

**6)**

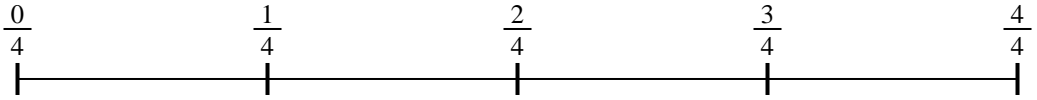

$^{3}/_{4} \div 4$

**7)**

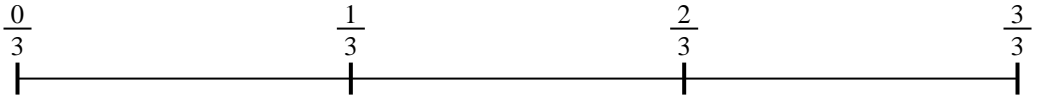

$^{2}/_{3} \div 4$

**8)**

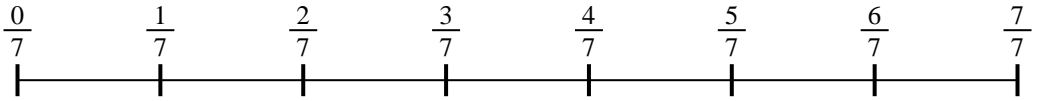

$^{2}/_{7} \div 5$

**9)**

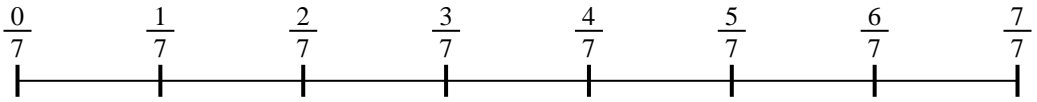

$^{3}/_{7} \div 2$

**Answers**

1. _____
2. _____
3. _____
4. _____
5. _____
6. _____
7. _____
8. _____
9. _____



| 1-9 | 89 | 78 | 67 | 56 | 44 | 33 | 22 | 11 | 0 |
|---|---|---|---|---|---|---|---|---|---|

Dividing with a Numberline

Name: **Answer Key**

**Use the numberline to solve each problem. The first is marked for you.**

**1)**

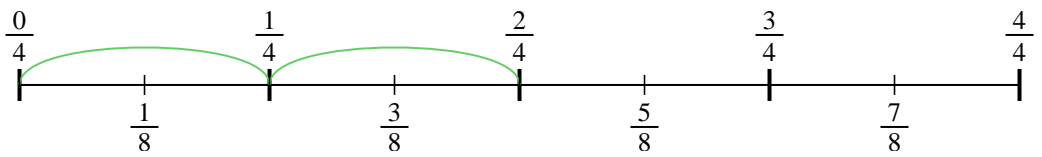

$\frac{2}{4} \div 2$

**2)**

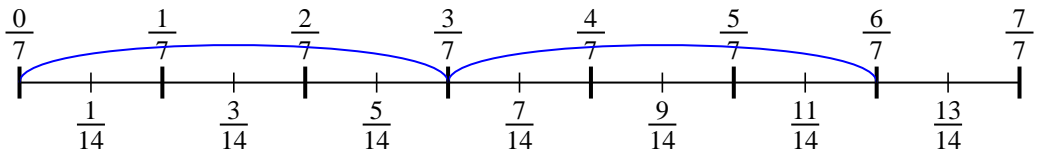

$\frac{6}{7} \div 2$

**3)**

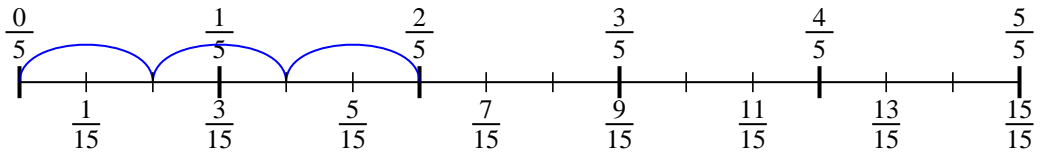

$\frac{2}{5} \div 3$

**4)**

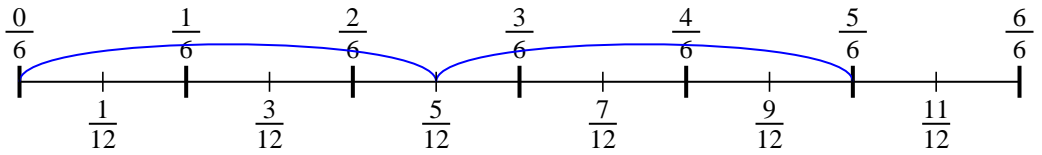

$\frac{5}{6} \div 2$

**5)**

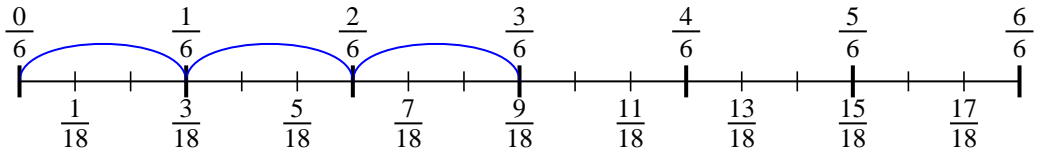

$\frac{3}{6} \div 3$

**6)**

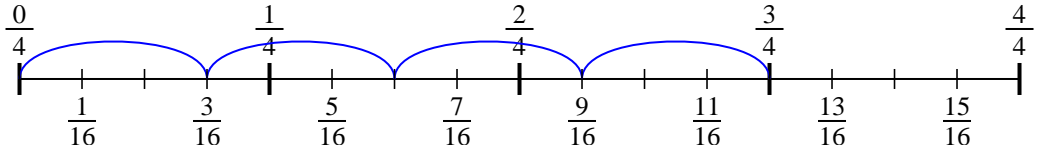

$\frac{3}{4} \div 4$

**7)**

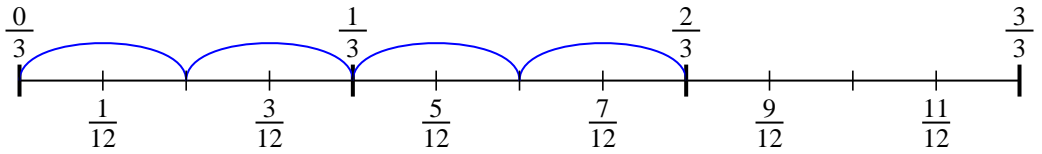

$\frac{2}{3} \div 4$

**8)**

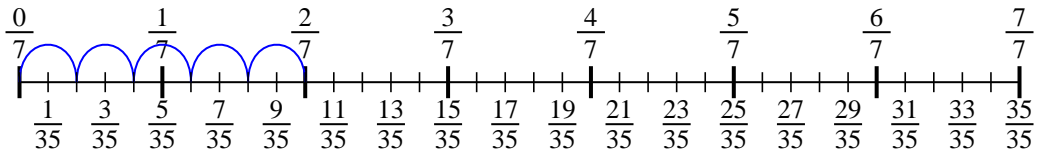

$\frac{2}{7} \div 5$

**9)**

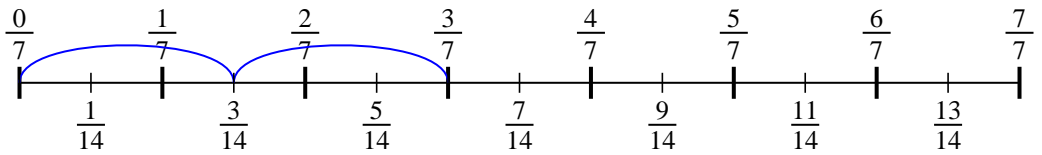

$\frac{3}{7} \div 2$

## Answers

1. $\frac{2}{8}$
2. $\frac{6}{14}$
3. $\frac{2}{15}$
4. $\frac{5}{12}$
5. $\frac{3}{18}$
6. $\frac{3}{16}$
7. $\frac{2}{12}$
8. $\frac{2}{35}$
9. $\frac{3}{14}$

| 1-9 | 89 | 78 | 67 | 56 | 44 | 33 | 22 | 11 | 0 |
|---|---|---|---|---|---|---|---|---|---|

Dividing with a Numberline

Name:

**Use the numberline to solve each problem. The first is marked for you.**

| | | | |
|---|---|---|---|
| $^{2}/_{15}$ | $^{2}/_{8}$ | $^{2}/_{35}$ | $^{5}/_{12}$ |
| $^{2}/_{12}$ | $^{3}/_{18}$ | $^{6}/_{14}$ | $^{3}/_{14}$ |
| $^{3}/_{16}$ | | | |

**1)**

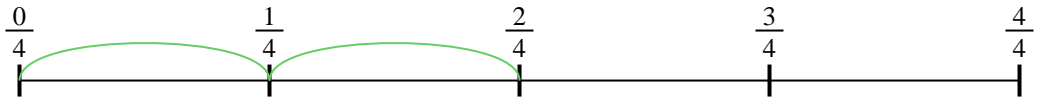

$^{2}/_{4} \div 2$

**2)**

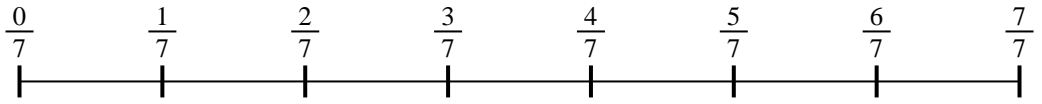

$^{6}/_{7} \div 2$

**3)**

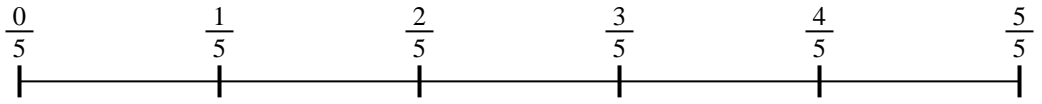

$^{2}/_{5} \div 3$

**4)**

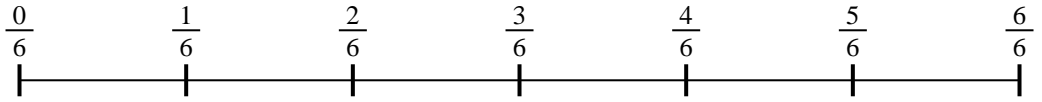

$^{5}/_{6} \div 2$

**5)**

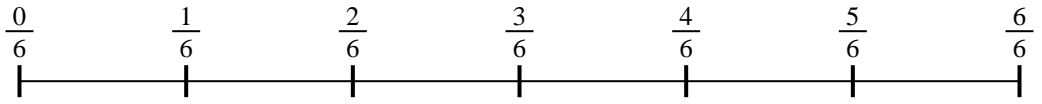

$^{3}/_{6} \div 3$

**6)**

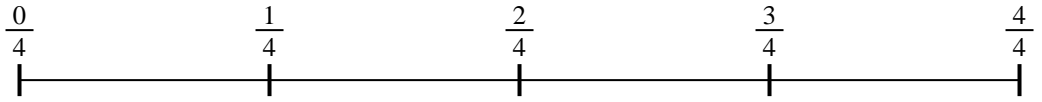

$^{3}/_{4} \div 4$

**7)**

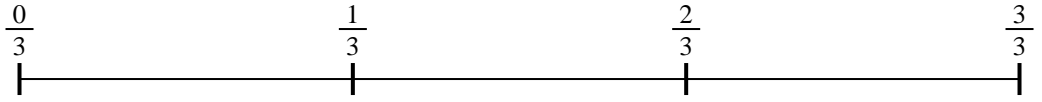

$^{2}/_{3} \div 4$

**8)**

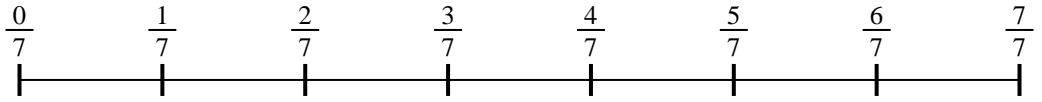

$^{2}/_{7} \div 5$

**9)**

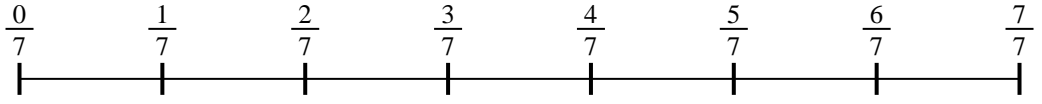

$^{3}/_{7} \div 2$

**Answers**

1. _____
2. _____
3. _____
4. _____
5. _____
6. _____
7. _____
8. _____
9. _____



| 1-9 | 89 | 78 | 67 | 56 | 44 | 33 | 22 | 11 | 0 |
|---|---|---|---|---|---|---|---|---|---|

Dividing with a Numberline Name:

**Use the numberline to solve each problem. The first is marked for you.**

**1)**

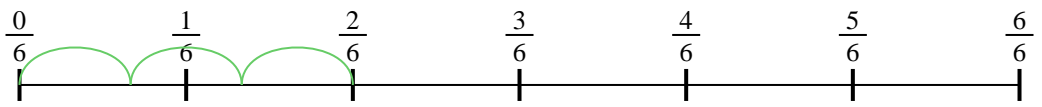

$\frac{2}{6} \div 3$

**2)**

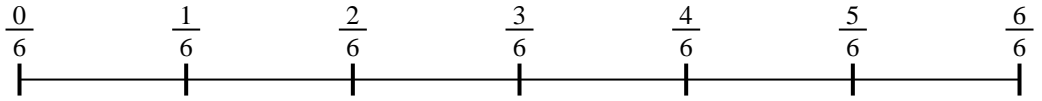

$\frac{2}{6} \div 6$

**3)**

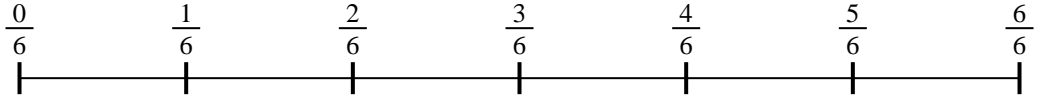

$\frac{3}{6} \div 2$

**4)**

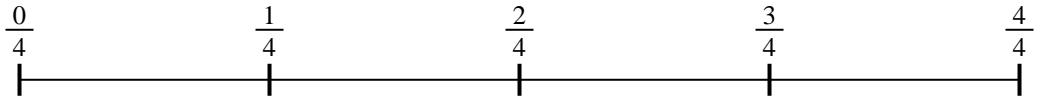

$\frac{2}{4} \div 2$

**5)**

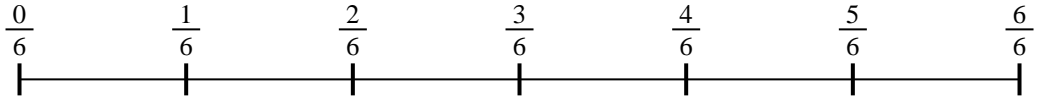

$\frac{4}{6} \div 5$

**6)**

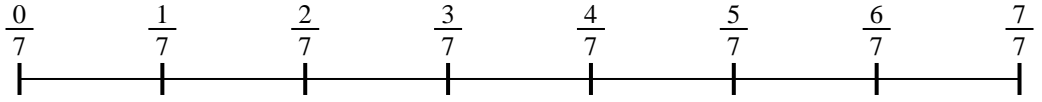

$\frac{6}{7} \div 5$

**7)**

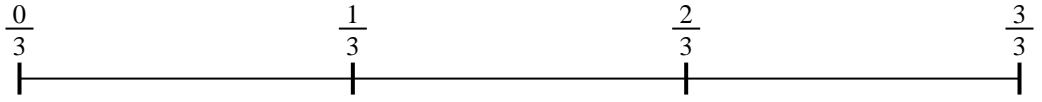

$\frac{2}{3} \div 4$

**8)**

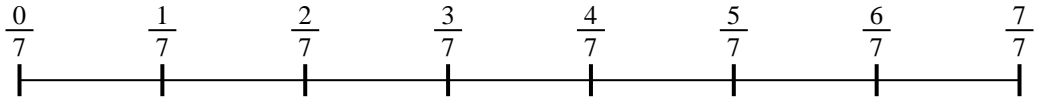

$\frac{5}{7} \div 5$

**9)**

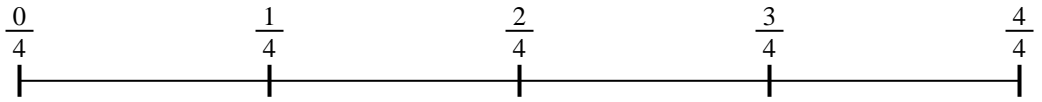

$\frac{3}{4} \div 3$

**Answers**

1. _____
2. _____
3. _____
4. _____
5. _____
6. _____
7. _____
8. _____
9. _____



| 1-9 | 89 | 78 | 67 | 56 | 44 | 33 | 22 | 11 | 0 |
|---|---|---|---|---|---|---|---|---|---|

Dividing with a Numberline

Name: **Answer Key**

**Use the numberline to solve each problem. The first is marked for you.**

**1)**

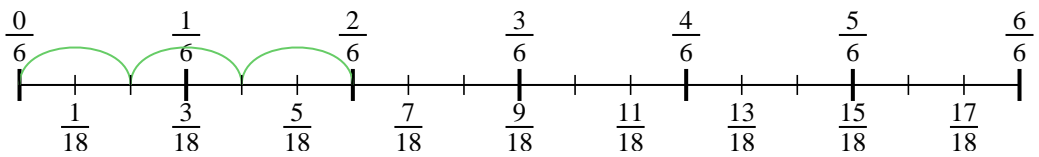

$\frac{2}{6} \div 3$

**2)**

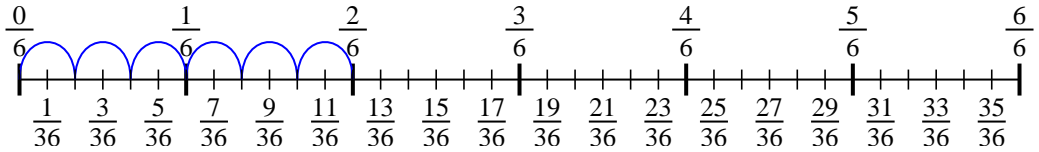

$\frac{2}{6} \div 6$

**3)**

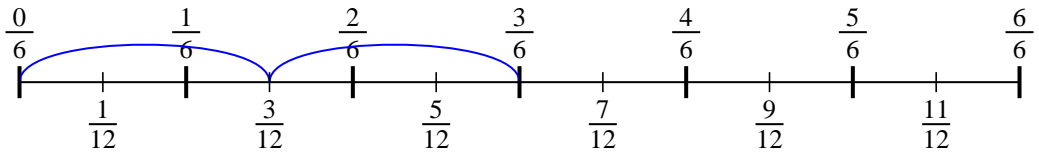

$\frac{3}{6} \div 2$

**4)**

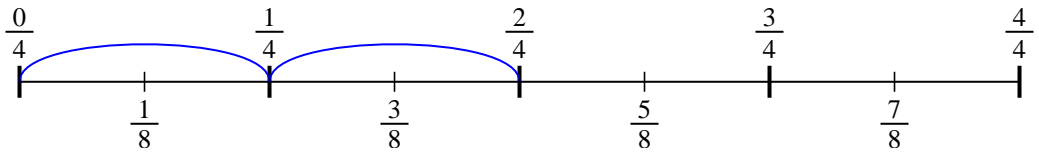

$\frac{2}{4} \div 2$

**5)**

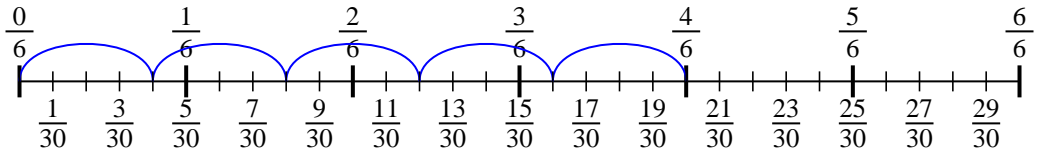

$\frac{4}{6} \div 5$

**6)**

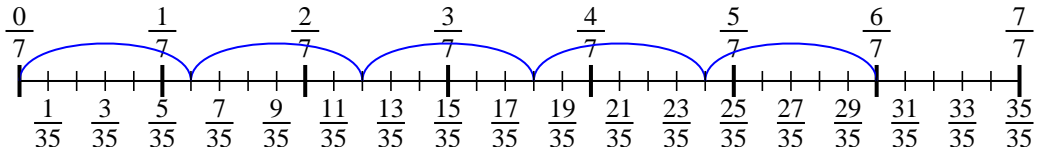

$\frac{6}{7} \div 5$

**7)**

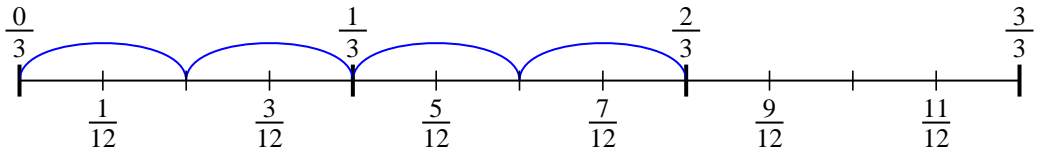

$\frac{2}{3} \div 4$

**8)**

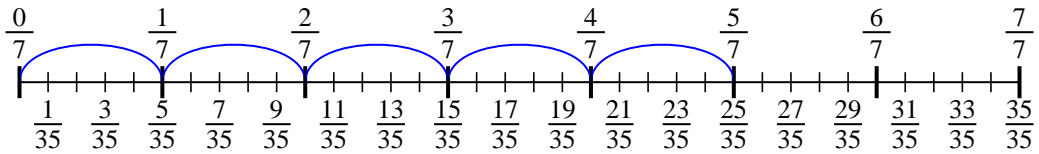

$\frac{5}{7} \div 5$

**9)**

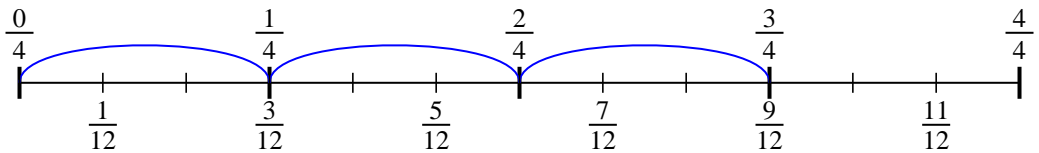

$\frac{3}{4} \div 3$

**Answers**

1. $\frac{2}{18}$
2. $\frac{2}{36}$
3. $\frac{3}{12}$
4. $\frac{2}{8}$
5. $\frac{4}{30}$
6. $\frac{6}{35}$
7. $\frac{2}{12}$
8. $\frac{5}{35}$
9. $\frac{3}{12}$



| 1-9 | 89 | 78 | 67 | 56 | 44 | 33 | 22 | 11 | 0 |
|---|---|---|---|---|---|---|---|---|---|

Dividing with a Numberline

Name:

**Use the numberline to solve each problem. The first is marked for you.**

| | | | |
|---|---|---|---|
| $^{2}/_{18}$ | $^{2}/_{8}$ | $^{2}/_{36}$ | $^{3}/_{12}$ |
| $^{6}/_{35}$ | $^{5}/_{35}$ | $^{4}/_{30}$ | $^{2}/_{12}$ |
| $^{3}/_{12}$ | | | |

**1)**

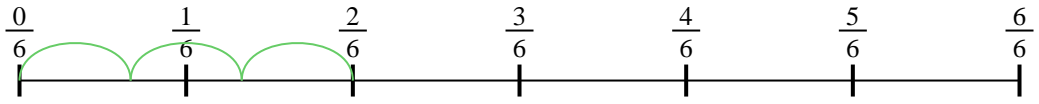

$^{2}/_{6} \div 3$

**2)**

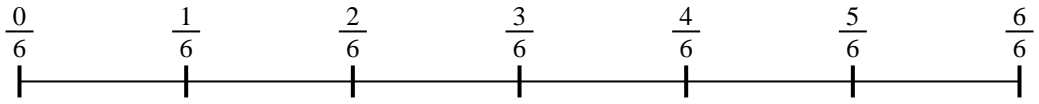

$^{2}/_{6} \div 6$

**3)**

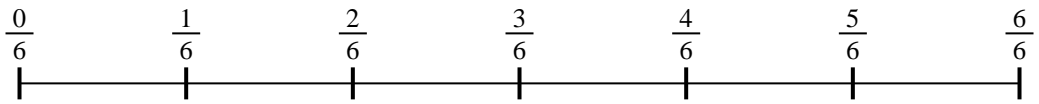

$^{3}/_{6} \div 2$

**4)**

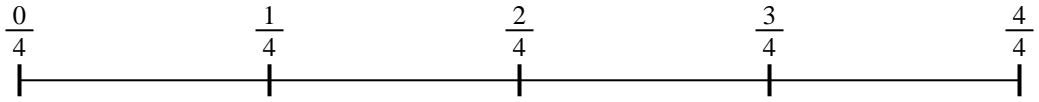

$^{2}/_{4} \div 2$

**5)**

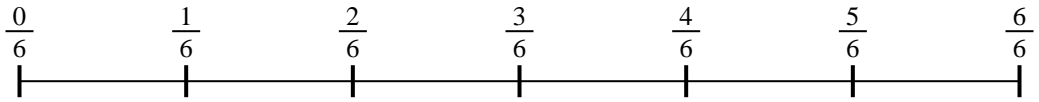

$^{4}/_{6} \div 5$

**6)**

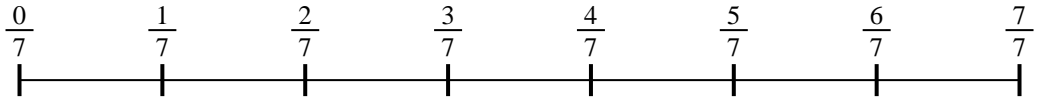

$^{6}/_{7} \div 5$

**7)**

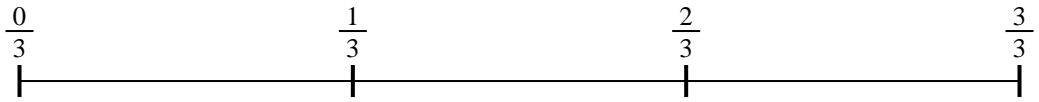

$^{2}/_{3} \div 4$

**8)**

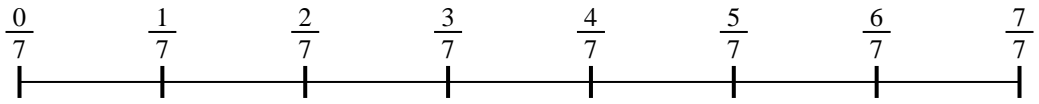

$^{5}/_{7} \div 5$

**9)**

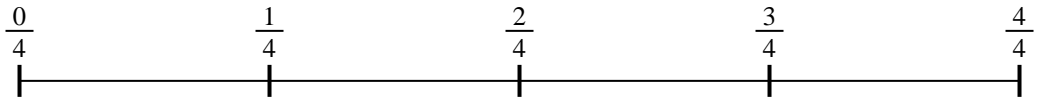

$^{3}/_{4} \div 3$

**Answers**

1. _____
2. _____
3. _____
4. _____
5. _____
6. _____
7. _____
8. _____
9. _____



| 1-9 | 89 | 78 | 67 | 56 | 44 | 33 | 22 | 11 | 0 |
|---|---|---|---|---|---|---|---|---|---|

Dividing with a Numberline

Name:

**Use the numberline to solve each problem. The first is marked for you.**

**1)**

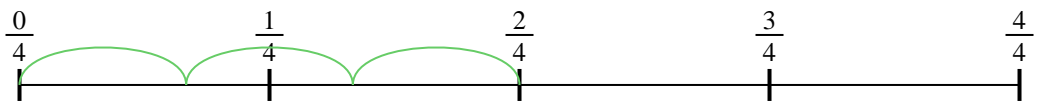

$\frac{2}{4} \div 3$

**2)**

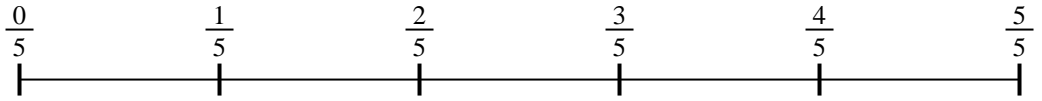

$\frac{4}{5} \div 3$

**3)**

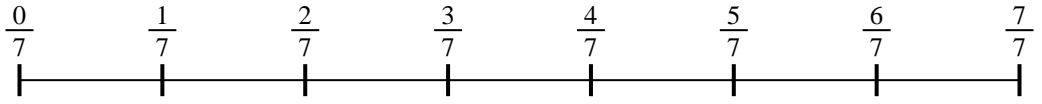

$\frac{5}{7} \div 4$

**4)**

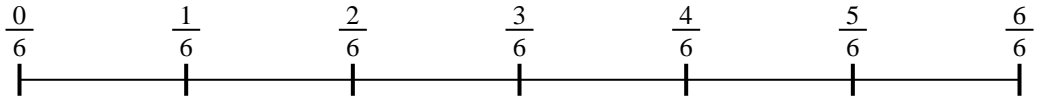

$\frac{3}{6} \div 6$

**5)**

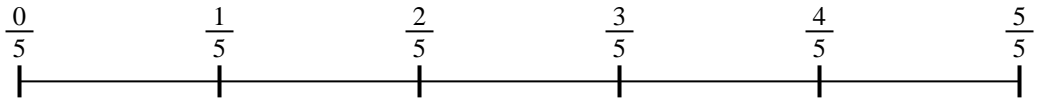

$\frac{4}{5} \div 5$

**6)**

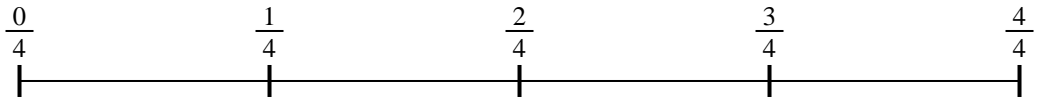

$\frac{3}{4} \div 5$

**7)**

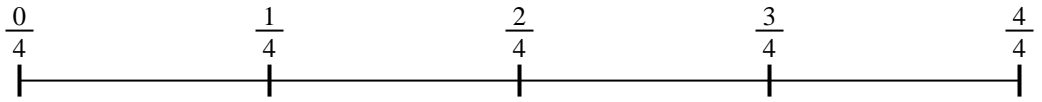

$\frac{3}{4} \div 2$

**8)**

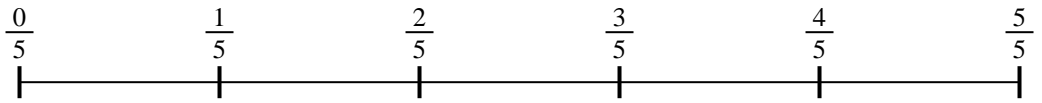

$\frac{4}{5} \div 4$

**9)**

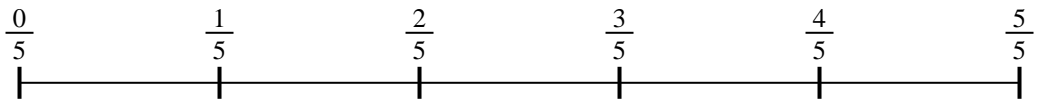

$\frac{3}{5} \div 4$

**Answers**

1. _____
2. _____
3. _____
4. _____
5. _____
6. _____
7. _____
8. _____
9. _____



| 1-9 | 89 | 78 | 67 | 56 | 44 | 33 | 22 | 11 | 0 |
|---|---|---|---|---|---|---|---|---|---|

Dividing with a Numberline

Name: **Answer Key**

**Use the numberline to solve each problem. The first is marked for you.**

**1)**

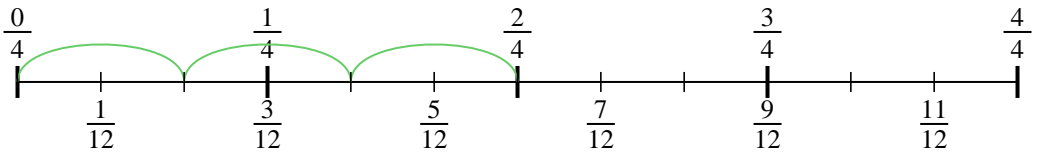

$\frac{2}{4} \div 3$

**2)**

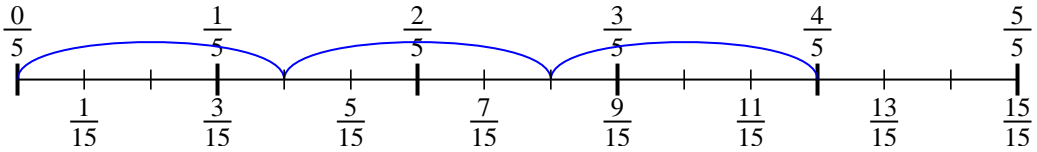

$\frac{4}{5} \div 3$

**3)**

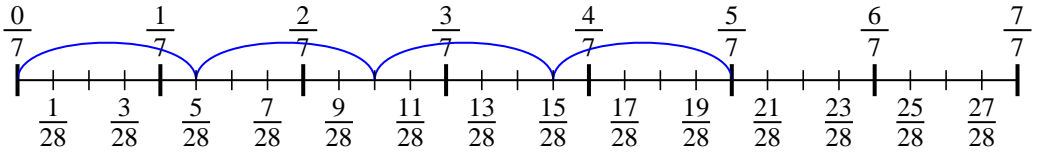

$\frac{5}{7} \div 4$

**4)**

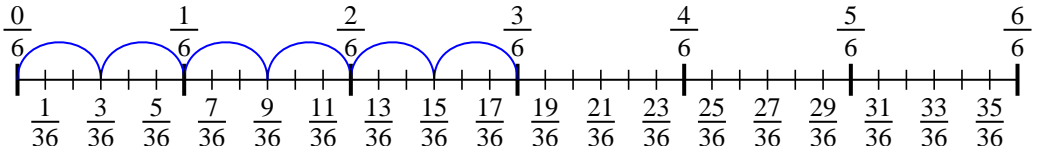

$\frac{3}{6} \div 6$

**5)**

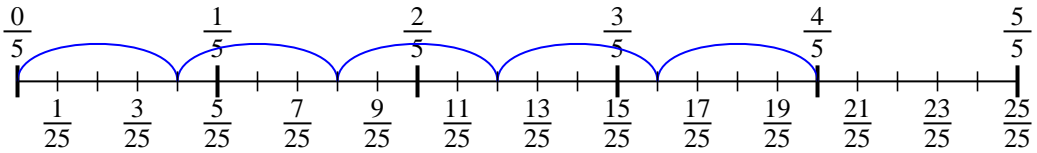

$\frac{4}{5} \div 5$

**6)**

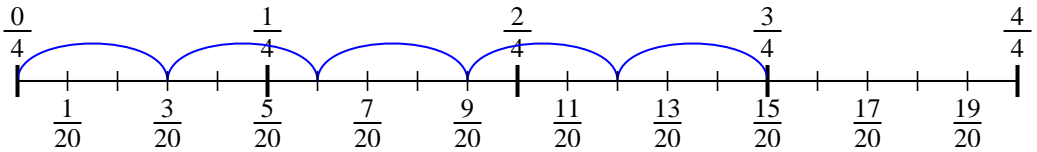

$\frac{3}{4} \div 5$

**7)**

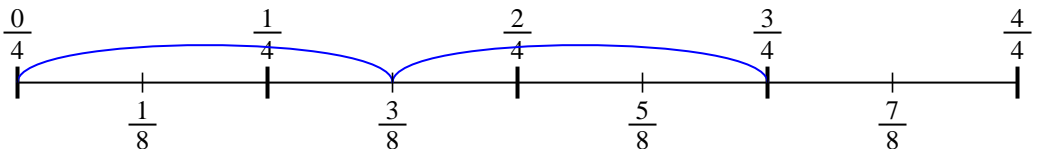

$\frac{3}{4} \div 2$

**8)**

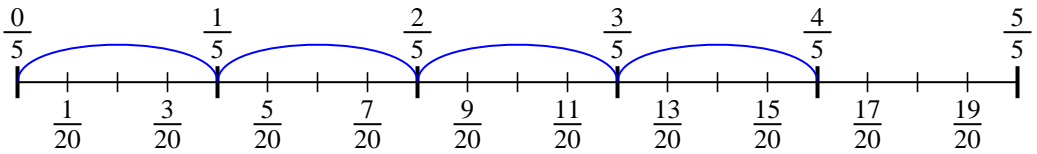

$\frac{4}{5} \div 4$

**9)**

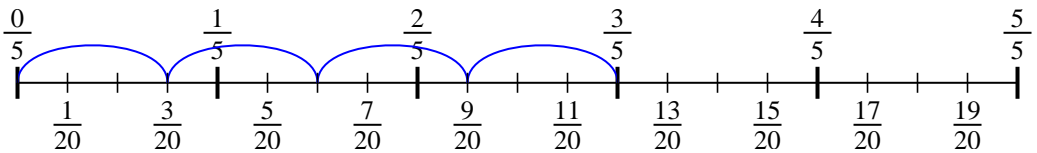

$\frac{3}{5} \div 4$

## Answers

1. $\frac{2}{12}$
2. $\frac{4}{15}$
3. $\frac{5}{28}$
4. $\frac{3}{36}$
5. $\frac{4}{25}$
6. $\frac{3}{20}$
7. $\frac{3}{8}$
8. $\frac{4}{20}$
9. $\frac{3}{20}$



| 1-9 | 89 | 78 | 67 | 56 | 44 | 33 | 22 | 11 | 0 |
|---|---|---|---|---|---|---|---|---|---|

Dividing with a Numberline

Name:

**Use the numberline to solve each problem. The first is marked for you.**

| | | | |
|---|---|---|---|
| $^{3}/_{20}$ | $^{3}/_{20}$ | $^{3}/_{36}$ | $^{4}/_{15}$ |
| $^{4}/_{20}$ | $^{3}/_{8}$ | $^{2}/_{12}$ | $^{4}/_{25}$ |
| $^{5}/_{28}$ | | | |

**1)**

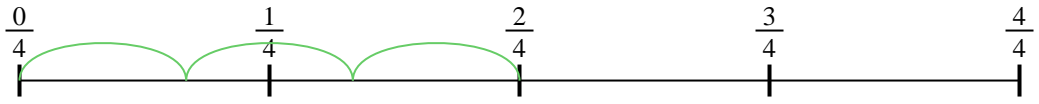

$^{2}/_{4} \div 3$

**2)**

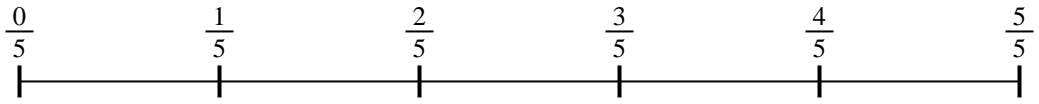

$^{4}/_{5} \div 3$

**3)**

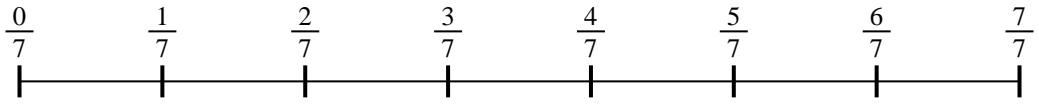

$^{5}/_{7} \div 4$

**4)**

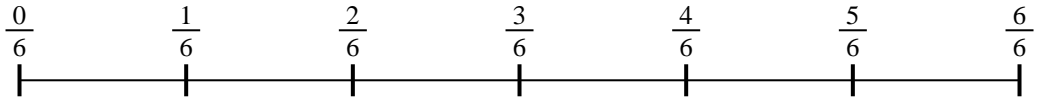

$^{3}/_{6} \div 6$

**5)**

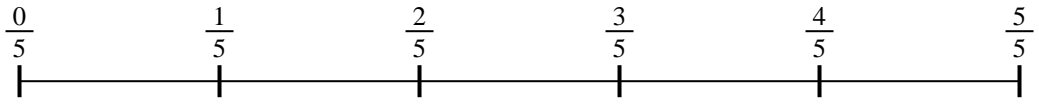

$^{4}/_{5} \div 5$

**6)**

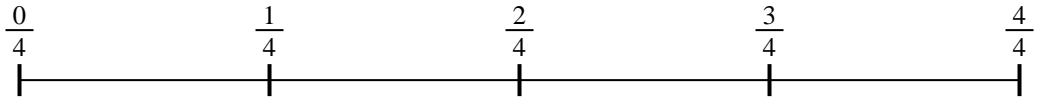

$^{3}/_{4} \div 5$

**7)**

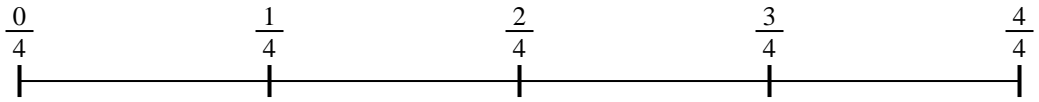

$^{3}/_{4} \div 2$

**8)**

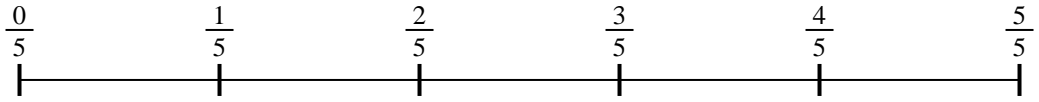

$^{4}/_{5} \div 4$

**9)**

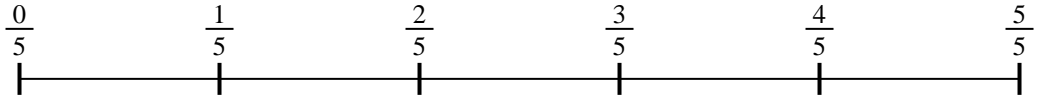

$^{3}/_{5} \div 4$

**Answers**

1. _____
2. _____
3. _____
4. _____
5. _____
6. _____
7. _____
8. _____
9. _____



| 1-9 | 89 | 78 | 67 | 56 | 44 | 33 | 22 | 11 | 0 |
|---|---|---|---|---|---|---|---|---|---|

Dividing with a Numberline

Name:

**Use the numberline to solve each problem. The first is marked for you.**

**1)**

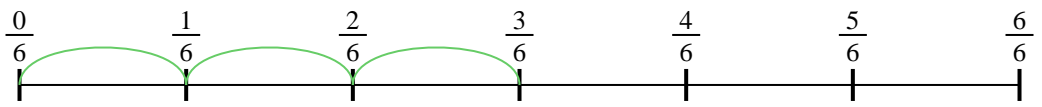

$\frac{3}{6} \div 3$

**2)**

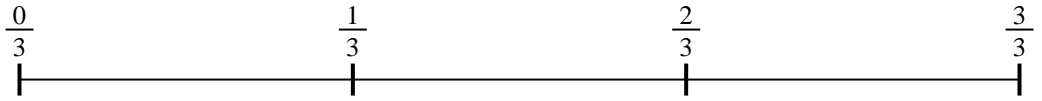

$\frac{2}{3} \div 6$

**3)**

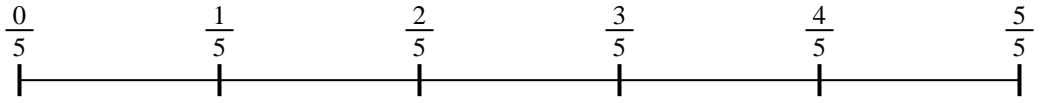

$\frac{4}{5} \div 6$

**4)**

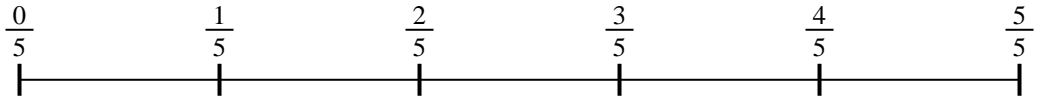

$\frac{2}{5} \div 2$

**5)**

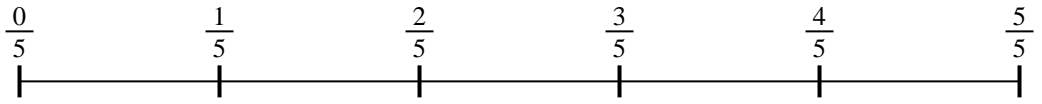

$\frac{3}{5} \div 5$

**6)**

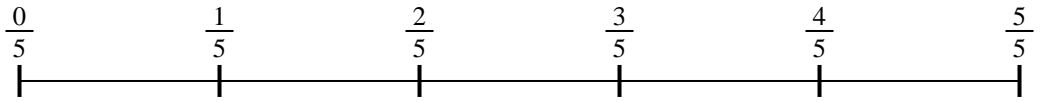

$\frac{4}{5} \div 4$

**7)**

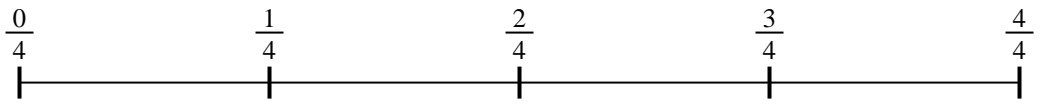

$\frac{2}{4} \div 5$

**8)**

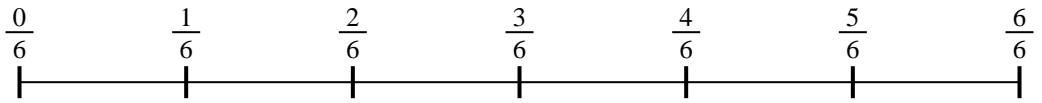

$\frac{3}{6} \div 4$

**9)**

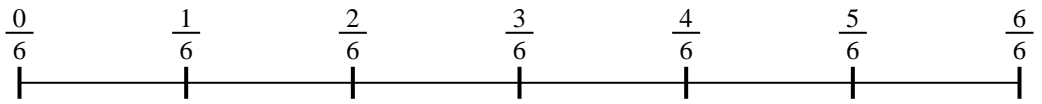

$\frac{3}{6} \div 6$

**Answers**

1. _____
2. _____
3. _____
4. _____
5. _____
6. _____
7. _____
8. _____
9. _____



| 1-9 | 89 | 78 | 67 | 56 | 44 | 33 | 22 | 11 | 0 |
|---|---|---|---|---|---|---|---|---|---|

Dividing with a Numberline

Name: **Answer Key**

**Use the numberline to solve each problem. The first is marked for you.**

**1)**

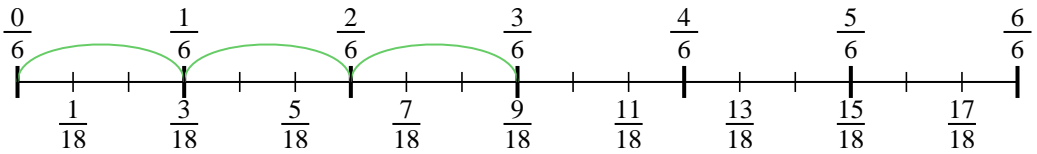

$\frac{3}{6} \div 3$

**2)**

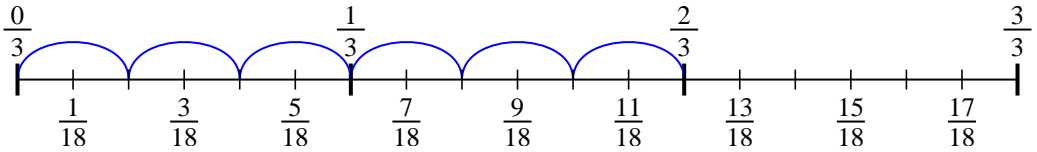

$\frac{2}{3} \div 6$

**3)**

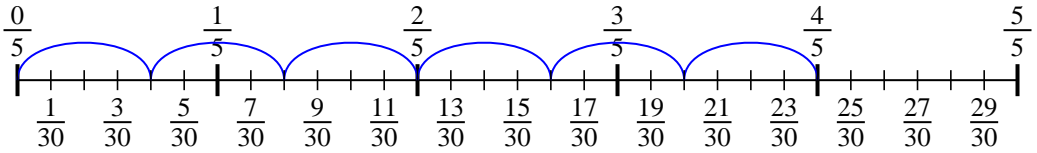

$\frac{4}{5} \div 6$

**4)**

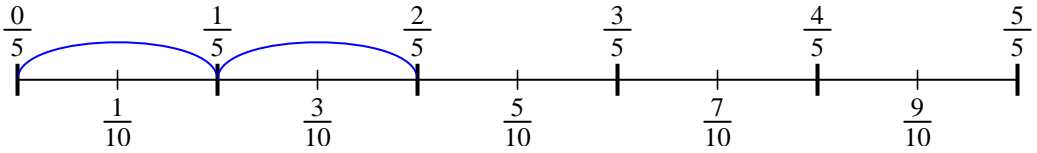

$\frac{2}{5} \div 2$

**5)**

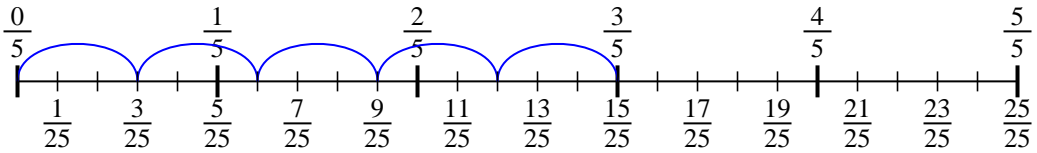

$\frac{3}{5} \div 5$

**6)**

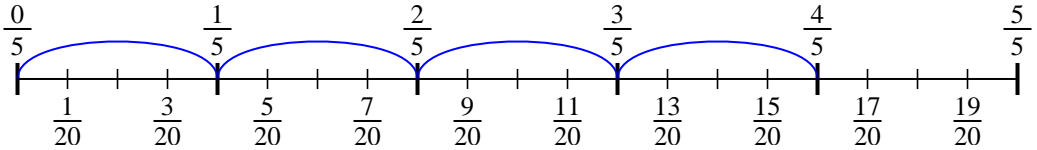

$\frac{4}{5} \div 4$

**7)**

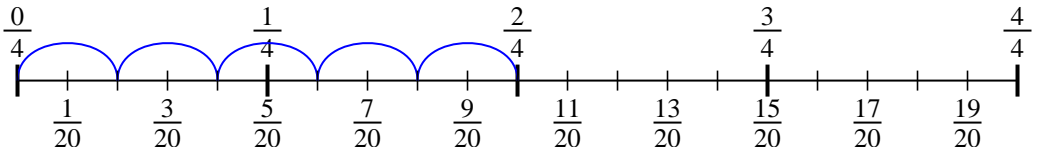

$\frac{2}{4} \div 5$

**8)**

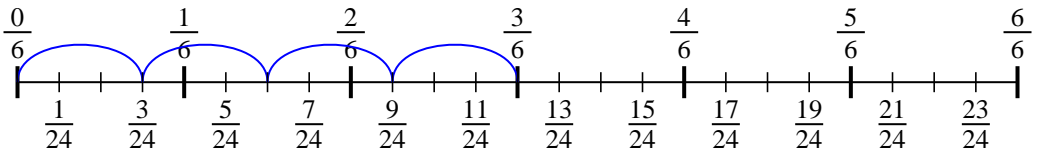

$\frac{3}{6} \div 4$

**9)**

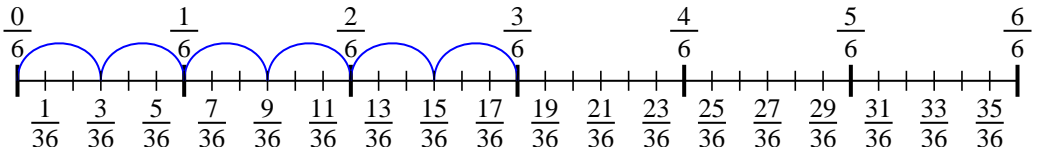

$\frac{3}{6} \div 6$

## Answers

1. $\frac{3}{18}$
2. $\frac{2}{18}$
3. $\frac{4}{30}$
4. $\frac{2}{10}$
5. $\frac{3}{25}$
6. $\frac{4}{20}$
7. $\frac{2}{20}$
8. $\frac{3}{24}$
9. $\frac{3}{36}$



| 1-9 | 89 | 78 | 67 | 56 | 44 | 33 | 22 | 11 | 0 |
|---|---|---|---|---|---|---|---|---|---|

Dividing with a Numberline

Name:

**Use the numberline to solve each problem. The first is marked for you.**

| | | | |
|---|---|---|---|
| $^{3}/_{24}$ | $^{2}/_{20}$ | $^{4}/_{20}$ | $^{2}/_{18}$ |
| $^{2}/_{10}$ | $^{3}/_{18}$ | $^{4}/_{30}$ | $^{3}/_{25}$ |
| $^{3}/_{36}$ | | | |

**1)**

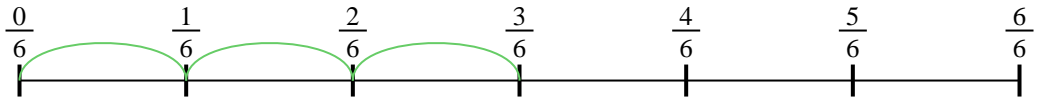

$^{3}/_{6} \div 3$

**2)**

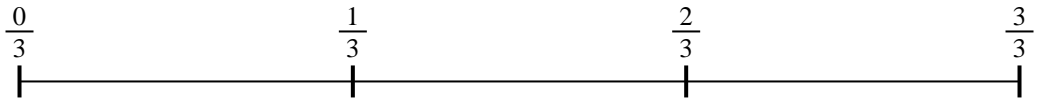

$^{2}/_{3} \div 6$

**3)**

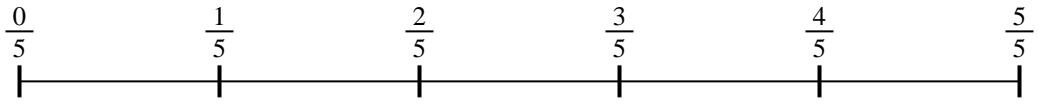

$^{4}/_{5} \div 6$

**4)**

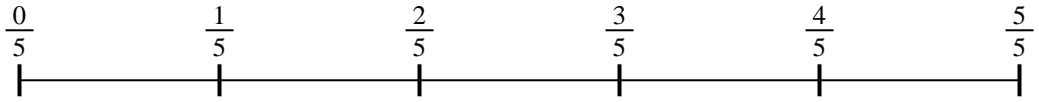

$^{2}/_{5} \div 2$

**5)**

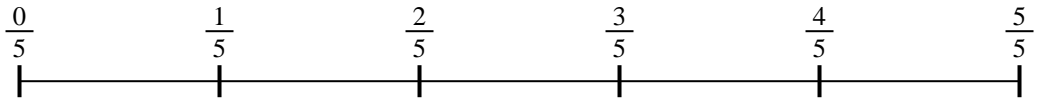

$^{3}/_{5} \div 5$

**6)**

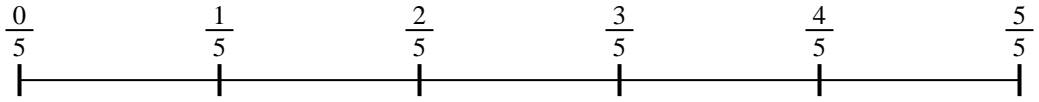

$^{4}/_{5} \div 4$

**7)**

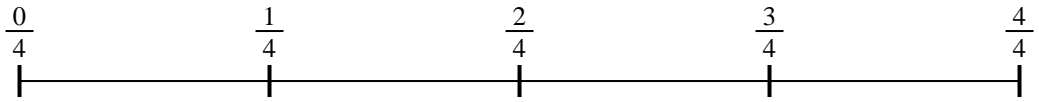

$^{2}/_{4} \div 5$

**8)**

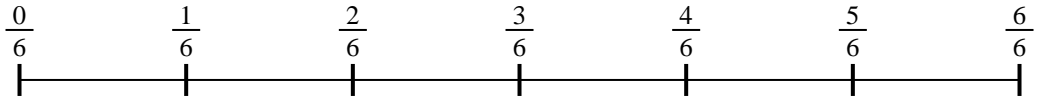

$^{3}/_{6} \div 4$

**9)**

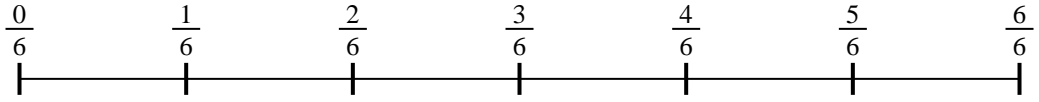

$^{3}/_{6} \div 6$

**Answers**

1. _____
2. _____
3. _____
4. _____
5. _____
6. _____
7. _____
8. _____
9. _____



| 1-9 | 89 | 78 | 67 | 56 | 44 | 33 | 22 | 11 | 0 |
|---|---|---|---|---|---|---|---|---|---|

Dividing with a Numberline

Name:

**Use the numberline to solve each problem. The first is marked for you.**

**1)**

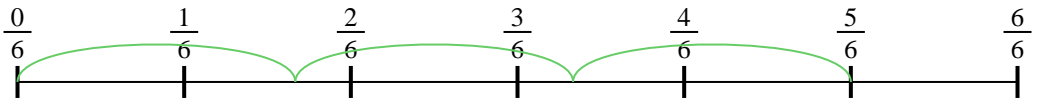

$\frac{5}{6} \div 3$

**2)**

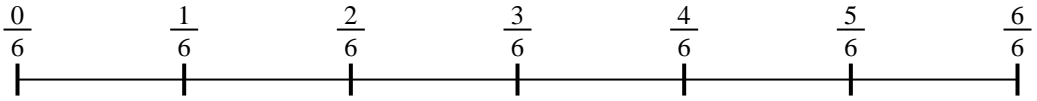

$\frac{5}{6} \div 6$

**3)**

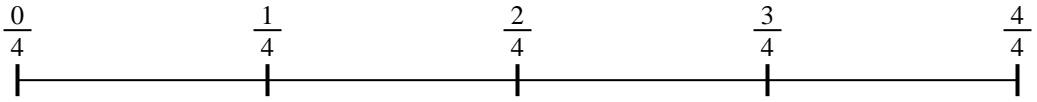

$\frac{3}{4} \div 5$

**4)**

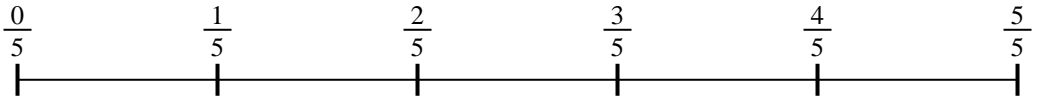

$\frac{4}{5} \div 2$

**5)**

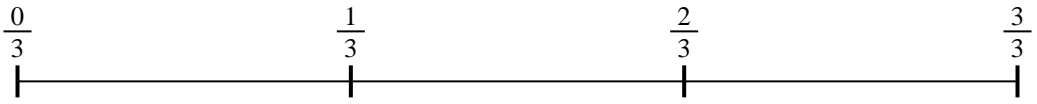

$\frac{2}{3} \div 5$

**6)**

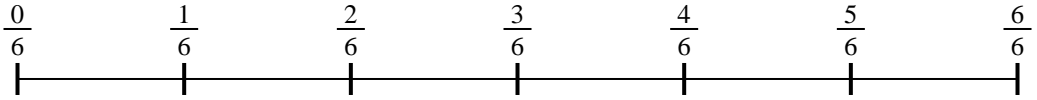

$\frac{5}{6} \div 5$

**7)**

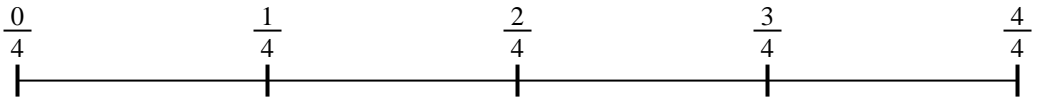

$\frac{3}{4} \div 3$

**8)**

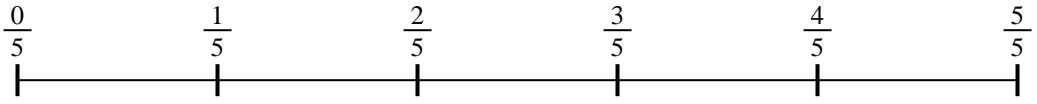

$\frac{3}{5} \div 4$

**9)**

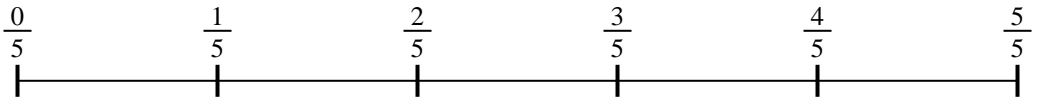

$\frac{4}{5} \div 3$

**Answers**

1. _____
2. _____
3. _____
4. _____
5. _____
6. _____
7. _____
8. _____
9. _____



| 1-9 | 89 | 78 | 67 | 56 | 44 | 33 | 22 | 11 | 0 |
|---|---|---|---|---|---|---|---|---|---|

Dividing with a Numberline

Name: **Answer Key**

**Use the numberline to solve each problem. The first is marked for you.**

**1)**

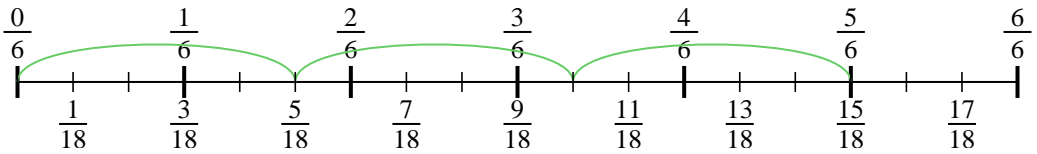

$\frac{5}{6} \div 3$

**2)**

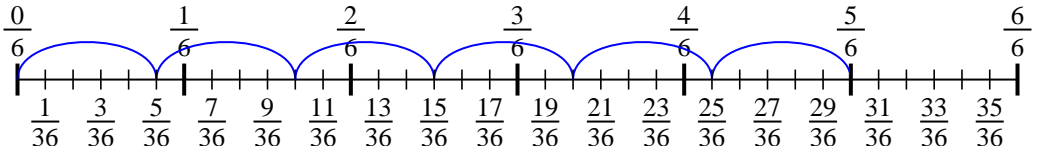

$\frac{5}{6} \div 6$

**3)**

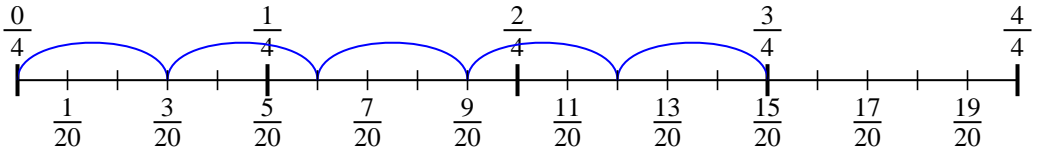

$\frac{3}{4} \div 5$

**4)**

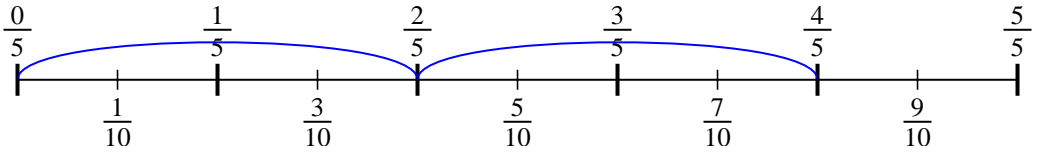

$\frac{4}{5} \div 2$

**5)**

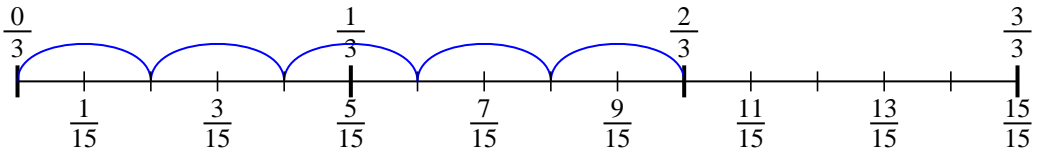

$\frac{2}{3} \div 5$

**6)**

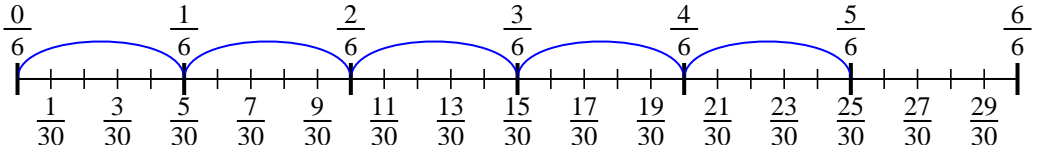

$\frac{5}{6} \div 5$

**7)**

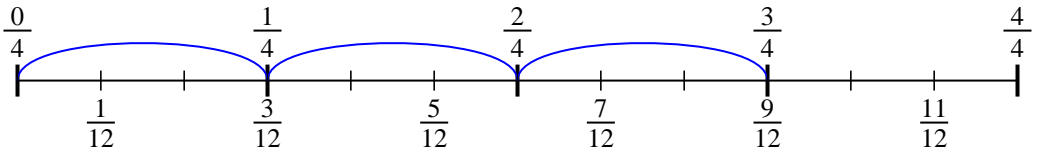

$\frac{3}{4} \div 3$

**8)**

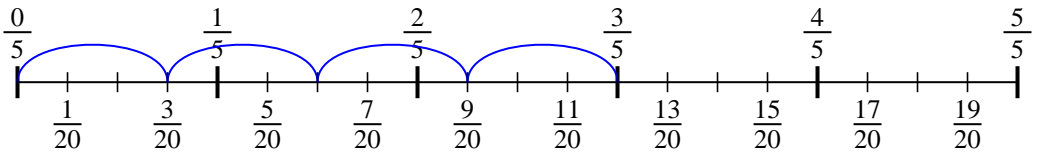

$\frac{3}{5} \div 4$

**9)**

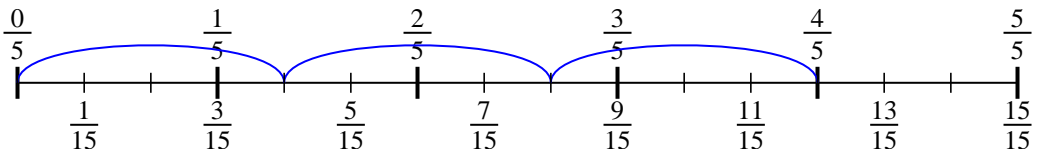

$\frac{4}{5} \div 3$

## Answers

1. $\frac{5}{18}$
2. $\frac{5}{36}$
3. $\frac{3}{20}$
4. $\frac{4}{10}$
5. $\frac{2}{15}$
6. $\frac{5}{30}$
7. $\frac{3}{12}$
8. $\frac{3}{20}$
9. $\frac{4}{15}$



| 1-9 | 89 | 78 | 67 | 56 | 44 | 33 | 22 | 11 | 0 |
|---|---|---|---|---|---|---|---|---|---|

Dividing with a Numberline

Name:

**Use the numberline to solve each problem. The first is marked for you.**

| | | | |
|---|---|---|---|
| $^{3}/_{20}$ | $^{4}/_{15}$ | $^{4}/_{10}$ | $^{5}/_{18}$ |
| $^{5}/_{30}$ | $^{3}/_{12}$ | $^{5}/_{36}$ | $^{3}/_{20}$ |
| $^{2}/_{15}$ | | | |

**1)**

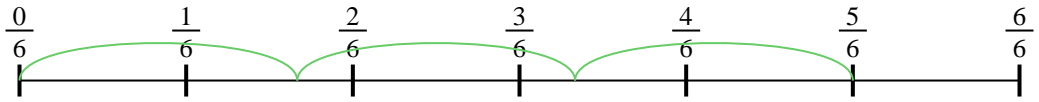

$^{5}/_{6} \div 3$

**2)**

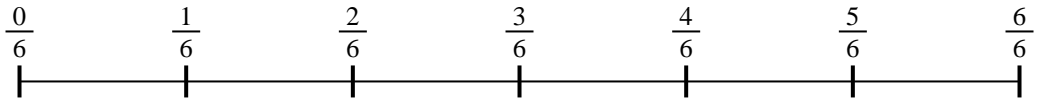

$^{5}/_{6} \div 6$

**3)**

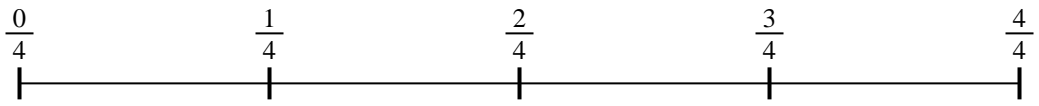

$^{3}/_{4} \div 5$

**4)**

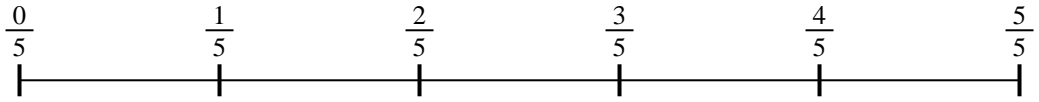

$^{4}/_{5} \div 2$

**5)**

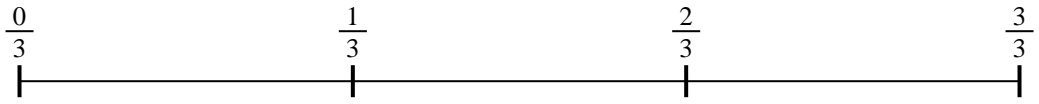

$^{2}/_{3} \div 5$

**6)**

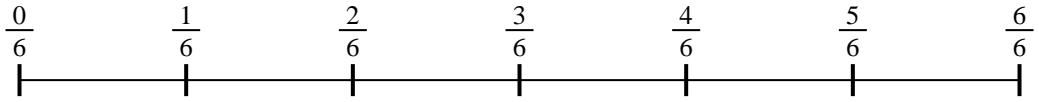

$^{5}/_{6} \div 5$

**7)**

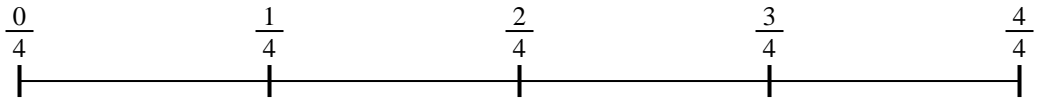

$^{3}/_{4} \div 3$

**8)**

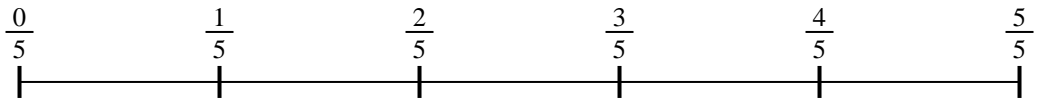

$^{3}/_{5} \div 4$

**9)**

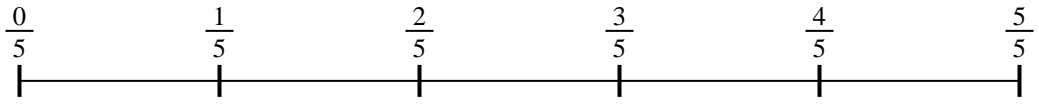

$^{4}/_{5} \div 3$

**Answers**

1. _____
2. _____
3. _____
4. _____
5. _____
6. _____
7. _____
8. _____
9. _____



| 1-9 | 89 | 78 | 67 | 56 | 44 | 33 | 22 | 11 | 0 |
|---|---|---|---|---|---|---|---|---|---|