Identifying Fractions and Decimals on a Number Wheel

Name:

Solve each problem.

1)

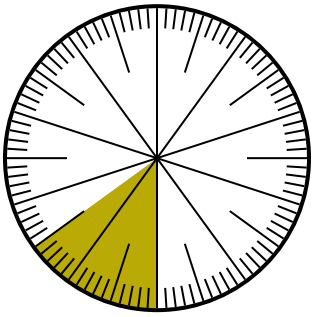

Which choice represents the un-shaded portion of the number wheel?

A. $^{85}/_{100}$ B. $^{8.5}/_{100}$

C. $^{0.85}/_{100}$ D. $^{85}/_{15}$

2)

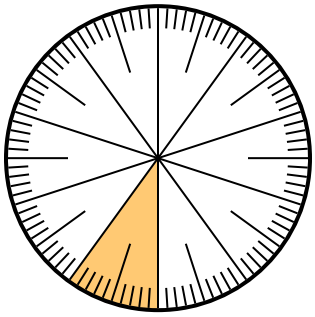

Which choice represents the un-shaded portion of the number wheel?

A. 0.9 B. 90

C. $^{1}/_{100}$ D. 9

3)

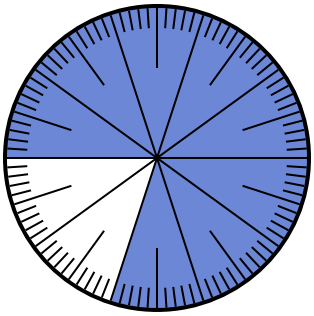

Which choice represents the un-shaded portion of the number wheel?

A. 20 B. $^{20}/_{80}$

C. 0.2 D. $^{20}/_{10}$

4)

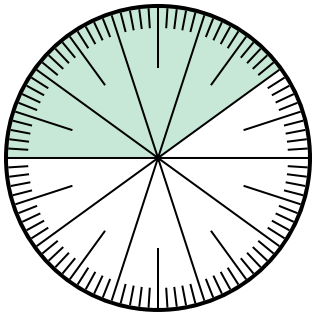

Which choice represents the un-shaded portion of the number wheel?

A. 0.0060 B. 0.6

C. 60 D. $^{40}/_{60}$

5)

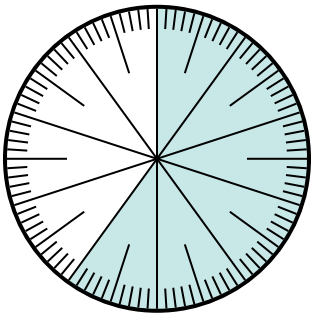

Which choice represents the un-shaded portion of the number wheel?

A. $^{60}/_{40}$ B. $^{40}/_{100}$

C. $^{0.4}/_{100}$ D. 40

6)

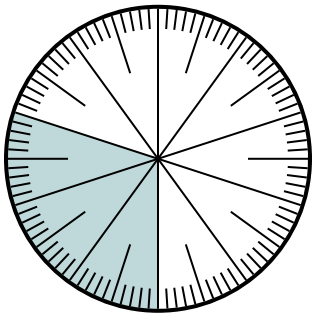

Which choice represents the un-shaded portion of the number wheel?

A. $^{70}/_{100}$ B. $^{70}/_{30}$

C. 7 D. $^{30}/_{70}$

Answers

1. _____
2. _____
3. _____
4. _____
5. _____
6. _____

1-6	83	67	50	33	17	0

Solve each problem.

1)

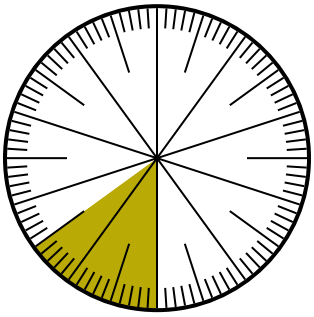

Which choice represents the un-shaded portion of the number wheel?

A. $^{85}/_{100}$ B. $^{8.5}/_{100}$

C. $^{0.85}/_{100}$ D. $^{85}/_{15}$

2)

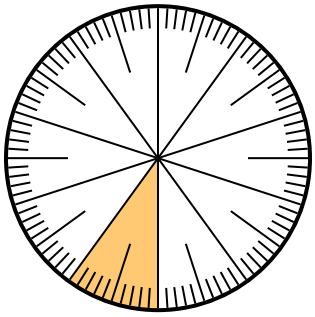

Which choice represents the un-shaded portion of the number wheel?

A. 0.9 B. 90

C. $^{1}/_{100}$ D. 9

3)

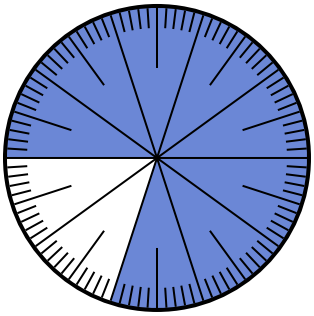

Which choice represents the un-shaded portion of the number wheel?

A. 20 B. $^{20}/_{80}$

C. 0.2 D. $^{20}/_{10}$

4)

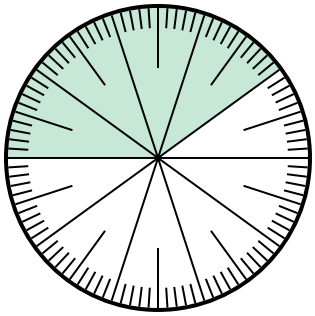

Which choice represents the un-shaded portion of the number wheel?

A. 0.0060 B. 0.6

C. 60 D. $^{40}/_{60}$

5)

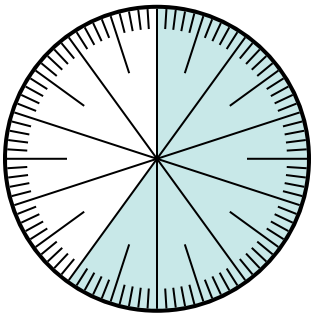

Which choice represents the un-shaded portion of the number wheel?

A. $^{60}/_{40}$ B. $^{40}/_{100}$

C. $^{0.4}/_{100}$ D. 40

6)

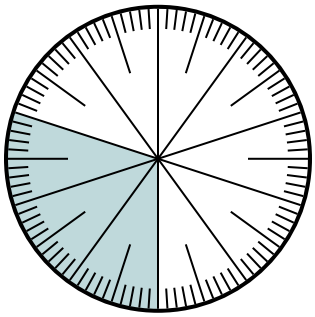

Which choice represents the un-shaded portion of the number wheel?

A. $^{70}/_{100}$ B. $^{70}/_{30}$

C. 7 D. $^{30}/_{70}$

Answers

1. A
2. A
3. C
4. B
5. B
6. A

1-6	83	67	50	33	17	0