Expressing Fractions as Words Name:

**Write the shaded amount in word form.**

**Ex)** 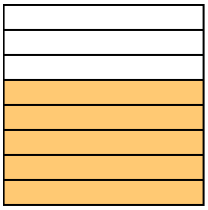

**1)** 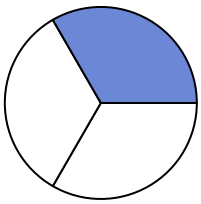

**2)** 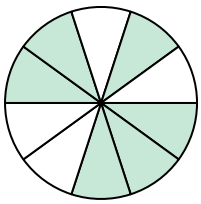

**3)** 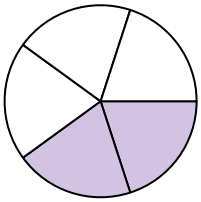

**4)** 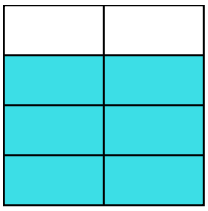

**5)** 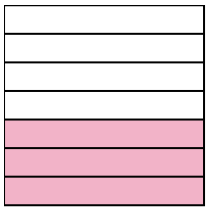

**6)** 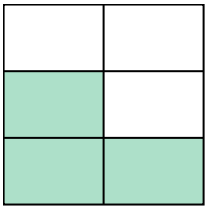

**7)** 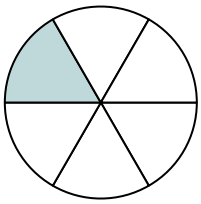

**8)** 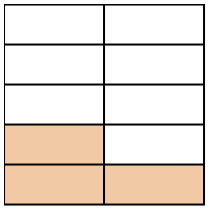

**9)** 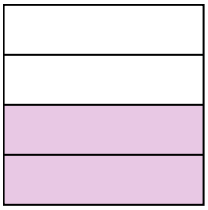

**10)** 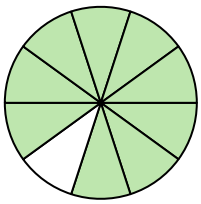

**11)** 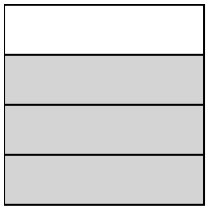

**12)** 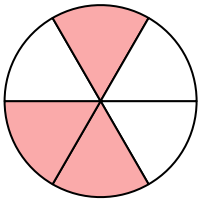

**13)** 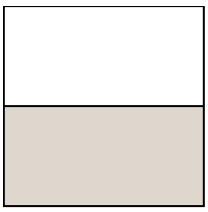

**14)** 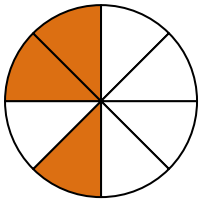

## Answers

Ex. five-eighths

1. _____
2. _____
3. _____
4. _____
5. _____
6. _____
7. _____
8. _____
9. _____
10. _____
11. _____
12. _____
13. _____
14. _____



| | | | | | | | | | | |
|---|---|---|---|---|---|---|---|---|---|---|
| 1-10 | 93 | 86 | 79 | 71 | 64 | 57 | 50 | 43 | 36 | 29 |
| 11-14 | 21 | 14 | 7 | 0 | | | | | | |

Expressing Fractions as Words

Name: **Answer Key**

**Write the shaded amount in word form.**

**Ex)**

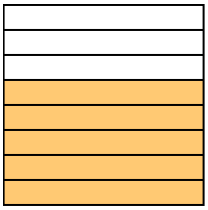

**1)**

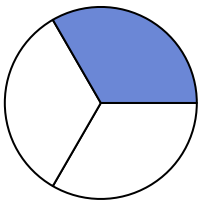

**2)**

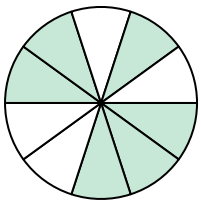

**3)**

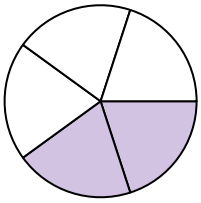

**4)**

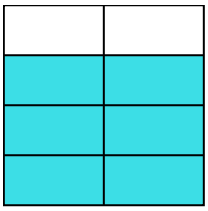

**5)**

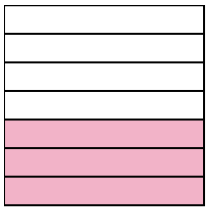

**6)**

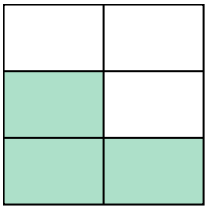

**7)**

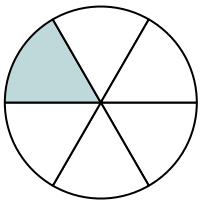

**8)**

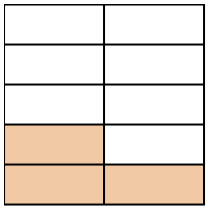

**9)**

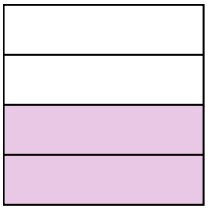

**10)**

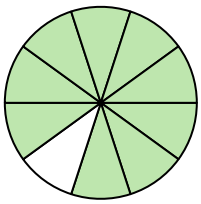

**11)**

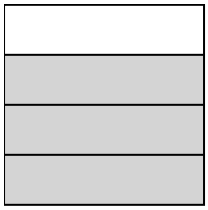

**12)**

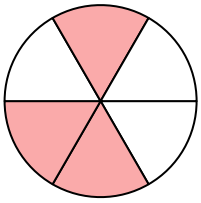

**13)**

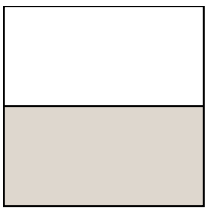

**14)**

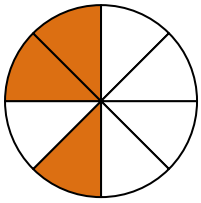

## Answers

Ex. five-eighths

1. one-third
2. six-tenths
3. two-fifths
4. six-sevenths
5. three-sevenths
6. three-fifths
7. one-sixth
8. three-ninths
9. two-fourths
10. nine-tenths
11. three-fourths
12. three-sixths
13. one-half
14. three-eighths



| | | | | | | | | | | |
|---|---|---|---|---|---|---|---|---|---|---|
| 1-10 | 93 | 86 | 79 | 71 | 64 | 57 | 50 | 43 | 36 | 29 |
| 11-14 | 21 | 14 | 7 | 0 | | | | | | |