Word Addition and Subtraction (within 20)

Name:

Solve each problem.

1) Adam owned three video games. For his birthday he got three more. How many games did Adam have total?

2) A pet store had three birds that talked and two that didn't. How many birds did the pet store have total?

3) Billy walked seven miles on Monday and two more on Tuesday. How many miles did Billy walk?

4) Carol drank seven bottles of water in the morning and three in the afternoon. How many bottles did Carol drink total?

5) Oliver had eight dollars saved up. After doing some chores his mother gave him another three dollars. How much money does he have total?

6) Tom collected eight seashells from the beach on Monday and four more on Tuesday. How many seashells did Tom collect all together?

7) A fast food restaurant sold eight small hotdogs and four large hotdogs. How many hotdogs did they sell total?

8) Mike has eleven shirts. Later he bought seven more shirts. How many shirts does Mike have total?

9) There were seven people on the bus. At the next stop five more people got on the bus. How many people are there on the bus now?

10) A clown gave away five balloons to girls and four balloons to boys. How many balloons did he give away total?

11) A farmer planted nine seeds on Wednesday and another six seeds on Thursday. How many seeds did he plant total?

12) A grocery store had ten bottles of regular soda and four bottles of diet soda. How many bottles did they have total?

Answers

1. _____
2. _____
3. _____
4. _____
5. _____
6. _____
7. _____
8. _____
9. _____
10. _____
11. _____
12. _____

1-10	92	83	75	67	58	50	42	33	25	17
11-12	8	0								

Word Addition and Subtraction (within 20) Name: **Answer Key**

Solve each problem.

1) Adam owned three video games. For his birthday he got three more. How many games did Adam have total? — Add To (Result Unknown)

2) A pet store had three birds that talked and two that didn't. How many birds did the pet store have total? — Add To (Result Unknown)

3) Billy walked seven miles on Monday and two more on Tuesday. How many miles did Billy walk? — Add To (Result Unknown)

4) Carol drank seven bottles of water in the morning and three in the afternoon. How many bottles did Carol drink total? — Add To (Result Unknown)

5) Oliver had eight dollars saved up. After doing some chores his mother gave him another three dollars. How much money does he have total? — Add To (Result Unknown)

6) Tom collected eight seashells from the beach on Monday and four more on Tuesday. How many seashells did Tom collect all together? — Add To (Result Unknown)

7) A fast food restaurant sold eight small hotdogs and four large hotdogs. How many hotdogs did they sell total? — Add To (Result Unknown)

8) Mike has eleven shirts. Later he bought seven more shirts. How many shirts does Mike have total? — Add To (Result Unknown)

9) There were seven people on the bus. At the next stop five more people got on the bus. How many people are there on the bus now? — Add To (Result Unknown)

10) A clown gave away five balloons to girls and four balloons to boys. How many balloons did he give away total? — Add To (Result Unknown)

11) A farmer planted nine seeds on Wednesday and another six seeds on Thursday. How many seeds did he plant total? — Add To (Result Unknown)

12) A grocery store had ten bottles of regular soda and four bottles of diet soda. How many bottles did they have total? — Add To (Result Unknown)

Answers

1. 6
2. 5
3. 9
4. 10
5. 11
6. 12
7. 12
8. 18
9. 12
10. 9
11. 15
12. 14

1-10	92	83	75	67	58	50	42	33	25	17
11-12	8	0								

Word Addition and Subtraction (within 20)

Name:

Solve each problem.

12	12	11	10	12
5	6	9	18	9

1) Adam owned 3 video games. For his birthday he got 3 more. How many games did Adam have total?

2) A pet store had 3 birds that talked and 2 that didn't. How many birds did the pet store have total?

3) Billy walked 7 miles on Monday and 2 more on Tuesday. How many miles did Billy walk?

4) Carol drank 7 bottles of water in the morning and 3 in the afternoon. How many bottles did Carol drink total?

5) Oliver had 8 dollars saved up. After doing some chores his mother gave him another 3 dollars. How much money does he have total?

6) Tom collected 8 seashells from the beach on Monday and 4 more on Tuesday. How many seashells did Tom collect all together?

7) A fast food restaurant sold 8 small hotdogs and 4 large hotdogs. How many hotdogs did they sell total?

8) Mike has 11 shirts. Later he bought 7 more shirts. How many shirts does Mike have total?

9) There were 7 people on the bus. At the next stop 5 more people got on the bus. How many people are there on the bus now?

10) A clown gave away 5 balloons to girls and 4 balloons to boys. How many balloons did he give away total?

Answers

1. _____
2. _____
3. _____
4. _____
5. _____
6. _____
7. _____
8. _____
9. _____
10. _____

1-10	90	80	70	60	50	40	30	20	10	0

Word Addition and Subtraction (within 20)

Name:

Solve each problem.

1) Haley had seven pencils in her desk and four more in her backpack. How many did she have total?

2) A pet store had five kittens. If they got another three kittens, how many would they have total?

3) Cody was packing up his old toys. He filled six boxes with action figures and two boxes with old games. How many boxes did he pack total?

4) Will collected eight seashells from the beach on Monday and seven more on Tuesday. How many seashells did Will collect all together?

5) Amy had ten pieces of candy. Her friend gave her eight more pieces. How many pieces of candy did Amy have total?

6) A store sold ten cold drinks and four hot drinks. How many drinks did they sell total?

7) Ned owned seven video games. For his birthday he got six more. How many games did Ned have total?

8) A grocery store had eight bottles of regular soda and three bottles of diet soda. How many bottles did they have total?

9) Emily had sixteen DS games. If she bought two more games, how many would she have total?

10) For Halloween Henry got four pounds of candy and Rachel got two pounds of candy. What is the combined weight they received?

11) Katie drank eleven bottles of water in the morning and seven in the afternoon. How many bottles did Katie drink total?

12) Sarah spent eight minutes drawing at school and seven minutes drawing at home. How many minutes total did she spend drawing?

Answers

1. _____
2. _____
3. _____
4. _____
5. _____
6. _____
7. _____
8. _____
9. _____
10. _____
11. _____
12. _____

1-10	92	83	75	67	58	50	42	33	25	17
11-12	8	0								

Word Addition and Subtraction (within 20) Name: **Answer Key**

Solve each problem.

1) Haley had seven pencils in her desk and four more in her backpack. How many did she have total? Add To (Result Unknown)

2) A pet store had five kittens. If they got another three kittens, how many would they have total? Add To (Result Unknown)

3) Cody was packing up his old toys. He filled six boxes with action figures and two boxes with old games. How many boxes did he pack total? Add To (Result Unknown)

4) Will collected eight seashells from the beach on Monday and seven more on Tuesday. How many seashells did Will collect all together? Add To (Result Unknown)

5) Amy had ten pieces of candy. Her friend gave her eight more pieces. How many pieces of candy did Amy have total? Add To (Result Unknown)

6) A store sold ten cold drinks and four hot drinks. How many drinks did they sell total? Add To (Result Unknown)

7) Ned owned seven video games. For his birthday he got six more. How many games did Ned have total? Add To (Result Unknown)

8) A grocery store had eight bottles of regular soda and three bottles of diet soda. How many bottles did they have total? Add To (Result Unknown)

9) Emily had sixteen DS games. If she bought two more games, how many would she have total? Add To (Result Unknown)

10) For Halloween Henry got four pounds of candy and Rachel got two pounds of candy. What is the combined weight they received? Add To (Result Unknown)

11) Katie drank eleven bottles of water in the morning and seven in the afternoon. How many bottles did Katie drink total? Add To (Result Unknown)

12) Sarah spent eight minutes drawing at school and seven minutes drawing at home. How many minutes total did she spend drawing? Add To (Result Unknown)

Answers

1. 11
2. 8
3. 8
4. 15
5. 18
6. 14
7. 13
8. 11
9. 18
10. 6
11. 18
12. 15

1-10	92	83	75	67	58	50	42	33	25	17
11-12	8	0								

Word Addition and Subtraction (within 20)

Name:

Solve each problem.

13	8	18	8	11
18	6	14	11	15

1) Haley had 7 pencils in her desk and 4 more in her backpack. How many did she have total?

2) A pet store had 5 kittens. If they got another 3 kittens, how many would they have total?

3) Cody was packing up his old toys. He filled 6 boxes with action figures and 2 boxes with old games. How many boxes did he pack total?

4) Will collected 8 seashells from the beach on Monday and 7 more on Tuesday. How many seashells did Will collect all together?

5) Amy had 10 pieces of candy. Her friend gave her 8 more pieces. How many pieces of candy did Amy have total?

6) A store sold 10 cold drinks and 4 hot drinks. How many drinks did they sell total?

7) Ned owned 7 video games. For his birthday he got 6 more. How many games did Ned have total?

8) A grocery store had 8 bottles of regular soda and 3 bottles of diet soda. How many bottles did they have total?

9) Emily had 16 DS games. If she bought 2 more games, how many would she have total?

10) For Halloween Henry got 4 pounds of candy and Rachel got 2 pounds of candy. What is the combined weight they received?

Answers

1. _____
2. _____
3. _____
4. _____
5. _____
6. _____
7. _____
8. _____
9. _____
10. _____

1-10	90	80	70	60	50	40	30	20	10	0

Word Addition and Subtraction (within 20)

Name:

Solve each problem.

1) On Facebook Faye had thirteen photos of her friends and three photos of her family. How many photos did she have total?

2) While playing a game Oliver had twelve points. If he scored another four points, how many points would he have total?

3) Janet had three pencils in her desk and two more in her backpack. How many did she have total?

4) Frank walked fifteen miles on Monday and four more on Tuesday. How many miles did Frank walk?

5) Cody owned nine video games. For his birthday he got three more. How many games did Cody have total?

6) Kaleb was packing up his old toys. He filled six boxes with action figures and two boxes with old games. How many boxes did he pack total?

7) A store sold nine cold drinks and three hot drinks. How many drinks did they sell total?

8) A clown gave away ten balloons to girls and six balloons to boys. How many balloons did he give away total?

9) For a party Will spent five dollars on food and four dollars on drinks. How much did Will spend total?

10) In the first half of a basketball game Tom scored thirteen points. In the second half he scored two points. How many points did he score total?

11) Rachel picked up seven pieces of paper from the floor. If Paul picked up two pieces, how many did they pick up total?

12) There were four people in line at lunch when four more got in line. How many people were there total in line?

Answers

1. _____
2. _____
3. _____
4. _____
5. _____
6. _____
7. _____
8. _____
9. _____
10. _____
11. _____
12. _____

1-10	92	83	75	67	58	50	42	33	25	17
11-12	8	0								

Word Addition and Subtraction (within 20) Name: **Answer Key**

Solve each problem.

1) On Facebook Faye had thirteen photos of her friends and three photos of her family. How many photos did she have total? Add To (Result Unknown)

2) While playing a game Oliver had twelve points. If he scored another four points, how many points would he have total? Add To (Result Unknown)

3) Janet had three pencils in her desk and two more in her backpack. How many did she have total? Add To (Result Unknown)

4) Frank walked fifteen miles on Monday and four more on Tuesday. How many miles did Frank walk? Add To (Result Unknown)

5) Cody owned nine video games. For his birthday he got three more. How many games did Cody have total? Add To (Result Unknown)

6) Kaleb was packing up his old toys. He filled six boxes with action figures and two boxes with old games. How many boxes did he pack total? Add To (Result Unknown)

7) A store sold nine cold drinks and three hot drinks. How many drinks did they sell total? Add To (Result Unknown)

8) A clown gave away ten balloons to girls and six balloons to boys. How many balloons did he give away total? Add To (Result Unknown)

9) For a party Will spent five dollars on food and four dollars on drinks. How much did Will spend total? Add To (Result Unknown)

10) In the first half of a basketball game Tom scored thirteen points. In the second half he scored two points. How many points did he score total? Add To (Result Unknown)

11) Rachel picked up seven pieces of paper from the floor. If Paul picked up two pieces, how many did they pick up total? Add To (Result Unknown)

12) There were four people in line at lunch when four more got in line. How many people were there total in line? Add To (Result Unknown)

Answers

1. 16
2. 16
3. 5
4. 19
5. 12
6. 8
7. 12
8. 16
9. 9
10. 15
11. 9
12. 8

1-10	92	83	75	67	58	50	42	33	25	17
11-12	8	0								

Word Addition and Subtraction (within 20)

Name:

Solve each problem.

9	8	12	12	19
16	15	16	5	16

1) On Facebook Faye had 13 photos of her friends and 3 photos of her family. How many photos did she have total?

2) While playing a game Oliver had 12 points. If he scored another 4 points, how many points would he have total?

3) Janet had 3 pencils in her desk and 2 more in her backpack. How many did she have total?

4) Frank walked 15 miles on Monday and 4 more on Tuesday. How many miles did Frank walk?

5) Cody owned 9 video games. For his birthday he got 3 more. How many games did Cody have total?

6) Kaleb was packing up his old toys. He filled 6 boxes with action figures and 2 boxes with old games. How many boxes did he pack total?

7) A store sold 9 cold drinks and 3 hot drinks. How many drinks did they sell total?

8) A clown gave away 10 balloons to girls and 6 balloons to boys. How many balloons did he give away total?

9) For a party Will spent 5 dollars on food and 4 dollars on drinks. How much did Will spend total?

10) In the first half of a basketball game Tom scored 13 points. In the second half he scored 2 points. How many points did he score total?

Answers

1. _____
2. _____
3. _____
4. _____
5. _____
6. _____
7. _____
8. _____
9. _____
10. _____

1-10	90	80	70	60	50	40	30	20	10	0

Word Addition and Subtraction (within 20)

Name:

Solve each problem.

1) Kaleb was playing basketball with his friend. Kaleb scored nine points and his friend scored three points. How many points did they score total?

2) While playing a game Victor had eleven points. If he scored another six points, how many points would he have total?

3) Henry walked eight miles on Monday and four more on Tuesday. How many miles did Henry walk?

4) Debby had fourteen DS games. If she bought four more games, how many would she have total?

5) Carol had eight pounds of flour. If she bought another eight pounds, how many pounds would she have total?

6) Emily picked up four pieces of paper from the floor. If Edward picked up two pieces, how many did they pick up total?

7) Katie had eleven pencils in her desk and two more in her backpack. How many did she have total?

8) Maria spent nine minutes drawing at school and six minutes drawing at home. How many minutes total did she spend drawing?

9) Ned was packing up his old toys. He filled nine boxes with action figures and four boxes with old games. How many boxes did he pack total?

10) For a party Luke spent seven dollars on food and three dollars on drinks. How much did Luke spend total?

11) Jerry had $4. For his allowance he got another $3. How much money does he have total?

12) Robin had seven books. If she bought eight more at a yard sale how many would she have total?

Answers

1. _____
2. _____
3. _____
4. _____
5. _____
6. _____
7. _____
8. _____
9. _____
10. _____
11. _____
12. _____

1-10	92	83	75	67	58	50	42	33	25	17
11-12	8	0								

Word Addition and Subtraction (within 20) Name: **Answer Key**

Solve each problem.

1) Kaleb was playing basketball with his friend. Kaleb scored nine points and his friend scored three points. How many points did they score total? Add To (Result Unknown)

2) While playing a game Victor had eleven points. If he scored another six points, how many points would he have total? Add To (Result Unknown)

3) Henry walked eight miles on Monday and four more on Tuesday. How many miles did Henry walk? Add To (Result Unknown)

4) Debby had fourteen DS games. If she bought four more games, how many would she have total? Add To (Result Unknown)

5) Carol had eight pounds of flour. If she bought another eight pounds, how many pounds would she have total? Add To (Result Unknown)

6) Emily picked up four pieces of paper from the floor. If Edward picked up two pieces, how many did they pick up total? Add To (Result Unknown)

7) Katie had eleven pencils in her desk and two more in her backpack. How many did she have total? Add To (Result Unknown)

8) Maria spent nine minutes drawing at school and six minutes drawing at home. How many minutes total did she spend drawing? Add To (Result Unknown)

9) Ned was packing up his old toys. He filled nine boxes with action figures and four boxes with old games. How many boxes did he pack total? Add To (Result Unknown)

10) For a party Luke spent seven dollars on food and three dollars on drinks. How much did Luke spend total? Add To (Result Unknown)

11) Jerry had $4. For his allowance he got another $3. How much money does he have total? Add To (Result Unknown)

12) Robin had seven books. If she bought eight more at a yard sale how many would she have total? Add To (Result Unknown)

Answers

1. 12
2. 17
3. 12
4. 18
5. 16
6. 6
7. 13
8. 15
9. 13
10. 10
11. 7
12. 15

1-10	92	83	75	67	58	50	42	33	25	17
11-12	8	0								

Word Addition and Subtraction (within 20) Name:

Solve each problem.

17	15	6	13	13
12	16	10	18	12

1) Kaleb was playing basketball with his friend. Kaleb scored 9 points and his friend scored 3 points. How many points did they score total?

2) While playing a game Victor had 11 points. If he scored another 6 points, how many points would he have total?

3) Henry walked 8 miles on Monday and 4 more on Tuesday. How many miles did Henry walk?

4) Debby had 14 DS games. If she bought 4 more games, how many would she have total?

5) Carol had 8 pounds of flour. If she bought another 8 pounds, how many pounds would she have total?

6) Emily picked up 4 pieces of paper from the floor. If Edward picked up 2 pieces, how many did they pick up total?

7) Katie had 11 pencils in her desk and 2 more in her backpack. How many did she have total?

8) Maria spent 9 minutes drawing at school and 6 minutes drawing at home. How many minutes total did she spend drawing?

9) Ned was packing up his old toys. He filled 9 boxes with action figures and 4 boxes with old games. How many boxes did he pack total?

10) For a party Luke spent 7 dollars on food and 3 dollars on drinks. How much did Luke spend total?

Answers

1. _____
2. _____
3. _____
4. _____
5. _____
6. _____
7. _____
8. _____
9. _____
10. _____

1-10	90	80	70	60	50	40	30	20	10	0

Word Addition and Subtraction (within 20)

Name:

Solve each problem.

1) Amy had eleven pencils in her desk and five more in her backpack. How many did she have total?

2) Sam owned ten video games. For his birthday he got seven more. How many games did Sam have total?

3) A store sold six cold drinks and three hot drinks. How many drinks did they sell total?

4) A pet store had five kittens. If they got another three kittens, how many would they have total?

5) A grocery store had fourteen bottles of regular soda and two bottles of diet soda. How many bottles did they have total?

6) For Halloween Mike got nine pounds of candy and Janet got five pounds of candy. What is the combined weight they received?

7) For a party Frank spent nine dollars on food and two dollars on drinks. How much did Frank spend total?

8) While playing a game Jerry had nine points. If he scored another seven points, how many points would he have total?

9) A baker already had nine cakes but made two extra. How many cakes did the baker have total?

10) On Facebook Carol had eleven photos of her friends and two photos of her family. How many photos did she have total?

11) Debby had eight pounds of flour. If she bought another three pounds, how many pounds would she have total?

12) Oliver had ten books. During the book fair he bought nine more. How many books did Oliver have total?

Answers

1. _____
2. _____
3. _____
4. _____
5. _____
6. _____
7. _____
8. _____
9. _____
10. _____
11. _____
12. _____

1-10	92	83	75	67	58	50	42	33	25	17
11-12	8	0								

Word Addition and Subtraction (within 20) Name: **Answer Key**

Solve each problem.

1) Amy had eleven pencils in her desk and five more in her backpack. How many did she have total? Add To (Result Unknown)

2) Sam owned ten video games. For his birthday he got seven more. How many games did Sam have total? Add To (Result Unknown)

3) A store sold six cold drinks and three hot drinks. How many drinks did they sell total? Add To (Result Unknown)

4) A pet store had five kittens. If they got another three kittens, how many would they have total? Add To (Result Unknown)

5) A grocery store had fourteen bottles of regular soda and two bottles of diet soda. How many bottles did they have total? Add To (Result Unknown)

6) For Halloween Mike got nine pounds of candy and Janet got five pounds of candy. What is the combined weight they received? Add To (Result Unknown)

7) For a party Frank spent nine dollars on food and two dollars on drinks. How much did Frank spend total? Add To (Result Unknown)

8) While playing a game Jerry had nine points. If he scored another seven points, how many points would he have total? Add To (Result Unknown)

9) A baker already had nine cakes but made two extra. How many cakes did the baker have total? Add To (Result Unknown)

10) On Facebook Carol had eleven photos of her friends and two photos of her family. How many photos did she have total? Add To (Result Unknown)

11) Debby had eight pounds of flour. If she bought another three pounds, how many pounds would she have total? Add To (Result Unknown)

12) Oliver had ten books. During the book fair he bought nine more. How many books did Oliver have total? Add To (Result Unknown)

Answers

1. 16
2. 17
3. 9
4. 8
5. 16
6. 14
7. 11
8. 16
9. 11
10. 13
11. 11
12. 19

1-10	92	83	75	67	58	50	42	33	25	17
11-12	8	0								

Word Addition and Subtraction (within 20)

Name:

Solve each problem.

14	16	11	9	8
11	16	17	16	13

1) Amy had 11 pencils in her desk and 5 more in her backpack. How many did she have total?

2) Sam owned 10 video games. For his birthday he got 7 more. How many games did Sam have total?

3) A store sold 6 cold drinks and 3 hot drinks. How many drinks did they sell total?

4) A pet store had 5 kittens. If they got another 3 kittens, how many would they have total?

5) A grocery store had 14 bottles of regular soda and 2 bottles of diet soda. How many bottles did they have total?

6) For Halloween Mike got 9 pounds of candy and Janet got 5 pounds of candy. What is the combined weight they received?

7) For a party Frank spent 9 dollars on food and 2 dollars on drinks. How much did Frank spend total?

8) While playing a game Jerry had 9 points. If he scored another 7 points, how many points would he have total?

9) A baker already had 9 cakes but made 2 extra. How many cakes did the baker have total?

10) On Facebook Carol had 11 photos of her friends and 2 photos of her family. How many photos did she have total?

Answers

1. _____
2. _____
3. _____
4. _____
5. _____
6. _____
7. _____
8. _____
9. _____
10. _____

1-10	90	80	70	60	50	40	30	20	10	0

Word Addition and Subtraction (within 20)

Name:

Solve each problem.

1) At the zoo Debby took sixteen pictures. If her sister took another two pictures, how many did they take total?

2) Olivia had ten pieces of candy. Her friend gave her nine more pieces. How many pieces of candy did Olivia have total?

3) A farmer planted five seeds on Wednesday and another three seeds on Thursday. How many seeds did he plant total?

4) A pet store had seven birds that talked and six that didn't. How many birds did the pet store have total?

5) Adam had eleven books. During the book fair he bought two more. How many books did Adam have total?

6) Amy drank eight bottles of water in the morning and five in the afternoon. How many bottles did Amy drink total?

7) Katie had nine DS games. If she bought seven more games, how many would she have total?

8) Carol had four books. If she bought seven more at a yard sale how many would she have total?

9) Bianca had seven pounds of flour. If she bought another seven pounds, how many pounds would she have total?

10) There were eight people on the bus. At the next stop five more people got on the bus. How many people are there on the bus now?

11) A pet store had nine kittens. If they got another six kittens, how many would they have total?

12) Nancy had seven pencils in her desk and three more in her backpack. How many did she have total?

Answers

1. _____
2. _____
3. _____
4. _____
5. _____
6. _____
7. _____
8. _____
9. _____
10. _____
11. _____
12. _____

1-10	92	83	75	67	58	50	42	33	25	17
11-12	8	0								

Word Addition and Subtraction (within 20) Name: **Answer Key**

Solve each problem.

1) At the zoo Debby took sixteen pictures. If her sister took another two pictures, how many did they take total? Add To (Result Unknown)

2) Olivia had ten pieces of candy. Her friend gave her nine more pieces. How many pieces of candy did Olivia have total? Add To (Result Unknown)

3) A farmer planted five seeds on Wednesday and another three seeds on Thursday. How many seeds did he plant total? Add To (Result Unknown)

4) A pet store had seven birds that talked and six that didn't. How many birds did the pet store have total? Add To (Result Unknown)

5) Adam had eleven books. During the book fair he bought two more. How many books did Adam have total? Add To (Result Unknown)

6) Amy drank eight bottles of water in the morning and five in the afternoon. How many bottles did Amy drink total? Add To (Result Unknown)

7) Katie had nine DS games. If she bought seven more games, how many would she have total? Add To (Result Unknown)

8) Carol had four books. If she bought seven more at a yard sale how many would she have total? Add To (Result Unknown)

9) Bianca had seven pounds of flour. If she bought another seven pounds, how many pounds would she have total? Add To (Result Unknown)

10) There were eight people on the bus. At the next stop five more people got on the bus. How many people are there on the bus now? Add To (Result Unknown)

11) A pet store had nine kittens. If they got another six kittens, how many would they have total? Add To (Result Unknown)

12) Nancy had seven pencils in her desk and three more in her backpack. How many did she have total? Add To (Result Unknown)

Answers

1. 18
2. 19
3. 8
4. 13
5. 13
6. 13
7. 16
8. 11
9. 14
10. 13
11. 15
12. 10

1-10	92	83	75	67	58	50	42	33	25	17
11-12	8	0								

Word Addition and Subtraction (within 20) Name:

Solve each problem.

13	13	13	11	14
16	18	13	19	8

1) At the zoo Debby took 16 pictures. If her sister took another 2 pictures, how many did they take total?

2) Olivia had 10 pieces of candy. Her friend gave her 9 more pieces. How many pieces of candy did Olivia have total?

3) A farmer planted 5 seeds on Wednesday and another 3 seeds on Thursday. How many seeds did he plant total?

4) A pet store had 7 birds that talked and 6 that didn't. How many birds did the pet store have total?

5) Adam had 11 books. During the book fair he bought 2 more. How many books did Adam have total?

6) Amy drank 8 bottles of water in the morning and 5 in the afternoon. How many bottles did Amy drink total?

7) Katie had 9 DS games. If she bought 7 more games, how many would she have total?

8) Carol had 4 books. If she bought 7 more at a yard sale how many would she have total?

9) Bianca had 7 pounds of flour. If she bought another 7 pounds, how many pounds would she have total?

10) There were 8 people on the bus. At the next stop 5 more people got on the bus. How many people are there on the bus now?

Answers

1. _____
2. _____
3. _____
4. _____
5. _____
6. _____
7. _____
8. _____
9. _____
10. _____

1-10	90	80	70	60	50	40	30	20	10	0

Word Addition and Subtraction (within 20)

Name:

Solve each problem.

1) Sarah had six books. If she bought eight more at a yard sale how many would she have total?

2) Lana had six DS games. If she bought two more games, how many would she have total?

3) For a party Mike spent eleven dollars on food and five dollars on drinks. How much did Mike spend total?

4) Kaleb owned nine video games. For his birthday he got five more. How many games did Kaleb have total?

5) Robin received fourteen text messages before noon and another three after noon. How many text messages did Robin receive total?

6) Olivia had fifteen pounds of flour. If she bought another four pounds, how many pounds would she have total?

7) While playing a game Sam had fourteen points. If he scored another two points, how many points would he have total?

8) At the zoo Amy took six pictures. If her sister took another six pictures, how many did they take total?

9) Paul has ten shirts. Later he bought seven more shirts. How many shirts does Paul have total?

10) A clown gave away eight balloons to girls and five balloons to boys. How many balloons did he give away total?

11) A farmer planted nine seeds on Wednesday and another two seeds on Thursday. How many seeds did he plant total?

12) For Halloween Luke got five pounds of candy and Nancy got two pounds of candy. What is the combined weight they received?

Answers

1. _____
2. _____
3. _____
4. _____
5. _____
6. _____
7. _____
8. _____
9. _____
10. _____
11. _____
12. _____

1-10	92	83	75	67	58	50	42	33	25	17
11-12	8	0								

Word Addition and Subtraction (within 20) Name: **Answer Key**

Solve each problem.

1) Sarah had six books. If she bought eight more at a yard sale how many would she have total? Add To (Result Unknown)

2) Lana had six DS games. If she bought two more games, how many would she have total? Add To (Result Unknown)

3) For a party Mike spent eleven dollars on food and five dollars on drinks. How much did Mike spend total? Add To (Result Unknown)

4) Kaleb owned nine video games. For his birthday he got five more. How many games did Kaleb have total? Add To (Result Unknown)

5) Robin received fourteen text messages before noon and another three after noon. How many text messages did Robin receive total? Add To (Result Unknown)

6) Olivia had fifteen pounds of flour. If she bought another four pounds, how many pounds would she have total? Add To (Result Unknown)

7) While playing a game Sam had fourteen points. If he scored another two points, how many points would he have total? Add To (Result Unknown)

8) At the zoo Amy took six pictures. If her sister took another six pictures, how many did they take total? Add To (Result Unknown)

9) Paul has ten shirts. Later he bought seven more shirts. How many shirts does Paul have total? Add To (Result Unknown)

10) A clown gave away eight balloons to girls and five balloons to boys. How many balloons did he give away total? Add To (Result Unknown)

11) A farmer planted nine seeds on Wednesday and another two seeds on Thursday. How many seeds did he plant total? Add To (Result Unknown)

12) For Halloween Luke got five pounds of candy and Nancy got two pounds of candy. What is the combined weight they received? Add To (Result Unknown)

Answers

1. 14
2. 8
3. 16
4. 14
5. 17
6. 19
7. 16
8. 12
9. 17
10. 13
11. 11
12. 7

1-10	92	83	75	67	58	50	42	33	25	17
11-12	8	0								

Word Addition and Subtraction (within 20) Name:

Solve each problem.

12	14	16	8	16
17	19	13	17	14

1) Sarah had 6 books. If she bought 8 more at a yard sale how many would she have total?

2) Lana had 6 DS games. If she bought 2 more games, how many would she have total?

3) For a party Mike spent 11 dollars on food and 5 dollars on drinks. How much did Mike spend total?

4) Kaleb owned 9 video games. For his birthday he got 5 more. How many games did Kaleb have total?

5) Robin received 14 text messages before noon and another 3 after noon. How many text messages did Robin receive total?

6) Olivia had 15 pounds of flour. If she bought another 4 pounds, how many pounds would she have total?

7) While playing a game Sam had 14 points. If he scored another 2 points, how many points would he have total?

8) At the zoo Amy took 6 pictures. If her sister took another 6 pictures, how many did they take total?

9) Paul has 10 shirts. Later he bought 7 more shirts. How many shirts does Paul have total?

10) A clown gave away 8 balloons to girls and 5 balloons to boys. How many balloons did he give away total?

Answers

1. _____
2. _____
3. _____
4. _____
5. _____
6. _____
7. _____
8. _____
9. _____
10. _____

1-10	90	80	70	60	50	40	30	20	10	0

Word Addition and Subtraction (within 20)

Name:

Solve each problem.

1) On Facebook Janet had eight photos of her friends and five photos of her family. How many photos did she have total?

2) A store sold thirteen cold drinks and four hot drinks. How many drinks did they sell total?

3) A clown gave away eleven balloons to girls and two balloons to boys. How many balloons did he give away total?

4) Vanessa had five pieces of candy. Her friend gave her four more pieces. How many pieces of candy did Vanessa have total?

5) Amy had nine pounds of flour. If she bought another four pounds, how many pounds would she have total?

6) Cody was packing up his old toys. He filled nine boxes with action figures and nine boxes with old games. How many boxes did he pack total?

7) At the arcade George had won seven tickets. Later he won six more tickets. How many tickets did George have total?

8) A pet store had five birds that talked and two that didn't. How many birds did the pet store have total?

9) Haley spent nine minutes drawing at school and seven minutes drawing at home. How many minutes total did she spend drawing?

10) Sarah had ten pencils in her desk and five more in her backpack. How many did she have total?

11) Frank owned six video games. For his birthday he got four more. How many games did Frank have total?

12) Jerry had fourteen dollars saved up. After doing some chores his mother gave him another two dollars. How much money does he have total?

Answers

1. _____
2. _____
3. _____
4. _____
5. _____
6. _____
7. _____
8. _____
9. _____
10. _____
11. _____
12. _____

1-10	92	83	75	67	58	50	42	33	25	17
11-12	8	0								

Word Addition and Subtraction (within 20) Name: **Answer Key**

Solve each problem.

1) On Facebook Janet had eight photos of her friends and five photos of her family. How many photos did she have total? Add To (Result Unknown)

2) A store sold thirteen cold drinks and four hot drinks. How many drinks did they sell total? Add To (Result Unknown)

3) A clown gave away eleven balloons to girls and two balloons to boys. How many balloons did he give away total? Add To (Result Unknown)

4) Vanessa had five pieces of candy. Her friend gave her four more pieces. How many pieces of candy did Vanessa have total? Add To (Result Unknown)

5) Amy had nine pounds of flour. If she bought another four pounds, how many pounds would she have total? Add To (Result Unknown)

6) Cody was packing up his old toys. He filled nine boxes with action figures and nine boxes with old games. How many boxes did he pack total? Add To (Result Unknown)

7) At the arcade George had won seven tickets. Later he won six more tickets. How many tickets did George have total? Add To (Result Unknown)

8) A pet store had five birds that talked and two that didn't. How many birds did the pet store have total? Add To (Result Unknown)

9) Haley spent nine minutes drawing at school and seven minutes drawing at home. How many minutes total did she spend drawing? Add To (Result Unknown)

10) Sarah had ten pencils in her desk and five more in her backpack. How many did she have total? Add To (Result Unknown)

11) Frank owned six video games. For his birthday he got four more. How many games did Frank have total? Add To (Result Unknown)

12) Jerry had fourteen dollars saved up. After doing some chores his mother gave him another two dollars. How much money does he have total? Add To (Result Unknown)

Answers

1. 13
2. 17
3. 13
4. 9
5. 13
6. 18
7. 13
8. 7
9. 16
10. 15
11. 10
12. 16

1-10	92	83	75	67	58	50	42	33	25	17
11-12	8	0								

Word Addition and Subtraction (within 20) Name:

Solve each problem.

9	17	13	18	13
13	16	15	7	13

1) On Facebook Janet had 8 photos of her friends and 5 photos of her family. How many photos did she have total?

2) A store sold 13 cold drinks and 4 hot drinks. How many drinks did they sell total?

3) A clown gave away 11 balloons to girls and 2 balloons to boys. How many balloons did he give away total?

4) Vanessa had 5 pieces of candy. Her friend gave her 4 more pieces. How many pieces of candy did Vanessa have total?

5) Amy had 9 pounds of flour. If she bought another 4 pounds, how many pounds would she have total?

6) Cody was packing up his old toys. He filled 9 boxes with action figures and 9 boxes with old games. How many boxes did he pack total?

7) At the arcade George had won 7 tickets. Later he won 6 more tickets. How many tickets did George have total?

8) A pet store had 5 birds that talked and 2 that didn't. How many birds did the pet store have total?

9) Haley spent 9 minutes drawing at school and 7 minutes drawing at home. How many minutes total did she spend drawing?

10) Sarah had 10 pencils in her desk and 5 more in her backpack. How many did she have total?

Answers

1. _____
2. _____
3. _____
4. _____
5. _____
6. _____
7. _____
8. _____
9. _____
10. _____

1-10	90	80	70	60	50	40	30	20	10	0

Word Addition and Subtraction (within 20)

Name:

Solve each problem.

1) Dave had eight books. During the book fair he bought seven more. How many books did Dave have total?

2) Nancy had six pounds of flour. If she bought another three pounds, how many pounds would she have total?

3) Jerry owned thirteen video games. For his birthday he got four more. How many games did Jerry have total?

4) A grocery store had nine bottles of regular soda and nine bottles of diet soda. How many bottles did they have total?

5) There were thirteen people in line at lunch when six more got in line. How many people were there total in line?

6) At the zoo Olivia took seven pictures. If her sister took another three pictures, how many did they take total?

7) A fast food restaurant sold twelve small hotdogs and five large hotdogs. How many hotdogs did they sell total?

8) At the arcade Cody had won ten tickets. Later he won seven more tickets. How many tickets did Cody have total?

9) Debby had seven fish and her sister had five fish. How many fish did they have total?

10) A farmer planted three seeds on Wednesday and another two seeds on Thursday. How many seeds did he plant total?

11) A pet store had fourteen kittens. If they got another five kittens, how many would they have total?

12) A clown gave away eleven balloons to girls and eight balloons to boys. How many balloons did he give away total?

Answers

1. _____
2. _____
3. _____
4. _____
5. _____
6. _____
7. _____
8. _____
9. _____
10. _____
11. _____
12. _____

1-10	92	83	75	67	58	50	42	33	25	17
11-12	8	0								

Word Addition and Subtraction (within 20) Name: **Answer Key**

Solve each problem.

1) Dave had eight books. During the book fair he bought seven more. How many books did Dave have total? — Add To (Result Unknown)

2) Nancy had six pounds of flour. If she bought another three pounds, how many pounds would she have total? — Add To (Result Unknown)

3) Jerry owned thirteen video games. For his birthday he got four more. How many games did Jerry have total? — Add To (Result Unknown)

4) A grocery store had nine bottles of regular soda and nine bottles of diet soda. How many bottles did they have total? — Add To (Result Unknown)

5) There were thirteen people in line at lunch when six more got in line. How many people were there total in line? — Add To (Result Unknown)

6) At the zoo Olivia took seven pictures. If her sister took another three pictures, how many did they take total? — Add To (Result Unknown)

7) A fast food restaurant sold twelve small hotdogs and five large hotdogs. How many hotdogs did they sell total? — Add To (Result Unknown)

8) At the arcade Cody had won ten tickets. Later he won seven more tickets. How many tickets did Cody have total? — Add To (Result Unknown)

9) Debby had seven fish and her sister had five fish. How many fish did they have total? — Add To (Result Unknown)

10) A farmer planted three seeds on Wednesday and another two seeds on Thursday. How many seeds did he plant total? — Add To (Result Unknown)

11) A pet store had fourteen kittens. If they got another five kittens, how many would they have total? — Add To (Result Unknown)

12) A clown gave away eleven balloons to girls and eight balloons to boys. How many balloons did he give away total? — Add To (Result Unknown)

Answers

1. 15
2. 9
3. 17
4. 18
5. 19
6. 10
7. 17
8. 17
9. 12
10. 5
11. 19
12. 19

1-10	92	83	75	67	58	50	42	33	25	17
11-12	8	0								

Word Addition and Subtraction (within 20) Name:

Solve each problem.

18	9	17	5	17
10	15	12	17	19

1) Dave had 8 books. During the book fair he bought 7 more. How many books did Dave have total?

2) Nancy had 6 pounds of flour. If she bought another 3 pounds, how many pounds would she have total?

3) Jerry owned 13 video games. For his birthday he got 4 more. How many games did Jerry have total?

4) A grocery store had 9 bottles of regular soda and 9 bottles of diet soda. How many bottles did they have total?

5) There were 13 people in line at lunch when 6 more got in line. How many people were there total in line?

6) At the zoo Olivia took 7 pictures. If her sister took another 3 pictures, how many did they take total?

7) A fast food restaurant sold 12 small hotdogs and 5 large hotdogs. How many hotdogs did they sell total?

8) At the arcade Cody had won 10 tickets. Later he won 7 more tickets. How many tickets did Cody have total?

9) Debby had 7 fish and her sister had 5 fish. How many fish did they have total?

10) A farmer planted 3 seeds on Wednesday and another 2 seeds on Thursday. How many seeds did he plant total?

Answers

1. _____
2. _____
3. _____
4. _____
5. _____
6. _____
7. _____
8. _____
9. _____
10. _____

1-10	90	80	70	60	50	40	30	20	10	0

Word Addition and Subtraction (within 20)

Name:

Solve each problem.

1) Tom was playing basketball with his friend. Tom scored nine points and his friend scored six points. How many points did they score total?

2) A fast food restaurant sold seven small hotdogs and two large hotdogs. How many hotdogs did they sell total?

3) A store sold fifteen cold drinks and four hot drinks. How many drinks did they sell total?

4) Frank was packing up his old toys. He filled nine boxes with action figures and eight boxes with old games. How many boxes did he pack total?

5) Edward owned four video games. For his birthday he got three more. How many games did Edward have total?

6) On Facebook Nancy had eleven photos of her friends and six photos of her family. How many photos did she have total?

7) Amy had six DS games. If she bought five more games, how many would she have total?

8) While playing a game Paul had nine points. If he scored another three points, how many points would he have total?

9) For Halloween Luke got eight pounds of candy and Robin got two pounds of candy. What is the combined weight they received?

10) Olivia had six pencils in her desk and two more in her backpack. How many did she have total?

11) John had three dollars saved up. After doing some chores his mother gave him another two dollars. How much money does he have total?

12) Lana spent three minutes drawing at school and two minutes drawing at home. How many minutes total did she spend drawing?

Answers

1. _____
2. _____
3. _____
4. _____
5. _____
6. _____
7. _____
8. _____
9. _____
10. _____
11. _____
12. _____

1-10	92	83	75	67	58	50	42	33	25	17
11-12	8	0								

Word Addition and Subtraction (within 20) Name: **Answer Key**

Solve each problem.

1) Tom was playing basketball with his friend. Tom scored nine points and his friend scored six points. How many points did they score total? — Add To (Result Unknown)

2) A fast food restaurant sold seven small hotdogs and two large hotdogs. How many hotdogs did they sell total? — Add To (Result Unknown)

3) A store sold fifteen cold drinks and four hot drinks. How many drinks did they sell total? — Add To (Result Unknown)

4) Frank was packing up his old toys. He filled nine boxes with action figures and eight boxes with old games. How many boxes did he pack total? — Add To (Result Unknown)

5) Edward owned four video games. For his birthday he got three more. How many games did Edward have total? — Add To (Result Unknown)

6) On Facebook Nancy had eleven photos of her friends and six photos of her family. How many photos did she have total? — Add To (Result Unknown)

7) Amy had six DS games. If she bought five more games, how many would she have total? — Add To (Result Unknown)

8) While playing a game Paul had nine points. If he scored another three points, how many points would he have total? — Add To (Result Unknown)

9) For Halloween Luke got eight pounds of candy and Robin got two pounds of candy. What is the combined weight they received? — Add To (Result Unknown)

10) Olivia had six pencils in her desk and two more in her backpack. How many did she have total? — Add To (Result Unknown)

11) John had three dollars saved up. After doing some chores his mother gave him another two dollars. How much money does he have total? — Add To (Result Unknown)

12) Lana spent three minutes drawing at school and two minutes drawing at home. How many minutes total did she spend drawing? — Add To (Result Unknown)

Answers

1. 15
2. 9
3. 19
4. 17
5. 7
6. 17
7. 11
8. 12
9. 10
10. 8
11. 5
12. 5

1-10	92	83	75	67	58	50	42	33	25	17
11-12	8	0								

Word Addition and Subtraction (within 20)

Name:

Solve each problem.

7	17	19	9	17
15	8	11	12	10

1) Tom was playing basketball with his friend. Tom scored 9 points and his friend scored 6 points. How many points did they score total?

2) A fast food restaurant sold 7 small hotdogs and 2 large hotdogs. How many hotdogs did they sell total?

3) A store sold 15 cold drinks and 4 hot drinks. How many drinks did they sell total?

4) Frank was packing up his old toys. He filled 9 boxes with action figures and 8 boxes with old games. How many boxes did he pack total?

5) Edward owned 4 video games. For his birthday he got 3 more. How many games did Edward have total?

6) On Facebook Nancy had 11 photos of her friends and 6 photos of her family. How many photos did she have total?

7) Amy had 6 DS games. If she bought 5 more games, how many would she have total?

8) While playing a game Paul had 9 points. If he scored another 3 points, how many points would he have total?

9) For Halloween Luke got 8 pounds of candy and Robin got 2 pounds of candy. What is the combined weight they received?

10) Olivia had 6 pencils in her desk and 2 more in her backpack. How many did she have total?

Answers

1. _____
2. _____
3. _____
4. _____
5. _____
6. _____
7. _____
8. _____
9. _____
10. _____

1-10	90	80	70	60	50	40	30	20	10	0