Word Addition and Subtraction (within 10)

Name:

Solve each problem.

1) Faye had four pieces of candy. Her friend gave her three more pieces. How many pieces of candy did Faye have total?

2) A grocery store had seven bottles of regular soda and three bottles of diet soda. How many bottles did they have total?

3) At the arcade Billy had won seven tickets. Later he won three more tickets. How many tickets did Billy have total?

4) Carol had two books. If she bought two more at a yard sale how many would she have total?

5) Oliver had eight books. During the book fair he bought two more. How many books did Oliver have total?

6) A farmer planted five seeds on Wednesday and another four seeds on Thursday. How many seeds did he plant total?

7) A restaurant sold four sodas in the morning and three in the afternoon. How many sodas did they sell total?

8) Amy spent four minutes drawing at school and two minutes drawing at home. How many minutes total did she spend drawing?

9) On Facebook Emily had six photos of her friends and three photos of her family. How many photos did she have total?

10) A fast food restaurant sold five small hotdogs and four large hotdogs. How many hotdogs did they sell total?

11) In the first half of a trivia game Frank scored six points. In the second half he scored four points. How many points did he score total?

12) There were five people in line at lunch when two more got in line. How many people were there total in line?

Answers

1. _____
2. _____
3. _____
4. _____
5. _____
6. _____
7. _____
8. _____
9. _____
10. _____
11. _____
12. _____

1-10	92	83	75	67	58	50	42	33	25	17
11-12	8	0								

Word Addition and Subtraction (within 10) Name: **Answer Key**

Solve each problem.

1) Faye had four pieces of candy. Her friend gave her three more pieces. How many pieces of candy did Faye have total? Add To (Result Unknown)

2) A grocery store had seven bottles of regular soda and three bottles of diet soda. How many bottles did they have total? Add To (Result Unknown)

3) At the arcade Billy had won seven tickets. Later he won three more tickets. How many tickets did Billy have total? Add To (Result Unknown)

4) Carol had two books. If she bought two more at a yard sale how many would she have total? Add To (Result Unknown)

5) Oliver had eight books. During the book fair he bought two more. How many books did Oliver have total? Add To (Result Unknown)

6) A farmer planted five seeds on Wednesday and another four seeds on Thursday. How many seeds did he plant total? Add To (Result Unknown)

7) A restaurant sold four sodas in the morning and three in the afternoon. How many sodas did they sell total? Add To (Result Unknown)

8) Amy spent four minutes drawing at school and two minutes drawing at home. How many minutes total did she spend drawing? Add To (Result Unknown)

9) On Facebook Emily had six photos of her friends and three photos of her family. How many photos did she have total? Add To (Result Unknown)

10) A fast food restaurant sold five small hotdogs and four large hotdogs. How many hotdogs did they sell total? Add To (Result Unknown)

11) In the first half of a trivia game Frank scored six points. In the second half he scored four points. How many points did he score total? Add To (Result Unknown)

12) There were five people in line at lunch when two more got in line. How many people were there total in line? Add To (Result Unknown)

Answers

1. 7
2. 10
3. 10
4. 4
5. 10
6. 9
7. 7
8. 6
9. 9
10. 9
11. 10
12. 7

1-10	92	83	75	67	58	50	42	33	25	17
11-12	8	0								

Word Addition and Subtraction (within 10)

Name:

Solve each problem.

9	7	10	10	10
9	7	6	9	4

1) Faye had 4 pieces of candy. Her friend gave her 3 more pieces. How many pieces of candy did Faye have total?

2) A grocery store had 7 bottles of regular soda and 3 bottles of diet soda. How many bottles did they have total?

3) At the arcade Billy had won 7 tickets. Later he won 3 more tickets. How many tickets did Billy have total?

4) Carol had 2 books. If she bought 2 more at a yard sale how many would she have total?

5) Oliver had 8 books. During the book fair he bought 2 more. How many books did Oliver have total?

6) A farmer planted 5 seeds on Wednesday and another 4 seeds on Thursday. How many seeds did he plant total?

7) A restaurant sold 4 sodas in the morning and 3 in the afternoon. How many sodas did they sell total?

8) Amy spent 4 minutes drawing at school and 2 minutes drawing at home. How many minutes total did she spend drawing?

9) On Facebook Emily had 6 photos of her friends and 3 photos of her family. How many photos did she have total?

10) A fast food restaurant sold 5 small hotdogs and 4 large hotdogs. How many hotdogs did they sell total?

Answers

1. _____
2. _____
3. _____
4. _____
5. _____
6. _____
7. _____
8. _____
9. _____
10. _____

Word Addition and Subtraction (within 10)

Name:

Solve each problem.

1) For a party Paul spent five dollars on food and three dollars on drinks. How much did Paul spend total?

2) A store has five shirts. Later they got in four more shirts. How many shirts does the store have now?

3) Maria spent three minutes drawing at school and two minutes drawing at home. How many minutes total did she spend drawing?

4) Will owned eight baseball cards. For his birthday he got two more. How many cards does Will have total?

5) A pet store had six birds that talked and two that didn't. How many birds did the pet store have total?

6) A baker already had three cakes but made two extra. How many cakes did the baker have total?

7) At the zoo Olivia took six pictures. If her sister took another two pictures, how many did they take total?

8) In the first half of a trivia game Billy scored seven points. In the second half he scored two points. How many points did he score total?

9) John was playing basketball with his friend. John scored four points and his friend scored three points. How many points did they score total?

10) There were four people in line at lunch when two more got in line. How many people were there total in line?

11) Tom had seven dollars saved up. After doing some chores his mother gave him another two dollars. How much money does he have total?

12) A pet store had seven kittens. If they got another three kittens, how many would they have total?

Answers

1. _____
2. _____
3. _____
4. _____
5. _____
6. _____
7. _____
8. _____
9. _____
10. _____
11. _____
12. _____

1-10	92	83	75	67	58	50	42	33	25	17
11-12	8	0								

Word Addition and Subtraction (within 10) Name: **Answer Key**

Solve each problem.

1) For a party Paul spent five dollars on food and three dollars on drinks. How much did Paul spend total? — Add To (Result Unknown)

2) A store has five shirts. Later they got in four more shirts. How many shirts does the store have now? — Add To (Result Unknown)

3) Maria spent three minutes drawing at school and two minutes drawing at home. How many minutes total did she spend drawing? — Add To (Result Unknown)

4) Will owned eight baseball cards. For his birthday he got two more. How many cards does Will have total? — Add To (Result Unknown)

5) A pet store had six birds that talked and two that didn't. How many birds did the pet store have total? — Add To (Result Unknown)

6) A baker already had three cakes but made two extra. How many cakes did the baker have total? — Add To (Result Unknown)

7) At the zoo Olivia took six pictures. If her sister took another two pictures, how many did they take total? — Add To (Result Unknown)

8) In the first half of a trivia game Billy scored seven points. In the second half he scored two points. How many points did he score total? — Add To (Result Unknown)

9) John was playing basketball with his friend. John scored four points and his friend scored three points. How many points did they score total? — Add To (Result Unknown)

10) There were four people in line at lunch when two more got in line. How many people were there total in line? — Add To (Result Unknown)

11) Tom had seven dollars saved up. After doing some chores his mother gave him another two dollars. How much money does he have total? — Add To (Result Unknown)

12) A pet store had seven kittens. If they got another three kittens, how many would they have total? — Add To (Result Unknown)

Answers

1. 8
2. 9
3. 5
4. 10
5. 8
6. 5
7. 8
8. 9
9. 7
10. 6
11. 9
12. 10

1-10	92	83	75	67	58	50	42	33	25	17
11-12	8	0								

Word Addition and Subtraction (within 10)

Name:

Solve each problem.

8	5	7	9	8
8	6	5	9	10

1) For a party Paul spent 5 dollars on food and 3 dollars on drinks. How much did Paul spend total?

2) A store has 5 shirts. Later they got in 4 more shirts. How many shirts does the store have now?

3) Maria spent 3 minutes drawing at school and 2 minutes drawing at home. How many minutes total did she spend drawing?

4) Will owned 8 baseball cards. For his birthday he got 2 more. How many cards does Will have total?

5) A pet store had 6 birds that talked and 2 that didn't. How many birds did the pet store have total?

6) A baker already had 3 cakes but made 2 extra. How many cakes did the baker have total?

7) At the zoo Olivia took 6 pictures. If her sister took another 2 pictures, how many did they take total?

8) In the first half of a trivia game Billy scored 7 points. In the second half he scored 2 points. How many points did he score total?

9) John was playing basketball with his friend. John scored 4 points and his friend scored 3 points. How many points did they score total?

10) There were 4 people in line at lunch when 2 more got in line. How many people were there total in line?

Answers

1. _____
2. _____
3. _____
4. _____
5. _____
6. _____
7. _____
8. _____
9. _____
10. _____

1-10	90	80	70	60	50	40	30	20	10	0

Word Addition and Subtraction (within 10)

Name:

Solve each problem.

1) A grocery store had four bottles of regular soda and three bottles of diet soda. How many bottles did they have total?

2) Olivia had two books. If she bought four more at a yard sale how many would she have total?

3) For Halloween Billy got six ounces of candy and Janet got three ounces of candy. What is the combined weight they received?

4) Frank collected eight cans to recycle on Monday and two more on Tuesday. How many cans did Frank collect all together?

5) A store sold three cold drinks and two hot drinks. How many drinks did they sell total?

6) For a party Kaleb spent six dollars on food and four dollars on drinks. How much did Kaleb spend total?

7) An aquarium had five fish in it. Later they added three fish. How many fish are in the aquarium now?

8) Vanessa spent five minutes drawing at school and three minutes drawing at home. How many minutes total did she spend drawing?

9) Will owned five baseball cards. For his birthday he got four more. How many cards does Will have total?

10) A store has seven shirts. Later they got in three more shirts. How many shirts does the store have now?

11) At the arcade Paul had won seven tickets. Later he won two more tickets. How many tickets did Paul have total?

12) There were six people in line at lunch when three more got in line. How many people were there total in line?

Answers

1. _____
2. _____
3. _____
4. _____
5. _____
6. _____
7. _____
8. _____
9. _____
10. _____
11. _____
12. _____

1-10	92	83	75	67	58	50	42	33	25	17
11-12	8	0								

Word Addition and Subtraction (within 10) Name: **Answer Key**

Solve each problem.

1) A grocery store had four bottles of regular soda and three bottles of diet soda. How many bottles did they have total? Add To (Result Unknown)

2) Olivia had two books. If she bought four more at a yard sale how many would she have total? Add To (Result Unknown)

3) For Halloween Billy got six ounces of candy and Janet got three ounces of candy. What is the combined weight they received? Add To (Result Unknown)

4) Frank collected eight cans to recycle on Monday and two more on Tuesday. How many cans did Frank collect all together? Add To (Result Unknown)

5) A store sold three cold drinks and two hot drinks. How many drinks did they sell total? Add To (Result Unknown)

6) For a party Kaleb spent six dollars on food and four dollars on drinks. How much did Kaleb spend total? Add To (Result Unknown)

7) An aquarium had five fish in it. Later they added three fish. How many fish are in the aquarium now? Add To (Result Unknown)

8) Vanessa spent five minutes drawing at school and three minutes drawing at home. How many minutes total did she spend drawing? Add To (Result Unknown)

9) Will owned five baseball cards. For his birthday he got four more. How many cards does Will have total? Add To (Result Unknown)

10) A store has seven shirts. Later they got in three more shirts. How many shirts does the store have now? Add To (Result Unknown)

11) At the arcade Paul had won seven tickets. Later he won two more tickets. How many tickets did Paul have total? Add To (Result Unknown)

12) There were six people in line at lunch when three more got in line. How many people were there total in line? Add To (Result Unknown)

Answers

1. 7
2. 6
3. 9
4. 10
5. 5
6. 10
7. 8
8. 8
9. 9
10. 10
11. 9
12. 9

1-10	92	83	75	67	58	50	42	33	25	17
11-12	8	0								

Word Addition and Subtraction (within 10)

Name:

Solve each problem.

9	10	8	5	10
7	10	6	9	8

1) A grocery store had 4 bottles of regular soda and 3 bottles of diet soda. How many bottles did they have total?

2) Olivia had 2 books. If she bought 4 more at a yard sale how many would she have total?

3) For Halloween Billy got 6 ounces of candy and Janet got 3 ounces of candy. What is the combined weight they received?

4) Frank collected 8 cans to recycle on Monday and 2 more on Tuesday. How many cans did Frank collect all together?

5) A store sold 3 cold drinks and 2 hot drinks. How many drinks did they sell total?

6) For a party Kaleb spent 6 dollars on food and 4 dollars on drinks. How much did Kaleb spend total?

7) An aquarium had 5 fish in it. Later they added 3 fish. How many fish are in the aquarium now?

8) Vanessa spent 5 minutes drawing at school and 3 minutes drawing at home. How many minutes total did she spend drawing?

9) Will owned 5 baseball cards. For his birthday he got 4 more. How many cards does Will have total?

10) A store has 7 shirts. Later they got in 3 more shirts. How many shirts does the store have now?

Answers

1. _____
2. _____
3. _____
4. _____
5. _____
6. _____
7. _____
8. _____
9. _____
10. _____

1-10	90	80	70	60	50	40	30	20	10	0

Word Addition and Subtraction (within 10)

Name:

Solve each problem.

1) A farmer planted eight seeds on Wednesday and another two seeds on Thursday. How many seeds did he plant total?

2) A restaurant sold four sodas in the morning and three in the afternoon. How many sodas did they sell total?

3) Henry was playing basketball with his friend. Henry scored six points and his friend scored two points. How many points did they score total?

4) While exercising George did five push-ups in the morning and five more in the afternoon. How many push-ups did George do total?

5) For Halloween Adam got five ounces of candy and Carol got two ounces of candy. What is the combined weight they received?

6) A pet store had five kittens. If they got another two kittens, how many would they have total?

7) Cody had $5. Later he sold some of his old toys and got another $3. How much money does he have total?

8) Dave owned five baseball cards. For his birthday he got four more. How many cards does Dave have total?

9) In the first half of a trivia game Ned scored three points. In the second half he scored three points. How many points did he score total?

10) Bianca had six sheets of paper in her desk and four more in her backpack. How many did she have total?

11) Rachel went to the movies four times last year and four times this year. How many times did Rachel go to the movies total?

12) At the fair Robin started with four tickets and then bought two more. How many tickets did Robin have total?

Answers

1. _____
2. _____
3. _____
4. _____
5. _____
6. _____
7. _____
8. _____
9. _____
10. _____
11. _____
12. _____

1-10	92	83	75	67	58	50	42	33	25	17
11-12	8	0								

Word Addition and Subtraction (within 10) Name: **Answer Key**

Solve each problem.

1) A farmer planted eight seeds on Wednesday and another two seeds on Thursday. How many seeds did he plant total? Add To (Result Unknown)

2) A restaurant sold four sodas in the morning and three in the afternoon. How many sodas did they sell total? Add To (Result Unknown)

3) Henry was playing basketball with his friend. Henry scored six points and his friend scored two points. How many points did they score total? Add To (Result Unknown)

4) While exercising George did five push-ups in the morning and five more in the afternoon. How many push-ups did George do total? Add To (Result Unknown)

5) For Halloween Adam got five ounces of candy and Carol got two ounces of candy. What is the combined weight they received? Add To (Result Unknown)

6) A pet store had five kittens. If they got another two kittens, how many would they have total? Add To (Result Unknown)

7) Cody had $5. Later he sold some of his old toys and got another $3. How much money does he have total? Add To (Result Unknown)

8) Dave owned five baseball cards. For his birthday he got four more. How many cards does Dave have total? Add To (Result Unknown)

9) In the first half of a trivia game Ned scored three points. In the second half he scored three points. How many points did he score total? Add To (Result Unknown)

10) Bianca had six sheets of paper in her desk and four more in her backpack. How many did she have total? Add To (Result Unknown)

11) Rachel went to the movies four times last year and four times this year. How many times did Rachel go to the movies total? Add To (Result Unknown)

12) At the fair Robin started with four tickets and then bought two more. How many tickets did Robin have total? Add To (Result Unknown)

Answers

1. 10
2. 7
3. 8
4. 10
5. 7
6. 7
7. 8
8. 9
9. 6
10. 10
11. 8
12. 6

1-10	92	83	75	67	58	50	42	33	25	17
11-12	8	0								

Word Addition and Subtraction (within 10) Name:

Solve each problem.

7	9	7	6	8
8	7	10	10	10

1) A farmer planted 8 seeds on Wednesday and another 2 seeds on Thursday. How many seeds did he plant total?

2) A restaurant sold 4 sodas in the morning and 3 in the afternoon. How many sodas did they sell total?

3) Henry was playing basketball with his friend. Henry scored 6 points and his friend scored 2 points. How many points did they score total?

4) While exercising George did 5 push-ups in the morning and 5 more in the afternoon. How many push-ups did George do total?

5) For Halloween Adam got 5 ounces of candy and Carol got 2 ounces of candy. What is the combined weight they received?

6) A pet store had 5 kittens. If they got another 2 kittens, how many would they have total?

7) Cody had $5. Later he sold some of his old toys and got another $3. How much money does he have total?

8) Dave owned 5 baseball cards. For his birthday he got 4 more. How many cards does Dave have total?

9) In the first half of a trivia game Ned scored 3 points. In the second half he scored 3 points. How many points did he score total?

10) Bianca had 6 sheets of paper in her desk and 4 more in her backpack. How many did she have total?

Answers

1. _____
2. _____
3. _____
4. _____
5. _____
6. _____
7. _____
8. _____
9. _____
10. _____

1-10	90	80	70	60	50	40	30	20	10	0

Word Addition and Subtraction (within 10)

Name:

Solve each problem.

1) While exercising Dave did eight push-ups in the morning and two more in the afternoon. How many push-ups did Dave do total?

2) A store sold seven cold drinks and two hot drinks. How many drinks did they sell total?

3) For Halloween George got five ounces of candy and Nancy got three ounces of candy. What is the combined weight they received?

4) Paige had six sheets of paper in her desk and two more in her backpack. How many did she have total?

5) At the zoo Vanessa took six pictures. If her sister took another four pictures, how many did they take total?

6) Janet had five DS games and his friend had four games. How many do they have total?

7) Frank collected four cans to recycle on Monday and two more on Tuesday. How many cans did Frank collect all together?

8) While playing a game Jerry had seven points. If he scored another three points, how many points would he have total?

9) Gwen went to the movies two times last year and two times this year. How many times did Gwen go to the movies total?

10) Luke was playing basketball with his friend. Luke scored seven points and his friend scored three points. How many points did they score total?

11) For a party Adam spent three dollars on food and two dollars on drinks. How much did Adam spend total?

12) Faye received seven text messages before noon and another two after noon. How many text messages did Faye receive total?

Answers

1. _____
2. _____
3. _____
4. _____
5. _____
6. _____
7. _____
8. _____
9. _____
10. _____
11. _____
12. _____

1-10	92	83	75	67	58	50	42	33	25	17
11-12	8	0								

Word Addition and Subtraction (within 10) Name: **Answer Key**

Solve each problem.

1) While exercising Dave did eight push-ups in the morning and two more in the afternoon. How many push-ups did Dave do total? Add To (Result Unknown)

2) A store sold seven cold drinks and two hot drinks. How many drinks did they sell total? Add To (Result Unknown)

3) For Halloween George got five ounces of candy and Nancy got three ounces of candy. What is the combined weight they received? Add To (Result Unknown)

4) Paige had six sheets of paper in her desk and two more in her backpack. How many did she have total? Add To (Result Unknown)

5) At the zoo Vanessa took six pictures. If her sister took another four pictures, how many did they take total? Add To (Result Unknown)

6) Janet had five DS games and his friend had four games. How many do they have total? Add To (Result Unknown)

7) Frank collected four cans to recycle on Monday and two more on Tuesday. How many cans did Frank collect all together? Add To (Result Unknown)

8) While playing a game Jerry had seven points. If he scored another three points, how many points would he have total? Add To (Result Unknown)

9) Gwen went to the movies two times last year and two times this year. How many times did Gwen go to the movies total? Add To (Result Unknown)

10) Luke was playing basketball with his friend. Luke scored seven points and his friend scored three points. How many points did they score total? Add To (Result Unknown)

11) For a party Adam spent three dollars on food and two dollars on drinks. How much did Adam spend total? Add To (Result Unknown)

12) Faye received seven text messages before noon and another two after noon. How many text messages did Faye receive total? Add To (Result Unknown)

Answers

1. 10
2. 9
3. 8
4. 8
5. 10
6. 9
7. 6
8. 10
9. 4
10. 10
11. 5
12. 9

1-10	92	83	75	67	58	50	42	33	25	17
11-12	8	0								

Word Addition and Subtraction (within 10) Name:

Solve each problem.

8	10	8	9	4
9	10	10	10	6

1) While exercising Dave did 8 push-ups in the morning and 2 more in the afternoon. How many push-ups did Dave do total?

2) A store sold 7 cold drinks and 2 hot drinks. How many drinks did they sell total?

3) For Halloween George got 5 ounces of candy and Nancy got 3 ounces of candy. What is the combined weight they received?

4) Paige had 6 sheets of paper in her desk and 2 more in her backpack. How many did she have total?

5) At the zoo Vanessa took 6 pictures. If her sister took another 4 pictures, how many did they take total?

6) Janet had 5 DS games and his friend had 4 games. How many do they have total?

7) Frank collected 4 cans to recycle on Monday and 2 more on Tuesday. How many cans did Frank collect all together?

8) While playing a game Jerry had 7 points. If he scored another 3 points, how many points would he have total?

9) Gwen went to the movies 2 times last year and 2 times this year. How many times did Gwen go to the movies total?

10) Luke was playing basketball with his friend. Luke scored 7 points and his friend scored 3 points. How many points did they score total?

Answers

1. _____
2. _____
3. _____
4. _____
5. _____
6. _____
7. _____
8. _____
9. _____
10. _____

1-10	90	80	70	60	50	40	30	20	10	0

Word Addition and Subtraction (within 10)

Name:

Solve each problem.

1) Debby picked up seven pieces of paper from the floor. If Victor picked up two pieces, how many did they pick up total?

2) A store sold six cold drinks and four hot drinks. How many drinks did they sell total?

3) A fast food restaurant sold six small hotdogs and two large hotdogs. How many hotdogs did they sell total?

4) Maria had five DS games and his friend had five games. How many do they have total?

5) A grocery store had four bottles of regular soda and two bottles of diet soda. How many bottles did they have total?

6) Amy spent eight minutes drawing at school and two minutes drawing at home. How many minutes total did she spend drawing?

7) Katie went to the movies eight times last year and two times this year. How many times did Katie go to the movies total?

8) An aquarium had six fish in it. Later they added four fish. How many fish are in the aquarium now?

9) A farmer planted six seeds on Wednesday and another three seeds on Thursday. How many seeds did he plant total?

10) While playing a game Will had four points. If he scored another three points, how many points would he have total?

11) At the arcade Kaleb had won three tickets. Later he won three more tickets. How many tickets did Kaleb have total?

12) A clown gave away seven balloons to girls and three balloons to boys. How many balloons did he give away total?

Answers

1. _____
2. _____
3. _____
4. _____
5. _____
6. _____
7. _____
8. _____
9. _____
10. _____
11. _____
12. _____

1-10	92	83	75	67	58	50	42	33	25	17
11-12	8	0								

Word Addition and Subtraction (within 10) Name: **Answer Key**

Solve each problem.

1) Debby picked up seven pieces of paper from the floor. If Victor picked up two pieces, how many did they pick up total? — Add To (Result Unknown)

2) A store sold six cold drinks and four hot drinks. How many drinks did they sell total? — Add To (Result Unknown)

3) A fast food restaurant sold six small hotdogs and two large hotdogs. How many hotdogs did they sell total? — Add To (Result Unknown)

4) Maria had five DS games and his friend had five games. How many do they have total? — Add To (Result Unknown)

5) A grocery store had four bottles of regular soda and two bottles of diet soda. How many bottles did they have total? — Add To (Result Unknown)

6) Amy spent eight minutes drawing at school and two minutes drawing at home. How many minutes total did she spend drawing? — Add To (Result Unknown)

7) Katie went to the movies eight times last year and two times this year. How many times did Katie go to the movies total? — Add To (Result Unknown)

8) An aquarium had six fish in it. Later they added four fish. How many fish are in the aquarium now? — Add To (Result Unknown)

9) A farmer planted six seeds on Wednesday and another three seeds on Thursday. How many seeds did he plant total? — Add To (Result Unknown)

10) While playing a game Will had four points. If he scored another three points, how many points would he have total? — Add To (Result Unknown)

11) At the arcade Kaleb had won three tickets. Later he won three more tickets. How many tickets did Kaleb have total? — Add To (Result Unknown)

12) A clown gave away seven balloons to girls and three balloons to boys. How many balloons did he give away total? — Add To (Result Unknown)

Answers

1. 9
2. 10
3. 8
4. 10
5. 6
6. 10
7. 10
8. 10
9. 9
10. 7
11. 6
12. 10

1-10	92	83	75	67	58	50	42	33	25	17
11-12	8	0								

Word Addition and Subtraction (within 10) Name:

Solve each problem.

7	6	10	10	9
10	9	10	10	8

1) Debby picked up 7 pieces of paper from the floor. If Victor picked up 2 pieces, how many did they pick up total?

2) A store sold 6 cold drinks and 4 hot drinks. How many drinks did they sell total?

3) A fast food restaurant sold 6 small hotdogs and 2 large hotdogs. How many hotdogs did they sell total?

4) Maria had 5 DS games and his friend had 5 games. How many do they have total?

5) A grocery store had 4 bottles of regular soda and 2 bottles of diet soda. How many bottles did they have total?

6) Amy spent 8 minutes drawing at school and 2 minutes drawing at home. How many minutes total did she spend drawing?

7) Katie went to the movies 8 times last year and 2 times this year. How many times did Katie go to the movies total?

8) An aquarium had 6 fish in it. Later they added 4 fish. How many fish are in the aquarium now?

9) A farmer planted 6 seeds on Wednesday and another 3 seeds on Thursday. How many seeds did he plant total?

10) While playing a game Will had 4 points. If he scored another 3 points, how many points would he have total?

Answers

1. _____
2. _____
3. _____
4. _____
5. _____
6. _____
7. _____
8. _____
9. _____
10. _____

1-10	90	80	70	60	50	40	30	20	10	0

Word Addition and Subtraction (within 10)

Name:

Solve each problem.

1) Henry owned eight baseball cards. For his birthday he got two more. How many cards does Henry have total?

2) At the zoo Lana took three pictures. If her sister took another two pictures, how many did they take total?

3) Mike had $4. Later he sold some of his old toys and got another $4. How much money does he have total?

4) While exercising Kaleb did eight push-ups in the morning and two more in the afternoon. How many push-ups did Kaleb do total?

5) A fast food restaurant sold five small hotdogs and two large hotdogs. How many hotdogs did they sell total?

6) On Facebook Olivia had seven photos of her friends and three photos of her family. How many photos did she have total?

7) For a party Sam spent six dollars on food and three dollars on drinks. How much did Sam spend total?

8) For Halloween Cody got seven ounces of candy and Amy got two ounces of candy. What is the combined weight they received?

9) Vanessa picked up three pieces of paper from the floor. If Paul picked up three pieces, how many did they pick up total?

10) A baker already had five cakes but made four extra. How many cakes did the baker have total?

11) A clown gave away six balloons to girls and four balloons to boys. How many balloons did he give away total?

12) Nancy had three DS games and his friend had two games. How many do they have total?

Answers

1. _____
2. _____
3. _____
4. _____
5. _____
6. _____
7. _____
8. _____
9. _____
10. _____
11. _____
12. _____

1-10	92	83	75	67	58	50	42	33	25	17
11-12	8	0								

Word Addition and Subtraction (within 10) Name: **Answer Key**

Solve each problem.

1) Henry owned eight baseball cards. For his birthday he got two more. How many cards does Henry have total? Add To (Result Unknown)

2) At the zoo Lana took three pictures. If her sister took another two pictures, how many did they take total? Add To (Result Unknown)

3) Mike had $4. Later he sold some of his old toys and got another $4. How much money does he have total? Add To (Result Unknown)

4) While exercising Kaleb did eight push-ups in the morning and two more in the afternoon. How many push-ups did Kaleb do total? Add To (Result Unknown)

5) A fast food restaurant sold five small hotdogs and two large hotdogs. How many hotdogs did they sell total? Add To (Result Unknown)

6) On Facebook Olivia had seven photos of her friends and three photos of her family. How many photos did she have total? Add To (Result Unknown)

7) For a party Sam spent six dollars on food and three dollars on drinks. How much did Sam spend total? Add To (Result Unknown)

8) For Halloween Cody got seven ounces of candy and Amy got two ounces of candy. What is the combined weight they received? Add To (Result Unknown)

9) Vanessa picked up three pieces of paper from the floor. If Paul picked up three pieces, how many did they pick up total? Add To (Result Unknown)

10) A baker already had five cakes but made four extra. How many cakes did the baker have total? Add To (Result Unknown)

11) A clown gave away six balloons to girls and four balloons to boys. How many balloons did he give away total? Add To (Result Unknown)

12) Nancy had three DS games and his friend had two games. How many do they have total? Add To (Result Unknown)

Answers

1. 10
2. 5
3. 8
4. 10
5. 7
6. 10
7. 9
8. 9
9. 6
10. 9
11. 10
12. 5

1-10	92	83	75	67	58	50	42	33	25	17
11-12	8	0								

Word Addition and Subtraction (within 10)

Name:

Solve each problem.

9	10	9	5	8
7	10	9	6	10

1) Henry owned 8 baseball cards. For his birthday he got 2 more. How many cards does Henry have total?

2) At the zoo Lana took 3 pictures. If her sister took another 2 pictures, how many did they take total?

3) Mike had $4. Later he sold some of his old toys and got another $4. How much money does he have total?

4) While exercising Kaleb did 8 push-ups in the morning and 2 more in the afternoon. How many push-ups did Kaleb do total?

5) A fast food restaurant sold 5 small hotdogs and 2 large hotdogs. How many hotdogs did they sell total?

6) On Facebook Olivia had 7 photos of her friends and 3 photos of her family. How many photos did she have total?

7) For a party Sam spent 6 dollars on food and 3 dollars on drinks. How much did Sam spend total?

8) For Halloween Cody got 7 ounces of candy and Amy got 2 ounces of candy. What is the combined weight they received?

9) Vanessa picked up 3 pieces of paper from the floor. If Paul picked up 3 pieces, how many did they pick up total?

10) A baker already had 5 cakes but made 4 extra. How many cakes did the baker have total?

Answers

1. _____
2. _____
3. _____
4. _____
5. _____
6. _____
7. _____
8. _____
9. _____
10. _____

1-10	90	80	70	60	50	40	30	20	10	0

Word Addition and Subtraction (within 10)

Name:

Solve each problem.

1) A grocery store had five bottles of regular soda and two bottles of diet soda. How many bottles did they have total?

2) At the zoo Rachel took six pictures. If her sister took another two pictures, how many did they take total?

3) Faye received seven text messages before noon and another three after noon. How many text messages did Faye receive total?

4) Vanessa had five pieces of candy. Her friend gave her three more pieces. How many pieces of candy did Vanessa have total?

5) At the fair Amy started with eight tickets and then bought two more. How many tickets did Amy have total?

6) An aquarium had seven fish in it. Later they added three fish. How many fish are in the aquarium now?

7) For Halloween George got four ounces of candy and Robin got two ounces of candy. What is the combined weight they received?

8) Lana had four books. If she bought four more at a yard sale how many would she have total?

9) A clown gave away seven balloons to girls and two balloons to boys. How many balloons did he give away total?

10) John was playing basketball with his friend. John scored four points and his friend scored two points. How many points did they score total?

11) Frank had $4. Later he sold some of his old toys and got another $3. How much money does he have total?

12) A store has three shirts. Later they got in two more shirts. How many shirts does the store have now?

Answers

1. _____
2. _____
3. _____
4. _____
5. _____
6. _____
7. _____
8. _____
9. _____
10. _____
11. _____
12. _____

1-10	92	83	75	67	58	50	42	33	25	17
11-12	8	0								

Word Addition and Subtraction (within 10) Name: **Answer Key**

Solve each problem.

1) A grocery store had five bottles of regular soda and two bottles of diet soda. How many bottles did they have total? Add To (Result Unknown)

2) At the zoo Rachel took six pictures. If her sister took another two pictures, how many did they take total? Add To (Result Unknown)

3) Faye received seven text messages before noon and another three after noon. How many text messages did Faye receive total? Add To (Result Unknown)

4) Vanessa had five pieces of candy. Her friend gave her three more pieces. How many pieces of candy did Vanessa have total? Add To (Result Unknown)

5) At the fair Amy started with eight tickets and then bought two more. How many tickets did Amy have total? Add To (Result Unknown)

6) An aquarium had seven fish in it. Later they added three fish. How many fish are in the aquarium now? Add To (Result Unknown)

7) For Halloween George got four ounces of candy and Robin got two ounces of candy. What is the combined weight they received? Add To (Result Unknown)

8) Lana had four books. If she bought four more at a yard sale how many would she have total? Add To (Result Unknown)

9) A clown gave away seven balloons to girls and two balloons to boys. How many balloons did he give away total? Add To (Result Unknown)

10) John was playing basketball with his friend. John scored four points and his friend scored two points. How many points did they score total? Add To (Result Unknown)

11) Frank had $4. Later he sold some of his old toys and got another $3. How much money does he have total? Add To (Result Unknown)

12) A store has three shirts. Later they got in two more shirts. How many shirts does the store have now? Add To (Result Unknown)

Answers

1. 7
2. 8
3. 10
4. 8
5. 10
6. 10
7. 6
8. 8
9. 9
10. 6
11. 7
12. 5

1-10	92	83	75	67	58	50	42	33	25	17
11-12	8	0								

Word Addition and Subtraction (within 10)

Name:

Solve each problem.

8	8	7	10	6
10	9	6	8	10

1) A grocery store had 5 bottles of regular soda and 2 bottles of diet soda. How many bottles did they have total?

2) At the zoo Rachel took 6 pictures. If her sister took another 2 pictures, how many did they take total?

3) Faye received 7 text messages before noon and another 3 after noon. How many text messages did Faye receive total?

4) Vanessa had 5 pieces of candy. Her friend gave her 3 more pieces. How many pieces of candy did Vanessa have total?

5) At the fair Amy started with 8 tickets and then bought 2 more. How many tickets did Amy have total?

6) An aquarium had 7 fish in it. Later they added 3 fish. How many fish are in the aquarium now?

7) For Halloween George got 4 ounces of candy and Robin got 2 ounces of candy. What is the combined weight they received?

8) Lana had 4 books. If she bought 4 more at a yard sale how many would she have total?

9) A clown gave away 7 balloons to girls and 2 balloons to boys. How many balloons did he give away total?

10) John was playing basketball with his friend. John scored 4 points and his friend scored 2 points. How many points did they score total?

Answers

1. _____
2. _____
3. _____
4. _____
5. _____
6. _____
7. _____
8. _____
9. _____
10. _____

1-10	90	80	70	60	50	40	30	20	10	0

Word Addition and Subtraction (within 10)

Name:

Solve each problem.

1) Dave collected five cans to recycle on Monday and three more on Tuesday. How many cans did Dave collect all together?

2) A pet store had five birds that talked and four that didn't. How many birds did the pet store have total?

3) Katie received four text messages before noon and another three after noon. How many text messages did Katie receive total?

4) At the zoo Carol took eight pictures. If her sister took another two pictures, how many did they take total?

5) Janet spent six minutes drawing at school and two minutes drawing at home. How many minutes total did she spend drawing?

6) A clown gave away four balloons to girls and three balloons to boys. How many balloons did he give away total?

7) While exercising Oliver did five push-ups in the morning and four more in the afternoon. How many push-ups did Oliver do total?

8) Cody had $5. Later he sold some of his old toys and got another $2. How much money does he have total?

9) For Halloween Frank got five ounces of candy and Debby got three ounces of candy. What is the combined weight they received?

10) Faye had four pieces of candy. Her friend gave her two more pieces. How many pieces of candy did Faye have total?

11) A store sold six cold drinks and two hot drinks. How many drinks did they sell total?

12) Lana picked up three pieces of paper from the floor. If Roger picked up two pieces, how many did they pick up total?

Answers

1. _____
2. _____
3. _____
4. _____
5. _____
6. _____
7. _____
8. _____
9. _____
10. _____
11. _____
12. _____

1-10	92	83	75	67	58	50	42	33	25	17
11-12	8	0								

Word Addition and Subtraction (within 10) Name: **Answer Key**

Solve each problem.

1) Dave collected five cans to recycle on Monday and three more on Tuesday. How many cans did Dave collect all together? Add To (Result Unknown)

2) A pet store had five birds that talked and four that didn't. How many birds did the pet store have total? Add To (Result Unknown)

3) Katie received four text messages before noon and another three after noon. How many text messages did Katie receive total? Add To (Result Unknown)

4) At the zoo Carol took eight pictures. If her sister took another two pictures, how many did they take total? Add To (Result Unknown)

5) Janet spent six minutes drawing at school and two minutes drawing at home. How many minutes total did she spend drawing? Add To (Result Unknown)

6) A clown gave away four balloons to girls and three balloons to boys. How many balloons did he give away total? Add To (Result Unknown)

7) While exercising Oliver did five push-ups in the morning and four more in the afternoon. How many push-ups did Oliver do total? Add To (Result Unknown)

8) Cody had $5. Later he sold some of his old toys and got another $2. How much money does he have total? Add To (Result Unknown)

9) For Halloween Frank got five ounces of candy and Debby got three ounces of candy. What is the combined weight they received? Add To (Result Unknown)

10) Faye had four pieces of candy. Her friend gave her two more pieces. How many pieces of candy did Faye have total? Add To (Result Unknown)

11) A store sold six cold drinks and two hot drinks. How many drinks did they sell total? Add To (Result Unknown)

12) Lana picked up three pieces of paper from the floor. If Roger picked up two pieces, how many did they pick up total? Add To (Result Unknown)

Answers

1. 8
2. 9
3. 7
4. 10
5. 8
6. 7
7. 9
8. 7
9. 8
10. 6
11. 8
12. 5

1-10	92	83	75	67	58	50	42	33	25	17
11-12	8	0								

Word Addition and Subtraction (within 10)

Name:

Solve each problem.

9	7	6	9	8
8	7	8	7	10

1) Dave collected 5 cans to recycle on Monday and 3 more on Tuesday. How many cans did Dave collect all together?

2) A pet store had 5 birds that talked and 4 that didn't. How many birds did the pet store have total?

3) Katie received 4 text messages before noon and another 3 after noon. How many text messages did Katie receive total?

4) At the zoo Carol took 8 pictures. If her sister took another 2 pictures, how many did they take total?

5) Janet spent 6 minutes drawing at school and 2 minutes drawing at home. How many minutes total did she spend drawing?

6) A clown gave away 4 balloons to girls and 3 balloons to boys. How many balloons did he give away total?

7) While exercising Oliver did 5 push-ups in the morning and 4 more in the afternoon. How many push-ups did Oliver do total?

8) Cody had $5. Later he sold some of his old toys and got another $2. How much money does he have total?

9) For Halloween Frank got 5 ounces of candy and Debby got 3 ounces of candy. What is the combined weight they received?

10) Faye had 4 pieces of candy. Her friend gave her 2 more pieces. How many pieces of candy did Faye have total?

Answers

1. _____
2. _____
3. _____
4. _____
5. _____
6. _____
7. _____
8. _____
9. _____
10. _____

1-10	90	80	70	60	50	40	30	20	10	0

Word Addition and Subtraction (within 10)

Name:

Solve each problem.

1) For Halloween Tom got seven ounces of candy and Faye got three ounces of candy. What is the combined weight they received?

2) A store has four shirts. Later they got in two more shirts. How many shirts does the store have now?

3) Victor had $3. Later he sold some of his old toys and got another $3. How much money does he have total?

4) Isabel picked up eight pieces of paper from the floor. If Frank picked up two pieces, how many did they pick up total?

5) Emily had three sheets of paper in her desk and two more in her backpack. How many did she have total?

6) A store sold six cold drinks and four hot drinks. How many drinks did they sell total?

7) Henry had six books. During the book fair he bought three more. How many books did Henry have total?

8) A baker already had six cakes but made three extra. How many cakes did the baker have total?

9) A restaurant sold four sodas in the morning and three in the afternoon. How many sodas did they sell total?

10) Olivia received four text messages before noon and another two after noon. How many text messages did Olivia receive total?

11) While playing a game John had six points. If he scored another four points, how many points would he have total?

12) At the arcade George had won six tickets. Later he won two more tickets. How many tickets did George have total?

Answers

1. _____
2. _____
3. _____
4. _____
5. _____
6. _____
7. _____
8. _____
9. _____
10. _____
11. _____
12. _____

1-10	92	83	75	67	58	50	42	33	25	17
11-12	8	0								

Word Addition and Subtraction (within 10) Name: **Answer Key**

Solve each problem.

1) For Halloween Tom got seven ounces of candy and Faye got three ounces of candy. What is the combined weight they received? Add To (Result Unknown)

2) A store has four shirts. Later they got in two more shirts. How many shirts does the store have now? Add To (Result Unknown)

3) Victor had $3. Later he sold some of his old toys and got another $3. How much money does he have total? Add To (Result Unknown)

4) Isabel picked up eight pieces of paper from the floor. If Frank picked up two pieces, how many did they pick up total? Add To (Result Unknown)

5) Emily had three sheets of paper in her desk and two more in her backpack. How many did she have total? Add To (Result Unknown)

6) A store sold six cold drinks and four hot drinks. How many drinks did they sell total? Add To (Result Unknown)

7) Henry had six books. During the book fair he bought three more. How many books did Henry have total? Add To (Result Unknown)

8) A baker already had six cakes but made three extra. How many cakes did the baker have total? Add To (Result Unknown)

9) A restaurant sold four sodas in the morning and three in the afternoon. How many sodas did they sell total? Add To (Result Unknown)

10) Olivia received four text messages before noon and another two after noon. How many text messages did Olivia receive total? Add To (Result Unknown)

11) While playing a game John had six points. If he scored another four points, how many points would he have total? Add To (Result Unknown)

12) At the arcade George had won six tickets. Later he won two more tickets. How many tickets did George have total? Add To (Result Unknown)

Answers

1. 10
2. 6
3. 6
4. 10
5. 5
6. 10
7. 9
8. 9
9. 7
10. 6
11. 10
12. 8

1-10	92	83	75	67	58	50	42	33	25	17
11-12	8	0								

Word Addition and Subtraction (within 10)

Name:

Solve each problem.

5	10	6	6	10
10	6	9	9	7

1) For Halloween Tom got 7 ounces of candy and Faye got 3 ounces of candy. What is the combined weight they received?

2) A store has 4 shirts. Later they got in 2 more shirts. How many shirts does the store have now?

3) Victor had $3. Later he sold some of his old toys and got another $3. How much money does he have total?

4) Isabel picked up 8 pieces of paper from the floor. If Frank picked up 2 pieces, how many did they pick up total?

5) Emily had 3 sheets of paper in her desk and 2 more in her backpack. How many did she have total?

6) A store sold 6 cold drinks and 4 hot drinks. How many drinks did they sell total?

7) Henry had 6 books. During the book fair he bought 3 more. How many books did Henry have total?

8) A baker already had 6 cakes but made 3 extra. How many cakes did the baker have total?

9) A restaurant sold 4 sodas in the morning and 3 in the afternoon. How many sodas did they sell total?

10) Olivia received 4 text messages before noon and another 2 after noon. How many text messages did Olivia receive total?

Answers

1. _____
2. _____
3. _____
4. _____
5. _____
6. _____
7. _____
8. _____
9. _____
10. _____

1-10	90	80	70	60	50	40	30	20	10	0