Determine which graph (A, B or C) best represents the information in the table.

Answers

1. _____
2. _____
3. _____
4. _____

1)

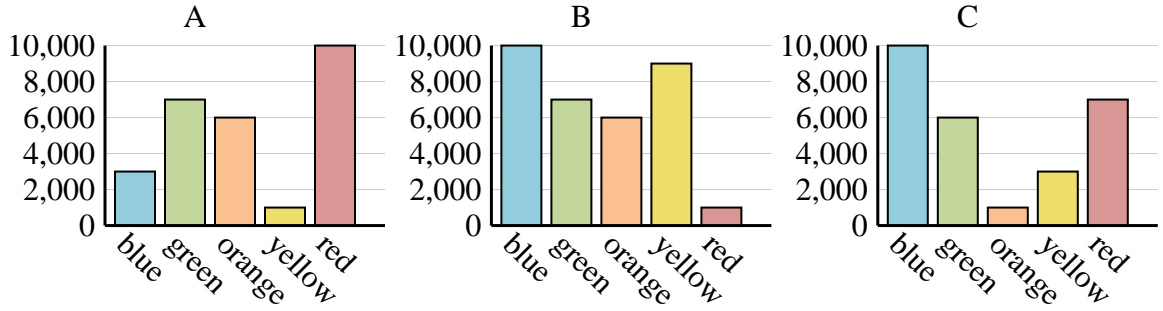

Favorite Color	blue	green	orange	yellow	red
People	10,000	6,000	1,000	3,000	7,000

2)

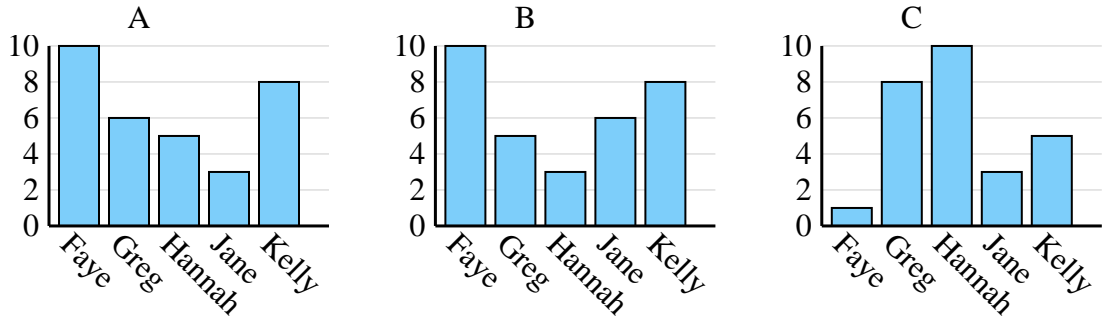

Name	Faye	Greg	Hannah	Jane	Kelly
States Lived In	1	8	10	3	5

3)

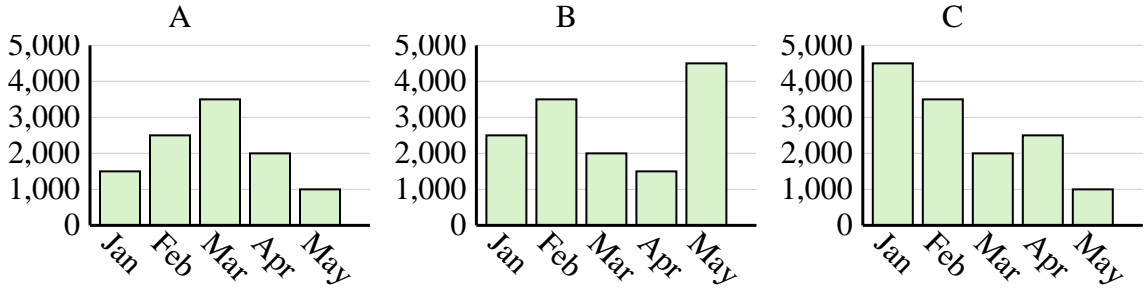

Sales	Jan	Feb	Mar	Apr	May
Month	4,500	3,500	2,000	2,500	1,000

4)

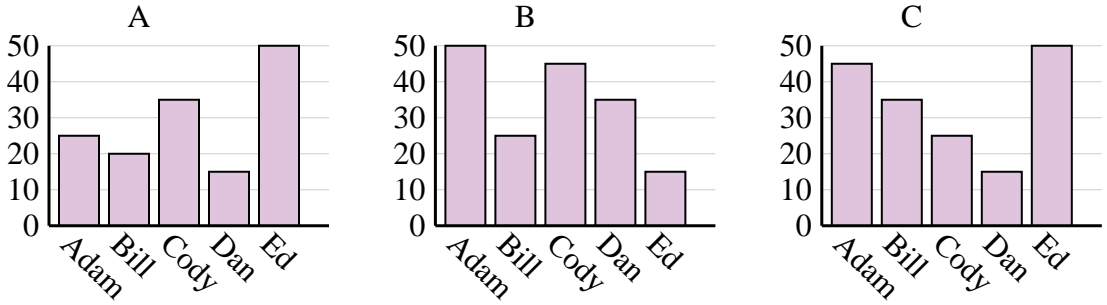

Name	Adam	Bill	Cody	Dan	Ed
Points	45	35	25	15	50

1-4	75	50	25	0

Matching Graphs

Name: **Answer Key**

Determine which graph (A, B or C) best represents the information in the table.

1)

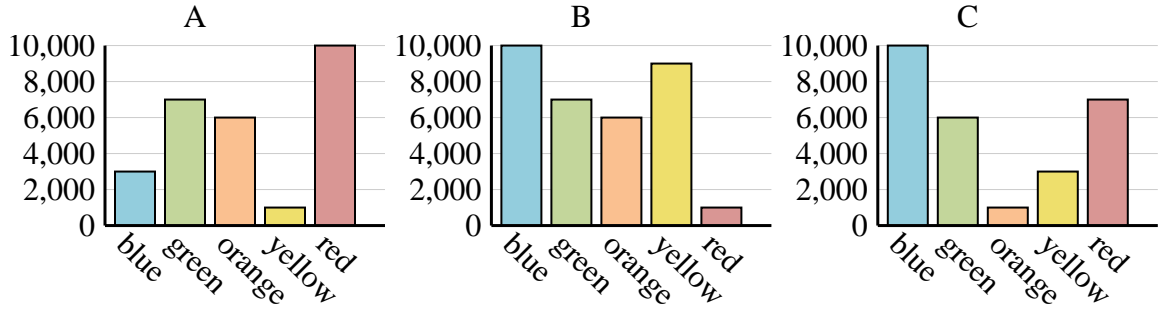

Favorite Color	blue	green	orange	yellow	red
People	10,000	6,000	1,000	3,000	7,000

2)

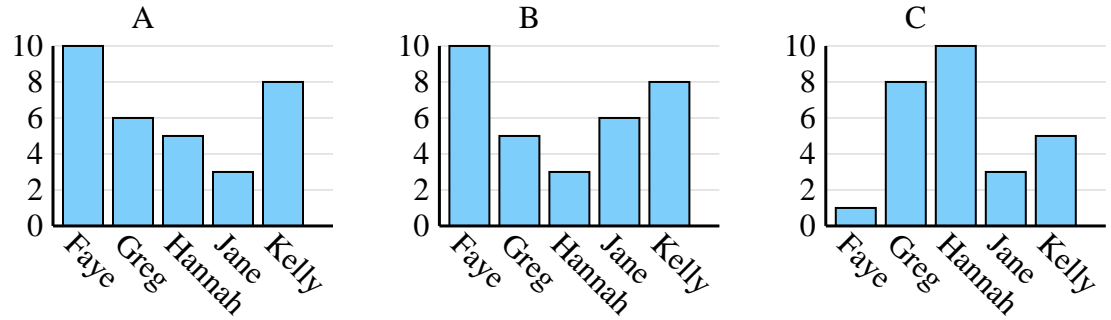

Name	Faye	Greg	Hannah	Jane	Kelly
States Lived In	1	8	10	3	5

3)

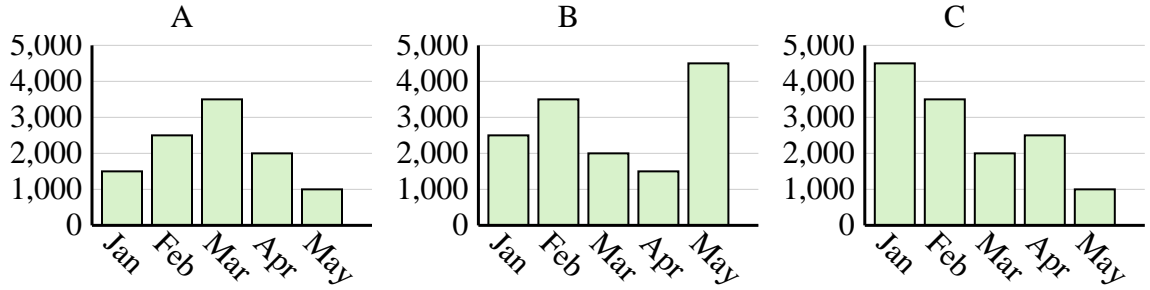

Sales	Jan	Feb	Mar	Apr	May
Month	4,500	3,500	2,000	2,500	1,000

4)

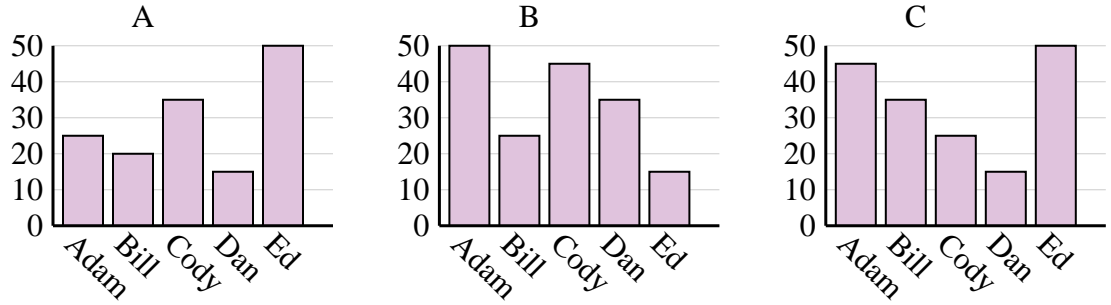

Name	Adam	Bill	Cody	Dan	Ed
Points	45	35	25	15	50

Answers

1. C
2. C
3. C
4. C

1-4	75	50	25	0