# Addition With Tape Diagram

Name:

**Solve each problem.**

**1)** Amy picked up 46 pieces of paper from the floor. If Dave picked up 30 pieces, how many did they pick up total?

**2)** Sam had 16 books. During the book fair he bought 19 more. How many books did Sam have total?

**3)** For a party George spent 19 dollars on food and 47 dollars on drinks. How much did George spend total?

**4)** Paige had 20 pieces of candy. Her friend gave her 38 more pieces. How many pieces of candy did Paige have total?

**5)** Tom had $14. Later he sold some of his old toys and got another $34. How much money does he have total?

**6)** Janet spent 47 minutes drawing at school and 20 minutes drawing at home. How many minutes total did she spend drawing?

**7)** Frank had 31 dollars saved up. After doing some chores his mother gave him another 43 dollars. How much money does he have total?

**Answers**

1. _____
2. _____
3. _____
4. _____
5. _____
6. _____
7. _____



| 1-7 | 86 | 71 | 57 | 43 | 29 | 14 | 0 |
|---|---|---|---|---|---|---|---|

Addition With Tape Diagram

Name: **Answer Key**

**Solve each problem.**

**1)**

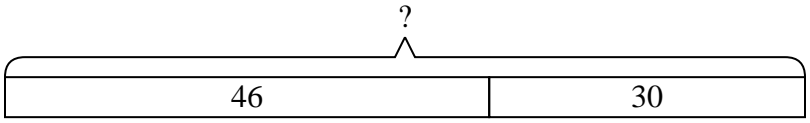

Amy picked up 46 pieces of paper from the floor. If Dave picked up 30 pieces, how many did they pick up total?

**2)**

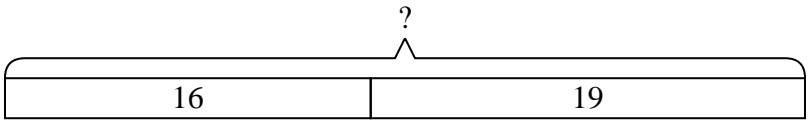

Sam had 16 books. During the book fair he bought 19 more. How many books did Sam have total?

**3)**

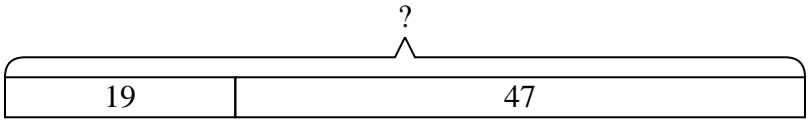

For a party George spent 19 dollars on food and 47 dollars on drinks. How much did George spend total?

**4)**

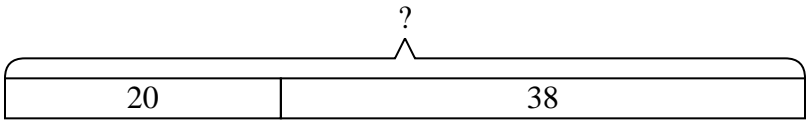

Paige had 20 pieces of candy. Her friend gave her 38 more pieces. How many pieces of candy did Paige have total?

**5)**

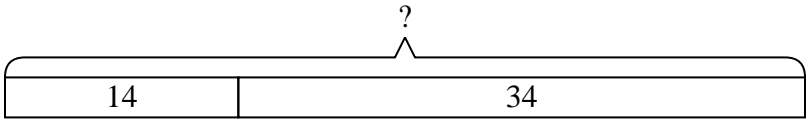

Tom had $14. Later he sold some of his old toys and got another $34. How much money does he have total?

**6)**

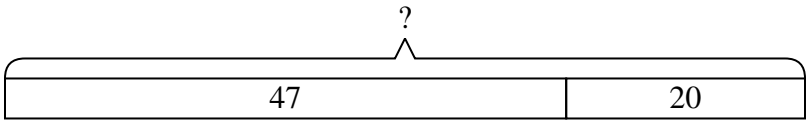

Janet spent 47 minutes drawing at school and 20 minutes drawing at home. How many minutes total did she spend drawing?

**7)**

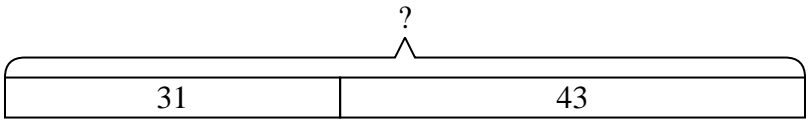

Frank had 31 dollars saved up. After doing some chores his mother gave him another 43 dollars. How much money does he have total?

**Answers**

1. **76**
2. **35**
3. **66**
4. **58**
5. **48**
6. **67**
7. **74**



| 1-7 | 86 | 71 | 57 | 43 | 29 | 14 | 0 |
|---|---|---|---|---|---|---|---|